Strictly in accordance with the latest syllabus prescribed by CBSE, New Delhi and adopted by various boards, like—Haryana School Education Board, Bhiwani; Jharkhand Academic Council, Ranchi; and Bihar School Examination Board, Patna.

Saraswati

INTRODUCTORY MICROECONOMICS

[For Class XI]

By

Dr. Deepashree
Associate Professor in Economics
Department of Commerce
Shri Ram College of Commerce
University of Delhi, Delhi

New Saraswati House (India) Pvt. Ltd.
New Delhi-110002 (INDIA)

NEW SARASWATI HOUSE

Second Floor, MGM Tower, 19 Ansari Road, Daryaganj, New Delhi-110002 (India)
Phone : +91-11-43556600
Fax : +91-11-43556688
E-mail : delhi@saraswatihouse.com
Website : www.saraswatihouse.com
CIN : U22110DL2013PTC262320
Import-Export Licence No. 0513086293

Branches:
• Ahmedabad (079) 22160722 • Bengaluru (080) 26619880, 26676396
• Bhopal +91-7554003654 • Chennai (044) 28416531 • Dehradun 09837452852
• Guwahati (0361) 2457198 • Hyderabad (040) 42615566 • Jaipur (0141) 4006022
• Jalandhar (0181) 4642600, 4643600 • Kochi (0484) 4033369 • Kolkata (033) 40042314
• Lucknow (0522) 4062517 • Mumbai (022) 28737050, 28737090
• Nagpur +91-7066149006 • Patna (0612) 2275403 • Ranchi (0651) 2244654

New edition 2018

ISBN: 978-93-5272-518-2

Published by: New Saraswati House (India) Pvt. Ltd.
19 Ansari Road, Daryaganj, New Delhi-110002 (India)

The moral rights of the author has been asserted.

©Reserved with the Publishers

All rights reserved under the Copyright Act. No part of this publication may be reproduced, transcribed, transmitted, stored in a retrieval system or translated into any language or computer, in any form or by any means, electronic, mechanical, magnetic, optical, chemical, manual, photocopy or otherwise without the prior permission of the copyright owner. Any person who does any unauthorised act in relation to this publication may be liable to criminal prosecution and civil claims for damages.

Printed at: Vikas Publishing House Pvt. Ltd., Sahibabad (Uttar Pradesh)

Product Code: NSS3IME110ECNAB17CBN

This book is meant for educational and learning purposes. The author(s) of the book has/have taken all reasonable care to ensure that the contents of the book do not violate any copyright or other intellectual property rights of any person in any manner whatsoever. In the event the author(s) has/have been unable to track any source and if any copyright has been inadvertently infringed, please notify the publisher in writing for any corrective action.

Preface

It gives me great pleasure in presenting the revised edition of **'Saraswati Introductory Microeconomics'**, according to the **latest syllabus** prescribed by CBSE.

Some unique features of this book are:

- Clear and **precise exposition** of the subject.
- A brief **Chapter Scheme** outlining the contents of the Chapter.
- The **analysis** in each Chapter is developed in a step-by-step, systematic manner, based on logical reasoning.
- **Points to Remember** have been given at the end of every Chapter.
- Chapterwise questions under the heading—**Test Your Knowledge** have been given to enhance and cross-check the understanding of the subject. They are set on the pattern of the Board examination.
- Seven unsolved **Practice Papers.**
- A large number of **figures, examples and tables** give complete knowledge of various concepts.
- A large number of **solved numerical problems** have also been given.
- Many **new concepts** given in NCERT book have been given under the title **Annexure.**
- Completely covers the NCERT book and CBSE supplementary reading.
- **Value Based** and **Higher Order Thinking Questions** (HOTS Questions) with answers have been given at the end of each unit.
- **Answers to NCERT textual questions** have been given at the end of each unit.
- **MCQs** have been included in every chapter.

The book is a product of thirty three years of my teaching experience and personal interaction with the commerce and economics students at Shri Ram College of Commerce, University of Delhi, Delhi. Through them, I have learnt the needs and requirements of the senior secondary school students. I am of the opinion that such students must be made to imbibe fundamental knowledge in a simple and scientific way.

Over the years, I have received many suggestions from teachers and students. I am thankful to them for their valuable inputs.

I am specially thankful to the Publisher, New Saraswati House (India) Pvt. Ltd., for giving me an opportunity to work for them.

Last but not the least, my heartfelt gratitude to Sushil, Sudeep and Saumya. Without their love and cooperation, I would have never been able to complete this book.

April 2018

Dr. Deepashree
deepashree.tgi@gmail.com

Syllabus

Theory: 80 Marks **3 Hours** **Project: 20 Marks**

Units	Marks	Periods
Part A: Introductory Microeconomics		
1. Introduction	4	8
2. Consumer's Equilibrium and Demand	13	32
3. Producer Behaviour and Supply	13	32
4. Forms of Market and Price Determination under Perfect Competition with Simple Applications	10	28
	40	**100**
Part B: Statistics for Economics		
1. Introduction	13	7
2. Collection, Organisation and Presentation of Data		27
3. Statistical Tools and Interpretation	27	66
	40	**100**
Part C: Project Work	**20**	**20**

PART–A
INTRODUCTORY MICROECONOMICS

Unit 1 : Introduction **(8 Periods)**

Meaning of microeconomics and macroeconomics; positive and normative economics

What is an economy? Central problems of an economy: what, how and for whom to produce; concepts of production possibility frontier and opportunity cost.

Unit 2 : Consumer's Equilibrium and Demand **(32 Periods)**

Consumer's equilibrium–meaning of utility, marginal utility, law of diminishing marginal utility, conditions of consumer's equilibrium using marginal utility analysis.

Indifference curve analysis of consumer's equilibrium—the consumer's budget (budget set and budget line), preferences of the consumer (indifference curve, indifference map) and conditions of consumer's equilibrium.

Demand, market demand, determinants of demand, demand schedule, demand curve and its slope, movement along and shifts in the demand curve; price elasticity of demand—factors affecting price elasticity of demand; measurement of price elasticity of demand—percentage-change method.

Unit 3 : Producer Behaviour and Supply **(32 Periods)**

Meaning of Production Function: Short-Run and Long-Run.

Total Product, Average Product and Marginal Product.

Returns to a Factor.

Cost: Short run costs–total cost, total fixed cost, total variable cost; Average cost; Average fixed cost, average variable cost and marginal cost—meaning and their relationships.

Revenue-total, average and marginal revenue: meaning and their relationship.

Producer's equilibrium–meaning and its conditions in terms of marginal revenue-marginal cost.

Supply, market supply, determinants of supply, supply schedule, supply curve and its slope, movements along and shifts in supply curve, price elasticity of supply; measurement of price elasticity of supply–percentage-change method.

Unit 4 : Forms of Market and Price Determination under Perfect Competition with Simple Applications (28 Periods)

Perfect competition–Features; Determination of market equilibrium and effects of shifts in demand and supply.

Other Market Forms–monopoly, monopolistic competition, oligopoly–their meaning and features.

Simple Applications of Demand and Supply: Price ceiling, price floor.

PART–B
STATISTICS FOR ECONOMICS

In this course, the learners are expected to acquire skills in collection, organisation and presentation of quantitative and qualitative information pertaining to various simple economic aspects systematically. It also intends to provide some basic statistical tools to analyse, and interpret any economic information and draw appropriate inferences. In this process, the learners are also expected to understand the behaviour of various economic data.

Unit-1 : Introduction (7 Periods)

What is Economics?

Meaning, scope functions and importance of statistics in Economics

Unit-2 : Collection, Organisation and Presentation of Data (27 Periods)

Collection of data. Sources of data–primary and secondary; how basic data is collected, with concepts of samplings; Sampling and Non-sampling errors; methods of collecting data; some important sources of secondary data: Census of India and National Sample Survey Organisation.

Organisation of Data. Meaning and types of variables; Frequency Distribution.

Presentation of Data. Tabular Presentation and Diagrammatic Presentation of Data: (*i*) Geometric forms (bar diagrams and pie diagrams), (*ii*) Frequency diagrams (histogram, polygon and ogive) and (*iii*) Arithmetic line graphs (time series graph).

Unit-3 : Statistical Tools and Interpretation (66 Periods)

(For all the numerical problems and solutions, the appropriate economic interpretation may be attempted. This means, the students need to solve the problems and provide interpretation for the results derived.)

Measures of Central Tendency. Mean (simple and weighted), median and mode.

Measures of Dispersion. Absolute dispersion (range, quartile deviation, mean deviation and standard deviation); relative dispersion (co-efficient of range, co-efficient of quartile-deviation, co-efficient of mean deviation, co-efficient of variation); Lorenz Curve: Meaning, construction and its application.

Correlation. Meaning and properties scatter diagram; Measures of correlation – Karl Pearson's method (two variables ungrouped data) Spearman's rank correlation.

Introduction to Index Numbers. Meaning, types – wholesale price index, consumer price index and index of industrial production, uses of index numbers; Inflation and index numbers.

PART C:

DEVELOPING PROJECTS IN ECONOMICS (20 Periods)

The students may be encouraged to develop projects, as per the suggested project guidelines. Case studies of a few organisations/outlets may also be encouraged. Under this the students will do only one comprehensive projects using concepts from both part A and part B.

Some of the examples of the projects are as follows (they are not mandatory but suggestive):

(*i*) A report on demographic structure of your neighborhood.

(*ii*) Changing consumer awareness amongst households.

(*iii*) Dissemination of price information for growers and its impact on consumers.

(*iv*) Study of a cooperative institution: milk cooperatives, marketing cooperatives, etc.

(*v*) Case studies on public private partnership, outsourcing and outward Foreign Direct Investment.

(*vi*) Global warming.

(*vii*) Designing eco-friendly projects applicable in school such as paper and water recycle.

The idea behind introducing this unit is to enable the students to develop the ways and means by which a project can be developed using the skills learned in the course. This includes all the steps involved in designing a project starting from choosing a title, exploring the information relating to the title, collection of primary and secondary data, analysing the data, presentation of the project and using various statistical tools and their interpretation and conclusion.

Latest Question Paper Design

Theory: 80 Marks + Project: 20 Marks **Duration: 3 hrs.**

S. No.	Typology of Questions	Very Short Answer MCQ 1 Mark	Short Answer I 3 Marks	Short Answer II 4 Marks	Long Answer 6 Marks	Marks	%
1.	**Remembering- (Knowledge based** Simple recall questions, to know meaning of specific facts, terms, concepts, principles, or theories; identify, information)	2	–	2	2	22	27
2.	**Understanding- (Comprehension–**to be familiar with meaning and to understand conceptually, interpret, compare, contrast, explain, paraphrase, or interpret information)	2	1	2	1	19	24
3.	**Application** (Use abstract information in concrete situation, to apply knowledge to new situations; Use given content to interpret a situation, provide an example, or solve a problem)	2	1	1	1	15	19
4.	**Higher Order Thinking Skills (Analysis & Synthesis–** Classify, compare, contrast, or differentiate between different pieces of information; Organize and/or integrate unique pieces of information from a variety of sources)	1	1	1	1	14	17
5.	**Evaluation and Multi- Disciplinary–** (Appraise, judge, and/or justify the value or worth of a decision or outcome, or to predict outcomes based on values)	1	1	–	1	10	13
	Total	8 × 1 = 8	4 × 3 = 12	6 × 4 = 24	6 × 6 = 36	Theory 80 + 20 Project = 100 marks	100

Note: There will be **Internal Choice** in questions of 3 marks, 4 marks and 6 marks in both sections (A and B). (Total 3 internal choices in section A and total 3 internal choices in section B.)

Contents

Introductory Microeconomics

UNIT 1 : Introduction

1. Introduction to Economics 1.1–1.27
- Value Based and Higher Order Thinking Skills (HOTS) Questions (with Answers) 1.28–1.31
- NCERT Textual Questions with Answers 1.32–1.34

UNIT 2 : Consumer's Equilibrium and Demand

2. Consumer's Equilibrium 2.1–2.28
3. Demand 3.1–3.24
4. Elasticity of Demand 4.1–4.21
- Value Based and Higher Order Thinking Skills (HOTS) Questions (with Answers) ..... 4.22 –4.25
- NCERT Textual Questions with Answers 4.26–4.30

UNIT 3 : Producer Behaviour and Supply

5. Production Function 5.1–5.18
6. Cost 6.1–6.24
7. Revenue 7.1–7.14
8. Producer's Equilibrium 8.1–8.14
9. Supply and Elasticity of Supply 9.1–9.26
- Value Based and Higher Order Thinking Skills (HOTS) Questions (with Answers) 9.27–9.31
- NCERT Textual Questions with Answers ..... 9.32 –9.46

UNIT 4 : Forms of Market and Price Determination Under Perfect Competition with Simple Applications

10. Forms of Market 10.1–10.16
11. Determination of Market Equilibrium and Effects of Shifts in Demand and Supply Curves 11.1–11.14
12. Simple Applications of Demand and Supply 12.1–12.3
- Value Based and Higher Order Thinking Skills (HOTS) Questions (with Answers) 12.4–12.8
- NCERT Textual Questions with Answers 12.9–12.22
- **PRACTICE PAPERS** PP.1–PP.14
- **PROJECT WORK** P.1–P.52

Dedicated to the
Memory of
my dear Parents

UNIT–1

Introduction

This Unit Contains

1. Introduction to Economics

Introduction to Economics

1

Chapter Scheme

1.1 What Economics is All About?
1.2 Microeconomics and Macroeconomics
- 1.2.1 Subject-matter of Economics
- 1.2.2 Microeconomics—Meaning, Subject-matter, Importance and Limitations
- 1.2.3 Macroeconomics—Meaning, Subject-matter, Importance and Limitations
- 1.2.4 Interdependence of Micro and Macro Economics

1.3 Positive and Normative Economics
- 1.3.1 Economics as a Positive Science
- 1.3.2 Economics as a Normative Science
- 1.3.3 Interdependence of Positive and Normative Science

1.4 Economic Problems of an Economy
- 1.4.1 Economy: Meaning
- 1.4.2 Meaning of Economic Problems
- 1.4.3 Causes of Economic Problems
- 1.4.4 Economic Problems of an Economy

1.5 Production Possibility Curve (PPC)
- 1.5.1 Production Possibility Set and Curve
- 1.5.2 Assumptions
- 1.5.3 Production Possibility Schedule and Curve
- 1.5.4 Features of Production Possibility Curve
- 1.5.5 Shifts in Production Possibility Curve

1.6 Opportunity Cost
1.7 Production Possibility Curve and Economic Problems
- 1.7.1 Allocation of Resources—What to Produce and How much to Produce?
- 1.7.2 Full Utilisation of Resources
- 1.7.3 Economic Efficiency
- 1.7.4 Economic Growth

- **Points to Remember**
- **Test Your Knowledge**
- **Answers to MCQs and Short Answer Questions**

1.1 WHAT ECONOMICS IS ALL ABOUT?

The science of economics was born with the publication of Adam Smith's *An Inquiry into the Nature and Causes of Wealth of Nations* in the year 1776. Adam Smith is known as the father of Economics. At its birth, the name of economics was 'Political Economy'.

Towards the end of the 19th century there was a definite change from use of word 'Political Economy' to 'Economics'.

The word 'Economics' was derived from two Greek words *oikou* (a house) and *nomos* (to manage). Thus, the word economics was used to mean home management with limited funds available in the most economical manner possible.

Lionel Robbins defines economics as a science of scarcity. Prof. Robbins in his book *Nature and Significance of Economic Science* states, "Economics is the science which studies human behaviour as a relationship between ends and scarce means which have alternative uses".

Paul A. Samuelson defines economics as "the study of how men and society choose, with

or without the use of money, to employ scarce productive resources which could have alternative uses, to produce various commodities over time and distribute them for consumption now and in future among various people and groups of society."This definition emphasises growth over time. It is modern and wider in scope. The definition takes into account consumption, production, distribution and exchange ofgoods. Hence, it is **most satisfactory** definition of economics. This definition has been accepted universally.

1.2 MICROECONOMICS AND MACROECONOMICS

1.2.1 Subject-matter of Economics

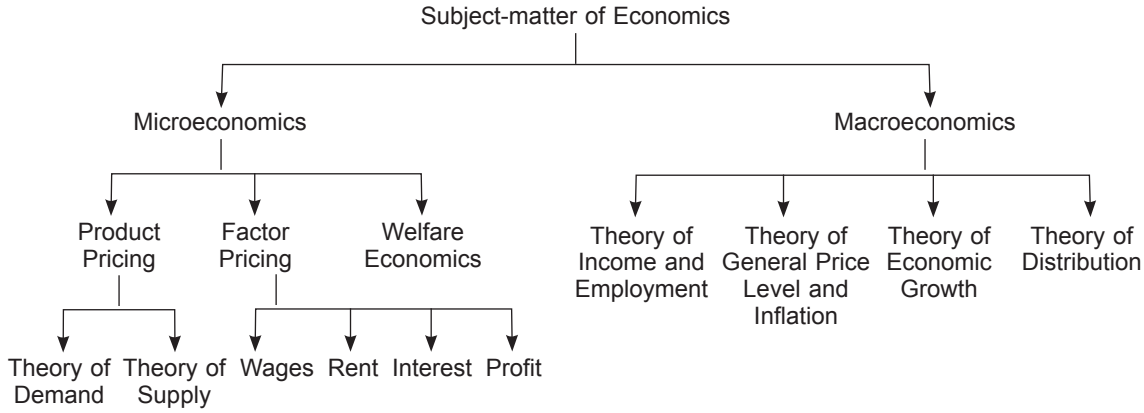

Fig. 1.1 Subject-matter of Economics

Before 1930, there was only one 'economics'. Ragnar Frisch coined the words 'micro' and 'macro' in 1933 to denote the two branches of economic theory, namely, microeconomics and macroeconomics.

1.2.2 Microeconomics

Meaning and Subject-matter of Microeconomics

The word 'Micro' is derived from the Greek word *mikros* meaning small. *Microeconomics deals with small segments of the society.* **Microeconomics is defined as the study of behaviour of individual decision-making units, such as consumers, resource owners and firms.** It is also known as **Price Theory** since its major subject-matter deals with the determination of price of commodities and factors.

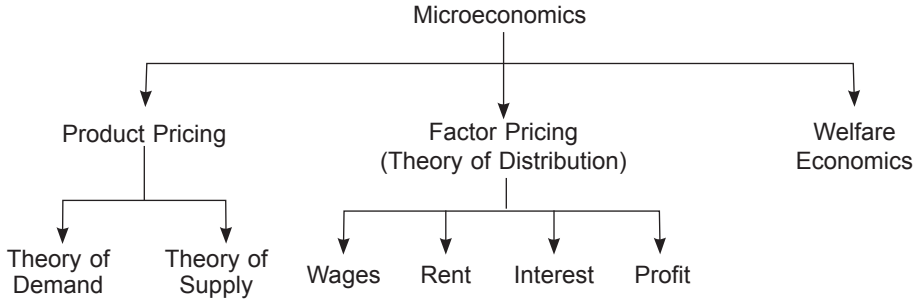

Fig. 1.2 Subject-matter of Microeconomics

Importance of Microeconomics

Microeconomics has both theoretical and practical importance. **It solves the three central problems of an economy, *i.e.*, what, how and for whom to produce.** Subject-matter of microeconomics is vast and includes the following topics as shown in Fig. 1.2.

Microeconomics has both theoretical and practical importance. It is clear from the following points:

1. Microeconomics helps in formulating economic policies which enhance productive efficiency and results in greater social welfare.
2. Microeconomics explains the working of a capitalist economy where individual units (*i.e.*, producers and consumers) are free to take their own decision.
3. Microeconomics describes how, in a free enterprise economy, individual units attain equilibrium position.
4. It helps the government in formulating correct price policies.
5. It helps in efficient employment of resources by the entrepreneurs.
6. It helps business economist to make conditional predictions and business forecasts.
7. It is used to explain gains from trade, disequilibrium in the balance of payment position and determination of international exchange rate.

Limitations of Microeconomics

Microeconomics fails to explain the functioning of an economy as a whole. It cannot explain unemployment, poverty, illiteracy and other problems prevailing in the country.

1.2.3 Macroeconomics

Meaning and Subject-matter of Macroeconomics

The word 'Macro' is derived from the Greek word *makros* meaning large. Macroeconomics deals with aggregative economics. **Macroeconomics is defined as the study of overall economic phenomena, such as problem of full employment, *GNP*, savings, investment, aggregate consumption, aggregate investment, economic growth,** *etc*. It is also known as **Theory of Income and Employment** since its major subject-matter deals with the determination of income and employment.

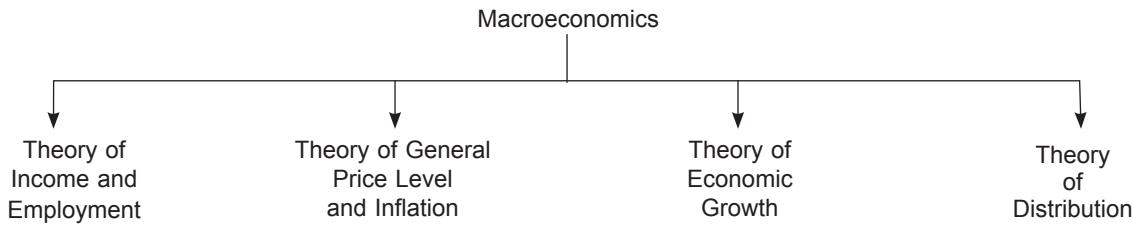

Fig. 1.3 Subject-matter of Macroeconomics

Importance of Macroeconomics

The study of macroeconomics is used to solve many problems of an economy like, monetary problems, economic fluctuations, general unemployment, inflation, disequilibrium in the balance of payment position, *etc*. The scope or subject-matter of macroeconomics includes the following topics as shown in Fig. 1.3.

Macroeconomics has emerged as the most challenging branch of economics. In the words of Samuelson, "... no area of economics is today more vital and controversial than macroeconomics."

The importance of macroeconomics on theoretical and practical reasons is clear from the following points:

1. It gives an overall view of the growing complexities of an economic system. It provides powerful tools to explain the working of the complex economic systems.
2. It provides the basic and logical framework for formulating appropriate macroeconomic policies (*e.g.*, for inflation, poverty, unemployment, etc.) to direct and regulate economy towards desirable goals.
3. It helps in analysing the reasons for economic fluctuations and provide remedies.

Limitations of Macroeconomics

Some of the major limitations of macroeconomics are:

(*i*) Macroeconomics ignores structural changes in an individual unit of the aggregate. The conclusions drawn on the basis of aggregate variables may be misleading.

(*ii*) As Hicks puts it, "most of *macro* magnitudes which figure so largely in economic discussions are subject to errors and ambiguities."

1.2.4 Interdependence of Microeconomics and Macroeconomics

Table 1.1 summarises the difference between microeconomics and macroeconomics.

Table 1.1 **Difference between Microeconomics and Macroeconomics**

Basis	Microeconomics	Macroeconomics
1. Definition	**1.** Microeconomics is that part of economic theory which studies the behaviour of individual units of an economy.	**1.** Macroeconomics is that part of economic theory which studies the behaviour of aggregates of the economy as a whole.
2. Tools of Analysis	**2.** Demand and Supply.	**2.** Aggregate Demand and Aggregate Supply.
3. Main Objective	**3.** It aims to determine price of a commodity or factors of production.	**3.** It aims to determine income and employment level of the economy.
4. Basic Assumptions	**4.** It assumes all the macro variables to be constant, *i.e.*, it assumes that national income, consumption, saving, etc. are constant.	**4.** It assumes that all the micro variables, like decisions of households and firms, prices of individual products, etc. are constant.
5. Other Name	**5.** It is also know as 'Price Theory'.	**5.** It is also known as 'Income and Employment Theory'.

6. Examples	**6.** Individual Demand, Firm's Output.	**6.** National Income, National Output.

It is difficult to demarcate or differentiate between micro and macro economics. **What is macro from an economy's point is micro in the context of the world.** It is difficult to say which is more important. Both have their own significance. According to Prof. Samuelson, knowledge of both is absolutely vital and there is no competition between macro and micro economics. **Both are complementary and should be fully utilised for proper understanding of an economy.**

1.3 POSITIVE OR A NORMATIVE SCIENCE

1.3.1 Economics as a Positive Science

Positive economics deals with what is or how an economics problem facing a society is actually solved. **Robbins** held that economics was purely a positive science. According to him, economics should be **neutral** or **silent** between ends, *i.e.*, there should be no desire to learn about ethics of economic decisions.

In other words, in positive economics we study human decisions as ***facts which*** can be ***verified with actual data***. *Examples* of positive economics are:

(*a*) India is an overpopulated country.
(*b*) A fall in the price of a good leads to a rise in its quantity demanded.
(*c*) Prices have been rising in India.
(*d*) Minimum Wage Law increases unemployment.
(*e*) A profit maximising firm will set its price where marginal revenue is equal to marginal cost.
(*f*) Air is a mixture of gases.
(*g*) Increase in real per capita income increases the standard of living of people.

1.3.2 Economics as a Normative Science

Normative economics deals with what ***ought to be*** or **how** an economic problem ***should be solved***. **Alfred Marshall** and **Pigou** have considered the normative aspect of economics. They maintain that economics is a normative science as it prescribes that course of action which is desirable and necessary to achieve social goals.

In other words, in normative economics there is no reservation on passing value judgement on moral rightness or wrongness of things. Normative economics gives prescriptive statements. *Examples* of normative economics are:

(*a*) Government *should* guarantee a minimum wage for every worker.
(*b*) Government *should* stop Minimum Support Price to the farmers.
(*c*) India *should* not take loans from foreign countries.
(*d*) India *should* spend more money on defence.

(*e*) Rich people *should* be taxed more.

(*f*) Free education *should* be given to the poor.

Tabe 1.2 summarises the differences between positive and normative economics.

Table 1.2 **Difference between Positive and Normative Economics**

Positive Economics	Normative Economics
1. It expresses what is. 2. It is based on cause and effect of facts. 3. It deals with actual or realistic situation. 4. It can be verified with actual data. 5. In this value judgements are not given. It is neutral between ends. 6. It deals with how an economic problem is solved. 7. Economists of positive school are Adam Smith and his followers. 8. Observe these examples: (*a*) What determines the price rise? (*b*) Government has adopted policies to reduce unemployment. (*c*) The rate of inflation in India is 6 per cent. (*d*) Chemistry.	1. It expresses what should be. 2. It is based on ethics. 3. It deals with idealistic situation. 4. It cannot be verified with actual data. 5. In this value judgements are given. 6. It deals with how an economic problem should be solved. 7. Economists of normative school are Marshall, Pigou, Hicks, Kaldor Scitovsky. 8. Compare these examples: (*a*) What is a fair price rise? (*b*) Unemployment is worse than inflation. (*c*) The rate of inflation should not be more than 6 per cent. (*d*) Ethics.

1.3.3 Interdependence of Positive and Normative Science

In reality, economics has developed along both positive and normative lines. Both these aspects have grown inseparably. *The role of an economist is not only to explain and explore* (*i.e.*, positive aspect) but *also to admire and condemn* (*i.e.*, negative aspect.) This role of an economist is essential for a healthy and rapid growth of an economy. *Examples* of statements which contain both positive and normative economics are:

(*a*) A rise in the price of a good leads to a fall in its quantity demanded; therefore, Government should check rise in prices.

(*b*) Rent Control Act provides accommodation to the needy people; therefore, the Act should be honestly implemented.

(*c*) Indian economy is a developing economy, the Government *should* make it developed through correct planning.

In the above three *examples,* the first part of the statement is positive giving facts and the second part is normative based on value judgements.

1.4 ECONOMIC PROBLEMS OF AN ECONOMY

1.4.1 Economy: Meaning

An economy is a system in which people earn their living by performing different economic activities like production, consumption and investment. In other words, an economy refers to the whole collection of production units in an area (geographical area

or political boundary) of a country by which people get their living.

An economy is classified into market economy and planned economy. These economies can be subdivided into closed economy and open economy.

1.4.2 Meaning of Economic Problems

Economic problem is the problem of choice. The problem of choice has to be faced by every economy of the world, whether developed or developing. Human beings have wants which are unlimited. When these wants get satisfied, new wants crop up. Human wants multiply at a fast rate. The economic resources to satisfy these unlimited wants are limited.

In other words, resources or **factors of production** (they are defined as goods and services needed to carry out production *i.e.*, land, labour, capital and entrepreneurship) are scarce. **They are available in limited quantities in relation to the demand.** Resources are not only scarce but they also have **alternative uses.** All this necessitates a choice between which goods and services to produce first. The economy comprising of individuals, business firms, and societies must make this choice.

According to Prof. Robbins, **"the economic problem is the problem of choice or the problem of economising, *i.e.*, it is the problem of fuller and efficient utilisation of the limited resources to satisfy maximum number of wants.** The scarcity of resources creates this situation." If an economy employs more resources to produce good *X*, then it will have to forego the production of good *Y*. Hence, economy has to choose which of the two goods *X* or *Y* will give more satisfaction. An economy can produce both wheat and rice on the same plot of land. The decision to produce wheat is an outcome of choice.

1.4.3 Causes of Economic Problems

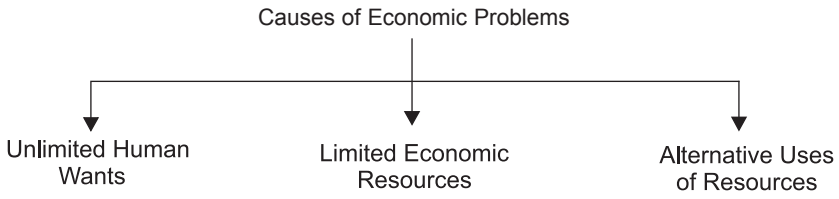

Fig. 1.4 Causes of Economic Problems

The three main causes of economic problems are:

1. **Human Wants are Unlimited.** Human beings have wants which are unlimited. Human want to consume more of better goods and services has always been increasing. **For example,** the housing need has risen from a small house to a luxury house, the need for means of transportation has gone up from scooters to cars, etc.

   Human wants are endless. They keep on increasing with rise in people's ability to satisfy them. They are attributed to (*i*) people's desire to raise their standard of living,

comforts and efficiency; (*ii*) human tendency to accumulate things beyond their present need, (*iii*) multiplicative nature of some wants e.g. buying a car creates want for many other things - petrol, driver, car parking place, safety locks, spare parts, insurance, etc. (*iv*) basic needs for food, water and clothing, (*v*) influence of advertisements in modern times create new kinds of wants and demonstration effect. Due to these reasons human wants continue to increase endlessly.

While some wants have to be satisfied as and when they arise such as food, clothes, shelter, water, etc., some can be postponed e.g. purchase of a luxury car. The priority of wants varies from person to person and from time to time for the same person. Therefore, the question arises as to 'which want to satisfy first' and 'which the last'. Thus, consumers have to make the choice as to 'what to consume' and 'how much to consume'.

2. **Resources are Limited.** Scarcity of resources is the root cause of all economic problems. All resources that are available to the people at any point of time for satisfying their wants are scarce and limited. Conceptually, anything which is available and can be used to satisfy human wants and desire is a resource. In economics, however, resources that are available to individuals, households, firms and society at any point of time are traditionally natural resources (land). Human resources (labour), capital resources (like machine, building, etc.) and entrepreneurship are scarce. Resource scarcity is a relative term. It implies that resources are scarce in relation to the demand for resources. The scarcity of resources is the mother of all economic problems. It forces people to make choices.

3. **Resources have Alternative Uses.** Resources are not only scarce in supply but they have alternative uses. Same resources cannot be used for more than one purpose at a time. **For example**, ₹ 100 can be put in various alternative purposes such as buying petrol, notebook, ice-cream, burger, cold drink, etc. Similarly an area of land can be used for farming or as a playground or for constructing school, college or hospital building or for constructing residential building, etc. But return on the area of a land or utility of putting ₹ 100 in various uses varies according to the use of the concerned resources. Thus, people have to make choice between alternating uses of the resources. If the area of land is put to a particular use, the landlord has to forgo the return expected from its other alternative uses. This is termed as opportunity cost.

   Economics as a social science analyses how people (individuals and the whole society or economy) make their choices between economic goals they want to achieve, between goods and services they want to produce and between alternative uses of their resources which will maximise their gains.

1.4.4 Economic Problems of an Economy

Economic problems are reflected in the form of ***Central*** or ***Basic*** *Problems* of an economy. Any economy—whether market, centrally planned, or mixed—has to face these problems. According to Samuelson, there are three fundamental and interdependent problems in an economic organisation—***what***, ***how*** and ***for whom***—which are grouped under ***allocation of***

resources. Allocation of resources means how much of each resource is devoted to the production of goods and services.

1. Allocation of Resources

(*a*) What Goods to Produce and How Much to Produce?

Due to limited resources, every economy has to decide what goods to produce and in what quantities. If the means were unlimited, then it would lead to a stage of salvation. But the means are limited and the economy must decide the efficient allocation of scarce resources so that both output and output-mix are optimum. **An economy has to make a choice of the wants which are important for the economy as a whole. For example,** if the economy decides to produce more cloth, it is bound to reduce the production of food. The reason is that resources used to produce food and cloth are limited and given. An economy cannot produce more of both food and cloth. Thus, an economy has to decide what goods it would produce on the basis of *availability of technology, cost of production, cost of supplying and demand for the commodity.*

(*b*) How to Produce?

It is the question of choice of technique of production. Since resources are scarce, an inefficient technique of production, which would lead to wastage and high cost, cannot be applied. **A technique of production which would maximise output or minimise cost should be used.** We generally consider two types of techniques of production: labour-intensive and capital-intensive techniques. In labour-intensive technique, more labour and less capital is used. In capital-intensive technique, more capital and less labour is used.

For example, it is always technically possible to produce a given amount of wheat or rice with more of labour and less of capital (*i.e.* with labour intensive technology) or with more of capital and less of labour (*i.e.* with capital intensive technology). The same is true for most commodities. In the case of some commodities however, choices are limited. For example, production of woollen carpets and other items of handicrafts is by nature labour intensive, while production of cars, TV sets, computers, aircrafts, etc., is capital intensive. In most commodities, however, alternative technology may be available. Alternative techniques of production involve varying costs. Therefore, the problem of choice of technology arises. The guiding principle of this problem is to adopt such technique of production which has least cost to produce per unit of the commodity. At macro level the most efficient technique is the one which uses least quantity of scarce resources.

Hence, producers must always produce efficiently by using the most efficient technology. Thus, *every economy has to choose the most efficient technique of producing a commodity.*

(*c*) For Whom to Produce?

This is the question of how to distribute the product among the various sections of the society. National product is the total output generated by the firms. Goods and services are produced in the economy for those who have the ability (*i.e.* capacity) to buy them.

Ability or capacity or purchasing power of people depends on their income. More income means more capacity to buy. The total output ultimately flows to the households in the form of income, *i.e.,* their wages, rent, profits or interest. There are millions of people in a society. Each one cannot get sufficient income to satisfy all his wants. This raises the problem of distribution of national product among different households. Who should get how much is thus the problem? Thus, guiding principle of this problem is output of the economy be distributed among different sections of the society in such a way that all of them get a minimum level of consumption.

1.5 PRODUCTION POSSIBILITY CURVE (PPC)

1.5.1 Production Possibility Set and Curve

Production possibility **set** refers to different possible combinations of two goods that can be produced from a given amount of resources and a given level of technology**.**

Production possibility curve *or* ***frontier*** **(PPF)** *shows the various alternative combinations of goods and services that an economy can produce when the resources are* ***all fully*** *and* ***efficiently*** *employed. PPC shows the obtainable options.*

There is a maximum limit to the amount of goods and services which an economy can produce with the given resources and the state of technology. The resources can be used to produce various alternative goods which are called *production possibilities* and the curve showing the different production possibilities is called production possibility curve.

1.5.2 Assumptions

Assumptions underlying production possibility curve are:

(*a*) Economy produces only two goods, *X* and *Y*. (*Examples* of goods *X* and *Y* can be gun and butter, wheat and sugar cane, cricket bats and tennis rackets or anything else.)

(*b*) Amount of resources available in an economy are given and fixed.

(*c*) Resources are not specific, *i.e.,* they can be shifted from the production of one good to the other good.

(*d*) Resources are fully employed, *i.e.,* there is no wastage of resources. Resources are not lying idle.

(*e*) State of technology in an economy is given and remains unchanged.

(*f*) Resources are **efficiently** employed (efficiency in production means output per unit of an input).

1.5.3 Production Possibility Schedule and Curve

PP schedule refers to tabular presentation of different possible combinations of two goods that an economy can produce with given resources and available technology. Table 1.3, gives a production possibility schedule. It shows that, with given resources, an economy can produce either zero unit of *X* and 21 units of *Y* or 1 of *X* and 20 of *Y* or 2 units of *X* and 18 units of *Y* or 3 units of *X* and 15 units of *Y* or 4 of *X* and 11 of *Y* or 5 of *X* and 6 of *Y* or 6 units of *X* and zero units of *Y*.

Table 1.3 **Production Possibility Schedule**

Production Possibility	Good *X*	Good *Y*
P	0	21
A	1	20
B	2	18
C	3	15
D	4	11
E	5	6
P'	6	0

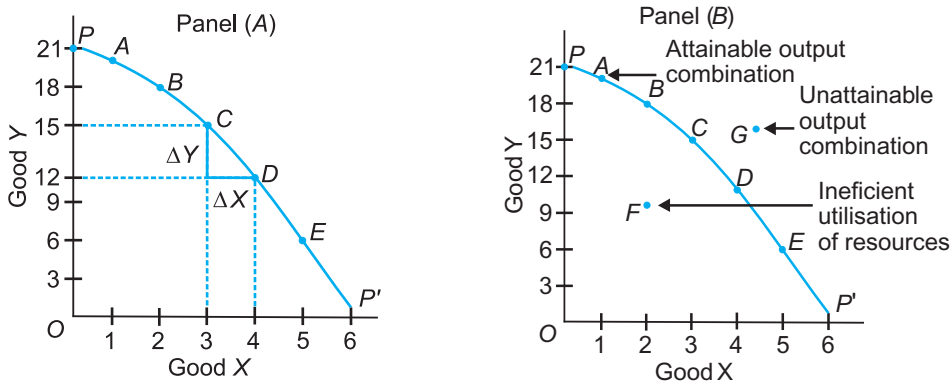

Fig. 1.5 Production possibility curve

Fig. 1.5 illustrates a production possibility curve. Good *X* is shown on the *x*-axis and good *Y* is shown on the *y*-axis. *PP'* is the required production possibility curve. It shows, the maximum amount of good *X* produced, given the amount of the other good. In panel (*A*), each alternative possibility, *i.e.*, (0, 21), (1, 20), (2, 18), (3, 15), etc., are plotted and points *P, A, B, C, D, E* and *P'* are joined by line segments. In panel (*B*), a smooth *PPC* is drawn which is based on the assumption that in reality infinite production possibilities exist.

The economy can either produce *OP* of good *Y* or *OP'* of good *X* or any other combination shown by points *A, B, C, D* or *E*. *All points on the curve are attainable. The problem is that of choice, i.e.,* to choose among the attainable points on the curve. It depends upon tastes and preferences of an individual. This is the basic problem of an economy. Any point inside the curve, such as point *F*, indicates unemployment of resources or inefficient use of resources. Any point outside the curve, such as point *G*, is unattainable given the scarcity of resources. An economy always produces on a *PPC*.

1.5.4 Features of Production Possibility Curve

Two features of production possibility curve are:

(*a*) **PPC slopes downward.** A production possibility curve slopes downward from left to right because under the condition of full employment of resources, production of one good can be increased only after sacrificing production of some quantity of the other good. It is so because resources are scarce. Due to this, production of both goods cannot be increased at the same time. That is why *PPC* slopes downward.

(*b*) **PPC is concave to the origin.** A production possibility curve is concave to the point of origin because of increasing marginal rate of transformation (*MRT*) or increasing marginal opportunity cost (*MOC*). **Slope of *PPC* is defined as the quantity of good *Y* given up in exchange for additional unit of good *X*.**

$$[\text{Slope of Production Possibility Curve}] = \frac{\Delta Y}{\Delta X} = \frac{\text{Amount of Good } Y \text{ lost}}{\text{Amount of Good } X \text{ gained}}$$

$$= MRT \text{ or } [\text{Marginal Opportunity Cost}]$$

Marginal opportunity cost is opportunity cost of good *X* gained in terms of good *Y* given up. It is also called **Marginal Rate of Transformation (*MRT*).**

Concave shape of *PPC* means that slope of *PPC* increase which implies that *MRT* increases. It means that for producing an additional unit of a good, sacrifice of units of other good (*i.e.* opportunity cost) goes on increasing. It is because resources are not equally efficient for the production of both goods. Thus, if resources are transferred from production of one good to another, cost increases *i.e.*, *MRT* or *MOC* increases. It is called **law of increasing opportunity cost**.

1.5.5 Shifts in Production Possibility Curve

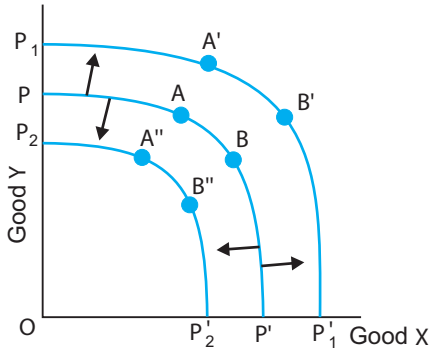

Fig. 1.6 P_1P_1' shows Economic Growth

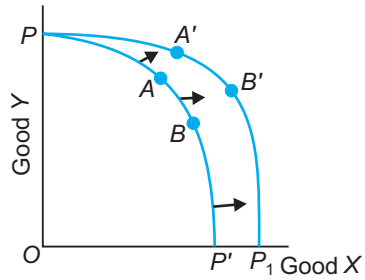

Fig. 1.7 PP_1 shows Economic Growth

With discovery of new stock of resources or an advancement in technology, the productive capacity of an economy increases. The economy can produce more good *X* or more good *Y* or more of both goods. The effect of economic growth on the production possibility curve to a country is illustrated in Fig. 1.5, Fig. 1.6 and Fig. 1.7.

***PPC* will shift to the *right* when:**

(*a*) New stock of resources are discovered.

(*b*) There is an advancement in technology. **For example:** Government policy of 'Make in India'.

Look at this example: When training institutes come up, they provide training which raises efficiency of workers. PPC shifts outside.

***PPC* will shift to the *left* when:**

(*a*) Resources are destroyed because of national calamity like earthquake, fire, war, etc.

For example: When maggi product was destroyed.

(*b*) There is use of outdated technology.

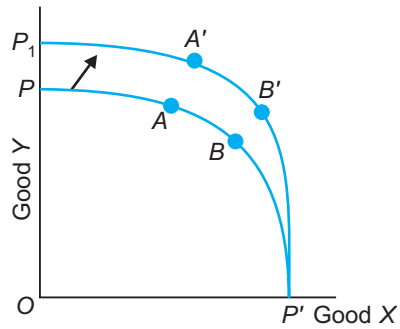

Fig. 1.8 P_1P' shows Economic Growth

In Fig. 1.6, there is an outward shift of the production possibility curve from PP' to P_1P_1' It shows economic growth of an economy. Economic growth has shifted the production possibility curve outwards and made it possible for an economy to **produce more of both the goods.** The economy has **not stagnated** but has developed over a period of time. In a reverse situation, if due to earthquake and floods mass destruction takes place then the country will stagnate. The *PPC* curve will shift inwards as $P_2P'_2$.

In Fig. 1.7, improvement in technology takes place only in one good, good *X*. There is no improvement in the technology of producing good *Y*. Thus, **more of good *X*** can be produced. Production possibility curve PP' expands to PP_1, showing economic growth.

In Fig. 1.8, improvement in technology takes place only in good *Y*. Thus, economy produces **more of good *Y***. Production of good *X* remains the same. Production possibility curve PP' expands outward to P_1P', showing economic growth.

1.6 OPPORTUNITY COST

In economic analysis, the concept of opportunity cost is widely used. **Opportunity cost is defined as the cost of alternative opportunity given up or surrendered.** ***For example,*** on a piece of land both wheat and sugarcane can be grown with the same resources. If wheat is grown then opportunity cost of producing wheat is the quantity of sugarcane given up.

It is clear that question of opportunity cost arises whenever resources have alternative uses. These resources are not always physical resources, they may be monetary resources or time. **For example,** the opportunity cost of spending in a restaurant, may be a book that you could have purchased by spending the same amount. Also, opportunity cost of time devoted to studies, effort or work is the leisure or play that could have been enjoyed. In terms of production possibility curve, the slope of the curve at every point measures the opportunity cost of producing more units of good *X* in terms of good *Y* given up.

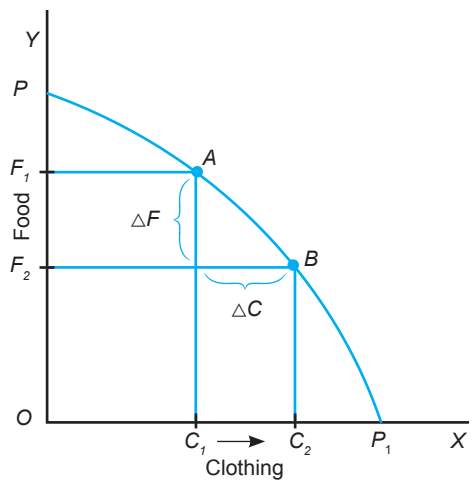

Fig. 1.9 Opportunity Cost

The concept of opportunity cost can be shown with the help of alternative options given by *PPC*.

In Fig 1.9, **movement** along production possibilities frontier, PP_1, shows a decrease in the output of food and increase in output of clothing. For example, movement from point *A* to point *B* shows decrease in food production from F_1 to F_2 ($\triangle F$) and increase in the production of clothing from C_1 to C_2 ($\triangle C$). It implies that $\triangle C$ amount of clothing can be produced only by sacrificing $\triangle F$ amount of production of food. It means that $\triangle F$ amount of food becomes an opportunity cost for $\triangle C$ amount of clothing.

Illustration 1. Suppose you choose Science stream. You had two other options: the Arts stream (*A*) or the Commerce stream (*C*). If you would have chosen (*A*), you would have expected a career offering you ₹ 3 lakhs annually. If you would have chosen (*C*), you would have expected a career giving you ₹ 4 lakhs annually. What is your opportunity cost of choosing the Science stream?

Solution. The opportunity cost of choosing the Science stream is the alternative opportunity given up. There are two alternative opportunities: choosing Arts stream or the Commerce stream. The opportunity cost of choosing Science stream is ₹ 4 lakhs (next best alternative use).

Marginal Opportunity Cost

Production possibility curve is also called **transformation curve** because looking at it, it appears as if one good is being transformed into another. A movement along *PPC* implies that more of good *X* is produced by sacrificing the production of a certain amount of good *Y*.

PPC is also called **opportunity cost curve** because slope of the curve at each and every point measures opportunity cost of one commodity in terms of alternative commodity given up. The rate of this sacrifice is called the **Marginal Opportunity Cost**.

Marginal Rate of Transformation (*MRT*). It is defined as the ratio of number of units of good sacrificed to produce one additional unit of other good. *MRT* measures the slope of *PP* curve. *MRT* = slope of *PPC*. Actually *MRT* is the rate at which the transfer of resources from production of one good to production of other good takes place.

Shape of *PP* curve depends upon the *MRT* or *MOC*. Let us see some numerical illustrations and their respective *PP* curves.

Table 1.4 shows how marginal opportunity cost is calculated in a hypothetical example of two goods *X* and *Y* with their production values.

Table 1.4 **Marginal Opportunity Cost along a *PPC***

Production of Good *X*	Production of Good *Y*	$MRT = \frac{\Delta Y}{\Delta X}$	*MOC*
0	20	—	—
1	19	1*Y* : 1*X*	1
2	17	2*Y* : 1*X*	2
3	14	3*Y* : 1*X*	3
4	10	4*Y* : 1*X*	4
5	5	5*Y* : 1*X*	5

The table shows that, if the production of good *X* increases from 1 unit to 2 units, then two units of good *Y* (19 – 17) have to be foregone. Thus, marginal opportunity cost of good *X* is equal to 2 units of good *Y*. In the same way, marginal opportunity cost for other situations can be worked out. It is clear from the table that marginal opportunity cost increases from 1 to 2, 2 to 3, 3 to 4 and 4 to 5. **It shows the law of increasing marginal opportunity cost. It's economic meaning is that to produce one more unit of good *X*, increasing units of good *Y* have to be sacrificed.**

Illustration 2. An economy produces two goods, T-shirts and Cellphones. The following table summarises its production possibilities. Calculate the marginal opportunity cost of T-shirt at various combinations.

T-shirts (in millions)	Cellphones (in thousands)
0	90,000
1	80,000
2	68,000
3	52,000
4	34,000
5	10,000

Solution.

Marginal Opportunity Cost

T-shirts (in millions) (T)	Cellphones (in thousands) (C)	Marginal Opportunity Cost of T-shirts (in Cellphones) = MRT $\frac{\Delta \text{ in good given up}}{\Delta \text{ in good gained}} = \frac{\Delta \text{ in Cellphones}}{\Delta \text{ in T-shirts}}$
0	90,000	—
1	80,000	10,000 C : 1T
2	68,000	12,000 C : 1T
3	52,000	16,000 C : 1T
4	34,000	18,000 C : 1T
5	10,000	24,000 C : 1T

Illustration 3. A country produces two goods: green chilly and sugar. Its production possibilities are shown in the following table. Plot the *PPC* on a graph paper and verify that it is concave to the origin. What is the pattern in the table that give rise to the concave shape of the *PPC*?

Possibilities	Green Chilli (Units)	Sugar (kg)
A	22	0
B	16	1
C	11	2
D	7	3
E	4	4
F	2	5
G	1	6

Solution. Marginal opportunity cost = $\frac{\text{Amt. of Green Chilli given up}}{\text{Amt. of Sugar gained}}$ = MRT

MRT or Marginal Opportunity Cost along the *PPC*

Sugar (X)	Green Chilli (Y)	Marginal opportunity cost of sugar (in green chilli) = $\frac{\Delta \text{ in green chilli}}{\Delta \text{ in sugar}}$ = MRT
0	22	—
1	16	$6Y : 1X$
2	11	$5Y : 1X$
3	7	$4Y : 1X$
4	4	$3Y : 1X$
5	2	$2Y : 1X$
6	1	$1Y : 1X$

Plot the good sacrificed on the y-axis and the good gained on the *x*-axis.

ABCDEF in fig. 1.10, is the production possibility curve. It is concave to the origin. It is concave to origin because marginal opportunity cost is increasing, *i.e.*, slope of *PPC* is increasing.

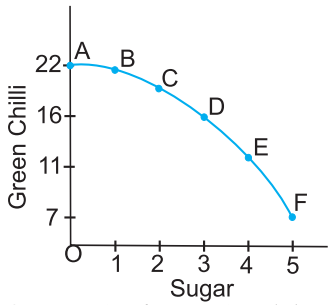

Fig. 1.10 Production Possibility Curve

Important Note:

Increasing slope means that *PPC* is concave to the origin.

On a concave production possibility curve, opportunity cost of producing more units of good *X* in terms of good *Y* given up will always increase. In other words, as one more unit of good *X* is produced then greater quantity of good *Y* has to be sacrificed. If marginal opportunity cost or *MRT* values were **decreasing**, *PPC* will be **convex**. If marginal opportunity cost or *MRT* values were **constant**, then *PPC* will be a **straight downward sloping line**. It is shown in the Fig. 1.11.

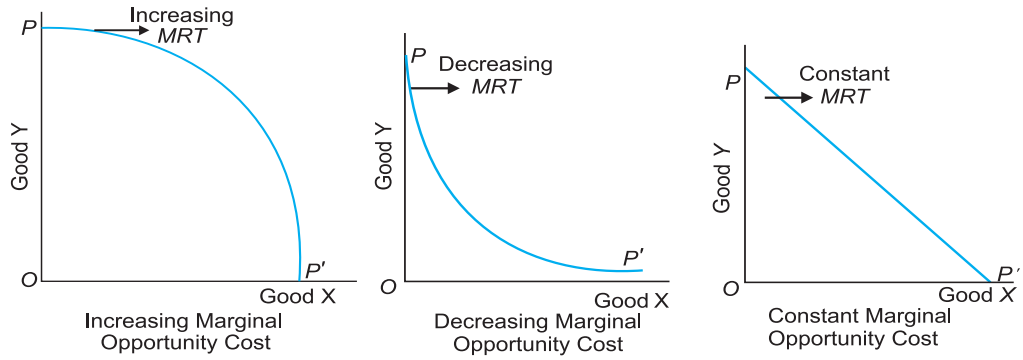

Fig. 1.11 Shape of *PPC* with Different Marginal Opportunity Costs

Illustration 4. An economy produces two goods *X* and *Y*. Its production possibilities are given in the following table. Plot *PPC* and calculate marginal opportunity cost of good *Y*.

Production Possibility	Good *Y*	Good *X*
A	30	0
B	25	1
C	20	2
D	15	3
E	10	4
F	5	5
G	0	6

Solution. Marginal opportunity cost = $\dfrac{\text{Amt. of good } Y \text{ given up}}{\text{Amt. of good } X \text{ gained}}$

Marginal Opportunity Cost

Good *Y*	Good *X*	MRT or Marginal opportunity cost = $\dfrac{\Delta Y}{\Delta X}$
30	0	—
25	1	$5Y : 1X$
20	2	$5Y : 1X$
15	3	$5Y : 1X$
10	4	$5Y : 1X$
5	5	$5Y : 1X$
0	6	$5Y : 1X$

Illustration 5. Suppose you have to practice question answers for two subjects: Mathematics and Social Science. You have 8 hours to study. You are very good at answering multiple choice questions in mathematics: 20 questions per hour, while you are not that good in answering such questions in social science: 12 questions per hour. Derive your production possibility schedule and plot it.

Solution.

Production Possibility Schedule

Mathematics Questions Practised	Social Science Questions Practised
0 Questions	12 Questions × 8 Hours = 96 Questions
20 Questions	12 Questions × 7 Hours = 84 Questions
40 Questions	12 Questions × 6 Hours = 72 Questions
60 Questions	12 Questions × 5 Hours = 60 Questions
80 Questions	12 Questions × 4 Hours = 48 Questions
100 Questions	12 Questions × 3 Hours = 36 Questions
120 Questions	12 Questions × 2 Hours = 24 Questions
140 Questions	12 Questions × 1 Hours = 12 Questions
160 Questions	12 Questions × 0 Hours = 0 Questions

Illustration 6. Suppose a student has four hours in which he can either study or play tennis. What is the opportunity cost of studying?

Solution. Opportunity cost of studying is tennis not played.

Illustration 7. An individual has ₹ 164. With this he can eat in a restaurant or buy his favourite book. He buys his favourite book for ₹ 164. What is the opportunity cost of buying the book?

Solution. Opportunity cost of buying book is food not eaten in the restaurant.

1.7 PRODUCTION POSSIBILITY CURVE AND ECONOMIC PROBLEMS

Basically, **production possibility curve can be effectively used to explain the economic problems of 'what to produce'**. Central problems solved by this curve are:

1. Allocation of Resources—What to Produce and How Much to Produce
2. Full Utilisation of Resources
3. Economic Efficiency
4. Economic Growth

1.7.1 Allocation of Resources—What to Produce and How Much to Produce?

What to Produce ?

All points on the production possibility curve, *PP′* shows what to produce and how much to produce. All points on the curve are efficient and attainable. *For example,* if the economy chooses point *B* as the production combination (Fig. 1.4), then 2 units of good *X* and 18 units of good *Y* can be produced. On the other hand, if the economy is operating at point *C*, then 3 units of good *X* and 15 units of good *Y* are produced. Thus, depending upon the nation's policy it can *choose any point on the curve,* which will solve the problem of what to produce and how much to produce.

How to Produce ?

It relates to technique to be used in production. The problem is to choose that technique of production which will maximise production or minimise cost. Only efficient technology should be chosen. All points on the production possibility curve imply that the most efficient technology is employed.

For Whom to Produce ?

Production possibility curve fails to explain how distribution of national product takes place. Each point on the curve shows the amount of the two goods produced by an economy. It has to be analysed which section of the society is demanding which good. If the rich sections of the society are getting more goods then it shows unequal distribution of income and wealth in an economy. If poor people are getting more goods then it implies more equitable distribution of income.

1.7.2 Full Utilisation of Resources

This problem is solved by all points on the production possibility curve.Each point on the curve *PP'* shows full utilisation of resources. Any point inside the curve like point *F* shows that resources are unemployed or underutilised or are lying idle. In other words, resources are not being used efficiently. By increasing the use of resources, production can be increased. *Example*, in India, most of machines and plants are underutilised. Another example is: underutilisation of people who are willing to work. Massive unemployment prevailing in India will lead to a point inside *PPC*. This will be true because *PPC* is drawn on the assumption that resources are fully employed. When there is massive unemployment it will reduce production possibilities and lead to a point inside *PPC* showing under utilisation of resources.

1.7.3 Economic Efficiency

All points on the production possibility curve *PP'* are economically efficient in production. The aim of an economy, which wants to be economically efficient, is to be on the production possibility curve. Any point beyond the boundary of the curve is unattainable.

1.7.4 Economic Growth

With discovery of new stock of resources or an advancement in technology, the productive capacity of an economy increases. The economy can produce more good *X* or more good *Y* or more of both goods.

A summary of economic problems solved by a production possibility curve is given in Table 1.5. ***PPC* illustrates three concepts, namely scarcity, choice and opportunity cost.**

Table 1.5 **Economic Problems Solved by a *PPC***

S. No.	Economic Problems	Which points on *PPC* solve the problem?
1.	Allocation of resources: — what to produce and how much to produce. — how to produce.	All points on the *PPC*.
2.	Full utilisation of resources.	All points on the *PPC*.
3.	Economic efficiency.	All points on *PPC*.
4.	Economic growth.	All points on a higher *PPC*.

Points to Remember

What Economics is All About?

1. The origin of economics can be traced to Adam Smith's book *An Inquiry into the Nature and Causes of Wealth of Nations* published in the year 1776.
2. Economics was used to mean home management with limited funds available in the most economical manner possible.
3. Economics has been defined in many different ways:
   (*a*) Robbins emphasises that economics is a study of human behaviour, where there is a relationship between ends and scarce means and that the scarce means have alternative uses.
   (*b*) Samuelson's definition of economics is most comprehensive, relevant and accepted. The definition includes both the aspects of economics, *i.e.*, distribution of limited resources and problem of economic development.

Microeconomics and Macroeconomics

1. Microeconomics deals with behaviour of individual decision-making units such as consumers, resource owners, etc. It is also called *Price Theory*.
2. Macroeconomics deals with aggregates such as national income, aggregate consumption, etc. It is also called *Theory of Income and Employment*.
3. Both micro and macro economics are complementary and should be fully utilised for proper understanding of an economy.

A positive or a Normative Science

Economics is a science having both positive and normative sides. The role of an economist is not only to explain and explore but also to admire and condemn. This role of an economist is essential for healthy and rapid growth of an economy. Positive economics deals with what is, and normative economics deals with what ought to be. Positive economics deals with facts and normative economics deals with ethics.

Economic Problems of an Economy

1. Basic economic problem is the problem of choice which is created by the scarcity of resources. It is also called problem of economising the resources, *i.e.*, the problem of fuller and efficient utilisation of the limited resources to satisfy maximum number of wants.
2. Main causes of central problems are unlimited human wants, limited economic resources and alternative uses of resources.
3. Resources or factors of production can be natural like (land, air), human (*i.e.,* labour), capital (like machines, building) and entrepreneurial (*i.e.*, a person who bears risk).
4. Economic problems facing every economy are:

   Allocation of resources

   (*i*) What to produce and how much to produce?

   (*ii*) How to produce?

   (*iii*) For whom to produce?

Production Possibility Curve and Opportunity Cost

1. It is a useful device to graphically explain the central problems of an economy. It indicates the various combinations of goods and services which can be produced by full and efficient utilisation of all resources of an economy.
2. It is downward sloping concave to the origin curve.
3. Slope of *PPC* is called *MRT* or Marginal Opportunity Cost. Slope of *PPC* is increasing showing that if a country wants to produce more of good *X* it has to give up increasing number of units of good *Y*. It is called law of increasing marginal opportunity cost.
4. Any point inside the curve shows inefficent utilisation of resources and any point outside the curve is unattainable because of scarcity of resources.
5. Opportunity cost is the cost of alternative opportunity given up. Production possibility curve is called opportunity cost curve because slope of the curve at every point measures opportunity cost of good *X* in terms of good *Y* given up. On a convex *PPC*, marginal opportunity cost values are decreasing as *MRT* is decreasing. On a straight downward sloping *PPC*, *MRT* is constant.

Production Possibility Curve and Economic Problems

The production possibility curve solves five problems—what and how much to produce, how to produce, full utilisation of resources, economic efficiency and economic growth. All points on the curve solve the problems of what and how much to produce, how to produce, full employment of resources and economic efficiency. If the production possibility curve shifts outwards, it implies economic growth due to more production. Production possibility curve is unable to solve the economic problem of 'for whom to produce'.

Test Your Knowledge

Very Short Answer Type Questions (*1 Mark*)

1. What is economics?
2. Define central problems of an economy.
3. Which branch of economics deals with the problems of economic growth, economic efficiency and full utilisation of resources?
4. Define production possibility curve. (*AI 2012*)
5. What is opportunity cost? (*Delhi 2012, Foreign 2013*)
6. What does a leftward shift of production possibility curve indicate?
7. Define microeconomics. (*AI 2012*; *Delhi 2012; Foreign 2011*)
8. Define macroeconomics. (*AI 2011; Foreign 2012*)
9. Give one point of difference between micro and macro economics.
10. A teacher can do three job—teaching, tuition work and writing books. He gets ₹ 1 lakh from teaching, ₹ 1.5 lakh from tuition work and ₹ 3 lakh from royalty of books. He is presently writing books. What is the opportunity cost of writing books?
11. Define an economy. (*AI 2011*; *Delhi 2012*)

*12. Unemployment is reduced due to the measures taken by the government. State its economic value in the context of production possibilities frontier. (*Delhi 2014*)

*13. The government has started promoting foreign capital. What is its economic value in the context of production possibilities frontier? (*AI 2014*)

*14. Large number of technical training institutions have been started by the government. State its economic value in the context of production possibilities frontier. (*Foreign 2014*)

Multiple Choice Questions

1. Who wrote 'Nature and Causes of Wealth of Nations'?
   (*a*) Adam Smith (*b*) Alfred Marshall
   (*c*) Samuelson (*d*) Robbins
2. Price theory deals with:
   (*a*) Product pricing (*b*) Factor pricing
   (*c*) Welfare economics (*d*) All of the above
3. Macro economics deals with:
   (*a*) Theory of distribution (*b*) Theory of income and employment
   (*c*) theory of economic growth (*d*) All of the above
4. Economic problem arises because:
   (*a*) Wants are unlimited (*b*) Resources are scarce
   (*c*) Alternative uses of resources exist (*d*) All of the above

*Please see the answer at the end of exercises.

5. Central problem of an economy can be:
(*a*) What goods to produce and how much to produce
(*b*) How to produce
(*c*) For whom to produce
(*d*) All of the above

6. Theory of distribution studies the problem of:
(*a*) What goods to produce and how much to produce
(*b*) How to produce
(*c*) For whom to produce
(*d*) All of the above

7. Theory of production studies the problem of
(*a*) What goods to produce and how much to produce
(*b*) How to produce
(*c*) For whom to produce
(*d*) All of the above

8. Price theory studies the problem of:
(*a*) What goods to produce and how much to produce
(*b*) How to produce
(*c*) For whom to produce
(*d*) All of the above

9. Production possibility curve (PPC) is defined as different combination of goods and services that can be produced by whom when the resources are fully employed?
(*a*) Firm (*b*) Industry
(*c*) Economy (*d*) All of the above

10. Assumption of PPC is/are:
(*a*) There are only two goods (*b*) Resources are not specific
(*c*) Resources are fully employed (*d*) All of the above

11. Shape of PPC is:
(*a*) Downward slopping concave to the origin
(*b*) Downward sloping convex to the origin
(*c*) Downward sloping straight line to the origin
(*d*) All of the above

12. Smooth PPC is based on the assumption that:
(*a*) Infinite production possibilities exist
(*b*) Limited production possibilities exist
(*c*) Two production possibilities exist
(*d*) None of the above

13. PPC is also called:
(*a*) Opportunity cost curve (*b*) Transformation curve
(*c*) Production possibility frontier (*d*) All of the above

14. If production of good X rises by 1 unit and that of good Y falls from 15 to 12.5 units then, marginal opportunity cost of X is:
(*a*) 27.5 (*b*) 2.5
(*c*) 15 (*d*) 12.5

15. PPC can effectively explain the central problem of:
(*a*) What to produce (*b*) How to produce
(*c*) Economic growth (*d*) All of the above

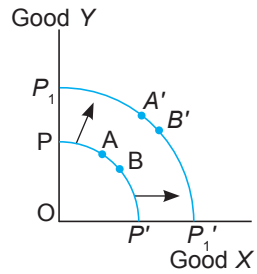

16. PP′ shifts rightwards to P_1P_1'. It shows:
(*a*) Improvement in technology in good X
(*b*) Improvement in technology in good Y
(*c*) Improvement in technology in both good X and good Y
(*d*) Stagnation

17. If earthquake takes place, then what will happen to PPC?
(*a*) Shifts inward (*b*) Remains same
(*c*) Shifts outward (*d*) All of the above

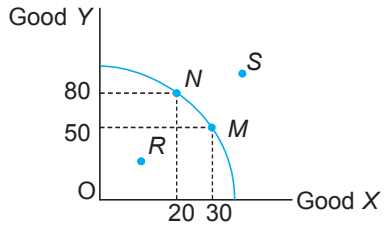

Use the figure below to answer Questions 18-21

18. Trade off is shown by:
(*a*) Point N to M (*b*) Point R to N
(*c*) Point N to S (*d*) Point R to S

19. Which point shows under utilisation of resources?
(*a*) Point N (*b*) Point M
(*c*) Point R (*d*) Point S

20. Which point is not attainable?
(*a*) Point N (*b*) Point M
(*c*) Point R (*d*) Point S

21. Slope of PPC between point N and M is:
(*a*) 3 (*b*) 20
(*c*) 2.5 (*d*) 3.5

22. If PPC shifts to the left, it means:
(*a*) Resources are destroyed (*b*) More unemployment
(*c*) Use of outdated technology (*d*) All of the above

23. If PPC shifts to the right, it means:
(*a*) Discovery of new stock (*b*) Advancement in technology
(*c*) Generation of employment (*d*) All of the above

Short Answer Type Questions *(3/4 Marks)*

1. Explain the problem of allocation of resources faced by an economy.

2. What does a production possibility curve show?

3. What is the effect of economic growth on a production possibility curve?

4. What does micro economics deal with? Give examples.

5. Distinguish between micro economics and macro economics.

6. Identify which of the following are the subject-matter of micro economics or macro economics:

(*i*) National Income, (*ii*) Supply by a firm, (*iii*) Cotton textile, (*iv*) Government budget, (*v*) Price determination of a commodity, (*vi*) Employment.

7. Explain the central problem of "how to produce". (*Foreign 2009*) (*AI 2009*)

8. How can a production possibility curve solve economic problems faced by an economy?

9. Why is production possibility curve called the opportunity cost curve?

10. What is opportunity cost? Explain with the help of an example. (*AI 2012*)

11. (*a*) Suppose a student has four hours in which he can either study or play tennis. What is the opportunity cost of studying?

(*c*) An individual has ₹ 164. With this he can eat in a restaurant or buy his favourite book. He buys his favourite book for ₹ 164. What is the opportunity cost of buying the book?

12. Calculate marginal opportunity cost in the following example. Plot the production possibility curve by taking cloth consumption on the *x*-axis. Comment on the shape of the curve.

Food Consumption (Million tones)	Cloth Consumption (Million metres)
280	0
258	1
233	2
205	3
175	4
140	5
100	6

[Hint. Food consumption is good Y and cloth consumption is good X. Marginal opportunity cost for 0 to 6 units of cloth will be $\frac{\Delta \text{ Food}}{\Delta \text{ Cloth}}$ =22, 25, 28, 30, 35 and 40.]

13. Distinguish between microeconomics and macroeconomics. Give examples. (*AI 2010*)

14. Explain the central problem 'for whom to produce'. (*Delhi 2014*)

15. Giving suitable examples, explain the meaning of microeconomics and macroeconomics. (*Foreign 2010*)

16. Why is a production possibilities curve concave? Explain.
(*Delhi 2011; AI 2014*) (*Foreign 2012*)

17. How is production possibility curve affected by unemployment in the economy? Explain.
(*AI 2011*)

18. Explain how a production possibility curve is affected when resources are inefficiently employed in an economy. (*Foreign 2011*)

19. Define Production Possibilities Curve. Explain why it is downward sloping from left to right.
(*AI, Foreign 2012, Foreign 2014*)

20. What is 'Marginal Rate of Transformation'? Explain with the help of an example.
(*Delhi, Foreign 2012*)

21. State reasons why does an economic problem arise. (*Delhi 2012*)

22. Explain the central problem of 'how to produce'. (*AI 2012*)

23. Define an economy. Why does it face the problem of 'what to produce'? (*Delhi 2012*)

or

Define an economy. Why does it face the problem of 'how to produce'?
(*AI 2012, Foreign 2013*)

24. Production in an economy is below its potential due to unemployment. Government starts employment generation schemes. Explain its effect using production possibilities curve.
(*Delhi 2013*)

25. Explain the meaning of opportunity cost with the help of production possibility schedule.

or

With the help of suitable example explain the problem of 'for whom to produce'.
(*AI 2013*)

26. Giving reason comment on the shape of Production Possibilities curve based on the following schedule: (*Delhi, Foreign 2015*)

Good X (units)	Good Y (units)
0	10
1	9
2	7
3	4
4	0

27. What will be the impact of recently launched 'Clean India Mission' (Swachh Bharat Mission) on the Production Possibilities curve of the economy and why? (*Delhi 2015*)

or

What will likely be the impact of large scale outflow of foreign capital on Production Possibilities curve of the economy and why? (*Delhi 2015*)

28. What is likely to be the impact of "Make in India" appeal to the foreign investors by the Prime Minister of India, on the production possibilities frontier of India? Explain.
(*AI 2015*)

or

What is likely to be the impact of efforts towards reducing unemployment on the production potential of the economy.? Explain. (*AI 2015*)

29. What will be the impact of 'Education for All campaign' (Sarv Shiksha Abhiyan) on the Production Possibilities Curve of the Indian economy and why? (*Foreign 2015*)

30. Explain the problem of 'how to produce'. (*AI 2017*)

31. Explain the problem of 'what to produce'. (*Delhi 2017*)

32. State the meaning and properties of production possibilities frontier. (*Delhi 2017*)

33. Explain the meaning of opportunity cost with the help of an example (*Foreign 2017*)

34. Why is a Production Possibility Curve concave to the origin? Exaplain.

or

Why does an economic problem arise? Explain. (*Foreign 2017*)

Answers

Very Short Answer Type Questions

***12.** When unempolyment is reduced or employment is raised then production will increase. *PPC* will shift outwards, country's *GDP* will rise.

***13.** It will increase inflow of foreign capital. Its economic value is rise in production potential.

***14.** Its economic value is that production potential of the country will rise. *PPC* will shift outwards.

Multiple Choice Questions

1. (*a*)	**2.** (*d*)	**3.** (*d*)	**4.** (*d*)	**5.** (*d*)	**6.** (*c*)	**7.** (*b*)	**8.** (*a*)
9. (*c*)	**10.** (*d*)	**11.** (*a*)	**12.** (*a*)	**13.** (*d*)	**14.** (*b*)	**15.** (*d*)	**16.** (*c*)
17. (*a*)	**18.** (*a*)	**19.** (*c*)	**20.** (*d*)	**21.** (*a*)	**22.** (*d*)	**23.** (*d*)	

Value Based and Higher Order Thinking Skills (HOTS) Questions (With Answers)

Unit 1: Introduction

Q1. Unemployment is reduced due to the measures taken by the government. State its economic value in the context of production possibilities frontier. (*Delhi 2014*)

Ans. When unemployments is reduced or employment is raised then production will increase. PPC will shift outwards, country's *GDP* will rise.

Q2. Large number of technical training institutions have been started by the government. State its economic value in the context of production possibilities frontier. (*Foreign 2014*)

Ans. Its economic value is that production potential of the country will rise. PPC will shift outwards.

Q3. Explain the shape of the production possibility frontier. (*Sample Paper 2009*)

Ans. Shape of *PPC*: *PPC* is downward sloping concave to the origin.

(*a*) ***PPC* is downward sloping.** The downward slope of *PPC* means that if the country wants to produce more of one good, it has to produce less of the other good.

(*b*) ***PPC* is concave to the point of origin.** Concave shape of *PPC* implies that slope of *PPC* increases. Slope of *PPC* is defined as the quantity of good *Y* given up in exchange for additional unit of good *X*.

$$\begin{bmatrix}\text{Slope of Production}\\ \text{Possibility Curve}\end{bmatrix} = \frac{\Delta Y}{\Delta X} = \frac{\text{Amount of Good } Y \text{ lost}}{\text{Amount of Good } X \text{ gained}}$$

[Slope of *PPC*] = *MRT* = [Marginal Opportunity Cost]

Slope of *PPC* increases because of the following two reasons:

(*a*) Specific use of resources. That is, resources are not equally suited for the production of both the goods: and

(*b*) There is a difference in the proportions in which the factors are used in the production of both the goods.

Q4. Why is production possibility curve called opportunity cost curve?

Ans. *PPC* is also called opportunity cost curve because slope of the curve at each and every point measures opportunity cost of one commodity in terms of alternative commodity given up. The rate of this sacrifice is called the Marginal Opportunity Cost of the expanding good.

Q5.

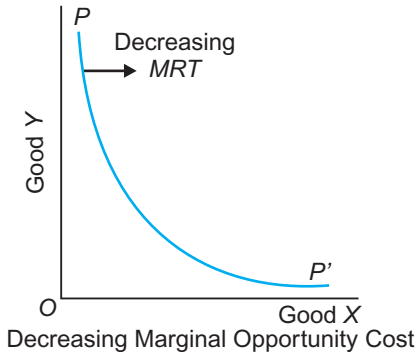

What shape will *PPC* take when marginal rate of transformation is decreasing?

Ans. If marginal opportunity cost or *MRT* values were decreasing, *PPC* will be convex to the origin.

Q6. Explain the effect of economic growth on *PPC*?

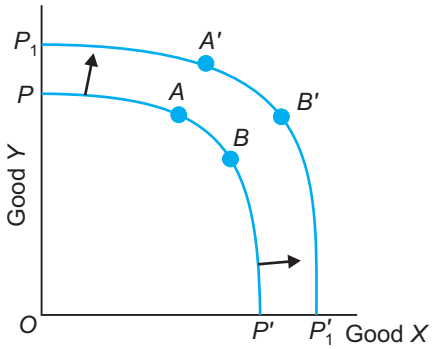

Ans. With discovery of new stock of resources or an advancement in technology, the productive capacity of an economy increases. The economy can produce more good *X* or more good *Y* or more of both goods. The effect of economic growth onthe production possibility curve to a country is illustrated in Fig. below

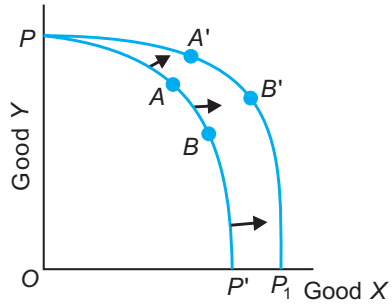

In Fig. there is an outward shift of the production possibility curve from *PP'* to P_1P_1'. It shows economic growth of an economy. Economic growth has shifted the production possibility curve outwards and made it possible for an economy to produce more of both the goods. The economy has not stagnated but has developed over a period of time. In a reverse situation, if due to earthquake and floods mass destruction takes place then the country will stagnate. The *PPC* curve will shift inwards.

In the Fig. below improvement in technology takes place only in one good, good *X*. There is no improvement in the technology of producing good *Y*. Thus, **more of good *X*** can be produced. Production possibility curve *PP'* expands to PP_1, showing economic growth.

Q7. Calculate Marginal opportunity cost from the following table. What will be the shape of *PPC* and why?

Good *A*	Good *B*
60	0
35	1
20	2
10	3
5	4

Ans. Marginal opportunity cost of the expanding good *B*

$$= \frac{\text{Amt. of good } A \text{ given up}}{\text{Amt. of good } B \text{ gained}}$$

Good A	Good B	Marginal Opportunity Cost
60	0	—
35	1	25 A : 1B
20	2	15 A : 1B
10	3	10 A : 1B
5	4	5 A : 1B

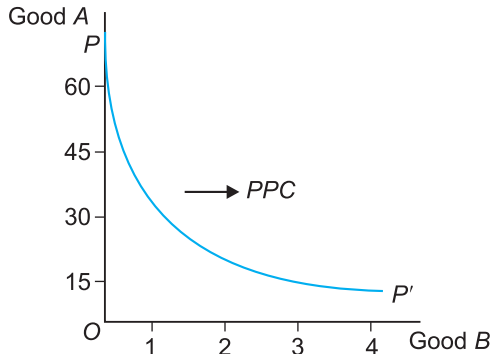

Good *A* will be plotted on the y-axis because it is the good sacrificed and good *B* will be plotted on the *x*-axis because it is the good gained. *PPC* will be convex to the origin because its slope, called Marginal opportunity cost, is declining.

Q8. Calculate Marginal opportunity cost from the following table. What will be the shape of *PPC* and why?

Good *A*	Good *B*
0	50
1	45
2	40
3	35
4	30

Ans. Marginal opportunity cost of expanding good *A*

$$= \frac{\text{Amt. of good } B \text{ given up}}{\text{Amt. of good } A \text{ gained}}$$

Good *A*	Good *B*	Marginal Opportunity Cost
0	50	—
1	45	5 B : 1A
2	40	5 B : 1A
3	35	5 B : 1A
4	30	5 B : 1A

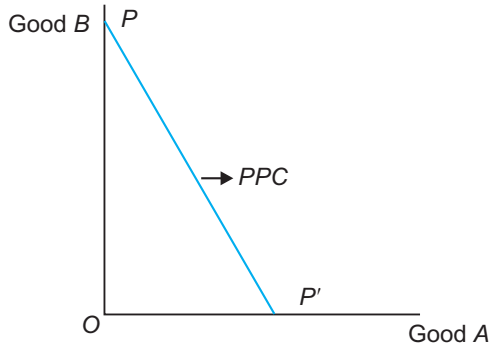

Good *B* will be plotted on the *y*-axis as it the good sacrificed and good *A* will be plotted on the *x*-axis as it the good gained. *PPC* will be straight downward sloping line because its slope, marginal opportunity cost, is constant.

Q9. Why do problems related to allocation of resources in economy arise? Explain.

Ans. The economic problems are the problems of choice or problems of fuller and efficient utilisation of limited resources to satisfy maximum number of wants. These arise due to the following reasons:

1. **Human Wants are Unlimited.** Human beings have wants which are unlimited. Human wants get satisfied by consuming goods and services, but new wants keep arising.
2. **Economic Resources are Limited.** Economic or productive resources can be of four kinds:
   (*a*) *Natural resources*: land, air, minerals, forest, etc.
   (*b*) *Human resources*: labour
   (*c*) *Capital resources*: machines, equipment, etc.
   (*d*) *Entrepreneurial resources*: entrepreneur is a person who combines all the other resources to produce output and bears risk.

   These resources are limited in supply in relation to their demand. Scarcity is the basic feature of every economy. No economy can be self-sufficient in everything. Scarcity is a universal phenomenon which continues indefinitely. The scarcity of resources creates economic problems for every country in the world.
3. **Resources have Alternative Uses.** The resources are not only scarce in supply but they also have alternative uses. *For example*, land can be used to produce wheat or rice or build a hospital or a school. A *choice* between the alternative use of land has to be made. This problem of choice leads to economic problems.

NCERT Textual Questions with Answers

Unit 1: Introduction

Q1. Discuss the central problems of an economy.

Ans. Three central problems of an economy are as follows:

(*a*) **What to produce?** An economy has millions of commodities to produce. It has to decide whether to produce luxury goods or wage goods; or it may have to decide between capital goods or consumer goods. Having decided what to produce, it also has to decide how much to produce.

(*b*) **How to produce?** The next choice is the choice of technique of production. Every economy faces the problem of as to how resources should be combined for the production of a given commodity. Depending upon the availability of a particular factor of production, an economy may choose between labour-intensive or capital-intensive techniques.

(*c*) **For whom to produce?** What goods should be consumed and by whom depends upon how national product is distributed among people/factor owners.

All central problems arise due to scarcity of resources having alternative uses.

Q2. What do you mean by the production possibilities of an economy?

Ans. Production possibilities of an economy refer to different combinations of goods and services which an economy can produce from a given amount of resources and available technology.

Q3. Discuss the subject-matter of economics.

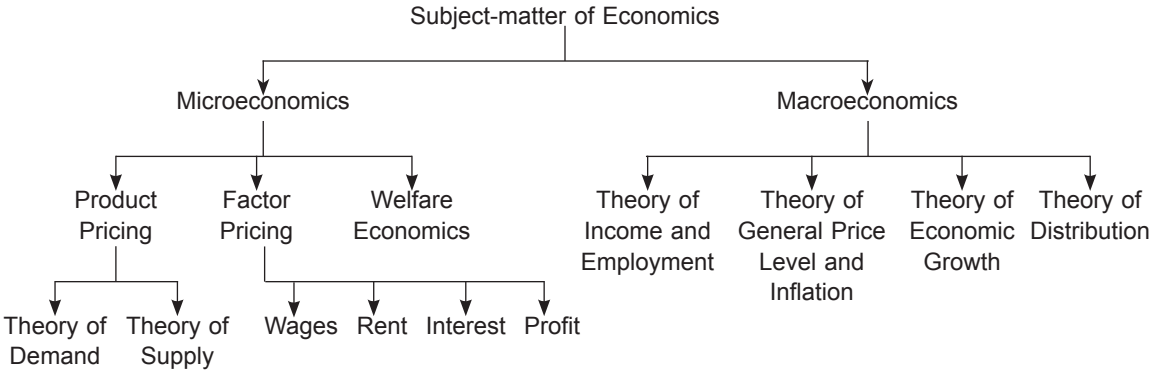

Fig. 1. Subject-matter of Economics

Q4. What is a production possibility frontier?

Ans. The subject-matter of economics includes micro-economics and macroeconomics. See Fig.1.

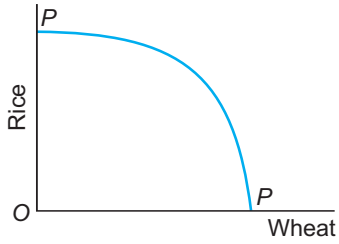

Ans. Production possibility curve graphically represents the various combinations of two goods which can be produced with a given amount of resources and available technology assuming that the resources are fully employed and most efficiently used. In the figure, production possibility curve, PP is drawn. It is downward sloping, concave to the origin.

Q5. Distinguish between microeconomics and macroeconomics.

Ans. Microeconomics. It studies the behaviour of individual economic units such as price determination of a commodity, behaviour of a consumer, producer or a firm. Microeconomics is also termed as price theory.

Macroeconomics. It studies the economy as a whole and its aggregates such as total consumption, total employment, national income, general price level, etc.

Difference between Microeconomics and Macroeconomics

Microeconomics	Macroeconomics
1. It studies individual economic units.	1. It studies aggregate economic units.
2. It deals with determination of price and output in individual markets.	2. It deals with determination of general price level and national output in the country.
3. The basic parameter of microeconomics is price, that is, consumers and producers take economic decision on the basis of price.	3. The basic parameter of macroeconomics is income, that is, economic decision relating to consumption, saving, investment etc are on the basis of national income.
4. It uses the partial equilibrium method.	4. It uses the general equilibrium method.
5. It aims at optimal allocation of resources.	5. It aims at determination of aggregate output, national income, price level and employment level in an economy.
6. *Examples*: Individual demand, per capita income, etc.	6. *Examples:* Aggregate demand, national income, etc.

❑❑

UNIT–2

Consumer's Equilibrium and Demand

This Unit Contains

2. Consumer's Equilibrium
3. Demand
4. Elasticity of Demand

Consumer's Equilibrium

2

Chapter Scheme

2.1 Introduction to Consumer's Equilibrium

2.2 Consumer's Equilibrium with Utility Approach

2.2.1 Utility—Different Concepts

1. Utility
2. Total Utility
3. Marginal Utility
4. Relationship between TU and MU Curves

2.2.2 The Law of Diminishing Marginal Utility

2.2.3 Assumptions of the Utility Approach

2.2.4 Consumer's Equilibrium: Meaning

Case I: One Commodity Case

Case II: Many Commodities Case—Law of Equi-Marginal Utility

2.3 Consumer's Equilibrium with Indifference Curve Approach

2.3.1 Assumptions of the Indifference Curve Approach

2.3.2 Indifference Curve

2.3.3 Indifference Schedule

2.3.4 Indifference Map

2.3.5 Properties or Features of Indifference Curve

2.3.6 Budget Line or Income Line

2.3.7 Consumer's Equilibrium or Optimal Choice

2.4 Comparison of Utility Approach with Indifference Curve Approach

- **Solved Numerical Problems**
- **Points to Remember**
- **Test Your Knowledge**
- **Answers to MCQs**

2.1 INTRODUCTION TO CONSUMER'S EQUILIBRIUM

A consumer is one who buys goods and services for satisfaction of wants. The objective of a consumer is to get maximum satisfaction from spending his income on various goods and services, given prices.

Suppose a consumer wants to buy a commodity. How much of it should he buy? Two approaches are used for getting an answer to this question. These are:

1. Utility approach
2. Indifference curve approach

2.2 CONSUMER'S EQUILIBRIUM WITH UTILITY APPROACH

2.2.1 Utility—Different Concepts

1. **Utility.** Utility does not mean usefulness. The term utility refers to the want satisfying power of a commodity. **It means realised satisfaction to a consumer when he is willing to spend money on a stock of commodity which has the capacity to satisfy his want.** Expected satisfaction is different from realised satisfaction. Realised satisfaction takes place only after the commodity has been consumed. Expected

satisfaction takes place when the commodity has not been bought but the consumer is willing to buy it. A commodity has utility for a consumer even when it is not consumed. Further, the same commodity has different utility for different persons, and also to the same person at different points of time. Utility is essentially a subjective concept depending upon the intensity of consumer's desire or want for that commodity at that time. Thus, utility differs from person to person, place to place and time to time.

Utility is a **cardinal** concept *i.e.*, it can be measured. Benham formulated the unit of measurement of utility as **utils** (*i.e.*, say consumption of 2 units of *X* gives 10 utils). According to Marshall, money should be used to measure utility (*i.e.*, say consumption of 2 units of *X* give utility worth ₹ 10).

2. **Total Utility (*TU*). It is the sum of all the utilities that a consumer derives from the consumption of a certain amount of a commodity.** Mathematically, *TU* can be obtained by the sum of marginal utilities from the consumption of different units of the commodity.

$$TU_n = MU_1 + MU_2 + ...+ MU_n$$

3. **Marginal Utility (*MU*). It is addition made to the total utility as consumption is increased by one more unit of the commodity.** Mathematically, it is calculated as:

$$MU_n = TU_n - TU_{n-1}$$

or $$MU = \frac{\Delta TU}{\Delta X}$$

Table 2.1 **Relationship between Total and Marginal Utility**

Quantity of *X*	TU_X (Utils)	MU_X (Utils)
0	0	—
1	8	8 = (8 – 0)
2	14	6 = (14 – 8)
3	19	5 = (19 – 14)
4	23	4 = (23 – 19)
5	26	3 = (26 – 23)
6	28	2 = (28 – 26)
7	29	1 = (29 – 28)
8	29	0 = (29 – 29)
9	27	–2 = (27 – 29)

Table 2.1 provides the following information:

1. As the consumer has more of the good, the *TU* increases less than in proportion and the *MU* gradually declines but is positive.
2. When *TU* is maximum, called **saturation point**, *MU* is zero.
3. When *TU* falls, *MU* becomes negative.
4. If consumer is rational, he will stop at 8 units. This is because if he consumes more than 8 units, then *TU* will decline and *MU* will become negative (the good will give disutility).

5. If any one of the schedule is given, the other can be easily derived as:

   $MU_n = TU_n - TU_{n-1}$

   and TU_n is the sum of the MU till n^{th} level *i.e.*,

   $TU_n = MU_1 + MU_2 + ...+ MU_n$

4.

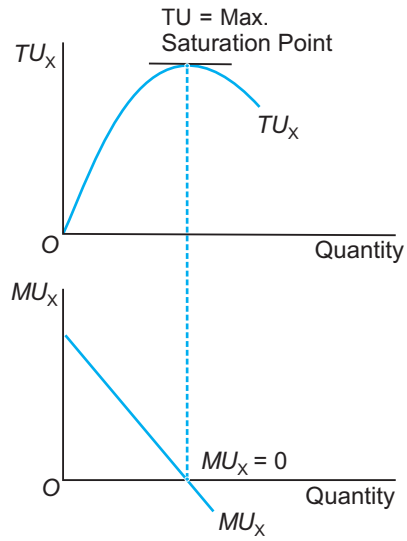

Fig. 2.1 Relationship between Total and Marginal Utility Curves

Relationship between *TU* and *MU* Curves

The relationship is as follows:

(*a*) *TU* curve starts from the origin, increase at a decreasing rate, reaches a maximum and then starts falling.

(*b*) *MU* curve is the slope of the *TU* curve, since

$$MU = \frac{\Delta TU_X}{\Delta Q_X}$$

(*c*) When *TU* is maximum, ***MU* is zero**, it is called **saturation point**. (since slope of *TU* curve at that point is zero). Units of the good are consumed till the saturation point.

(*d*) As long as *TU* curve is concave, *MU* curve is downward sloping and remains above the *x*-axis.

(*e*) When *TU* curve is falling, *MU* curve becomes negative.

(*f*) The falling *MU* curve shows the law of diminishing marginal utility.

2.2.2 The Law of Diminishing Marginal Utility

The law states that as a consumer consumes more and more units of a commodity, marginal utility derived from each successive unit goes on diminishing.

A stage comes when marginal utility becomes zero. At this point total utility becomes maximum. If the consumer consumes beyond this stage, marginal utility becomes negative and total utility falls. It means that consumer starts getting disutility *i.e.*, dissatisfaction instead of getting satisfaction. Since, economists believe that a consumer is a rational being, he wants to maximize his satisfaction. A consumer would not like to go beyond zero marginal utility.

This law can be explained with the help of following numerical example:

Units of apple consumed	*MU* from apple (Utils)	*TU* from apple (Utils)
1	10	10
2	8	18
3	6	24
4	4	28
5	2	30

The above table shows that as a consumer consumes first unit of apple, he gets 10 utils as marginal utility. When he consumes 2nd unit he gets 8 utils as marginal utility and so on. This proves that marginal utility declines continuously as the consumer consumes more and more units of the same commodity.

Assumptions of the Law of *DMU*. The law of *DMU* holds good when the following assumptions are satisfied:

1. **Standard unit of measurement is used.** If the unit of measurement is very large or very small then the law will not hold. Examples of inappropriate units are: rice measured in grammes, water in drops, diamonds in kilograms.
2. **Homogeneous commodity.** All units of the commodity consumed are homogeneous and perfect substitutes.
3. **Continuous consumption.** The law of *DMU* holds only when consumption of successive units of a commodity is without a time gap.
4. **Mental and social condition of the consumer must be normal.** The law will hold when consumer's mental condition is normal. His income and tastes are unchanged and his behaviour is rational.

2.2.3 Assumptions of the Utility Approach

The assumptions of the cardinal utility approach are:

1. Utility can be **measured**, *i.e.* can be expressed in exact units. Utility is measurable in **monetary** terms.
2. Consumer's income is given.
3. Prices of commodities are given and remain constant.
4. Constant Marginal Utility of Money. It means that importance of money remains unchanged. Marginal utility of money is addition made to utility of the consumer as he spends one more unit of the money income. This is assumed to be constant.

2.2.4 Consumer's Equilibrium: Meaning

A consumer is said to be in equilibrium when he maximizes his satisfaction, given income and prices of the commodities. In economics, consumer is the one who takes decisions about what to buy for satisfaction of wants. Consumer takes decision on the basis of his preferences, his income and the prices of the commodities which are prevailing in the market.

Case I. **One Commodity Case**

Let us suppose that a consumer has a given income with which he consumes only one commodity *X*. Since both his money income and commodity *X* have utility for him, he can either spend his money income on commodity *X* or retain it with himself. If the consumer holds his income, the marginal utility of commodity (MU_X) becomes greater

than marginal utility of money income (MU_M). In that case, total utility can be increased by exchanging money for good *X*.

Thus, a consumer is in equilibrium when he satisfies the following condition:

i.e., ***MU* of the good = Price of the product**

or $\mathbf{MU_X = P_X}$

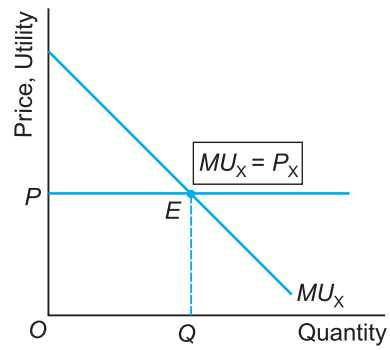

Fig. 2.2 Consumer's Equilibrium—Case of One Good

Consumer's equilibrium in case of single commodity can be explained with the help of following schedule. Given that utility is a cardinal concept, the *MU* from different units of a good *X* can be measured in terms of money. Suppose price of good *X* is ₹ 5 per unit.

Table 2.2 **Consumer's equilibrium**

Units of good (*x*)	MU_X (₹)	Price (₹)
1	8	5
2	6	5
3	**5**	**5**
4	4	5
5	3	5

Table 2.2 shows that if P_X = ₹ 5, then the consumer will buy three units of good *X*. If the consumer buys less than 3 units say 2 units then the *MU* he derives from 2 units is worth ₹ 6 and the price he pays is ₹ 5. Since his $MU_X > P_{X'}$, he buys more. In other words, since price is less, he buys more which is the logical basis of the law of demand.

A consumer will not buy more than 3 units of *X*. This is because if he buys 4 units of *X* then the price he pays (₹ 5) will be more than the *MU* he derives which is worth ₹ 4. Hence, in order to maximise utility a consumer will buy that quantity of the good where the *MU* of the good is equal to the price that he has to pay.

Therefore, a consumer is in equilibrium when he consumes three units of good *X* because at three units of good X, *MU* of good = Price of the product.

The consumer's equilibrium condition is geometrically illustrated in Fig. 2.2 at point *E*, where $MU_X = P_X$. The equilibrium price is given at *OP*. The consumer will buy *OQ* quantity of *X* in order to maximise his utility. **Total gain falls if more is purchased after equilibrium.**

Case II. Two Commodities Case–Law of Equi-Marginal Utility

Let us now analyse a two commodity case. We assume that a consumer consumes only two commodities X and Y and their prices are P_X and P_Y respectively.

In such a case, the law of *DMU* is extended to two goods which the consumer buys with his income. The condition required by a consumer to maximise his utility for two commodities X and Y is given as:

$$MU_X = P_X \quad \text{... (1)}$$

$$MU_Y = P_Y \quad \text{... (2)}$$

Divide equation (1) by (2), we get:

$$\frac{MU_X}{P_X} = \frac{MU_Y}{P_Y}$$

This is called the law of *equi-marginal utility*. **The law states that a consumer will so allocate his expenditure so that the utility gained from the last rupee spent on each commodity is equal.**

In other words, a consumer buys each commodity up to the point at which *MU* per rupee spent on it is the same as the *MU* of a rupee spent on another good. When this condition is met, a consumer cannot shift a rupee of expenditure from one commodity to another and increase his utility.

Consumer's equilibrium conditions in case of two goods X and Y can be written as:

$$\frac{MU_X}{P_X} = \frac{MU_Y}{P_Y} \quad \text{...(1)}$$

It is subject to budget constraint that $P_X . X + P_Y . Y = M$ ...(2)

When $\frac{MU_X}{P_X} = \frac{MU_Y}{P_Y}$, utility is maximum.

Example. When a person has a certain quantity of a commodity (say, so many gallons of water per day) which can be put to many different uses, say washing, bathing and cooking), he will, in order to get the maximum benefit from the use of it, so distribute it as between the different uses so that the *MU* from the commodity is the same in all its uses. In short, equilibrium is reached when *MU* of the good is the same in all its uses.

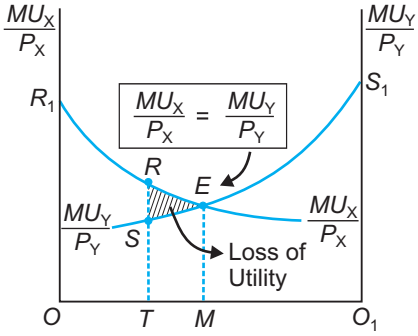

Fig. 2.3 Law of Equi-Marginal Utility

The law of Equi-*MU* is shown graphically in Fig. 2.3, where,

OO_1 = Total income of the consumer which is to be spent on two goods X and Y.

MU_X = *MU* curve for good *X* as the successive rupees are spent on *X*.

Also, $\frac{MU_X}{P_X}$ values can be obtained as P_X is given and fixed.

MU_Y = *MU* curve for good *Y* as the successive rupees are spent on *Y*.

Also, $\frac{MU_Y}{P_Y}$ values can be obtained as P_Y is given and fixed.

E = Point of consumer's equilibrium where the law of Equi-marginal utility holds *i.e.* $\frac{MU_X}{P_X} = \frac{MU_Y}{P_Y}$. It shows that *OM* amount of income is spent on good *X* and O_1M on good *Y*. The consumer's total utility at point $E = OR_1ES_1O_1$.

What happens when $\frac{MU_X}{P_X}$ is not equal to $\frac{MU_Y}{P_Y}$? Two disequilibrium situations are:

(1) $\frac{MU_X}{P_X} > \frac{MU_Y}{P_Y}$: In this case, the consumer is getting more marginal utility per rupee in case of good X as compared to Y. Therefore, he will buy more of X and less of Y. This will lead to fall in MU_X and rise in MU_Y. The consumer will continue to buy more units of X till $\frac{MU_X}{P_X} = \frac{MU_Y}{P_Y}$.

(2) $\frac{MU_X}{P_X} < \frac{MU_Y}{P_Y}$: The consumer is getting more marginal utility per rupee in case of good Y as compared to X. Therefore, he will buy more of Y and less of X. This will lead fall in MU_Y and rise in MU_X. The consumer will continue to buy more of Y till $\frac{MU_X}{P_X} = \frac{MU_Y}{P_Y}$.

2.3 CONSUMER'S EQUILIBRIUM WITH INDIFFERENCE CURVE APPROACH

2.3.1 Assumptions of the Indifference Curve Approach

The indifference curve approach is based on a few simple yet powerful assumptions. These assumptions are:

1. **Rationality.** The consumer is assumed to be rational. He aims at maximising his benefits from consumption, given his income and prices of the goods.
2. **Ordinality.** Utility is expected satisfaction that a consumer gets from a given market basket. In indifference curve analysis, *utility is an ordinal concept. Consumer can order or rank the subjective utilities derived from the commodities.*

   Indifference means that a consumer considers one alternative exactly as good as the other.

3. **Diminishing Marginal Rate of Substitution.** Scale of preferences are ranked in terms of indifference curves. Indifference curves are downward sloping convex-to-the origin curves. The slope of indifference curve is called Marginal Rate of Substitution (*MRS*) of *X* for *Y*. ***MRS* is defined as the amount of good *Y* the consumer is willing to give up to consume an additional unit of good *X*, while leaving total utility unchanged.** An important assumption is that the *MRS* of *X* for *Y*, decreases with greater quantities of good *X*, *i.e.* the greater the quantities of *X*, the less willing the consumer will be to give up *Y* in exchange for *X*. This relationship is known as the **Law of Diminishing Marginal Rate of Substitution.**
4. **Consistency of Choice.** Consumer is consistent in his choice. It means that if good *X* is preferred over good *Y* in one time period, then consumer will not prefer *Y* over *X* in another time period.
5. **Transitivity of Choice.** Consumer's choices are characterised by the property of transitivity. If good *X* is preferred to good *Y* and good *Y* is preferred to good *Z*, then good *X* is preferred to good *Z* or $x > z$.
6. **Monotonic Preference.** A consumer's preferences are monotonic if and only if between any two bundles, the consumer prefers the bundle which has more of at least one of the goods and no less of the other good as compared to the other bundle.

   Example.

   (*a*) A consumer with monotonic preference will prefer the bundle (2, 3) to bundles (2, 2), (1, 3) and (1, 2) bundles.

   (*b*) A consumer with monotonic preference will prefer the bundle (2, 2) to (1, 1), (2, 1) and (1, 2) bundles.

Thus, monotonicity of preferences implies that (Fig 2.4) point *M* (which is above the indifference curve) represent a bundle which is preferred to the bundle on the indifference curve.

2.3.2 Indifference Curve

An indifference curve shows different combinations of two goods that yield the same level of utility or satisfaction to the consumer. An indifference curve is downward sloping convex to the origin. Smoothness of the curve implies that the two goods *X* and *Y* are prefectly divisible into very small units.

2.3.3 Indifference Schedule

It is a tabular presentation of various combinations of two goods that yield the same level of satisfaction to the consumer.

Table 2.3 **Indifference schedule**

Combinations	Units of Commodity *Y*	Units of Commodity *X*	$MRS_{XY} = \frac{\Delta Y}{\Delta X}$
A	16	1	—
B	11	2	5*Y* : 1*X*
C	7	3	4*Y* : 1*X*
D	4	4	3*Y* : 1*X*
E	2	5	2*Y* : 1*X*
F	1	6	1*Y* : 1*X*

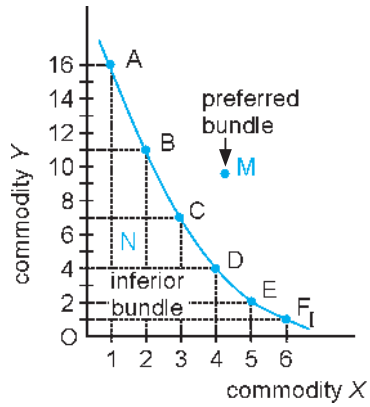

Fig. 2.4 An Indifference Curve: Preferred and Inferior Bundles

Fig. 2.4 has quantity of goods on both axes. On the horizontal axis, quantities of good *X* are measured and on the vertical axis quantities of good *Y* are measured. Point *A* shows one combination of quantity of *X* and *Y*. All points like points *A*, *B*, *C*, *D* and *E* on an indifference curve show **same level of satisfaction**. That is, they are equally desirable to the consumer or he is indifferent between them. An indifference curve is labelled as *I*.

Also, any point below the indifference curve (point *N*) shows an **inferior** bundle. A **higher** indifference curve shows a greater amount of satisfaction and a **lower** one lesser satisfaction (Fig. 2.5).

2.3.4 Indifference Map

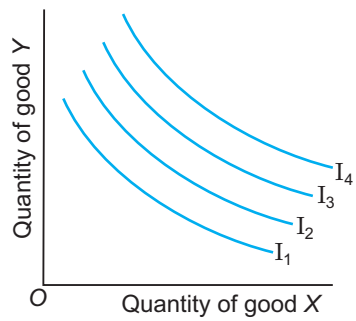

Fig. 2.5 An Indifference Map

A family of indifference curves is called an **Indifference Map.** It gives a complete picture of a consumer's scale of preference for two goods. Fig. 2.5 illustrates an indifference map. In the figure, indifference map is a set of four indifference curves I_1, I_2, I_3 and I_4 each of which is reflecting a different level of total utility. Higher the indifference curve, more is the level of utility. Arrow indicates that bundles on higher indifference curves are preferred by the consumer.

2.3.5 Properties or Features of Indifference Curve

There are three features of indifference curves as regards their shape. These are:

1. **Downward Sloping to the Right.** Any downward sloping curve expresses the basic idea that if the quantity of one good is subtracted then the quantity of the other good has to be increased to 'compensate' the consumer and leave him with a new bundle equivalent to the first.

It is because if the quantity of one good is reduced then the quantity of the other good is increased. Thus, indifference curve must be downward sloping to the right.

2. **Convex to the Origin.** An indifference curve is convex to the origin because of diminishing marginal rate of substitution.

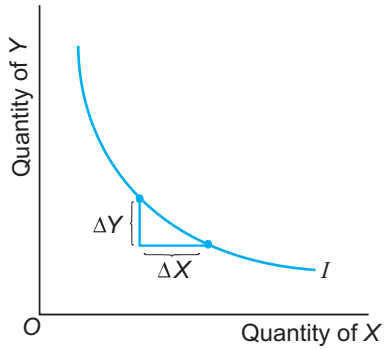

Fig. 2.6 Indifference Curve is Convex to the Origin

The slope of an indifference curve is called Marginal Rate of Substitution of X for Y, symbolically denoted as MRS_{XY}. It is defined as the amount of Y that a consumer is willing to substitute for an additional unit of X. The slope measures the substitution ratio between the two goods. The slope of an indifference curve is defined only for movement along a curve and we take absolute value of the ratio. It is shown in Fig. 2.6.

$$\begin{bmatrix}\text{Slope of} \\ \text{indifference curve}\end{bmatrix} = \left|\frac{\Delta Y}{\Delta X}\right| = MRS_{XY}$$

MRS_{XY} is the rate at which the consumer trades off Y for X.

Diminishing Marginal Rate of Substitution. MRS_{XY} must be diminishing as consumer moves along the curve to the right. This is because as the consumer has more and more of X, its *subjective worth* or *marginal significance* to him declines and that of **scarce commodity** Y goes up.

He is willing to give up less and less of Y for an additional in X (*i.e.* $\frac{\Delta TU_X}{\Delta Q_X}$ falls).

Therefore, MRS_{XY} is diminishing *i.e.*, slope is diminishing. It implies indifference curve is convex to the origin. Preferences of this kind are called **convex preferences.**

Convex Preferences mean as **the amount of good X increases, the rate of substitution between good X and good Y diminishes.**

3.

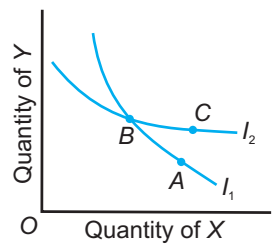

Fig. 2.7 Indifference Curves do not Intersect each other

Two Curves do not Intersect each other. Two indifference curves do not intersect each other. If they intersect, say, at point B in Fig. 2.7, then we get contradictory results in terms of preference ranking. In Fig. 2.7, points A and B lie on the same indifference curve I_1. So, the consumer must be indifferent between them. By the same logic consumer must be indifferent between points B and C lying on I_2. By the assumption of transitivity, consumer must be indifferent between point A and C. On Comparing points A and C, C is better than A as it has more units of good Y.

Contradictory result appear. It implies indifference curves cannot intersect each other

4. **A higher indifference curve represents a higher level of satisfaction.** A higher indifference curve shows a higher level of satisfaction, it is because of the assumption that preferences are monotonic. Since higher indifference curve represents more quantities of one or both goods, a higher indifference curve shows higher utility level.

2.3.6 Budget Line or Income Line

A budget line is a line which shows all possible combinations of two goods that a consumer can buy with his given income and prices of the commodities. The equation of a budget line is:

$$P_X.X + P_Y.Y = M$$

where

P_X = Price of commodity X

X = Quantity of commodity X

P_Y = Price of commodity Y

Y = Quantity of commodity Y

M = Total income of consumer.

Example: Suppose a consumer has income of ₹ 200. Price of commodity X is ₹ 40 per unit and price of commodity Y is ₹ 20 per unit. If he spends his whole income on good X only then he can buy 5 units $\left(\frac{M}{P_X} = \frac{200}{40}\right)$. If he spends his whole income on good Y only then he can buy 10 units $\left(\frac{M}{P_Y} = \frac{200}{20}\right)$.

Different possibilities are shown in table 2.4.

Table 2.4 **Consumption Possibility Schedule**

Commodity Y (Units)	Commodity X (Units)
10	0
8	1
6	2
4	3
2	4
0	5

Budget Set. It is the collection or set of all the possible bundles or combinations of two goods that the consumer can buy with his income and prevailing prices of the commodities.

Budget Constraint. The budget constraint shows that a consumer can choose any

bundle as long as it costs less or equal to the income she has, given income and prices of goods. It can be written as:

$P_X . X + P_Y . Y \leq M.$

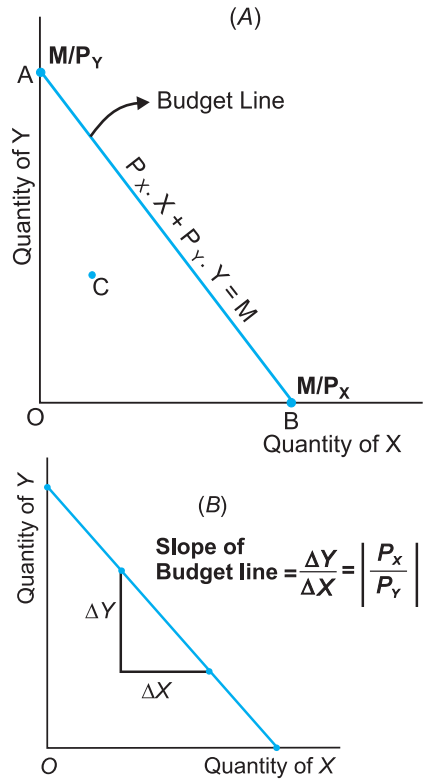

Fig. 2.8 A Consumer's Budget Line and its Slope

A budget constraint is graphically illustrated as a continuous straight line implying the assumption of perfect divisibility of goods. Both axes measure quantities of the commodities.

$$P_X . X + P_Y . Y = M$$

$$\Rightarrow \quad Y = \frac{M}{P_Y} - \frac{P_X . X}{P_Y}$$

(*i*) If $X = 0$, then $Y = M/P_Y$ (shown by point *A* in Fig. 2.8)

(*ii*) If $Y = 0$, then $X = M/P_X$ (shown by point *B* in Fig. 2.8)

In Fig. 2.8 (*A*):

OA = If the consumer spends all his income on good *Y*, he can buy M/P_Y or *OA* units of *Y*.

OB = If the consumer spends all his income on good *X*, he can buy M/P_X or *OB* units of *X*.

AB = Budget line or **consumption possibility line.** It is defined as all combinations of *X* and *Y* that a consumer can buy, given income and prices. Since, by assumption there are no savings (*i.e.*, all income is spent), the consumer will be on the budget line. Consumer must choose among possible options shown by the budget line.

Point *C* = Point *C* shows a bundle which costs less than the consumer's income.

ΔAOB = Right angled triangle formed by the budget line with the axes. It is called the **budget set.** Graphically, all bundles in the positive quadrant which are on or below the budget line form budget set.

Slope of Budget Line. Slope of the budget line measures the amount of change in good *Y* required per unit change in good *X* along the budget line. Slope of budget line is also called **Marginal rate of exchange** (MRE).

The absolute slope of the budget line equals the P_X/P_Y ratio. The economic meaning of the slope is that, given these prices, **how much is the opportunity cost of X in terms of Y sacrificed or given up.** In other words, the price ratio is effectively a measure of rate at which the consumer is able to substitute good *X* for good *Y*.

The consumer can substitute good *X* for good *Y* at the rate of $\frac{P_X}{P_Y}$.

Assumptions of Budget Line. Assumptions of budget line are:

1. Income of consumer is given and remains unchanged.
2. Prices of the commodities are given and remain unchanged.

Shifts in Budget Line. A budget line is based on consumer's income and prices of the commodities. Therefore, if any one of these determinants are changed then budget line will definitely change.

1. Change in Income

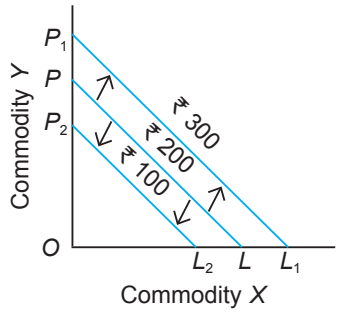

Fig. 2.9

2. Change in Prices of Commodities

Suppose income of consumer rises by 50 per cent and prices of both commodities are constant then consumer's capacity to buy goods increases. He will buy more quantities of both goods. As a result budget line shifts rightward to P_1L_1; and when income decreases, it shifts leftward to P_2L_2 (See Fig. 2.9).

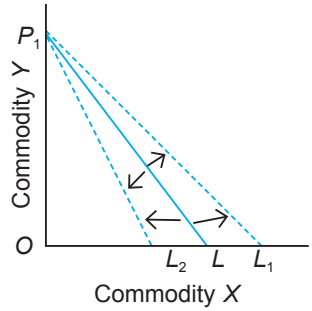

Fig. 2.10

(*i*) Change in Price of Commodity *X*. Suppose price of commodity *X* falls, price of commodity *Y* and income of consumer remain constant. As a result, consumer can buy more quantity of commodity *X*. The budget line shifts rightward and new budget line becomes P_1L_1. When price of *X* rises, it shifts leftward to P_1L_2 (See Fig. 2.10).

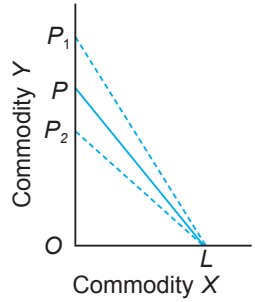

Fig. 2.11

(*ii*) Change in Price of Commodity *Y*. Suppose price of commodity *Y* falls, price of commodity *X* and income of consumer remain unchanged. As a result, consumer can buy more quantity of commodity *Y*. There will be rightward shift in budget line to P_1L. When price of *Y* rises, it shifts leftward to P_2L (See Fig. 2.11).

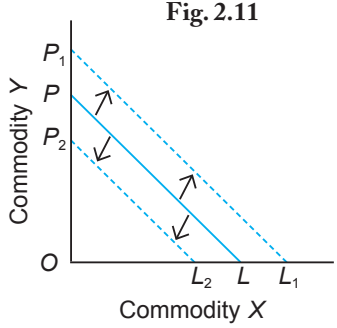

Fig. 2.12

(*iii*) With a Simultaneous Change in Price of Both Commodities by equal proportion and in same direction, income of consumer remaining unchanged, will result is two possibilities:

(*a*) If P_X and P_Y fall by equal proportion and in same direction then budget line shifts rightward, it is because consumer is able to buy more quantities of both goods with his given income (*b*) If P_X and P_Y rise by equal proportion and in same direction then budget line shifts leftward (See Fig. 2.12).

2.3.7 Consumer's Equilibrium or Optimal Choice

A consumer is in equilibrium when he maximises his utility, given income and market prices. In other words, *equilibrium is attained when the consumer reaches the highest possible indifference curve given his budget constraint.* **Consumer's equilibrium point must lie on the budget line and must give the most preferred combination of goods and services.**

Two conditions that must be fulfilled by the consumer to be in equilibrium by indifference curve approach are:

$$MRS_{XY} = \frac{P_X}{P_Y} \quad \text{... (1)}$$

Diminishing *MRS* ... (2)

The **first equilibrium condition** is **necessary** but it is not a **sufficient** condition.

Diminishing MRS is the **second equilibrium condition.** It is known as **stability condition**. It means, for a stable equilibrium, *MRS* must be continuously falling. This condition means that the indifference curve is strictly convex.

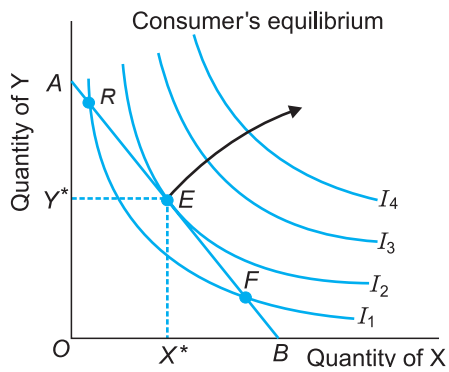

Fig. 2.13 Consumer's Equilibrium from Indifference Curve Approach

This is shown graphically in Fig. 2.13 where:

I_1, I_2, I_3, I_4 = These all different indifference curves.

AB = Budget constraint on budget line.

Point *E* = **At point *E*, the consumer's budget line is tangent to the indifference curve I_2. It is the point of consumer's equilibrium.** If the consumer moves away from point *E* to any other (point *F*) on the budget line, he will be on a lower indifference curve I_1. At point *F*, consumer's *MRS* is less than the price ratio. So, the consumer is better off by moving back up towards point *E*. **The optimum point would be always located on the budget line.** Points to the right of *E* are desirable but not attainable. Thus, point *E* shows the maximum satisfaction of the consumer when X^* units of good *X* and Y^* units of good *Y* are consumed.

At point *E*,

[Slope of indiference curve] = [slope of budget line]

or $$MRS_{XY} = \frac{P_X}{P_Y}$$

Two Disequilibrium situations are:

(*i*) ***MRS*** $> \frac{P_X}{P_Y}$: It means consumer values X more than what market values. It means that the consumer is willing to pay more for *X* than the price prevailing in the market. As a result the consumer buys more of *X* and less of *Y*. This leads to fall in *MRS*. *MRS* continues to fall till it becomes equal to the ratio of prices of two goods $\left(\frac{P_X}{P_Y}\right)$ *i.e.* $MRS = \frac{P_X}{P_Y}$ and the equilibrium is established, (it is shown by point *R* in Fig. 2.13).

(*ii*) ***MRS*** $< \frac{P_X}{P_Y}$: It means consumer values *X* less than what market values. It means that the consumer is willing to pay more for *Y* and less for *X* than the price prevailing in the market. As a result consumer buys more of *Y* and less of *X*. This leads to rise in *MRS*, *MRS* continues to rise till it becomes equal to the ratio of prices of two goods *i.e.* $MRS = \frac{P_X}{P_Y}$ and the equilibrium is established, (it is shown by point *F* in Fig. 2.13).

2.4 COMPARISON OF UTILITY APPROACH WITH INDIFFERENCE CURVE APPROACH

Table 2.5 **A Comparison**

Utility Approach	Indifference Curve Approach
1. Utility is a **cardinal** concept, that is, it can be measured in money terms.	1. Utility is an **ordinal** concept, that is, it can be ranked and not measured.
2. Diminishing Marginal Utility (*DMU*): As the consumer has more units of a commodity, the marginal utility of the commodity falls.	2. Diminishing *MRS*: As the consumer has more units of good *X*, its subjective worth declines. So the consumer is willing to give up less units of good *Y* for an additional unit of good *X*.
3. Consumer's Equilibrium Condition: $MU_X = P_X$ ..... for 1 good $\frac{MU_X}{P_X} = \frac{MU_Y}{P_Y} = MU_m$ for 2 goods ...Subject to $P_X.X + P_Y.Y = M$	3. Consumer's Equilibrium Condition: [Slope of Indifference curve] = [Slope of Budget line] $MRS = \frac{P_X}{P_Y}$ and convexity of indifference curve.

SOLVED NUMERICAL PROBLEMS

Illustration 1. A person's marginal utility schedule is given below. Derive his total utility schedule.

Amount Consumed	0	1	2	3	4	5
Marginal Utility (utils)	—	10	25	38	48	55

Solution.

Amount Consumed	Marginal Utility	Total Utility = $\sum MU$
0	—	0
1	10	10
2	25	35
3	38	73
4	48	121
5	55	176

Illustration 2. Estimate *MU* Schedule from *TU* Schedule

Units of *X*	1	2	3	4	5
TU_X (utils)	100	190	260	310	350

Solution.

Units of *X*	TU_X	$MU_X = TU_n - TU_{n-1}$
0	0	—
1	100	100 = [100 – 0]
2	190	90 = [190 – 100]
3	260	70 = [260 – 190]
4	310	50 = [310 – 260]
5	350	40 = [350 – 310]

Illustration 3. Derive *TU* Schedule from *MU* Schedule.

Units of *X*	*MU* (utils)
0	—
1	40
2	30
3	20
4	10
5	0
6	-2

Solution.

Units of *X*	*MU*	$TU = \sum MU$
1	40	40
2	30	70
3	20	90
4	10	100
5	0	100
6	–2	98

Illustration 4. Complete the following table.

Amount of *X*	*TU* (utils)	*MU* (utils)
1	50	50
2	90	–
3	–	30
4	140	–
5	155	–

Solution.

Amount of *X*	$TU = \sum MU$	$MU = TU_n - TU_{n-1}$
1	50	50
2	90	40 = (90 – 50)
3	120 = (50 + 40 + 30)	30
4	140	20 = (140 – 120)
5	155	15 = (155 – 140)

Illustration 5. Derive *MU* Schedule from *TU* Schedule.

Units of *X*	*TU* (utils)
1	11
2	21
3	30
4	38
5	45
6	51
7	56
8	60

Solution.

Units of *X*	*TU* (utils)	*MU* (utils)
1	11	11
2	21	10
3	30	9
4	38	8
5	45	7
6	51	6
7	56	5
8	60	4

Illustration 6. Derive *TU* Schedule from *MU* Schedule.

Amount Consumed (units)	*MU* (utils)
1	14
2	12
3	10
4	8
5	6

Solution.

Amount Consumed (units)	*MU* (utils)	*TU* (utils)
1	14	14
2	12	26
3	10	36
4	8	44
5	6	50

Illustration 7. Find Equilibrium of the consumer when he spends his income on two goods *X* and *Y*. Price of *X* is ₹ 1 and that of *Y* is ₹ 2, MU_X and MU_Y schedules is as follows:

MU_X (utils)	P_X (₹)	MU_Y (utils)	P_Y (₹)
10	1	22	2
9	1	20	2
8	1	16	2
7	1	12	2

Solution.

MU_X/P_X	MU_Y/P_Y
10	11
9	10
8	8
7	6

So, Consumer is in equilibrium when $\frac{MU_X}{P_X} = \frac{MU_Y}{P_Y} = 8$. At this point, the consumer will maximise total utility.

Illustration 8. Given P_X = ₹ 5 and P_Y = ₹ 10, find consumer's equilibrium form the following MU_X and MU_Y value.

MU_X (utils)	MU_Y (utils)
100	160
80	150
60	120
50	110

Solution.

MU_X	P_X	MU_X/P_X	MU_Y	P_Y	MU_Y/P_Y
100	5	20	160	10	16
80	5	16	150	10	15
60	5	12	120	10	12
50	5	10	110	10	11

The consumer is in equilibrium where:

$$\frac{MU_X}{P_X} = \frac{MU_Y}{P_Y} = 12$$

At this point, consumer will maximise total utility by spending his entire income on the purchase of two goods *X* and *Y*.

Illustration 9. How many units of commodity should a consumer buy to get maximum utility? Explain with the help of a numerical example.

Solution.

Unit of a commodity	*TU* (utils)	*MU* (utils)
1	6	6
2	11	5
3	15	4
4	15	0
5	14	–1

A consumer should buy 4 units of the commodity where *TU* is Maximum and *MU* is zero.

Illustration 10. A consumer consumes only two goods *X* and *Y*. His money income is ₹ 24 and the prices of Goods *X* and *Y* are ₹ 4 and ₹ 2 respectively. Answer the following questions:

(*i*) Can the consumer afford a bundle 4*X* and 5*Y*? Explain.

(*ii*) What will be the MRS_{XY} when the consumer is in equilibrium? Explain.

(Sample Paper 2009)

Solution. Given income = ₹ 24

P_X = ₹ 4

P_Y = ₹ 2

(*i*) A bundle 4X + 5Y costs 4 × 4 + 5 × 2 = ₹ 26. It is more than the income of the consumer, which is ₹ 24. So, a consumer cannot afford this bundle.

(*ii*) Consumer is in equilibrium when the following condition is satisfied:

$$MRS_{XY} = \frac{P_X}{P_Y}$$

Since $P_X = 4$ and $P_Y = 2$, we have:

$$\frac{P_X}{P_Y} = \frac{4}{2} = 2$$

$\therefore$ $MRS_{XY} = 2$ ..... in equilibrium.

Points to Remember

Consumer's equilibrium with Utility approach

1. **Utility.** It is 'want-satisfying capacity' of a commodity.
2. **Total Utility.** It is the sum total of utility derived from the consumption of all units of a commodity.

   $TU = \sum MU$
3. **Marginal Utility.** It is additional utility when one more unit of a commodity is consumed.

   $MU = TU_n - TU_{n-1}$ or $MU = \frac{\Delta TU}{\Delta Q_X}$
4. **Law of Diminishing Marginal Utility.** It states that marginal utility tends to diminish as more and more units of a commodity are consumed by a consumer.
5. **Consumer's Equilibrium.** It is defined as a situation when a consumer maximises his satisfaction given income and prices.

   Equilibrium in case of **one** commodity *X* occurs where:

   $$\frac{MU_X}{P_X} = MU_M$$

   Equilibrium in case of **two** commodities *X* and *Y* occurs where:

   $$\frac{MU_X}{P_X} = \frac{MU_Y}{P_Y} = MU_M \quad \text{or} \quad \frac{MU_X}{MU_Y} = \frac{P_X}{P_Y} = MU_M$$

   subject to $P_X.X + P_Y.Y = M$

Assumptions of Utility approach are:

(*i*) Utility is a cardinal concept.
(*ii*) Consumer's income is given.
(*iii*) Price of commodities are given and remain constant.
(*iv*) Marginal utility of money is constant.

Indifference curve approach

1. It shows different combinations of goods that yield the same level of satisfaction to the consumer. A family of indifference curves is called an *indifference map*.
2. Features of indifference curve are:
   (*i*) Downwards sloping to the right,
   (*ii*) Convex to the origin.
3. Slope of an indifference curve is called Marginal Rate of Substitution (MRS_{XY}).

Assumptions of the Indifference curve approach

(*i*) Rationality
(*ii*) Ordinality
(*iii*) Diminishing marginal rate of substitution
(*iv*) Consistency or transitivity of choice
(*v*) Monotonic preference

Budget line

1. It shows all the possible combinations of the two goods that can be bought by a consumer given income and prices of goods.
2. Slope of the budget line (MRE) is the price ratio, *i.e.*, $\frac{P_X}{P_Y}$.
3. Budget line shifts if (*i*) price of any one or both goods changes, and (*ii*) money income changes.

Properties of Indifference curve approach

(*i*) Downward sloping to the Right.
(*ii*) Convex to the Origin.
(*iii*) Do not Intersect each other.
(*iv*) A higher IC shows a higher level of satisfaction.

Consumer's equilibrium or optimal choice

1. A consumer is in equilibrium when he maximises his utility, given income and prices.
2. Equilibrium is reached at the point at *tangency* between indifference curve and budget line. Consumer equilibrium conditions are:

   $MRS_{XY} = \frac{P_X}{P_Y}$ and Diminishing *MRS*.

Test Your Knowledge

Very Short Answer Type Questions **(*1 Mark*)**

1. Define utility. (*Foreign 2014*)
2. Define total utility.

3. Define Marginal utility. (*AI 2002, Foreign 2010*)
4. Define diminishing marginal utility.
5. Define marginal rate of substitution
6. Define an indifference curve. (*Delhi 2010; AI 2014*)
7. Define budget set. (*Delhi 2011, 14*)
8. Define budget line. (*AI 2010, 2011; Foreign 2013, Delhi 2014*)
9. Define consumer's optimum/equilibrium. (*Foreign 2006, 13*)
10. Give consumer's optimum condition from utility approach in case of one good.
11. Give consumer's optimum condition from indifference curve approach.
12. Define slope of *TU* curve.
13. Define slope of budget line.
14. Define slope of indifference curve.
15. Define saturation point.
16. State the law of equi-marginal utility.
17. What does an indifference curve show? (*Foreign 2012*)
18. Define indifference map. (*Delhi 2014*)
19. What is meant by monotonic preferences? (*AI 2014*)
20. What is law of diminishing marginal utility? (*Foreign 2014*)
21. Give equation of Budget Line. (*Delhi 2015*)
22. Define utility. (*Foreign 2015*)
23. When does 'decrease' in demand take place? (*Foreign 2016*)
24. Define indifference curve. (*AI 2017*)

Multiple Choice Questions

1. In Marginal utility theory, marginal utility of money:
(*a*) Rises (*b*) Constant
(*c*) Falls (*d*) Rises and then falls

2. In Marginal utility theory, utility is:
(*a*) An ordinal concept (*b*) A cardinal concept
(*c*) Both ordinal and cardinal concept (*d*) None of the above

3. As the consumer has more units of a commodity, his total utility from the commodity:
(*a*) Increases less than in proportion, reaches a maximum and then falls
(*b*) Increases less than in proportion and then falls
(*c*) Increases more than in proportion and then reaches a maximum
(*d*) Falls, becomes zero and then negative

4. MU of the commodity when no commodity is consumed is:
(*a*) Maximum (*b*) Falling
(*c*) Constant (*d*) Rising

5. MU of the commodity becomes negative when TU of the commodity is:
(*a*) Rising (*b*) Constant
(*c*) Falling (*d*) Zero

6. When MU of the commodity is zero, slope of TU curve is:
(*a*) Zero (*b*) Rising
(*c*) Falling (*d*) Constant

7. Slope of TU curve is called:
(*a*) Marginal utility (*b*) Utility
(*c*) Average utility (*d*) None of the above

8. Saturation point means:
(*a*) TU is rising, and MU is falling (*b*) TU is falling and MU is negative
(*c*) TU is maximum and MU is zero (*d*) Falling MU curve

9. Falling MU curve shows which law?
(*a*) Law of diminishing returns
(*b*) Law of diminishing marginal rate of substitution
(*c*) Law of diminishing marginal utility
(*d*) None of the above

10. When MU is falling, TU is:
(*a*) Rising (*b*) Falling
(*c*) Not changing (*d*) Maximum

11. MRS is defined as:
(*a*) Amount of good Y given up in exchange for good X such that total utility is constant
(*b*) Amount of good X given up in exchange for good Y such that total utility is constant
(*c*) Amount of good Y given up in exchange for good X such that total utility rises
(*d*) Amount of good Y given up in exchange for good X

12. Indifference mean:
(*a*) X is preferred to Y (*b*) Y is preferred to X
(*c*) X and Y are equally preferred (*d*) None of the above

13. MRS is given by
(*a*) $\frac{\Delta X}{\Delta Y}$ (*b*) $\Delta X - \Delta Y$
(*c*) $\frac{\Delta Y}{\Delta X}$ (*d*) $\Delta Y - \Delta X$

14. Diminishing MRS means:
(*a*) Consumer wants to give up lesser units of Y in exchange for good X
(*b*) Consumer wants to give up more units of Y in exchange for good X
(*c*) Consumer wants to give up same units of Y in exchange for good X
(*d*) None of the above

15. Higher Indifference curve means:

(*a*) Consumer has more income (*b*) Price of goods have reduced

(*c*) Higher utility level (*d*) All of the above

16. A straight downward sloping indifference curve means:

(*a*) MRS is constant (*b*) MRS is increasing

(*c*) MRS is decreasing (*d*) MRS is zero

17. Decreasing slope of indifference curve is explained by:

(*a*) Law of diminishing marginal returns (*b*) Law of diminishing MRS

(*c*) Law of demand (*d*) Law of constant MRS

18. Budget set is:

(*a*) Right angled triangle formed by the budget line with the axes

(*b*) All points on the budget line

(*c*) Points inside the budget line

(*d*) Points on *Y*-axis from where budget line starts and the point on *X*-axis where budget line ends.

19.

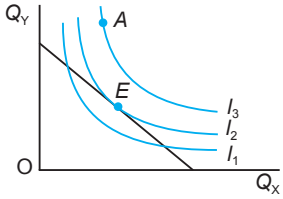

Point *A* is:

(*a*) Attainable

(*b*) Not attainable

(*c*) Desirable and attainable

(*d*) Desirable and not attainable

20. Which theory assumes ordinality of utility?

(*a*) Indifference curve theory (*b*) Marginal utility theory

(*c*) None of the above (*d*) Both (a) and (b)

21. If Marginal Rate of Substitution is constant throughout, the Indifference curve will be: (*Delhi 2015*)

(*a*) Parallel to the *x*-axis.

(*b*) Downward sloping concave.

(*c*) Downward sloping convex.

(*d*) Downward sloping straight line.

22. A consumer consumes only two goods. If price of one of the goods falls, the indifference curve: (*Foreign 2015*)

(*a*) Shifts upwards (*b*) Shifts downwards

(*c*) Can shift both upwards or downwards (*d*) Does not shift

23. When marginal utility is zero, total utility is: (*Foreign 2017*)

(*a*) Zero (*b*) Minimum

(*c*) Maximum (*d*) Negative

Short Answer Type Questions *(3/4 Marks)*

1. Define utility. Explain the relationship between *TU* and *MU* curves.

2. What is meant by consumer's equilibrium? State its conditions in case of two commodities given by the utility approach. (*Foreign 2010*)

3. Prove that indifference curves are convex to the origin.

or

Explain monotonic preferences.

4. Define budget line. What does its slope show? (*AI 2013*)

5. What will happen to budget line when

(*a*) price of good *X* falls (good *X* is shown on *x*-axis)

(*b*) price of good *Y* rises (good *Y* is shown on *y*-axis)

(*c*) money income falls.

6. List the assumptions of indifference curve approach. Differentiate between ordinal and cardinal utility. (*AI 2012*)

7. What are the properties of indifference curve approach?

8. The amount of good *X* is given with its *TU*. Calculate *MU* of it.

Amount of *X*	1	2	3	4	5
***TU* (utils)**	10	18	24	28	30

9. Given the market price of a good, how does a consumer decide as to how many units of that good to buy? Explain. (*AI 2014; Delhi 2012*)

10. Explain the law of diminishing marginal utility with the help of a utility schedule. (*Delhi 2010, 13; AI 2011*)

11. A consumer consumes only two goods *X* and *Y*. State and explain the conditions of consumer's equilibrium with the help of utility analysis. (*Delhi 2011, 14, Foreign 2014*)

or

A consumer consumes only two goods A and B and is in equilibrium. Show that when price of good B falls, demand for B rises. Answer this question with the help of utility analysis. (*Delhi 2014*)

12. Explain the conditions determining how many units of a good the consumer will buy at a given price. (*Delhi 2011*)

13. Derive the law of demand from the single commodity equilibrium condition "marginal utility = price". (*Delhi 2011*)

14. A consumer consumes only two goods *X* and *Y*. At a consumption level of these two goods, he finds that the ratio of marginal utility to price in case of *X* is higher than in case of *Y*. Explain the reaction of the consumer. (*AI 2011*)

15. Derive the inverse relation between price of a good and its demand from the single commodity equilibrium condition 'Marginal utility = Price'. (*Foreign 2011*)

16. Explain the conditions of consumer's equilibrium with the help of indifference curve analysis. (*Foreign 2011, Delhi 2014*)

17. Explain the relation between total utility and marginal utility. (*Foreign 2011*)

18. Define an indifference curve. Explain why an indifference curve is downward sloping from left to right. (*Delhi 2012*)

19. A consumer consumes only two goods X and Y and is in equilibrium. Price of X falls. Explain the reaction of the consumer through the Utility Analysis. (*AI 2012; Foreign 2014*)

20. Define an indifference map. Why does an indifference curve to the right show more utility? Explain. (*Delhi, AI 2012*)

21. A consumer consumes only two goods X and Y and is in equilibrium. Price of X rises. Explain the reaction of the consumer with the help of utility analysis. (*Foreign 2012; AI 2014*)

22. Explain why is an indifference curve downward sloping from left to right. State the conditions of consumer's equilibrium in Indifference Curve Analysis. (*Foreign 2012*)

23. Explain the distinction between Budget set and Budget line. (*Foreign 2012*)

24. Define Marginal Rate of Substitution. Explain why is an indifference curve convex? (*Delhi, Foreign 2012*)

25. Define a budget line. When can it shift to the right? (*AI 2012*)

or

Define a budget line. Explain why is it a straight line. (*Delhi 2012*)

26. What is budget set? Explain what can lead to change in budget set. (*AI 2012*)

27. What are monotonic preferences? Explain why an indifference curve to the right shows higher utility. (*Foreign 2012*)

28. State three properties of indifference curves. (*Delhi 2012*)

or

Define an indifference curve. State its three properties. (*Foreign 2012*)

29. Giving reasons, state whether the following statement is true or false.
"A budget set is a collection of such bundles of goods that give same satisfaction." (*AI 2012*)

30. Explain the law of diminishing marginal utility with the help of a total utility schedule.

or

Explain the conditions of consumer's equilibrium with the help of utility analysis. (*Delhi, AI 2013*)

31. Explain the meaning of diminishing marginal rate of substitution with the help of a numerical example. (*AI, Foreign 2013*)

32. By spending his entire income only on two goods X and Y a consumer finds that

$$\frac{\text{Marginal utility of X}}{\text{Price of X}} > \frac{\text{Marginal utility of Y}}{\text{Price of Y}}$$

Explain how will the consumer react. (*Foreign 2013*)

33. By spending his entire income only on two goods X and Y a consumer finds that

$$\frac{\text{Marginal utility of X}}{\text{Price of X}} < \frac{\text{Marginal utility of Y}}{\text{Price of Y}}$$

Explain how will the consumer react. (*Foreign 2013*)

34. A consumer consumes only two goods X and Y. Marginal utilities of X and Y are 5 and 4 respectively. The prices of X and Y are ₹ 4 per unit and ₹ 5 per unit respectively. Is the consumer in equilibrium? What will be the further reaction of the consumer? Explain. (*Delhi 2016*)

35. A consumer consumes only two goods X and Y. The marginal rate of substitution is 1, prices of X and Y are ₹ 3 and ₹ 4 per unit respectively. Is the consumer in equilibrium? What will be further reaction of the consumer? Give reason. (*Foreign 2016*)

36. A consumer consumes only two goods X and Y. The marginal utilities of X and Y are 4 and 3 respectively. Price of X and price of Y is ₹ 3 per unit. Is consumer in equilibrium? What will be further reaction of the consumer? Give reasons. (*AI 2016*)

37. Define utility. Explain the Law of Diminishing Marginal Utility. (*AI 2016*)

38. A consumer consumes only two goods X and Y. The marginal utilities of X and of Y is 3. Prices of X and Y are ₹ 2 and ₹ 1 respectively. Is consumer in equilibrium? What will be further reaction of the consumer? Give reasons. (*AI 2016*)

39. Explain the meaning of 'Budget set' and 'Budget line'. (*AI 2017*)

40. Explain with the help of a numerical example, the meaning of diminishing marginal rate of substitution. (*AI 2017*)

41. A consumer consumes only two goods. Explain the conditions of consumer's equilibrium using utility analysis. (*Delhi 2017*)

42. Explain the meaning of marginal rate of substitution. Why does it diminish as one good is substituted for the other? Explain. (*Foreign 2017*)

or

Explain the meaning of budget line. What can cause a change in it?

43. Show that demand of a commodity is inversely related to its price. Explain with the help of utility analysis. (*Delhi 2017*)

or

Why is an indifference curve negatively sloped? Explain.

Long Answer Type Questions (*6 Marks*)

1. Define Marginal utility. Explain the consumer's equilibrium with the help of utility schedule.

2. What are the conditions of consumer's equilibrium under the indifference curve approach? What changes will take place if the conditions are not fulfilled to reach equilibrium? (*AI 2010*)

3. Explain consumer's equilibrium with the help of indifference curves approach. Use diagram. (*Foreign 2010, 11, AI 2011*)

4. Explain the *three* properties of indifference curves. (*Delhi 2011, 14; AI 2013; Foreign 2014*)

5. Explain the concept of Marginal Rate of Substitution (*MRS*) by giving an example. What happens to *MRS* when consumer moves downwards along the indifference curve? Give reasons for your answer. (*Delhi 2011, AI 2014*)

6. What are monotonic preferences? Explain why is an indifference curve (*i*) Downward sloping from left to right and (*ii*) Convex. (*Delhi 2011*)

7. Explain the concepts of (*i*) marginal rate of substitution and (*ii*) budget line equation with the help of numerical examples. (*AI 2011*)

8. Explain the conditions of consumer's equilibrium using marginal utility analysis. (*Delhi 2010*)

9. Explain the conditions of consumer's equilibrium under indifference curve analysis. (*Delhi 2010, 12; AI, Foreign 2013*)

10. Giving numerical examples, explain the following:
(*i*) Budget set
(*ii*) Marginal rate of substitution (*Delhi 2012*)

11. Explain why is an indifference curve (*a*) downward sloping and (*b*) convex. (*AI 2014*)

12. Explain the conditions of consumer's equilibrium in the Indifference Curve Analysis and explain the rationale behind these conditions. (*Foreign 2014*)

13. Explain the conditions of consumer's equilibrium with the help of the indifference curve analysis. (*Delhi 2014*)

14. A consumer consumes only two goods X and Y both priced at ₹ 3 per unit. If the consumer chooses a combination of these two goods with Marginal Rate of Substitution equal to 3, is the consumer in equilibrium? Give reasons. What will a rational consumer do in this situation? Explain. (*Delhi 2015*)

or

A consumer consumes only two goods X and Y whose prices are ₹ 4 and ₹ 5 per unit respectively. If the consumer chooses a combination of the two goods with marginal utility of X equal to 5 and that of Y equal to 4, is the consumer in equilibrium? Give reasons. What will a rational consumer do in this situation? Use utility analysis. (*Delhi 2015*)

15. A consumer consumes only two goods, each priced at Rupee one per unit. If the consumer chooses a combination of the two goods with Marginal Rate of Substitution equal to 2, is the consumer in equilibrium? Give reasons. Explain what will a rational consumer do in this situation. (*Foreign 2015*)

or

A consumer consumes only two goods X and Y whose prices are ₹ 2 and ₹ 1 per unit respectively. If the consumer chooses a combination of the two goods with marginal utility of X being 4 and that of Y also being 4, is the consumer in equilibrium? Give reasons. Explain what will a rational consumer do in this situation. Use Marginal Utility Analysis. (*Foreign 2015*)

16. Explain the conditions of consumer's equilibrium using indifference curve analysis. (*Delhi 2016*)

17. Explain three properties of indifference curves. (*AI 2016*)

18. A consumer consumes only two goods X and Y. Explain the conditions of consumer's equilibrium using Marginal Utility Analysis. (*Foreign 2016*)

Answers

Multiple Choice Questions

1. (*b*)	**2.** (*b*)	**3.** (*a*)	**4.** (*a*)	**5.** (*c*)	**6.** (*a*)	**7.** (*a*)	**8.** (*c*)
9. (*c*)	**10.** (*a*)	**11.** (*a*)	**12.** (*c*)	**13.** (*c*)	**14.** (*a*)	**15.** (*c*)	**16.** (*a*)
17. (*b*)	**18.** (*a*)	**19.** (*d*)	**20.** (*a*)	**21.** (*d*)	**22.** (*d*)	**23.** (*c*)	

❑❑

3 Demand

Chapter Scheme

3.1 Meaning and Features of Demand

3.2 Demand Function

3.3 Factors Affecting Individual Demand for a Good

3.3.1 Price of the Commodity

3.3.2 Price of Other Goods

3.3.3 Income of the Consumer

3.3.4 Consumer's Tastes and Preferences

3.3.5 Future Expectations of Buyers

3.4 Law of Demand

3.4.1 Definition and Assumptions of the Law of Demand

3.4.2 The Demand Schedule and the Demand Curve

3.4.3 Reasons Behind Downward Slope of the Demand Curve

3.5 From Individual Demand to Market Demand

3.6 Change in Quantity Demanded (Movement) vs. Change in Demand (Shift) of Demand Curve

3.6.1 Movement: Change in Quantity Demanded

3.6.2 Shift: Change in Demand

3.6.3 Difference between Movement and Shift of the Demand Curves

- **Solved Numerical Problems**
- **Points to Remember**
- **Test Your Knowledge**
- **Answers to MCQs**

3.1 MEANING AND FEATURES OF DEMAND

Demand refers to entire relationship between price and quantity.

Quantity demanded refers to the particular quanity which buyers are willing and able to buy on a given price during a given period of time.

Demand for a commodity is defined as the quantity of that commodity which a consumer is willing to buy at a particular price during a particular period of time.

For example: a consumer demands 2 kg of wheat in a *month* at the *price* of ₹ 20 per kg is a demand statement. This is a complete example of demand for a commodity as it has all the three components of demand—quantity, price and time.

The main ***features*** of demand for a commodity are:

(*a*) Demand depends upon **utility of the commodity.** A consumer is rational and demands only those commodities which provide utility.

(*b*) Demand always means **effective demand** *i.e.*, demand for a commodity or the desire to own a commodity should always be backed by purchasing power and willingness to spend.
(*c*) Demand is a **flow concept,** *i.e.*, so much per unit of time.
(*d*) Demand means demand for **final consumer goods.**
(*e*) Demand is a **desired** quantity. It shows consumer's wish or need to buy the commodity.

3.2 DEMAND FUNCTION

It shows the functional relationship between demand for a commodity and its determinants. It can be expressed as:

$$D_X = f(P_X, P_Z, Y, T, E, N, Y_d)$$

where,

D_X = Demand for commodity X
P_X = Price of commodity X
P_Z = Prices of related goods
Y = Income of consumer
T = Taste and preferences of consumer
E = Future expectation
N = No. of consumers
Y_d = Distribution of income

3.3 FACTORS AFFECTING INDIVIDUAL DEMAND FOR A GOOD

There are following factors which affect demand for a commodity:

3.3.1 Price of the Commodity

There is **inverse relationship** between price of a commodity and demand for a commodity. In general, demand for a commodity is more at lower price and less at a higher price and vice versa. But this relationship does not exist in giffen goods. In case of giffen goods there is direct relationship between price and demand (giffen goods discussion is not in syllabus).

3.3.2 Prices of Other Goods

Demand for good *x* is influenced by the prices of other good (*z*). It is called **cross price demand.**

$$D_X = f(P_Z), \text{ ceteris paribus}$$

The relationship depends upon the relation between two goods *x* and *z*. Two situations can arise:

(*a*) When *X* and *Z* are Substitutes

Substitute goods are those which are an alternative to one another in consumption. They satisfy same human want with equal ease. *Examples* are: tea or coffee; wheat or rice;

ink pen or ball pen; a Maruti car or a Zen car, Pepsi or Coca Cola, Lux Supreme or Lifebuoy Gold. This substitute relationship arises because the goods have a similar technology or have a similar price.

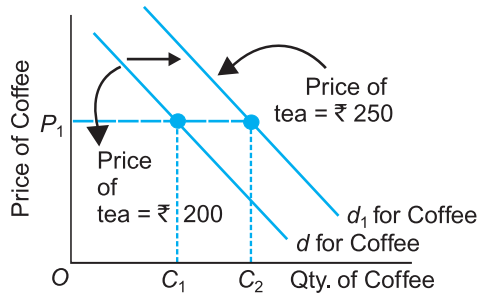

Fig. 3.1 Demand Curve when X and Z are Substitutes

Example. If the price of tea rises from ₹ 200 to ₹ 250 per kg it would cause an increase in demand for coffee from C_1 units to C_2 units at price OP_1. Fig. 3.1 illustrates a rightward shift in the demand curve to coffee from d to d_1 when the goods tea and coffee are substitutes.

An increase in the price of a substitute good increases the quantity demanded of the other good. If there is an increase in the price of a substitute good, the demand curve shifts rightward.

Thus, **demand for a good usually moves in the same direction to a change in price of its substitutes.**

(*b*) When *X* and *Z* are Complements

Complementary goods are those which are jointly used or consumed together to satisfy a want. *Examples* are: tea and sugar; car and petrol; pen and ink; bread and butter; cigarettes and cigarette lighter; compact disc player and compact discs.

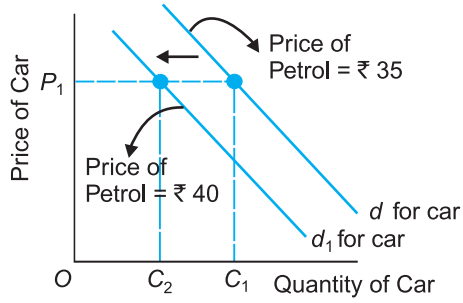

Fig. 3.2 Demand Curve when X and Z are Complements

Thus, demand for a good moves in the opposite direction to a change is price of its complementary good.

Example. If price of petrol rises from ₹ 35 to ₹ 40 a litre, then quantity demanded of car will reduce from C_1 to C_2 units at price of rate OP_1, other things remaining the same. This is graphically shown in Fig. 3.2 There is a leftward shift of the demand curve of car from d to d_1 when the two goods are complementary. That is, if there is increase in the price of complementary good, the demand curve shifts leftward.

3.3.3 Income of the Consumer

Changes in money of the consumer changes the budget constraint facing the consumer, causing him to change his demand for goods. It is called **income demand**. Symbolically,

$$D_X = f(Y), \text{ ceteris paribus}$$

How a change in the income will affect the demand for a good depends upon the **type of the good:**

(*a*) If ***x* is a normal good** then with an increase in income, consumer buys more of the good. **Goods whose demand rises when income rises are called normal goods. Example:** clothes, books, etc.

(*b*) If ***x* is an inferior good** then an increase in income causes its demand to decrease. This is because as income rises, purchasing power rises and consumers substitute more superior goods for inferior goods. **Goods whose demand falls when income rises are called inferior goods.** *Example:* Coarse cereals.

Graphically, the relationship between quantity demanded of good *x* and income of the consumer is shown as in Fig 3.3

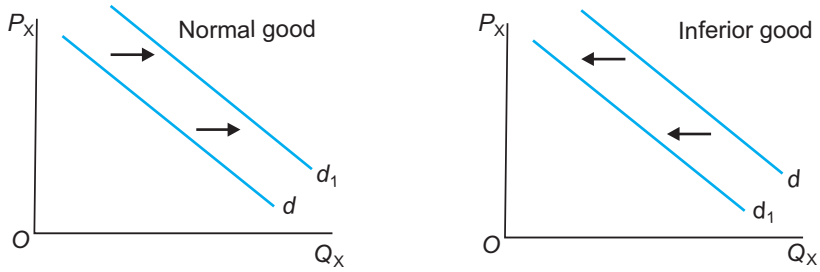

Fig. 3.3 Effect of Rise in Income on Demand

The figure shows that in case of normal goods as income rises, demand increases and in case of inferior goods as income rises, demand decreases.

3.3.4 Consumer's Tastes and Preferences

Any change in consumer's tastes causes demand to change. If there is a change in tastes in favour of a good, then it will lead to increase in demand and any unfavourable change will lead to decrease in demand.

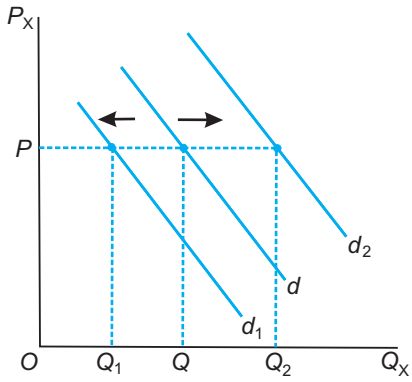

Fig. 3.4 Shift of Demand Curve: Due to change in tastes and preferences.

The relationship is shown graphically by shifts of demand curve in Fig 3.4.

Increased preference for a good is shown by increase in demand, *i.e.*, rightward shift of demand curve from d to d_2. It shows that more is demanded at each price. At price OP, the consumer will now demand a larger quantity OQ_2 compared to OQ (OQ is the amount demanded before the change in taste). Decreased preference for a good is shown by decrease in demand, *i.e.*, leftward shift of demand curve from d to d_1. It shows that less is demanded at each price. At price OP, the consumer will now demand a smaller quantity OQ_1 compared to OQ.

3.3.5 Future Expectations of Buyers

Future expectation is also one of the factor which causes change in demand. If it is expected by the consumer that the price of the commodity will rise in future, he will start buying more units of the commodity in the present, at the existing price. Similarly, if he expects that price will fall in future, he will buy less quantity of the commodity in the

present, even if the price, in present is less than the price in past.

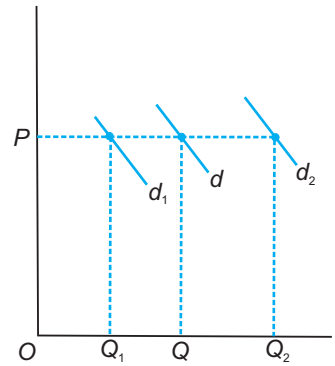

Fig. 3.5 Shift of Demand Curve: Due to change in expectations of buyers.

The relationship is shown graphically by shifts of demand curve in Fig. 3.5.

The figure shows that if consumers expect rise in future price of the commodity they buy more units in present (Q to Q_2) at existing price (P) and demand curve shifts to the right (d to d_2). But if it is expected that price will fall in future, they buy less units in present (Q to Q_1) at existing price (P) and the demand curve shifts to the left (d to d_1).

3.4 LAW OF DEMAND

3.4.1 Definition and Assumptions of the Law of Demand

Definition. There is a definite inverse relationship between the price of the good and the quantity demanded of that good if other things remain constant. Symbolically,

$$D_X = f(P_X), \textit{ ceteris paribus}$$

where,

D_X = Quantity demanded of good X

P_X = Price of the good X

The law of demand states that if remaining things are constant then as price of a commodity increases demand for the commodity decreases and as price of a commodity decreases demand for the commodity increases. Suppose a consumer is willing to buy 100 units of a commodity when its price is ₹ 10 per unit. As price of the commodity increased to ₹ 15 per unit then consumer is willing to buy 80 units of the commodity and vice versa. It shows definitely inverse relation between price and demand for the commodity.

Linear Demand Curve and its Slope

Linear demand curve equation is given as:

$$q = a - bp$$

where

p = Price (an independent variable)

a = **Intercept the demand curve makes with horizontal or quantity axis.**

b = **Slope of the demand curve or the rate at which demand curve slopes downward. It is $\frac{\Delta p}{\Delta q}$. It measures the rate at which demand changes with respect to its price.**

q = Quantity (the dependent variable)

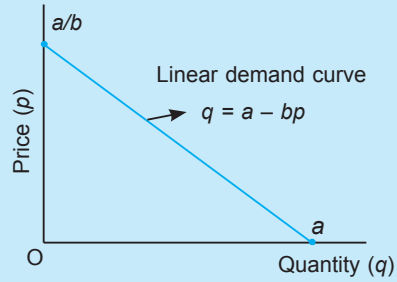

Remember

(*i*) when $p = 0$, $q = a - b \,.\, \text{zero}$

$\Rightarrow q = a$

(*ii*) when $q = 0$ $\quad zero = a - b \,.\, p$

$\Rightarrow p = a/b$

These two values are shown graphically.

Assumptions of the law of demand

The law is valid only when the following assumptions hold:

(*a*) The price of the related goods remains the same.

(*b*) The income of the consumers remains unchanged.

(*c*) Tastes and preferences of the consumers remain the same.

(*d*) All the units of the goods are homogeneous.

(*e*) Commodity should be a normal good.

3.4.2 The Demand Schedule and the Demand Curve

The tabulation presentation of the law of demand is called the demand schedule. Table 3.1 shows a hypothetical demand schedule for wheat.

Table 3.1 **Demand Schedule for Wheat**

Price (₹ per kg)	Quantity Demanded (kg per month)	Reference Point (Fig. 3.6)
20	6	*A*
30	5	*B*
40	4	*C*
50	3	*F*

Demand Schedule

It is a tabular presentation showing the different quantities of a good that buyers of the good are willing to buy at different prices during a given period of time.

The demand schedule shows an inverse relationship between price and the quantity demanded. The consumer is willing to pay 50 rupees per kg to buy 3 kg of wheat each month. If the price reduces to 40 rupees per kg, he would be willing to buy an additional one kg per month and so on. This implies that lower the price more will be the demand and vice-versa.

Demand Curve

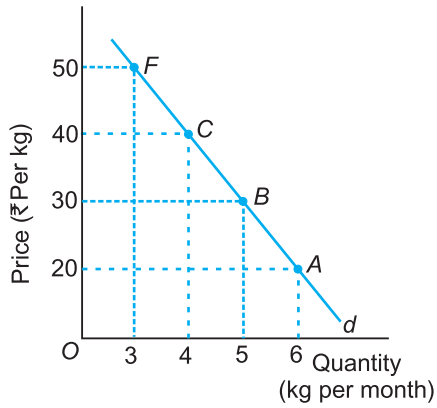

Fig. 3.6 The Demand Curve

The graphical representation of the demand function is called a demand curve. In Fig. 3.6 demand curve for wheat is drawn which shows different quantities of wheat demanded at different prices in a month.

The demand curve, *d*, slopes downward to the right or is negatively sloped. This law of downward sloping demand has been empirically tested and verified. The independent variable (price) is measured along the *y-axis* and dependent variable (quantity) is measured along the *x-axis*. The demand curve shows the quantity demanded by the consumers at each price.

3.4.3 Reasons behind Downward Slope of the Demand Curve

The demand curve obeys the law of demand which states that there is an inverse relationship between price and quantity demanded of a good. The reasons behind downward slope of the demand curve or why more of a good is purchased as its price falls are:

(*a*) **Law of Diminishing Marginal Utility.** This law was formulated by Marshall and it states that as the consumer has more and more of a good its marginal utility to him goes on declining. A consumer is not interested in buying more units of the same commodity at the same price. Instead, he is ready to pay a price equal to his marginal utility and marginal utility goes on diminishing. In other words, consumer is willing to pay a lesser price for more units of a good. This implies that demand curve is downward sloping.

(*b*) **Substitution Effect. Substitution effect means with fall in the price of a good, consumer feels a rise in relative price of other goods, which in turn leads to more demand for the good.** When the price of a good rises, consumer buys more of substitute goods and less of the good whose price has risen. This shows inverse relationship between price and quantity demanded. Substitution effect is defined as change in the optimal quantity of a good when its price changes and the consumer's income is adjusted so that consumer can just buy the bundle he was buying before the price change.

(*c*) **Income Effect. Income effect means with fall in the price of a good, consumer's real income or purchasing power rises and he demands more units of the good (normal good).** Thus, when price falls, demand rises. Income effect is defined as the change in the optimal quantity of a good when the purchasing power changes consequently upon a change in the price of the good.

(*d*) **New Consumers Creating Demand.** As price of a commodity falls, new consumer class appears, who can now afford the commodity. Thus, the total demand for the commodity increases, *i.e.*, with fall in price, quantity demanded rises.

3.5 FROM INDIVIDUAL DEMAND TO MARKET DEMAND

1. Definition and Factors Affecting Individual and Market Demand

An individual demand means quantity demanded of a good by an individual

consumer at various prices per time period. Market Demand is the aggregate of the quantities demanded by all consumers in the market at different prices per time period.

Factors influencing individual and market demand are shown in Table 3.2.

Table 3.2 **Factors Affecting Individual and Market Demand**

Individual Demand	Market Demand
1. Price of the good	1. Price of the good
2. Price of other good	2. Price of other good
3. Income of the consumer	3. Income of the consumers
4. Tastes and preferences of consumer	4. Tastes and preferences of consumers
5. Expectations of buyers	5. Expectations of buyers
	6. Number of consumers in the market
	7. Distribution of Income
	8. Age and sex composition of population

The first five factors affecting individual and market demand are the same as given on earlier pages. Some additional factors affecting *market demand* are:

6. **Number of Consumers in the Market.** More the consumers in the market, more will be the market demand for the commodities.
7. **Distribution of Income.** More even the distribution of income in a country, more will be the market demand for the commodity.
8. **Age and Sex Composition of Population.** The age group and sex composition of the consumers decide the pattern of market demand.

2. Individual and Market Demand Schedule and Curve

Let there be two households *A* and *B* in the market for wheat. By aggregating or summing their individual demands, market demand is obtained. It is shown in Table 3.3.

Table 3.3 **Individual and Market Demand Schedule**

Price (₹ per kg)	Individual Demand Schedule for wheat (kg per month)		Market Demand Schedule (kg per month) $Q_A + Q_B$
	Q_A	Q_B	
2	4	5	9
4	3	4	7
6	2	3	5
8	1	2	3

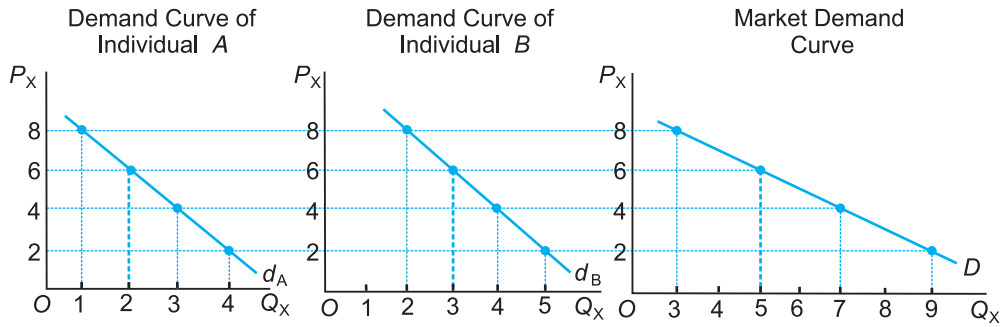

Fig. 3.7 Individual Demand Curves and Market Demand Curve

Graphically, the market demand curve is a **horizontal** summation of the two individual demand curves. The derivation of the market demand curve is shown in Fig. 3.7.

where

d_A and d_B = Individual demand curves for two consumers *A* and *B*.

D = Market demand curve. It is the lateral or horizontal summation of d_A and d_B curves at each and every price. It obeys the law of downward sloping demand.

3.6 CHANGE IN QUANTITY DEMANDED (MOVEMENT) VS. CHANGE IN DEMAND (SHIFT) OF DEMAND CURVE

3.6.1 Movement: Change in Quantity Demanded

A movement along the demand curve is caused by a change in the price of the good, other things remaining constant. It is also called **change in quantity demanded** of the commodity. Movement is always along the same demand curve, *i.e.*, no new demand curve is drawn. Movement along a demand curve can bring about:

(*a*) Expansion of demand, or (*b*) Contraction of demand

Extension of Demand or Contraction of Demand. *Expansion or Extension of demand* refers to rise in demand due to fall in the price of the good. *Contraction of demand* refers to fall in demand due to rise in the price of the good.

Extension or contraction of demand can be shown with the help of original and revised demand schedules as given in Table 3.4.

Table 3.4 **Original Demand Schedule**

Price (₹)	Quantity (Units)	Reference Point
3	90	*A*

Revised Demand Schedule

Contraction			Expansion or Extension		
Price	Quantity	Ref. Point	Price	Quantity	Ref. Point
4	80	*B*	2	100	*C*

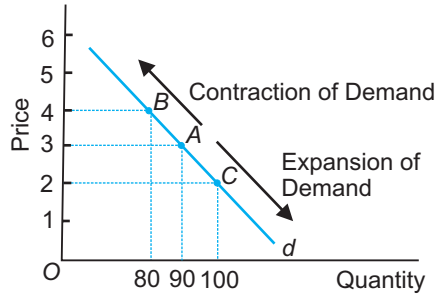

Fig. 3.8 Movement along Demand Curve

Movement along a demand curve is graphically illustrated in Fig. 3.8. Point *A* on the demand curve *d*, is the original situation. An **upward** movement from point *A* to a point such as point *B* shows contraction or lesser quantity demanded at a higher price. A **downward** movement from point *A* to a point such as point *C* shows expansion or more quantity demanded at a lower price.

3.6.2 Shift: Change in Demand

A shift of the demand curve is caused by changes in factors other than price of the good. A change in factors causes shift of the demand curve. It is also called **change in demand.** In a shift, a new demand curve is drawn. A shift of the demand curve can bring about:

(*a*) *Increase* in demand, or
(*b*) *Decrease* in demand.

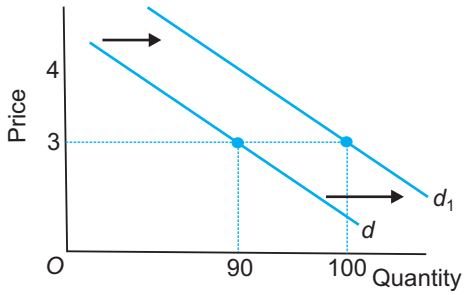

Fig. 3.9 Shift in Demand Curve: Increase in Demand

(*a*) Increase in Demand. It refers to more demand at a given price. The *causes* of increase in demand are:

(*i*) Increase in the income of the consumers in case of normal goods.
(*ii*) Decrease in the income of the consumers in case of inferior goods.
(*iii*) Increase in the price of substitute goods.
(*iv*) Fall in the price of complementary goods.
(*v*) Consumers' taste becoming stronger in favour of the good.

Increase in demand can be shown with a demand schedule given in Table 3.5 and graphically as in Fig. 3.9.

Table 3.5 **Increase in Demand**

Price (₹)	Quantity (Units)
3	90
3	100

In the figure, *d* is the original demand curve. An increase in demand is shown by **rightward** shift of the demand curve from *d* to d_1. An increase in quantity demanded shows that at original price of ₹ 3, more units (100 units) of the good are demanded. In the original situation 90 units were demanded.

(*b*) Decrease in Demand. It refers to less demand at the given price. It occurs due to unfavourable changes in factors other than the price of the good. The *causes* of decrease in demand are:

(*i*) Fall in the income of the consumers in case of normal goods.

(*ii*) Rise in the income of the consumers in case of inferior goods.

(*iii*) Fall in the price of substitute goods.

(*iv*) Rise in the price of complementary goods.

(*v*) Consumers' taste becoming unfavourable towards the good.

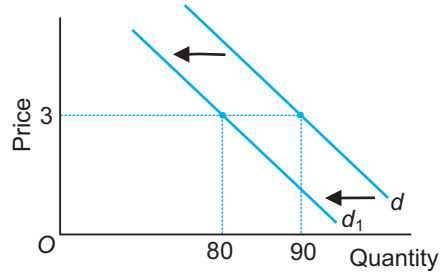

Fig. 3.10 Shift in Demand Curve: Decrease in Demand

Decrease in demand can be shown with the help of a demand schedule given in Table 3.6 and graphically as in Fig. 3.10.

Table 3.6 **Decrease in Demand**

Price (₹)	Quantity (Units)
3	90
3	80

In the figure, *d* is the original demand curve. A decrease in demand is shown by a **leftward** shift of the demand curve from *d* to d_1. A decrease in demand shows that at the original price of ₹ 3, lesser units (80 units) of the good are demanded. In the original situation 90 units were demanded. Table 3.7 summarises the difference in the causes of shift in the demand.

Table 3.7 **Difference in the Causes of Shift in the Demand Curve**

Increase in Demand (Upward or rightward shift in demand)	Decrease in Demand (Downward or leftward shift in demand)
1. Increase in the income of the consumers in case of normal goods.	1. Decrease in the income of the consumers.
2. Decrease in the income of the consumer in case of inferior goods.	2. Increase in the income of the consumer in case of inferior goods.
3. Increase in the price of substitute goods.	3. Decrease in the price of substitute goods.
4. Fall in the price of complementary goods.	4. Rise in the price of complementary goods.
5. Changes in tastes and preferences in favour of a commodity.	5. Changes in tastes and preferences against a commodity.

3.6.3 Difference between Movement and Shift of the Demand Curves

The difference between shift and movement in the demand curve is summarised in Tables 3.8 and 3.9.

Table 3.8 **Difference between Increase in Demand and Expansion of Demand**

Increase in Demand	Expansion of Demand
1. It refers to shift of a demand curve.	1. It refers to movement along a demand curve.
2. In this, there is a rightward shift of the demand curve.	2. In this, the consumer moves to the right or downwards on the same demand curve.
3. It is due to: (*a*) increase in consumers' income. (*b*) increase in the price of substitute goods. (*c*) fall in the price of complementary goods. (*d*) favourable changes in consumer' s taste for this good.	3. It is due to fall in the price of the commodity.
4. Increase in demand is defined as the rise in demand at the *same* price of the commodity.	4. Expansion of demand is defined as rise in demand due to *fall* in price of the commodity.
5. Graphical representation: 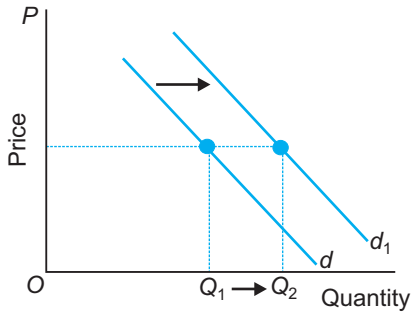	5. Graphical representation: 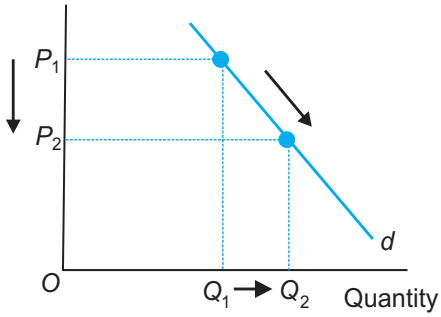
6. Numerical example:	6. Numerical example:

P_X (₹)	Q_X (units)
3	90
3	100

P_X (₹)	Q_X (units)
3	90
2	100

Table 3.9 **Difference between Decrease in Demand and Contraction of Demand**

Decrease in Demand	Contraction of Demand
1. It refers to shift of a demand curve.	1. It refers to movement along a demand curve.
2. In this. there is a *leftward* shift of the demand curve.	2. In this the consumer moves to the *left* or upwards on the same demand curve.
3. It is due to: (*a*) fall in consumers' income. (*b*) fall in the price of substitute goods.	3. It is due to rise in the price of the commodity.

(*c*) rise in the price of complementary goods.

(*d*) unfavourable changes in consumer's taste for this good.

4. It is defined as *fall* in demand at the same *price* of the commodity.

5. Graphical representation:

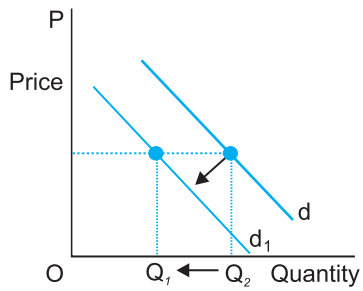

6. Numerical example:

P_X(₹)	Q_X(units)
3	90
3	80

4. It is defined as *fall* in demand due to *rise* in price of the commodity.

5. Graphical representation:

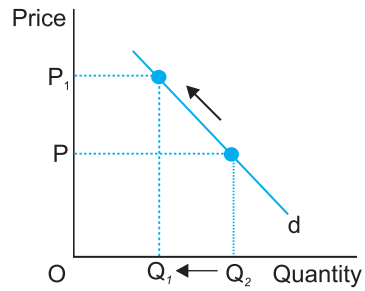

6. Numerical example:

P_X (₹)	Q_X (units)
3	90
4	80

SOLVED NUMERICAL PROBLEMS

Illustration 1. Find the demand schedule of firm *N* from the following data:

Price (₹)	Firm *M* (units)	Firm *R* (units)	Firm *N* (units)	Market Demand
10	20	10	—	58
9	25	15	—	62
8	30	20	—	75
7	35	25	—	82
6	40	30	—	90
5	45	35	—	105

Solution. The demand schedule of firm *N* can be obtained by the formula:

Demand of firm *N* = Market demand − (Demand of firm *M* + Demand of firm *R*).

Price (₹)	Firm *N*
10	58 − 30 = 28
9	62 − 40 = 22
8	75 − 50 = 25
7	82 − 60 = 22
6	90 − 70 = 20
5	105 − 80 = 25

Illustration 2. Calculate market demand from the following information:

Price (₹)	Individual Demand Schedule			Market Demand
	Firm *A* (units)	Firm *B* (units)	Firm *C* (units)	
4	5	8	10	—
3	6	11	12	—
2	7	12	13	—
1	8	15	14	—

Solution. Market demand is obtained by the formula:

Market demand = Demand by firm *A* + Demand by firm *B* + Demand by firm *C*.

Price (₹)	Market Demand (Units)
4	5 + 8 + 10 = 23
3	6 + 11 + 12 = 29
2	7 + 12 + 13 = 32
1	8 + 15 + 14 = 37

Illustration 3. Let there be three consumers in the market. Their demand functions are

$d_1(P) = 20 - 0.2\ P$

$d_2(P) = 10 - 0.6\ P$

$d_3(P) = 15 - 0.2\ P$

Calculate market demand function.

Solution. Market demand function is obtained by adding three individual demand function

$$dm\ (P) = d_1\ (P) + d_2\ (P) + d_3\ (P) = 20 + 10 + 15 - [0.2 + 0.6 + 0.2]P$$
$$= 45 - P$$

Illustration 4. Determine how the following changes will affect market demand curve for a product.

(*a*) A new steel plant comes up in Jharkhand. Many people who were previously unemployed in the area are now employed. How will this affect the demand curve for colour TV and Black and White TV in the region?

(*b*) In order to encourage tourism to Goa, the Government of India suggests Indian Airlines to reduce air fare to Goa from the four major cities, Chennai, Kolkata, Mumbai and New Delhi. If the Indian Airlines reduces the air fare to Goa, how will this affect the market demand curve for air travel to Goa?

(*c*) There are train and bus services between New Delhi and Jaipur. Suppose that the train fare between the two cities comes down. How will this affect the demand curve for bus travel between the two cities.

Solution.

(*a*) If a new steel plant comes up in Jharkhand, it will give employment to people. This will raise income of the people. TV, whether coloured or black-white, are normal goods. With increase in income, demand curve for TV will increase. It is shown by rightward shift of demand curve.

(*b*) If the Indian Airlines reduces the air fare to Goa, it will increase the number of tourists. More the number of tourist, more will be market demand for air travel to Goa.

(*c*) Train and bus services between New Delhi and Jaipur are substitutes. If the train fare falls, then the demand for bus travel will decrease. It is shown by leftward shift of the demand curve.

Illustration 5. Let linear demand function be given as: $q = 40 - 10\ P$.

(*a*) Derive market demand function when there are 50 consumers in the market.

(*b*) Calculate quantity demanded for an individual consumer at $P = 2$

Solution.

(*a*) $q = 40 - 10\ P$

Market demand, $D = q.50$

$= (40 - 10P).50$

$= 2000 - 500P$

(*b*) $q = 40 - 10P$

when $P = 2$

$q = 40 - 10 \times 2$

$\therefore \quad q = 20$

Illustration 6. There are four consumers of a fruit called *Smile*. They are Isha, Ifraah, Illa and Ibema. Their demand curves for *Smile* are given below. Derive the market demand curve.

Price (₹)	Quantity Demanded by Isha (units)	Quantity Demanded by Ifraah (units)	Quantity Demanded by Illa (units)	Quantity Demanded by Ibema (units)
1	16	7	15	8
2	11	6	12	6
3	7	5	9	4
4	4	4	6	2
5	2	3	3	0
6	1	2	0	0

Solution. Market Demand Schedule

Price (₹)	Market Demand (Units)	Reference Print
1	16 + 7 + 15 + 8 = 46	A
2	11 + 6 + 12 + 6 = 35	B
3	7 + 5 + 9 + 4 = 25	C
4	4 + 4 + 6 + 2 = 16	E
5	2 + 3 + 3 + 0 = 8	F
6	1 + 2 + 0 + 0 = 3	G

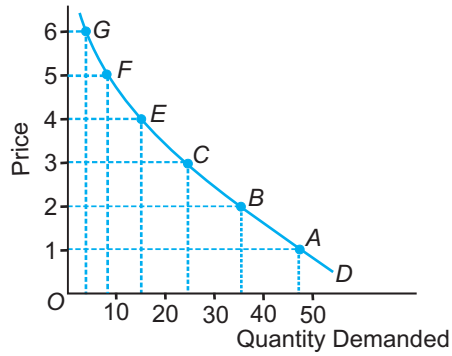

According to values, plot the market demand curve **D** as shown in the figure.

Illustration 7. Suppose there are three consumers in a particular market: Leander, Andre and Tim. Their demand schedules are given in the following table:

Price (₹)	Quantity Demanded by Leander (Units)	Quantity Demanded by Andre (Units)	Quantity Demanded by Tim (Units)
1	60	55	24
2	50	40	13
3	40	25	5
4	30	10	0
5	20	0	0

(*a*) Derive the market demand schedule and plot the market demand curve.

(*b*) Suppose Andre drop out of the market. Derive the new market demand curve.

(*c*) Suppose Andre stays in the market and another person Marat joins the market, whose quantity demanded at any given price is half of that of Leander. Derive the new market demand curve.

Solution.

(*a*) Market Demand Schedule

Price (₹)	Market Demand (Units)	Reference point
1	60 + 55 + 24 = 139	*M*
2	50 + 40 + 13 = 103	*N*
3	40 + 25 + 5 = 70	*O*
4	30 + 10 + 0 = 40	*P*
5	20 + 0 + 0 = 20	*R*

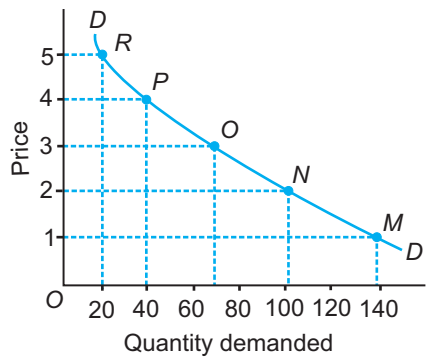

DD is the market demand curve.

(*b*) If Andre backs and the new market demand schedule is:

Price (₹)	Market Demand (Units)	Reference point
1	60 + 24 = 84	*A*
2	50 + 13 = 63	*B*
3	40 + 5 = 45	*C*
4	30 + 0 = 30	*E*
5	20 + 0 = 20	*F*

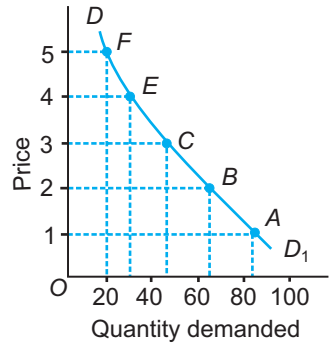

DD_1 is the new market demand curve.

(*c*) The new market demand schedule with Marat joining the market is:

Price (₹)	Market Demand (Units)	Reference point in the diagram
1	60 + 55 + 24 + 30 = 169	*a*
2	50 + 40 + 13 + 25 = 128	*b*
3	40 + 25 + 5 + 20 = 90	*c*
4	30 + 10 + 0 + 15 = 55	*e*
5	20 + 0 + 0 + 10 = 30	*f*

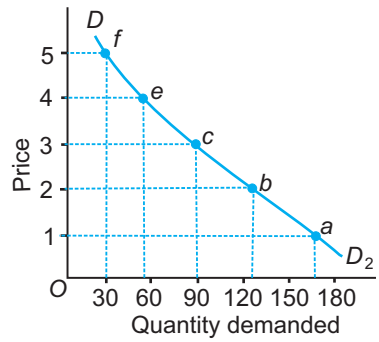

DD_2 is the new market demand curve.

Points to Remember

Meaning of Demand

1. The demand for a commodity is the quantity of the commodity which the consumer is willing to buy at a certain price during any particular period of time.
2. In economics, demand means effective demand which means there should be *desire* to own the good, *sufficient money* to buy it and *willingness* to spend the money.

Factors Affecting Individual Demand for a Good

Price of other goods

(*i*) An increase in price of substitute will increase the demand of the other good or shift the demand curve rightward and the vice versa.

(*ii*) An increase in the price of a complementary good will lead to decrease in demand of the other good or shift the demand curve leftward and vice versa.

Income of the Consumer

(*i*) If the good is a normal good, then an increase in income will increase its demand and vice versa.

(*ii*) If the good is inferior, an increase in income will decrease its demand and vice versa.

Consumer's Tastes and Preferences

Favourable change in taste will increase the demand for the good and vice versa.

Expectations of Buyers

Expectation of fall in price in future will fall the demand for the good in present and vice versa.

Law of Demand and Slope of Demand Curve

1. The law of demand states that there is an inverse relationship between price and quantity bought of a commodity, *ceteris paribus*.
2. The assumptions of the law of demand are that P_Z, Y T and E are constant.
3. The demand schedule gives the data on changes in quantity bought at different prices in a particular time period.
4. Data is plotted on a price-quantity demanded axis to derive the demand curve.
   The demand curve slopes downward because of:
   (*i*) law of diminishing marginal utility (as given by Marshall),
   (*ii*) income effect,
   (*iii*) substitution effect, and
   (*iv*) new consumers creating demand.
   (*v*) different uses.
5. Slope of demand curve = $\frac{\Delta P}{\Delta Q}$

From Individual Demand to Market Demand

1. Individual demand is the demand on the part of a single consumer at various prices per time period. Market demand is the aggregate of the demand of all the consumers taken together at various prices per time period.
2. Factors influencing the individual demand are price of the good, price of related goods, income of the consumers and tastes of the consumers.
   The three additional factors determining the market. demand are
   (*i*) number of consumers in the market,
   (*ii*) distribution of income, and
   (*iii*) age and sex composition of the population.
3. Market demand curve is constructed by *horizontally* summing all the individual demand curves at each and every price.

Change in Quantity Demanded (Movement) *vs.* Change in Demand (Shift) of Demand Curve

1. Movement along a demand curve occurs due to changes in the price of the good (P_X) itself.
   Shift of the demand curve occurs due to changes in
   (*i*) price of other good (P_Z),
   (*ii*) income of the consumers (Y), or
   (*iii*) tastes of the consumers (T).
2. Movement can be expansion or contraction of demand whereas shift can be increase or decrease in demand. (See Tables 3.7 to 3.9)

Test Your Knowledge

Very Short Answer Type Questions *(1 Mark)*

1. What is demand for a commodity?

2. Define law of demand. What are the underlying assumptions?

3. What are substitute goods?

4. Define individual demand curve.

5. Define market demand curve.

6. Define inferior goods.

7. When does a consumer buy less of a commodity at a given price?

8. If the demand for good *Y* increases as the price of another good *X* rises, how are the two goods related?

9. If the quantity demanded of a commodity *X* decreases as the household income increases, what type of good is *X*?

10. What happens to the demand for a substitute good when the price of the commodity falls?

11. State any one factor that causes an increase in the demand of a good.

12. What is meant by inferior good in economics? (*AI 2010, Delhi 2012*)

13. When is a good called a normal good? (*AI 2006, 08; Delhi 2012*)

14. When demand for a good falls due to rise in its own price, what is the change in demand called?

15. What is decrease in demand/increase in demand?

16. Why is demand for water inelastic? (*Delhi 2010*)

17. What is meant by demand in economics? (*Foreign 2010*)

18. Define market demand. (*Delhi, Foreign 2011*)

or

What is market demand? (*Delhi 2012, AI 2012*)

19. Give one reason for a shift in demand curve. (*AI 2012*)

20. Give the meaning of market demand. (*Delhi 2013*)

21. What does a rightward shift of demand curve indicate? (*AI 2013*)

22. Give one reason for a rightward shift of demand curve. (*Foreign 2013*)

23. Give one reason for a leftward shift in demand curve. (*Foreign 2013*)

24. What is a normal good? (*Foreign 2013*)

25. When does 'increase' in demand take place? (*Delhi 2016*)

26. When does 'change in demand' take place? (*AI 2016*)

27. State the law of demand. (*Foreign 2017*)

28. Define market demand. (*Delhi 2017*)

Multiple Choice Questions

1. What kind of relationship exists between demand for a good and price of its substitute goods?
(*a*) Direct (*b*) Inverse
(*c*) No effect (*d*) Can be direct or inverse

2. What kind of relationship exists between price of a good and demand of its complementary good?
(*a*) Direct (*b*) Inverse
(*c*) No effect (*d*) Can be direct or inverse

3. What kind of relationship exists between income and demand of inferior good?
(*a*) Direct (*b*) Inverse
(*c*) No effect (*d*) Can be direct or inverse

4. What kind of relationship exists between income and demand of a normal good?
(*a*) Direct (*b*) Inverse
(*c*) No effect (*d*) Can be direct or inverse

5. How is law of demand expressed functionally?
(*a*) $D_X = f(P_X)$, ceteris paribus
(*b*) $D_X = f(P_Z)$, ceteris paribus
(*c*) $D_X = f(Y)$, ceteris paribus
(*d*) $D_X = f(T)$, ceteris paribus

6. When demand curve is downward sloping, its slope is:
(*a*) Negative (*b*) Positive
(*c*) Constant (*d*) Zero

7. Income effect states that as price of a good falls, demand rises because there is rise in:
(*a*) Money income (*b*) Real income
(*c*) Relative price of other goods (*d*) Marginal utility

8. Substitution effect states that as price of a good falls, demand rises because there is rise in:
(*a*) Money income (*b*) Real income
(*c*) Relative price of other goods (*d*) Marginal utility

9. Giffen good is:
(*a*) An inferior good
(*b*) One with high negative income elasticity of demand
(*c*) Consumed by low-paid workers
(*d*) All of the above

10. Veblan good is:
(*a*) Good of status
(*b*) Consumed by very high income group
(*c*) Like diamonds
(*d*) All of the above

11. Factor which affects market demand but not individual demand can be:
(*a*) Number of consumers in the market
(*b*) Age and sex composition of population
(*c*) Distribution of income
(*d*) All of the above

12. Law of demand does not hold in case of:
(*a*) Emergency
(*b*) Expectation of price rise
(*c*) Conspicuous goods
(*d*) All of the above

13. Contraction of demand is shown by:
(*a*) Upward movement on the demand curve
(*b*) Downward movement on the demand curve
(*c*) Rightward shift of the demand curve
(*d*) Leftward shift of the demand curve

14. Increase in demand is shown by:
(*a*) Upward movement on the demand curve
(*b*) Downward movement on the demand curve
(*c*) Rightward shift of the demand curve
(*d*) Leftward shift of the demand curve

15. Expansion of demand is shown by:
(*a*) Upward movement on the demand curve
(*b*) Downward movement on the demand curve
(*c*) Rightward shift of the demand curve
(*d*) Leftward shift of the demand curve

16. When same units are demanded at a higher price, it shows:
(*a*) Increase in demand (*b*) Expansion in demand
(*c*) Decrease in demand (*d*) Contraction in demand

17. When there is fall in the price of complementary good and rise in the price of substitute good, it shows:
(*a*) Increase in demand (*b*) Expansion in demand
(*c*) Decrease in demand (*d*) Contraction in demand

18. When income of the consumer falls the impact on price-demand curve of an inferior good is: (*Delhi 2015*)
(*a*) Shifts to the right (*b*) Shifts to the left
(*c*) There is upward movement along the curve
(*d*) There is downward movement along the curve

19. If with the rise in price of good Y, demand for good X rises, the two goods are: (*AI 2015*)
(*a*) Substitutes (*b*) Complements
(*c*) Not related (*d*) Jointly demanded

20. Any statement about demand for a good is considered complete only when the following is/she mentioned in it: (*AI 2017*)
(*a*) Price of the good (*b*) Quantity of the good
(*c*) Period of time (*d*) All of the above

Short Answer Type Questions (*3/4 Marks*)

1. Goods *X* and *Y* are substitutes. Explain the effect of fall in price of *Y* on demand for *X*. (*Delhi 2010*)

2. Explain any two causes of 'increase' in demand of a commodity.

3. Explain two causes of 'decrease' in demand of a commodity. (*Foreign 2010*)

4. Explain how the demand for a good is affected by the prices of its related goods. Give examples. (*Delhi 2011*)

5. Explain how rise in income of a consumer affects the demand of a good. Give examples. (*AI 2011*)

6. Explain how a fall in prices of the related goods affects the demand for the given good. Give example. (*Foreign 2011*)

7. Explain the difference between: Inferior goods and Normal goods. Give example in each case. (*AI 2012*)

8. Explain the distinction between: 'Change in demand' and 'Change in quantity demanded'. (*Foreign 2012; AI 2012*)

9. Give three causes of a leftward shift in demand curve. (*Delhi 2012*)

10. Explain the difference between an inferior good and a normal good. (*Delhi 2013*)

11. How is the demand for a good affected by a rise in the prices of other goods? Explain. (*AI 2013*)

12. How is the demand of a good affected by the rise in prices of related goods? Explain. (*Foreign 2013*)

13. Explain the effect of change in prices of related goods on demand of a good. (*Delhi 2009, 2011; Foreign 2014*)

14. Prepare a demand schedule of a normal good. What relationship do you observe in the schedule? (*Delhi 2009, 14; Foreign 2014*)

15. What is market demand for a good? Name the factors determining market demand. (*Delhi 2014*)

16. Give the meaning of "inferior" good and explain the same with the help of an example. (*AI 2014*)

17. How does change in price of a substitute good affect the demand of the given good? Explain. with the help of an example. (*AI 2014*)

18. How does change in price of a complementary good affect the demand of the given good? Explain with the help of an example. (*AI 2014*)

19. Distinguish between an inferior good and a normal good. Is a good which is inferior for one consumer also inferior for all the consumers? Explain. (*Foreign 2014*)

20. Distinguish between demand by an individual consumer and market demand of a good. Also state the factors leading to fall in demand by an individual consumer. (*Foreign 2014*)

21. What happens to the demand of a good when consumer's income changes? Explain. (*Delhi 2014*)

22. Explain the effect of change in prices of the related goods on demand for the given good. (*Delhi 2016*)

23. Define demand. Name the factors affecting market demand. (*AI 2016*)

24. Explain the effect of change in income of a consumer on demand of a good. (*Delhi, Foreign 2016*)

25. Explain the effect of (*a*) change in own price and (*b*) change in price of substitute on demand of a good. (*Delhi 2016*)

26. Give any three factors that can cause a rightward shift of demand curve. (*Foreign 2017*)

Long Answer Type Questions *(6 Marks)*

1. State the factors that can cause a rightward shift of demand curve of a commodity.

2. Explain briefly any three factors which lead to 'decrease in demand'.

3. Explain with the help of diagrams the effect of the following changes on the demand of a commodity:

(*i*) A fall in the price of complementary good.

(*ii*) A rise in the income of its buyer.

4. Explain how demand for a commodity is influenced by prices of other goods.

5. Show the construction of individual and market demand schedule and curve when there are two households in the market.

6. Distinguish between:

(*a*) Increase and expansion in demand.

(*b*) Decrease and contraction in demand.

7. Calculate market demand from the following:

Price (₹)	Demand of Household *A*	Demand of Household *B*	Demand of Household *C*	Market Demand
7	6	9	11	
6	8	12	15	
5	12	17	22	
4	18	20	30	
3	24	32	40	

[*Ans:* 26, 35, 51, 68 and 96]

8. Three households *A*, *B* and *C* form the demand schedule for the market and that for household *A* and *B* determine the demand schedule for *C*

Price (₹)	Demand of Household *A*	Demand of Household *B*	Demand of Household *C*	Market Demand
30	0	25		35
25	10	30		60
20	20	35		85
15	30	40		110
10	40	45		135
5	50	60		160

[*Ans*: 10, 20, 30, 40, 50, 50]

9. Explain the distinction between "change in quantity demanded" and "change in demand". Use diagram. (*AI 2012*)

10. Giving reasons, state whether the following statements are true or false.

(*i*) The demand for a good increases with the increase in the income of its buyer.

(*ii*) If the goods X and Y are substitutes, a rise in price of X will result in a rightward shift in demand curve of Y. (*AI 2012*)

11. Explain the relationship between (*Delhi 2013*)

(*i*) Prices of other goods and demand for the given good.

(*ii*) Income of the buyers and demand for a good.

Answers

Multiple Choice Questions

1. (*a*) **2.** (*b*) **3.** (*b*) **4.** (*a*) **5.** (*a*) **6.** (*a*) **7.** (*b*) **8.** (*c*)
9. (*d*) **10.** (*d*) **11.** (*d*) **12.** (*d*) **13.** (*a*) **14.** (*c*) **15.** (*b*) **16.** (*a*)
17. (*a*) **18.** (*a*) **19.** (*a*) **20.** (*d*)

❑❑

Elasticity of Demand

4

Chapter Scheme

4.1 Definition of Price Elasticity of Demand
4.2 Factors Affecting Price Elasticity of Demand
4.3 Measurement of Price Elasticity of Demand by Percentage Method

- Solved Numerical Problems
- Points to Remember
- Test Your Knowledge
- Answers to MCQs

4.1 DEFINITION OF PRICE ELASTICITY OF DEMAND

The law of demand states that when the price of a good falls, consumers demand more units of the good. But *how much* more? It is important and useful to have magnitude of change in quantity demanded to a change in price. It is called **price elasticity of demand.**

Price elasticity of demand measures the responsiveness of demand of a good to a change in its price. Alfred Marshall was the first economist to formulate the concept of price elasticity of demand as the ratio of a *relative* change in quantity demanded to a *relative* change in price. A *relative measure* is needed so that changes in different measures can be compared. These relative changes in demand and price are measured by *percentage changes.* The percentage changes are independent of units. Numerically, price elasticity of demand e_D, is calculated as:

$$e_D = -\frac{\text{percentage change in quantity demanded}}{\text{percentage change in price}}$$

$$e_D = -\frac{\dfrac{\text{change in quantity demanded}}{\text{original quantity demanded}}}{\dfrac{\text{change in price}}{\text{original price}}}$$

$$= -\frac{(Q_1 - Q)\ /\ Q}{(P_1 - P)\ /\ P} = -\frac{\dfrac{\Delta Q}{Q}}{\dfrac{\Delta P}{P}} = -\frac{\Delta Q}{\Delta P}.\frac{P}{Q}$$

where,

ΔQ = Change in quantity demanded (or $Q_1 - Q$)

Q = Original quantity demanded

ΔP = Change in price (or $P_1 - P$)

P = Original price

e_D = Coefficient of elasticity of demand. e_D is negative. **The ratio is a negative number because price and quantity demanded are inversely related.** In numerical sums, the minus sign is dropped from the numbers and all percentage changes are treated as positive.

4.2 FACTORS AFFECTING PRICE ELASTICITY OF DEMAND

The factors which determine the price elasticity of demand for a commodity or service are:

1. **Availability of Close Substitute.** *A good having close substitutes will have an elastic demand and a good with no close substitutes will have an inelastic demand. Example:* commodities such as pen, cold drink, car, etc. have close substitutes. When the price of these goods rise, the price of their substitutes remaining constant, there is proportionately greater fall in the quantity demanded of these goods. That is, their demand is elastic. Commodities such as prescribed medicines and salt have no close substitutes and hence, have an inelastic demand.
2. **Income of the Consumers.** *If the income level of consumers is high, the elasticity of demand is less.* It is because change in the price will not affect the quantity demanded by a greater proportion. But in low income groups, the elasticity of demand is high.
3. **Luxuries *versus* Necessities.** *The price elasticity of demand is likely to be low for necessities and high for luxuries.* A necessity is a good or service that the consumer must have such as food (bread, milk) and medicines. Luxuries are goods that are enjoyable but not essential. *Example:* eating in a 5-Star hotel. If the price of necessities rise, then demand will not fall by a greater proportion because their purchase cannot be delayed. That is why, the price elasticity of demand in case of necessity is low.
4. **Proportion of Total Expenditure Spent on the Product.** *Higher the cost of the good relative to total income of the consumer, more will be the price elasticity of demand.* If the price of bread, ink, salt, match box, etc., which is relatively low, doubles it would have almost no effect on the quantity demanded of them. On the other hand, if price of car doubles then the quantity demanded will fall by a greater proportion showing high price elasticity of demand.
5. **Number of Uses of the Commodity.** *The more the number of uses a commodity can be put to, the more elastic is the demand.* If a commodity has few uses, it has an inelastic demand. *Examples:* goods like milk, eggs and electricity can be put to many different uses and hence, enjoy elastic demand, *i.e.,* when prices are low, demand increases by a greater proportion as the goods can now be put to less important uses also.

6. **Time Period.** *If the time period needed to find substitutes of the commodity is more, the price elasticity of demand is more and vice versa. Example*: flying by aeroplane has inelastic demand as no substitutes are available in the short run.

Before deciding whether the demand for a commodity is elastic or inelastic, all the factors mentioned above must be simultaneously considered. A summary of the factors affecting elasticity of demand is given in Table 4.1.

Table 4.1 **Determinants of Price Elasticity of Demand**

Factors	Elasticity of demand is more when....
1. Availability of substitutes. 2. Income of the consumers. 3. Luxuries *versus* necessities. 4. Proportion of total expenditure spent on the product. 5. Number of uses of the purchased commodity. 6. Time period.	1. More substitutes are available. 2. The income of the consumer is less. 3. High priced luxuries are available. 4. The proportion of total expenditure spent is more. 5. The number of uses of the good are more. 6. The time period required to find substitutes is more.

4.3 MEASUREMENT OF PRICE ELASTICITY OF DEMAND BY PERCENTAGE METHOD

Percentage method is also called **proportionate method.** According to this method, e_D is calculated by the following formula:

$$e_D = \frac{\text{Percentage change in quantity demanded}}{\text{Percentage change in price}}$$

or $$e_D = \frac{\Delta Q}{\Delta P} \cdot \frac{P}{Q}$$

The absolute value of the coefficient of elasticity of demand **ranges from zero to infinity ($0 \le e_D \le \infty$).** The five different magnitudes of elasticity of demand are shown in Table 4.2.

Table 4.2 **Different Values of Elasticity of Demand**

Coefficient Type of e_D	Type of e_D	Description	Type of Good	Shape of Demand Curve (See Fig 4.2)
1. $e_D = 0$	Perfectly inelastic demand	This occurs when to a percentage change in price there is no change in quantity demanded.	Essentials like life saving drugs	Vertical (*dF*)
2. $0 < e_D < 1$	Inelastic	This occurs when to a percentage change in price there is less than proportionate change in quantity demanded.	Necessities like food, fuel	Vertical (*dF*)

3. $e_D = 1$	Unitary elastic demand	This occurs when to a percentage change in price there is equal change in quantity demanded.	Normal goods	Steeper (*dD*)
4. $1 < e_D < \infty$	Elastic demand	This occurs when to a percentage change in price there is greater change in quantity demanded.	Luxuries like eating in a 5-star hotel	Linear demand curve forms 45° angle with both the axes (*dC*) or a rectangular hyperbola. Flatter (*dB*)
5. $e_D = \infty$	Perfectly elastic demand	This occurs when there is infinite change in quantity demanded without any change in price.	Imaginary situation (It exist under perfect competition)	Horizontal (*dA*)

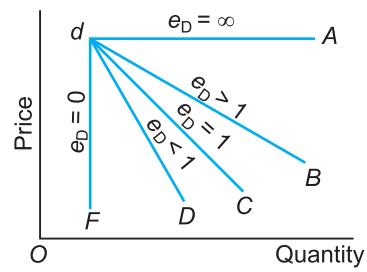

Fig. 4.1 Different Types of Price Elasticity of Demand

Graphically, the **five** coefficients of price elasticity of demand are shown in Fig. 4.1. The details of each co efficient of price elasticity of demand is as follows:

1.

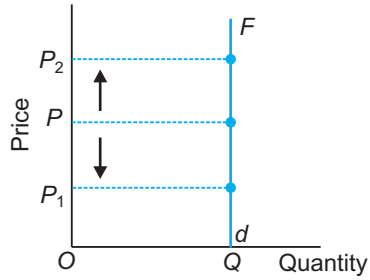

Fig. 4.2 Perfectly Inelastic Demand Curve

Perfectly inelastic demand ($e_D = 0$)

When the demand of a commodity does not change as a result of change in its price, the demand is said to be perfectly inelastic. The perfectly inelastic demand curve is a vertical line parallel to *y*-axis as shown in Fig. 4.2. As it is clear from the diagram, price may be *OP* or OP_1 or OP_2, but the demand will be constant at *OQ*. In other words, there is no effect of changes in the price on the quantity demanded. It exists in case of **essentials like life saving drugs**.

Table 4.3 **Perfectly Inelastic Demand Schedule**

Price (₹)	Demand (Units)
15	10
10	10
20	10

2. Inelastic (or less than unit elastic) Demand ($0 < e_D < 1$)

When a change in price leads to a less than proportionate change in the demand, the demand is said to be less elastic or inelastic.

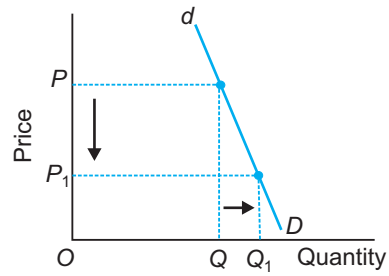

Fig. 4.3 Inelastic Demand Curve

It is shown in Table 4.4, where price falls by ₹ 8, quantity demanded increases by only 1 unit. The coefficient of price elasticity of demand is said to be less than 1 unit. The slope of an inelastic demand curve is more, *i.e.*, the demand curve is steep as shown in Fig. 4.3.

It exists in case of **necessities like food, fuel,** etc.

Table 4.4 **Inelastic Demand Schedule**

Price (₹)	Demand (Units)
10	20
2	21

The inelastic demand curve shows that change in quantity demanded (QQ_1) is less than change in price (PP_1).

3. Unit Elastic Demand ($e_D = 1$)

When percentage change in demand is equal to the percentage change in price, the demand for the commodity is said to be unitary elastic.

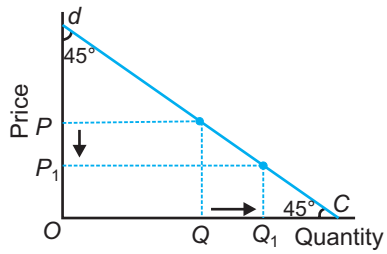

Fig. 4.4 Unitary Elastic Demand Curve

It is shown in Table 4.5, where when price falls by ₹ 5, demand increases by 10 units. The unitary elastic demand curve is a straight downward sloping line forming 45° angles with both the axis. It is also a rectangular hyperbola. It is drawn in Fig. 4.4. It exists in case of **normal goods.**

Table 4.5 **Unitary Elastic Demand Schedule**

Price (₹)	Demand (Units)
10	20
5	30

The unitary elastic demand curve shows that when price falls from OP to OP_1, demand rises from OQ to OQ_1. The change in demand (QQ_1) is equal to the change in price (PP_1).

4. Elastic (or more than unit elastic) Demand ($1 < e_D < \infty$)

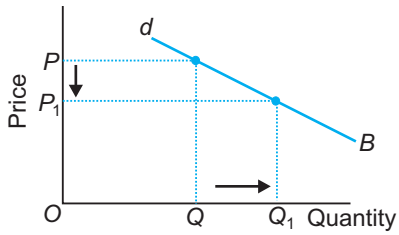

Fig. 4.5 Elastic Demand Curve

When a change in price leads to a more than proportionate change in demand, the demand is said to be elastic or more than unit elastic. It is shown in Table 4.6, when price falls by ₹ 1 demand increases by 20 units. The coefficient of elasticity of demand is greater than unity. The demand curve is downward sloping and flatter as shown in Fig. 4.5. It exists in case of **luxuries**.

Table 4.6 **Elastic Demand Schedule**

Price (₹)	Demand (Units)
10	20
9	40

The elastic demand curve shows that when price falls from OP to OP_1, demand rises from OQ to OQ_1. The change in demand (QQ_1) is more than the change in price (PP_1).

5. Perfectly Elastic Demand ($e_D = \infty$)

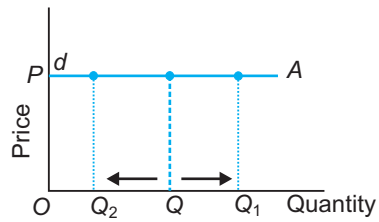

Fig. 4.6 Perfectly Elastic Demand Curve

When the demand for a commodity rises or falls to any extent without any change in price, the demand for the commodity is said to be perfectly elastic. It is shown in Table 4.7, where quantity demanded keeps on changing at the same price of ₹ 10. The coefficient of price elasticity of demand is infinity. It is shown graphically in Fig. 4.6. It exists under **perfect competition,** which is an ideal and imaginary situation.

Table 4.7 **Perfectly Elastic Demand Schedule**

Price (₹)	Demand (Units)
10	10
10	5
10	20

Perfectly elastic demand curve is a horizontal line parallel to the x-axis. It means that at price OP, quantity demanded can be OQ or OQ_1 or OQ_2.

Point Elasticity *vs.* Arc Elasticity (Only for reference)

Point e_D. The percentage formula applies only in case of *point* elasticity. Point elasticity relates to price elasticity at a single point on a demand curve. In case of point elasticity, there is very small change in price and quantity demanded.

Arc e_D. If there are *finite* change in price and quantity demanded, such that it relates to a *stretch* over the demand curve, then the percentage formula is modified. It is called *arc elasticity,* defined as the price elasticity of demand between *two points* on a demand curve. Problem arises as the same pair of price and quantity figures are giving two different values of elasticity. The value of elasticity depends upon the *direction* in which elasticity is measured. To avoid this problem, the price and quantity values are averaged. Hence, the formula for arc elasticity is:

$$\text{Arc } e_D = \frac{\Delta Q}{\Delta P} \cdot \frac{\frac{P_1 + P_2}{2}}{\frac{Q_1 + Q_2}{2}}$$

or

$$\text{Arc } e_D = \frac{\Delta Q}{\Delta P} \cdot \frac{(P_1 + P_2)}{(Q_1 + Q_2)}$$

SOLVED NUMERICAL PROBLEMS

Illustration 1. A 20% fall in the price of sugar leads to 25% rise in its demand. Calculate the price elasticity of demand. Comment on the commodity.

Solution. $e_D = \dfrac{\text{Percentage change in quantity demanded}}{\text{Percentage change in price}}$

Thus, $e_D = \dfrac{25\%}{20\%} = 1.25$

Sugar has an elastic demand as its coefficient of elasticity of demand is greater than one. Sugar is a normal good for this household.

Illustration 2. When the price of wheat goes up by 10% its demand falls from 800 units to 600 units. Calculate price elasticity of demand. Will the demand curve for wheat be flatter or steeper?

Solution. Given,

Original quantity (Q) = 800 units

New quantity (Q_1) = 600 units

∴ Change in quantity (ΔQ) = 200 units

Percentage change in quantity $= \dfrac{\Delta Q}{Q} \times 100 = \dfrac{200}{800} \times 100 = 25\%$

$$e_D = \frac{\text{Percentage change in quantity demanded}}{\text{Percentage change in price}}$$

or $$e_D = \frac{25\%}{10\%} = 2.5$$

Wheat has an elastic demand. It is a normal good for this household. The demand curve for wheat will be flatter showing more than proportionate change in quantity demanded to a change in price.

Illustration 3. What is the relationship between slope and elasticity of a demand curve?

Solution. The formula of elasticity of demand is

$$e_D = \frac{\Delta Q}{\Delta P} \cdot \frac{P}{Q}$$

Formula of slope of demand curve is

$$\text{Slope} = \frac{\Delta P}{\Delta Q}$$

The relationship between slope and elasticity of a demand curve is

$$e_D = \frac{1}{\text{Slope}} \cdot \frac{P}{Q}$$

Illustration 4. A consumer spends ₹ 40 on a good at a price of ₹ 1 per unit and ₹ 60 at a price of ₹ 2 per unit. What is the price elasticity of demand? What kind of good it is? What shape its demand curve will take?

Solution. Given,

Original price (P) = ₹ 1

New price (P_1) = ₹ 2

∴ Change in price (ΔP) = ₹ 1

From the expenditure ($P \times Q$) figures of ₹ 40 and ₹ 60, quantity demanded figures can be calculated as follows:

$$\text{Original quantity demanded } (Q) = \frac{P \times Q}{P} = \frac{₹\,40}{₹\,1} = 40 \text{ units}$$

$$\text{New quantity demanded } (Q_1) = \frac{P_1 \times Q_1}{P_1} = \frac{₹\,60}{₹\,2} = 30 \text{ units}$$

$$\therefore \quad \text{Change in quantity } (\Delta Q) = 10 \text{ units.}$$

$$e_D = \frac{\Delta Q}{\Delta P} \cdot \frac{P}{Q} = \frac{10}{1} \cdot \frac{1}{40} = \frac{1}{4} = 0.25$$

The good has an inelastic demand. It is a necessity like food, fuel etc. The demand curve for this good is steep.

Illustration 5. Price of rice falls from ₹ 5 to ₹ 4 per kg. This leads to an increase in its demand from 10 kg to 20 kg in a month. Comment on its elasticity of demand.

Solution. Given,

P = ₹ 5 $\qquad Q$ = 10 kg

P_1 = ₹ 4 $\qquad Q_1$ = 20 kg

∴ ΔP = ₹ 1 $\qquad$ ∴ ΔQ = 10 kg

$$e_D = \frac{\Delta Q}{\Delta P} \cdot \frac{P}{Q} = \frac{10}{1} \cdot \frac{5}{10} = 5$$

Rice has an elastic demand and is a normal good for this household.

Illustration 6. What is price elasticity of demand for life saving drugs?

Solution. Life saving drugs are essentials. To a change in their price there can be no change in the quantity demanded. That is $e_D = 0$. Life saving drugs have a perfectly inelastic demand.

Illustration 7. A decline in the price of good Y by ₹ 5 causes an increase of 20 units on its demand which goes up to 50 units. The new price is ₹ 15. Calculate e_D.

Solution.

ΔP = ₹ 5 $\qquad \Delta Q$ = 20 units

P_1 = ₹ 15 $\qquad Q_1$ = 50 units

P = ₹ 20 $\qquad$ ∴ Q = 30 units

$$e_D = \frac{\Delta Q}{\Delta P} \cdot \frac{P}{Q} = \frac{20}{5} \cdot \frac{20}{30} = \frac{40}{15} = 2.6$$

Good Y has an elastic demand.

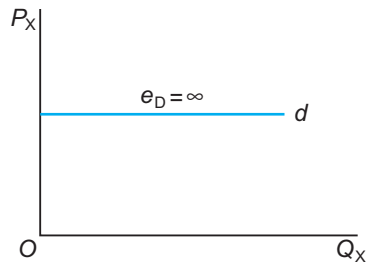

Illustration 8. What will be the value of elasticity of demand if the demand curve is a horizontal line parallel to x-axis?

Solution. This is a case of perfectly elastic demand, $e_D = \infty$. In this situation, percentage change in quantity demanded is infinity at a price.

Alternative Solution. On a horizontal demand curve, slope $\left(i.e., \dfrac{\Delta P}{\Delta Q}\right)$ is zero.

Thus, $$e_D = \frac{1}{\text{slope}} \cdot \frac{P}{Q} = \frac{1}{\text{zero}} \cdot \frac{P}{Q} = \frac{1}{0} = \infty.$$

Illustration 9. Determine price elasticity of demand using percentage method.

Quantity (Units)	Total outlay (₹)
20	100
30	120

Solution. Outlay means expenditure which is price multiplied by quantity demanded. Thus, by dividing total outlay by quantity, price figures can be obtained as follows:

$$Q = 20 \text{ units}$$

and $$P \times Q = ₹\ 100$$

$\therefore$ $$P = \frac{P \times Q}{Q} = \frac{100}{20} = ₹\ 5$$

Similarly, $$Q_1 = 30 \text{ units}$$

and $$P_1 Q_1 = ₹\ 120$$

$\therefore$ $$P_1 = \frac{P_1 Q_1}{Q_1} = \frac{120}{30} = ₹\ 4$$

Rearranging, $$P = ₹\ 5$$
$$P_1 = ₹\ 4$$
$$\Delta P = ₹\ 1$$

$$\text{Percentage change in price} = \frac{\Delta P}{P} \times 100 = \frac{1}{5} \times 100 = 20\%$$

Also, $$Q = 20 \text{ units}$$
$$Q_1 = 30 \text{ units}$$
$$\Delta Q = 10 \text{ units}$$

$$\text{Percentage change in quantity} = \frac{\Delta Q}{Q} \times 100 = \frac{10}{20} \times 100 = 50\%$$

$$e_D = \frac{\text{Percentage change in quantity demanded}}{\text{Percentage change in price}}$$

$$e_D = \frac{50\%}{20\%} = 2.5$$

Illustration 10. The price elasticity is 0.5. The % change in quantity is 4. What is the % change in price?

Solution.

$$e_D = 0.5$$

$$\text{\% change in quantity} = 4$$

$$\text{\% change in price} = \frac{\text{\% change in quantity}}{e_D} = \frac{4}{0.5} = 8$$

Illustration 11. The price of cauliflower goes up by 8% and the total expenditure by a family on cauliflower goes up by 5%. What can we say about the elasticity of demand for cauliflower by this family?

Solution. Since with rise in price, total expenditure also rises, it is a case of inelastic demand ($e_D < 1$).

Illustration 12. A dentist was charging ₹ 300 for a standard cleaning job and per month it used to generate total revenue equal to ₹ 30,000. She has since last month increased the price of dental cleaning to ₹ 350. As a result, fewer customers are now coming for dental cleaning, but the total revenue is now ₹ 33,250. From this, what can we conclude about the elasticity of demand for such a dental service?

Solution. Given, P = ₹ 300, Total revenue ($P \times Q$) = ₹ 30,000

P_1 = ₹ 350, Total revenue ($P_1 \times Q_1$) = ₹ 33,250

Therefore, when P = ₹ 300, $Q = \frac{P \times Q}{P} = \frac{30,000}{300} = 100$

and when P_1 = ₹ 350, $Q_1 = \frac{P_1 \times Q_1}{P_1} = \frac{33,250}{350} = 95$

$$\therefore e_D = \frac{\Delta Q}{\Delta P} \times \frac{P}{Q} = \frac{5}{50} \times \frac{300}{100} = \frac{3}{10} = 0.3$$

Thus, demand for dental service is inelastic since e_D is less than one.

Illustration 13. Price of good X rises from ₹ 20 to ₹ 30 per unit. Consequently, its demand falls by 20 units and becomes 100 units. Determine price elasticity of demand.

Solution. Given,

P = ₹ 20 $\qquad \Delta Q$ = 20 units

P_1 = ₹ 30 $\qquad Q_1$ = 100 units

ΔP = ₹ 10 $\qquad \therefore Q$ = 120 units

$$\therefore \quad e_D = \frac{\Delta Q}{\Delta P} \cdot \frac{P}{Q} = \frac{20}{10} \cdot \frac{20}{120} = \frac{1}{3} = 0.33$$

Illustration 14. Originally, a product was sold for ₹ 10 and the quantity demanded was 1,000 units. The product price changes to ₹ 14 and as a result the quantity demanded changes to 500 units. Calculate the price elasticity.

Solution.

P = ₹ 10 $\quad Q$ = 1,000 units

P_1 = ₹ 14 $\quad Q_1$ = 500 units

$$\therefore \quad e_D = \frac{\Delta Q}{\Delta P} \cdot \frac{P}{Q} = \frac{500}{4} \times \frac{10}{1000} = \frac{5}{4} = 1.25$$

Illustration 15. Which of the following commodities have inelastic demand? Salt, a particular brand of lipstick, medicine, mobile phone and school uniform.

Solution. Salt, medicine, school uniform have inelastic demand as they do not have many substitutes. On the other hand, mobile phone and a particular brand of lipstick has an elastic demand since they have many substitutes.

Illustration 16. The price elasticity is 2. The % change in price is equal to 5. Find the % change in quantity.

Solution. $e_D = 2$

% change in $P = 5$

Since $\quad e_D = \dfrac{\text{\% change in quantity}}{\text{\% change in price}}$

$\therefore$ % change in quantity = $e_D \times$ % change in price = $2 \times 5 = 10$

Illustration 17. Let the demand function be: $Q = 10 - 2P$. Find e_D at a price of 5/2.

Solution. $Q = 10 - 2P$. Differentiating Q with respect to P, we get $\dfrac{\Delta Q}{\Delta P} = -2$

Also, when $P = 5/2$, $Q = 10 - 2 \cdot \dfrac{5}{2} = 5$

$$\therefore \quad e_D = -\frac{\Delta Q}{\Delta P} \cdot \frac{P}{Q} = -2 \times \frac{5/2}{5} = -2 \times \frac{5}{2} \times \frac{1}{5} = |-1| = 1.$$

Illustration 18. Let $e_D = -0.4$. By what percentage the quantity demanded goes down if price of the good increases by 4%?

Solution. $$e_D = \frac{\text{\% change in quantity demanded}}{\text{\% change in price}}$$

$$|-0.4| = \frac{\text{\% change in quantity demanded}}{4}$$

$0.4 \times 4 = 1.6$

$\therefore$ % fall in quantity demanded is $0.4 \times 4 = 1.6\%$

Illustration 19. Let slope of demand curve = − 0.5. Calculate e_D when initial price is ₹ 20 per unit and initial quantity is 50 units of the commodity.

Solution. Slope of demand curve = $\frac{\Delta P}{\Delta Q} = -0.5$

$$\therefore \quad \frac{1}{\text{Slope}} = \frac{\Delta Q}{\Delta P} = -\frac{1}{0.5}$$

$$e_D = -\frac{\Delta Q}{\Delta P} \cdot \frac{P}{Q} = -\frac{1}{0.5} \cdot \frac{20}{50} = |-0.8| = 0.8$$

Illustration 20. A consumer spends ₹ 80 on a commodity at a price of ₹ 1 per unit and ₹ 100 at a price of ₹ 2 per unit. What is the price elasticity of demand?

Solution. When $P = 1$, $PQ = 80$ $\Rightarrow Q = \frac{80}{1} = 80$

When $P_1 = 2$, $P_1Q_1 = 100$ $\Rightarrow Q_1 = \frac{100}{2} = 50$

$$e_D = \frac{\Delta Q}{\Delta P} \cdot \frac{P}{Q} = \frac{30}{1} \cdot \frac{1}{80} = 0.38$$

Illustration 21. When the price of a commodity falls by ₹ 2 per unit, its quantity demanded increases by 10 units. Its price elasticity of demand is (–)1. Calculate its quantity demanded at the price before change which was ₹ 10 per unit.

Solution. $\Delta P = 2$, $\Delta Q = 10$ $e_D = -1$

$P = 10$

$Q = ?$

$$e_D = \frac{\Delta Q}{\Delta P} \times \frac{P}{Q}$$

$$\Rightarrow \quad 1 = \frac{10}{2} \times \frac{10}{Q}$$

$$\Rightarrow \quad Q = 50 \text{ units}$$

Illustration 22. When price of a commodity falls by ₹ 1 per unit, its quantity demanded rises by 3 units. Its price elasticity of demand is (–)2. Calculate its quantity demanded if the price before the change was ₹ 10 per unit.

Solution. $\Delta P = 1$ $\Delta Q = 3$ $e_D = -2$

$P = 10$

$Q = ?$

$\therefore P_1 = 9$

$$\therefore e_D = \frac{\Delta Q}{\Delta P} \times \frac{P}{Q}$$

$$2 = \frac{3}{1} \times \frac{10}{Q}$$

$$\Rightarrow \quad Q = 15 \text{ units}$$

Illustration 23. The quantity demanded of a commodity falls by 5 units when its price rises by ₹ 1 per unit. Its price elasticity of demand is (–) 1.5. Calculate the price before change if at this price quantity demanded was 60 units.

Solution. $\Delta Q = 5$ $\Delta P = 1$ $e_D = -1.5$

$Q = 60$

$P = ?$

$\therefore Q_1 = 55$

$$\therefore e_D = \frac{\Delta Q}{\Delta P} \cdot \frac{P}{Q}$$

$$1.5 = \frac{5}{1} \cdot \frac{P}{60}$$

$$\therefore \quad P = \frac{1.5 \times 60}{5} = ₹\ 18$$

Illustration 24. From the information given below, compare the elasticity of demand for commodity *X* and commodity *Y*.

Commodity *X*		Commodity *Y*	
Price (₹)	**Quantity Demanded (units)**	**Price (₹)**	**Quantity Demanded (units)**
2	100	4	100
3	40	6	60

Solution. e_D for good $X = \frac{\Delta Q}{\Delta P} \cdot \frac{P}{Q} = \frac{60}{1} \cdot \frac{2}{100} = 1.2$

e_D for good $Y = \frac{\Delta Q}{\Delta P} \cdot \frac{P}{Q} = \frac{40}{2} \cdot \frac{4}{100} = 0.8$

The elasticity of demand for commodity X is greater than for commodity Y.

Illustration 25. On the basis of information given below, compare the price elasticities of goods *A* and *B*.

Commodity *A*		Commodity *B*	
Price per unit (₹)	**Total Outlay (₹)**	**Price per unit (₹)**	**Total Outlay (₹)**
2	10	2	10
3	30	4	20

Solution. e_D for good $A = \frac{\Delta Q}{\Delta P} \cdot \frac{P}{Q} = \frac{5}{1} \cdot \frac{2}{5} = 2$

e_D for goods $B = \frac{\Delta Q}{\Delta P} \cdot \frac{P}{Q} = \frac{0}{2} \cdot \frac{2}{10} = 0$

The price elasticity for good A is greater than good B.

Illustration 26. From the following data calculate price elasticity of demand: (*AI 2011*)

Price (₹)	Total Expenditure (₹)
9	100
9	150

Solution. $P = 9$ $PQ = 100$

$P_1 = 9$ $P_1Q_1 = 150$

$$e_D = \frac{\Delta Q}{\Delta P} \times \frac{P}{Q}$$

Since $\Delta P = 0$ $\therefore e_D = \infty$

Illustration 27. When price of a good is ₹ 7 per unit a consumer buys 12 units. When price falls to ₹ 6 per unit he spends ₹ 72 on the good. Calculate price elasticity of demand by using the percentage method. Comment on the likely shape of demand curve based on this measure of elasticity. (*Delhi 2012*)

Solution.

Price	DD
$P = 7$	$Q = 12$
$P_1 = 6$	$Q_1 = \frac{72}{6} = 12$ ..... since $PQ = 72$

$$e_D = \frac{\Delta Q}{\Delta P} \times \frac{P}{Q} = \frac{0}{-1} \times \frac{7}{12} = 0$$

The demand curve is parallel to the *Y*-axis. It is perfectly inelastic.

Illustration 28. A consumer buys 10 units of a commodity at a price of ₹ 10 per unit. He incurs an expenditure of ₹ 200 on buying 20 units. Calculate price elasticity of demand by the percentage method. Comment upon the shape of demand curve based on this information. (*AI 2012*)

Solution.

P	Q
10	10
$\frac{200}{20} = 10$	20

$$e_D = \frac{\Delta Q}{\Delta P} \times \frac{P}{Q} = \frac{10}{0} \times \frac{10}{10} = \infty$$

Demand curve is a horizontal line parallel to x-axis. It is perfectly elastic.

Illustration 29. A consumer buys 14 units of a good at a price of ₹ 8 per unit. At price ₹ 7 per unit he spends ₹ 98 on the good. Calculate price elasticity of demand by the percentage method. Comment upon the shape of demand curve based on this information. (*AI 2012*)

Solution.

P	Q
8	14
7	$\frac{98}{7} = 14$
$\Delta P = 1$	$\Delta Q = 0$

$$e_D = \frac{\Delta Q}{\Delta P} \times \frac{P}{Q} = \frac{0}{1} \times \frac{8}{14} = 0$$

Demand curve is a vertical line showing zero elasticity.

Illustration 30. A consumer buys 20 units of a good at a price of ₹ 5 per unit. He incurs an expenditure of ₹ 120 when he buys 24 units. Calculate price elasticity of demand using the percentage method. Comment upon the likely shape of demand curve based on this information. (*Delhi 2012*)

Solution.

Price	Quantity Demanded
5	20
$\frac{120}{24} = 5$	24

$$e_D = \frac{\Delta Q}{\Delta P} \times \frac{P}{Q} = \frac{4}{0} \times \frac{5}{20} = \infty$$

The demand curve is parallel to the *x*-axis.

Illustration 31. The price elasticity of demand of X is (–) 1.25. Its price falls from ₹ 10 to ₹ 8 per unit. Calculate the percentage change in its demand. (*Delhi 2012*)

Solution. $e_D = (-)\ 1.25$

$$\% \ \Delta \text{ in price} = \frac{2}{10} \times 100 = 20\%$$

$$\therefore \quad e_D = \frac{\% \ \Delta \text{ in demand}}{\% \ \Delta \text{ in price}}$$

$$\Rightarrow \quad 1.25 = \frac{\% \Delta \text{ in demand}}{20}$$

$\therefore$ % change in demand = 1.25 × 20 = 25%.

Illustration 32. The demand for a good doubles due to a 25 percent fall in its price. Calculate its price elasticity of demand. (*AI 2012*)

Solution. $$e_D = \frac{\% \Delta \text{ in demand}}{\% \Delta \text{ in price}} = \frac{100\%}{25\%} = 4.$$

Points to Remember

Definition of e_D

Price elasticity of demand (e_D) measures percentage change in the quantity demanded of a good due to a percentage change in its price.

Measurement of Price Elasticity of Demand

e_D can be calculated as

$$e_D = \frac{\text{Percentage change in demand}}{\text{Percentage change in price}}$$

or $$e_D = -\frac{\Delta Q}{\Delta P} \cdot \frac{P}{Q}$$

There are five degrees of e_D:

(*i*) Perfectly inelastic demand ($e_D = 0$)
(*ii*) Inelastic demand ($0 < e_D < 1$)
(*iii*) Unitary elastic demand ($e_D = 1$)
(*iv*) Elastic demand ($1 < e_D < \infty$)
(*v*) Perfectly elastic demand ($e_D = \infty$).

Factors affecting e_D

The major determinants of price elasticity of demand are:

(*i*) Availability of substitutes
(*ii*) Income of the consumers
(*iii*) Luxuries *versus* necessities
(*iv*) Proportion of total expenditure spent on the product
(*v*) Number of uses of the commodity
(*vi*) Time period.

Test Your Knowledge

Very Short Answer Type Questions *(1 Mark)*

1. Give the range of price elasticity of demand.
2. Which has greater elasticity: luxuries or necessities?
3. What is price elasticity of demand?
4. What is the shape of perfectly inelastic demand curve?
5. What is the shape of perfectly elastic demand curve?
6. What is the shape of unitary elastic demand curve?
7. When is the demand for a good said to be inelastic? (*Delhi 2012, 13*)
8. When is the demand for a good said to be perfectly inelastic? (*Delhi 2012*; *AI 2013*)
9. What is meant by price elasticity of demand? (*Foreign 2013*)
10. When is the demand for a good said to be perfectly inelastic? (*Delhi 2012*; *AI 2013; Foreign 2014*)
11. Give the meaning of 'inelastic demand'. (*AI 2014*)

Multiple Choice Questions

1. Coefficient of elasticity of demand is negative. It means:
(*a*) Consumers sometimes buy negative units of a commodity
(*b*) Price and quantity demanded move in same direction
(*c*) Law of demand holds
(*d*) The two goods are complementary to each other

2. E_d = _____
(*a*) $\frac{\Delta Q}{\Delta P} \cdot \frac{P}{Q}$ (*b*) $\frac{\Delta P}{\Delta Q} \cdot \frac{Q}{P}$ (*c*) $\frac{\Delta P}{\Delta Q} \cdot \frac{P}{Q}$ (*d*) $\frac{\Delta Q}{\Delta P} \cdot \frac{Q}{P}$

3. Demand is elastic when:
(*a*) Price level is high (*b*) More substitutes are available
(*c*) Income of the consumer is less (*d*) All of the above

4. The absolute value of the coefficient of price elasticity of demand ranges from:
(*a*) Zero to infinity (*b*) Minus infinity to plus infinity
(*c*) One to minus infinity (*d*) One to infinity

5. $E_d = \infty$ in case of:
(*a*) Luxuries (*b*) Normal goods
(*c*) Necessities (*d*) Perfect competition

6. $E_d = 0$ in case of:
(*a*) Luxuries (*b*) Normal goods
(*c*) Necessities (*d*) Essentials

7. Price elasticity of demand of a horizontal demand curve is called:
(*a*) Perfectly elastic (*b*) Perfectly inelastic
(*c*) Elastic (*d*) Inelastic

8. Price elasticity of demand of a vertical demand curve is called:
(*a*) Perfectly elastic (*b*) Elastic
(*c*) Inelastic (*d*) Perfectly inelastic

9. When percentage change in quantity demanded is more than the percentage change in price than demand curve is:
(*a*) Flatter (*b*) Steeper
(*c*) Rectangular hyperbola (*d*) Horizontal

10. When percentage change is quantity demanded is less than the percentage change in price demand curve is:
(*a*) Flatter (*b*) Steeper
(*c*) Rectangular (*d*) Horizontal

11. $E_d = 1$ in case of:
(*a*) Luxuries (*b*) Normal goods
(*c*) Necessities (*d*) Essentials

12. Price elasticity of demand on a linear demand curve at the *x*-axis is equal to:
(*a*) Zero (*b*) One
(*c*) Infinity (*d*) $0 < E_d < 1$

13. Price elasticity of demand on a linear demand curve at the *y*-axis is equal to:
(*a*) Zero (*b*) One
(*c*) Infinity (*d*) $0 < E_d < 1$

Short Answer Type Questions *(3/4 Marks)*

1. Why is negative sign in the coefficient of elasticity of demand dropped?

2. Discuss (*a*) perfectly inelastic demand, (*b*) perfectly elastic demand.

3. Explain the effect of habits on elasticity.

4. What kind of goods can have $e_D > 1$?

5. What kind of goods can have $e_D = 0$?

6. What kind of goods can have $e_D < 1$?

7. What kind of goods can have $e_D = 1$?

8. Explain any two factors that affect the price elasticity of demand of a commodity. (*AI 2012*)

9. The market demand for a good at ₹ 4 per unit is 100 units. The price rises and as a result its market demand falls to 75 units. Find out the new price if the price elasticity of demand of that good is (–)1. [*Ans.* ₹ 5]

10. The market demand for a good at ₹ 5 per unit is 100 units. When price change market demand rises to 150 units. Find out the new price if price elasticity of demand is (–) 2.5 [*Ans.* ₹ 4]

11. What is the relationship between slope and elasticity of a demand curve?

12. The market demand for a good at a price of ₹ 10 per unit is 100 units. When its price changes its market demand falls to 50 units. Find out the new price if the price elasticity of demand is (–)2. [*Ans.* ₹ 12.50]

13. How does the level of price of a good affect its price elasticity of demand? Explain.

14. A consumer buys 160 units of a good at a price of ₹ 8 per unit. Price falls to ₹ 6 per unit. How much quantity will the consumer buy at a new price if price elasticity of demand is (–)1? [*Ans.* 200 *units*]

15. With a 10% fall in the price of a commodity, the number of units demanded rises from 20 to 25. Determine the price elasticity of demand. [*Ans.* $e_D = 2.5$]

16. If the elasticity of demand for salt is zero and a household demands 2 kg. of salt in a month at ₹ 5 per kg, how much will it demand at ₹ 7.50 per kg? [*Ans.* 2 kg]

17. Following is the demand schedule for a commodity *Y*:

Price (₹)	15	16	17	20
Demand	100	80	50	40

Calculate elasticity of demand when price rises from ₹ 15 to ₹ 20 and when price falls from ₹ 20 to ₹ 15. [*Ans.* e_D *from* ₹ 15 *to* ₹ 20 = 1.8, e_D *from* ₹ 20 *to* ₹ 15 = 6]

18. Following are the demand schedules for commodities *A* and *B*. Which one of them has a more elastic demand?

Commodity *A*		**Commodity *B***	
Price (₹)	**Quantity *DD***	**Price (₹)**	**Quantity *DD***
10	100	20	100
12	90	18	110

[*Ans. Commodity A has* $e_D = 0.5$, *B has* $e_D = 1$]

19. Determine price elasticity of demand using percentage method.

Quantity *DD*	**Total Outlay (₹)**
20	200
15	300

[*Ans.* $e_D = 0.25$]

20. Price of a good rises by 10%. As a result demand falls by 4%. Find out price elasticity of demand. Is this demand elastic or inelastic? [*Ans.* $e_D = 0.4$]

21. When the price of a commodity falls by ₹ 2 per unit, its quantity demanded increases by 10 units. Its price elasticity of demand is (–)1. Calculate its quantity demanded at the price before change which was ₹ 10 per unit. [*Ans.* Q = 50 *units*] (*Delhi 2010*)

22. Explain the effect of the following on the price elasticity of demand of a commodity:

(*i*) Number of substitutes (*AI 2010*)

(*ii*) Nature of the commodity

23. From the following data calculate price elasticity of demand:

Price (₹)	Total Expenditure (₹)
9	100
9	150

[*Ans.* $e_D = \infty$] (*AI 2011*)

24. A consumer buys 20 units of a good at a price of ₹ 5 per unit. He incurs an expenditure of ₹ 120 when he buys 24 units. Calculate price elasticity of demand using the percentage method. Comment upon the likely shape of demand curve based on this information.
[*Ans.* $e_D = \infty$] (*Delhi 2012*)

25. The price elasticity of demand of X is (–) 1.25. Its price falls from ₹ 10 to ₹ 8 per unit. Calculate the percentage change in its demand. [*Ans.* 25%] (*Delhi 2012*)

26. The demand for a good doubles due to a 25 percent fall in its price. Calculate its price elasticity of demand. [*Ans.* $e_D = 4$] (*AI 2012*)

27. The price elasticity of demand for a good is – 0.4. If its price increases by 5 percent, by what percentage will its demand fall? Calculate. [*Ans.* 2%] (*Delhi 2013*)

28. The demand for good rises by 20 percent as a result of fall in its price. Its price elasticity of demand is (–) 0.8. Calculate the percentage fall in price. [*Ans.* 25%] (*Delhi 2013*)

29. A 5 percent fall in the price of a good raise its demand from 300 units to 318 units. Calculate its price elasticity of demand. [*Ans.* 1.2](*AI 2013*)

30. Price elasticity of demand of a good is – 0.75. Calculate the percentage fall in its price that will result in 15 percent rise in its demand. [*Ans.* 20 %](*AI 2013*)

31. A consumer buys 18 units of a good at a price of ₹ 9 per unit. The price elasticity of demand for the good is (–)1. How many units the consumer will buy at a price of ₹ 10 per unit? Calculate. [*Ans. 16 units*] (*Delhi 2014*)

32. Price elasticity of demand of a good is (–)1. When its price per unit falls by one rupee, its demand rises from 16 to 18 units. Calculate the price before change.
[*Ans.* ₹ *8*] (*Delhi 2014*)

33. A consumer buys 30 units of a good at a price of ₹ 10 per unit. Price elasticity of demand for the good is (–)1. How many units the consumer will buy at a price of ₹ 9 per unit? Calculate. [*Ans. 33 units*] (*Delhi 2014*)

34. When price of a good falls from ₹ 15 per unit to ₹ 12 per unit, its demand rises by 25 percent. Calculate price elasticity of demand. [*Ans.* $e_D = 1.25$] (*Foreign 2014*)

35. Price elasticity of demand of a good is (–)1. Calculate the percentage change in price that will raise the demand from 20 units to 30 units. [*Ans. 50%*] (*Foreign 2014*)

36. Price elasticity of demand of two goods A and B is (–) 3 and (–) 4 respectively. Which of the two goods has higher elasticity and why? [*Ans. Good B*] (*Foreign 2014*)

37. Explain the change in demand of a good on account of change in prices of related goods.
(*Delhi 2014*)

38. The measure of price elasticity of demand of a normal good carries minus sign while price elasticity of supply carries plus sign. Explain why? (*Delhi 2015*)

39. A consumer spends ₹ 1000 on a good priced at ₹ 8 per unit. When price rises by 25 per cent, the consumer continues to spend ₹ 1000 on the good. Calculate price elasticity of demand by percentage method. [*Ans.* −0.8] (*Delhi 2015*)

40. Price elasticity of demand of good X is −2 and of good Y is −3. Which of the two goods is more price elastic and why? (*Delhi 2016*)

41. What will be the effect of 10 per cent rise in price of a good on its demand if price elasticity of demand is (*a*) zero, (*b*) −1, (*c*) −2.
[*Ans.* (*a*) = zero or no change, (*b*) 10% fall, (*c*) 20% fall] (*AI 2016*)

42. Price elasticity of demand for the two goods X and Y are zero and (−) 1 respectively. Which of the two is more elastic and why? (*Foreign 2016*)

Long Answer Type Questions *(6 Marks)*

1. Explain the percentage method of measuring price elasticity of demand.

2. Define price elasticity of demand. Explain the various degrees of price elasticity of demand.

3. From the information given below, compare the elasticity of demand for commodity *X* and commodity *Y*.

Commodity *X*		Commodity *Y*	
Price (₹)	**Quantity Demanded (units)**	**Price (₹)**	**Quantity Demanded (units)**
2	100	4	100
3	40	6	60

[*Ans.* e_D *for Good X = 1.2,* e_D *for Good Y = 0.8*]

4. When the price of a good rises from ₹ 10 per unit to ₹ 12 per unit, its quantity demanded falls by 20 per cent. Calculate its price elasticity of demand. How much would be the percentage change in its quantity demanded, if the price rises from ₹ 10 per unit to ₹ 13 per unit? [*Ans. e = 1, % change in Q = 30*] (*AI 2017*)

5. When price of a commodity X falls by 10 per cent, its demand rises from 150 units to 180 units. Calculate its price elasticity of demand. How much should be the percentage fall in its price so that its demand rises from 150 to 210 units?

[*Ans. e = 2, % fall in price = 60*] (*Delhi 2017*)

6. When the price of commodity A falls from ₹ 10 to ₹ 5 per unit, its quantity demanded doubles. Calculate its elasticity of demand. At what price will its quantity demanded fall by 50 per cent? [*Ans. e = 2, Rise in price = 12.5*] (*Foreign 2017*)

Answers

Multiple Choice Questions

1. (*c*) **2.** (*a*) **3.** (*d*) **4.** (*a*) **5.** (*d*) **6.** (*d*) **7.** (*a*) **8.** (*d*)
9. (*a*) **10.** (*b*) **11.** (*b*) **12.** (*a*) **13.** (*c*)

Value Based and Higher Order Thinking Skills (HOTS) Questions (*With Answers*)

Unit 2: Consumer's Equilibrium and Demand

Q1. When price of a good rises from ₹ 5 per unit to ₹ 6 per unit, its demand falls from 20 units to 10 units. Compare expenditures on the good to determine whether demand is elastic or inelastic.

Ans. Given,

$P = 5$ $\quad Q = 20$

$P_1 = 6$ $\quad Q_1 = 10$

Initial expenditure = $P \times Q = 5 \times 20$

= ₹ 100

Later expenditure = $P_1 Q_1 = 6 \times 10$

= ₹ 60

As price rises from ₹ 5 to ₹ 6 per unit, expenditure falls from ₹ 100 to ₹ 60. Price and expenditure are moving in opposite direction meaning that price elasticity of demand is elastic.

Q2. At a given market price of a good a consumer buys 120 units. When price falls by 50 per cent he buys 150 units. Calculate price elasticity of demand.

Ans. Given,

% fall in price = 50

Q = 120 units

Q_1 = 150 units

ΔQ = 30 units

$$e_D = \frac{\text{\% change in qty demanded}}{\text{\% change in price}}$$

Percentage change in quantity demanded

$$= \frac{\text{change in quantity}}{\text{original quantity}} \times 100 = \frac{30}{120} \times 100 = 25\%$$

$$\therefore e_D = \frac{25\%}{50\%} = \frac{1}{2} = 0.5$$

Q3. What is the relation between good *X* and good *Y* in each case, if with fall in the price of *X* demand for good *Y* (*i*) rises and (*ii*) falls? Give reasons.

Ans. (*i*) If with fall in price of *X* (say, sugar) demand for good *Y* (say, tea) rises. Then goods *X* and *Y* are complements.

(*ii*) If with fall in price of *X* (say, tea) demand for good *Y* (say, coffee) falls, then *X* and *Y* are substitutes.

Q4. (*a*) Given P_X = ₹ 2, and P_Y = ₹ 1, income = ₹ 12. Find how a consumer spends her income in order to maximise total utility.

(*b*) Calculate total utility received by the consumer. Show that equilibrium conditions for the consumer are satisfied.

Q	1	2	3	4	5	6	7	8
MU_X	16	14	**12**	10	8	6	4	2
MU_Y	11	10	$\boxed{9}$	8	7	$\boxed{\mathbf{6}}$	5	4

Ans. (*a*) Consumer will spend first and second rupee to buy first and second units of *Y*. This will give total of 21 utils. If the first two rupees were spent on first unit of *X* (Since P_X = ₹ 2) then 16 utils would be received.

The third and the fourth rupee should be spent on buying third and fourth units of *Y*. This will give total of 17 utils.

The fifth and sixth rupee should be spent to buy first unit of *X* and the seventh and eighth rupee to buy the second units of *X*. From these the consumer gets 16 and 14 utils respectively.

The ninth and tenth rupee should be spent to buy fifth and sixth units of *Y*. These will give a total of 13 utils of utility.

The last two rupees should be spent to buy third unit of *X*, from which 12 utils would be received.

(*b*) *TU* received by the consumer = 21 + 17 + 16 + 14 + 13 + 12 = 93 utils.

The two conditions of consumer's equilibrium are:

$$\frac{MU_X}{P_X} = \frac{MU_Y}{P_Y} \text{ ... Subject to } P_X.X + P_Y.Y = M$$

We have $\frac{12}{2} = \frac{6}{1}$ ... Subject to (2). (3) + (1). (6) = 12

Both conditions are satisfied.

Q5. What kind of good *X* is in each case, if with an increase in income of the consumer, its demand (*i*) rises (*ii*) falls.

Ans. (*a*) If *x* is a normal good then with an increase in income, consumer buys more of the good. Goods whose demand rises when income rises are called normal goods.

(*b*) If *x* is an inferior good then an increase in income causes its demand to decrease. This is because as income rises, purchasing power rises and consumers substitute more superior

goods for inferior goods. Goods whose demand falls when income rises are called inferior goods. *Example*: Coarse cereals.

Q6. Let slope of demand curve = – 0.5. Calculate e_D when initial price is ₹ 20 per unit and initial quantity is 50 units of the commodity.

Ans. Slope of demand curve = $\frac{\Delta P}{\Delta Q} = -0.5$

$$\therefore \quad \frac{1}{\text{Slope}} = \frac{\Delta Q}{\Delta P} = -\frac{1}{0.5}$$

$$e_D = -\frac{\Delta Q}{\Delta P} \cdot \frac{P}{Q} = -\frac{1}{0.5} \cdot \frac{20}{50} = |-0.8| = 0.8$$

Q7. Explain, by giving examples, how do the following determine price elasticity of demand:

(*i*) nature of the good

(*ii*) availability of substitutes

Ans. (*i*) Luxuries *versus* Necessities. The price elasticity of demand is likely to be low for necessities and high for luxuries. A necessity is a good or service that the consumer must have such as food (bread, milk) and medicines. Luxuries are goods that are enjoyable but not essential. *Example:* travelling by air, eating in a 5-Star hotel. If the price of necessities rise, then demand will not fall by a greater proportion because their purchase cannot be delayed. That is why, the price elasticity of demand in case of necessity is low.

(*ii*) Availability of Close Substitutes. A good having close substitutes will have an elastic demand and a good with no close substitutes will have an inelastic demand. *Example:* commodities such as pen, cold drink, car, etc. have close substitutes. When the price of these goods rise, the price of their substitutes remaining constant, there is proportionately greater fall in the quantity demanded of these goods. That is, their demand is elastic. Commodities such as prescribed medicines and salt have no close substitutes and hence, have an inelastic demand.

Q8. A 10 percent rise is price of a good leads to 60 per-cent fall in its demand. A consumer buys 80 units of the good at a price of ₹ 20 per unit. How many units will the consumer buy when price changes to ₹ 22?

Ans. $e_D = \frac{\text{\% change in demand}}{\text{\% change in price}} = \frac{60}{10} = 6$

P = ₹ 20 $\qquad Q$ = 80 units

P_1 = ₹ 22

$\Delta P = 2 \qquad Q_1 = ?$

$$\therefore e_D = \frac{\Delta Q}{\Delta P} \cdot \frac{P}{Q} \Rightarrow 6 = \frac{\Delta Q}{2} \cdot \frac{20}{80} \Rightarrow \Delta Q = 48 \text{ units}$$

$$\therefore Q_1 = Q - \Delta Q = 80 - 48 = 32 \text{ units.}$$

Q9. If the quantity of a commodity demanded remains unchanged as its price changes then what will be the value of price elasticity of demand?

Ans. Since change in quantity demanded (ΔQ) is zero, the value of elasticity of demand will be zero.

Q10. A 20 percent fall in price leads to 80 percent rise in the demand for a good. A consumer buys 100 units of the good at the price of ₹ 20 per unit. At what price will the consumer buy 200 units of the good?

Ans. $$e_D = \frac{\text{\% change in demand}}{\text{\% change in price}} = \frac{80}{20} = 4$$

P = ₹ 20 $\qquad Q$ = 100 units

P_1 = ? $\qquad Q_1$ = 200 units

ΔQ = 100 units

$$e_D = \frac{\Delta Q}{\Delta P} \cdot \frac{P}{Q} \Rightarrow 4 = \frac{100}{\Delta P} \cdot \frac{20}{100} \Rightarrow \Delta P = 5$$

$$\therefore P_1 = P - \Delta P = 20 - 5 = ₹\ 15$$

Q11. What happens to marginal utility when total utility increases?

Ans. Marginal utility is positive and declining.

Q12. When a consumer is below the budget line, what does it mean?

Ans. It means that consumer is not spending his entire income.

NCERT Textual Questions with Answers

Unit 2: Consumer's Equilibrium and Demand

Q1. What do you mean by the budget set of a consumer?

Ans. Budget set of a consumer consists of all bundles in the positive quadrant which are on or below the budget line.

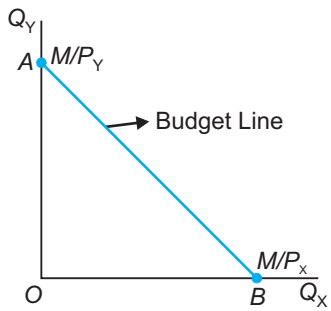

Δ *AOB* formed by the budget line with the axis is called the budget set.

Q2.

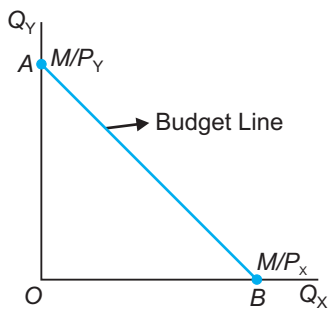

What is budget line?

Ans. Budget line shows all possible combinations of the two goods that a consumer can buy, given income and prices of commodities. It is also called consumption possibility line.

Q3. Explain why the budget line is downward sloping.

Ans. Budget line is downward sloping because if a consumer wants to buy more of one good, he has to buy less of the other good, given money income.

Q4. A consumer wants to consume two goods. The prices of the two goods are ₹ 4 and ₹ 5 respectively. The consumer's income is ₹ 20.

(*i*) Write down the equation of the budget line.

(*ii*) How much of good 1 can the consumer consume if she spends her entire income on that good?

(*iii*) How much of good 2 can she consume if she spends her entire income on that good?

(*iv*) What is the slope of the budget line?

Ans. (*i*) Let the two goods be *X* and *Y*. We are given P_X = ₹ 4, P_Y = ₹ 5, Consumer's income (*M*) = ₹ 20.

Budget line equation is: $P_X . X + P_Y . Y = M$

or $\Rightarrow$ $4X + 5Y = 20$

(*ii*) If quantity consumed of good $Y = 0$,

Budget equation becomes:

$P_X . X + \text{zero} = M \Rightarrow 4.X = 20 \Rightarrow X = \frac{20}{4} = 5$ units

(*iii*) If quantity consumed of good $X = 0$,

Budget equation becomes: zero + $P_Y . Y = M$

or $\Rightarrow 5Y = 20 \Rightarrow Y = \frac{20}{5} = 4$ units

(*iv*) Slope of budget line $= \frac{P_X}{P_Y} = \frac{4}{5} = 0.8$

(Question 5, 6 and 7 are related to question 4)

Q5.

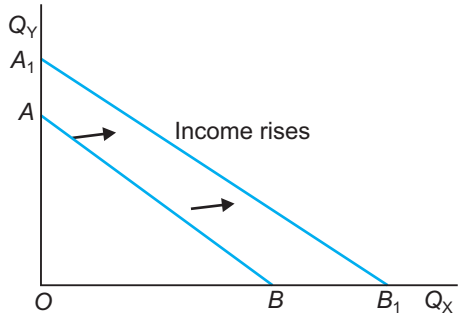

How does the budget line change if the consumer's income increases to ₹ 40 but the prices remain unchanged?

Ans. If consumer's income increases to ₹ 40, then the consumer can buy more of both goods *X* and *Y*. There will be parallel rightward shift in the budget line *AB* to A_1B_1.

Q6.

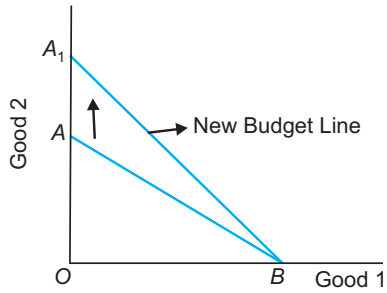

How does the budget line change if the price of good 2 decreases by a rupee but the price of good 1 and the consumer's income remain unchanged?

Ans. If price of good 2 (shown on *y*-axis) decreases consumer can buy more of good 2. The budget line *AB* will pivot at *B* and rotate upwards to A_1B.

Q7. What happens to the budget set if both the prices as well as the income doubles?

Ans. There will be no change in the budget line.

Q8. Suppose a consumer can afford to buy 6 units of good 1 and 8 units of good 2 if she spends her entire income. The prices of the two goods are ₹ 6 and ₹ 8 respectively. How much is the consumer's income?

Ans. Budget equation is given as:

$P_X.X + P_Y.Y = M$

Let good 1 be X

and good 2 be Y

Putting the values, we get:

(6).(6) + (8).(8) = 36 + 64 = ₹ 100

Q9. Suppose a consumer wants to consume two goods which are available only in integer units. The two goods are equally priced at ₹ 10 and the consumer's income is ₹ 40.

(*i*) Write down all the bundles that are available to the consumer.

(*ii*) Among the bundles that are available to the consumer, identify those which cost her exactly ₹ 40.

Ans. Let $P_X = P_Y =$ ₹ 10

Money Income = ₹ 40

(*i*) Bundles available to consumer are:

(0, 0), (0, 1), (0, 2), (0, 3), (0, 4), (1, 0), (1, 1), (1, 2), (1, 3), (2, 0), (2,1), (2, 2), (3,0) (3, 1) and (4, 0).

(*ii*) (0, 4), (1, 3), (2, 2), (3, 1) and (4, 0) cost exactly ₹ 40. All other bundles cost less than ₹ 40.

Q10. What do you mean by 'monotonic preferences'?

Ans. Monotonic preferences:

A consumer's preferences are monotonic if and only if between any two bundles, the consumer prefers the bundle which has more of at least one of the goods and no less of the other good as compared to the other bundles.

Q11. If a consumer has monotonic preferences, can she be indifferent between the bundles (10, 8) and (8, 6)?

Ans. No, if a consumer has monotonic preferences then bundle (10, 8) is preferred to bundle (8, 6) as bundle (10, 8) has more of both goods.

Q12. Suppose a consumer's preferences are monotonic. What can you say about her preference ranking over the bundles (10, 10), (10, 9) and (9, 9)?

Ans. If a consumer has monotonic preferences then:

(*a*) Bundle (10, 10) is monotonically preferred to bundle (10, 9) and bundle (9, 9).

(*b*) Bundle (10, 9) is monotonically preferred to bundle (9, 9).

Q13. Suppose your friend is indifferent to the bundles (5, 6) and (6, 6). Are the preferences of your friend monotonic?

Ans. No, the preferences of my friend are not monotonic since bundle (6, 6) should be monotonically preferred to bundle (5, 6).

Q14, Q15– ***Not in Course***

Q16. Consider a market where there are just two consumers and suppose their demands for the good are given as follows. Calculate the market demand for the good.

P	d_1	d_2
1	9	24
2	8	20
3	7	18
4	6	16
5	5	14
6	4	12

Ans.

P	d_1	d_2	Market demand = $d_1 + d_2$
1	9	24	33
2	8	20	28
3	7	18	25
4	6	16	22
5	5	14	19
6	4	12	16

Q17. What do you mean by a normal good?

Ans. A normal good is one whose consumption rises with rise in income of the consumers and vice versa. For example, wheat, rice. There is direct relationship between income and demand.

Q18. What do you mean by an 'inferior good'? Give some examples.

Ans. An inferior good is one whose consumption falls with rise in income of the consumers and vice versa. For example, low quality food items like ink coarse cereals. There is inverse relationship between income and demand.

Q19. What do you mean by substitutes? Give examples of two goods which are substitutes of each other.

Ans. Substitute goods are those goods which have similar prices and technology. For example, like ink pen or ball pen, tea or coffee, etc.

In case of substitute goods, the demand for a commodity falls with a fall in the price of other commodities. A fall in the price of tea will increase the demand for tea and will decrease the demand for coffee.

Q20. What do you mean by complements? Give examples of two goods which are complements of each other.

Ans. Complementary are those goods which are jointly needed to satisfy human want. For example, car and petrol, pen and ink, tea and sugar, etc.

In case of complementary goods, the demand for a commodity rises with the fall in the price of complementary goods. If the price of the petrol falls, with it demand for cars will increase.

Q21. Explain price elasticity of demand.

Ans. Price elasticity of demand measures responsivenss of demand to a change in price of the commodity. e_D is measured by the formula:

$$e_D = -\frac{\Delta Q}{\Delta P} \cdot \frac{P}{Q}$$

The coefficient of price elasticity of demand is always negative showing inverse relationship between price and quantity demanded.

Q22. Consider the demand for a good. At price ₹ 4, the demand for the good is 25 units. Suppose price of the good increases to ₹ 5, and as a result, the demand for the good falls to 20 units. Calculate the price elasticity.

Ans. $P =$ ₹ 4, $Q = 25$ units $\Rightarrow$ $P_1 =$ ₹ 5, $Q_1 = 20$ units

$\Delta P =$ ₹ 1 $\Delta Q = 5$ units $\Rightarrow$ $e_D = \frac{\Delta Q}{\Delta P} \cdot \frac{P}{Q}$

$= \frac{5}{1} \cdot \frac{4}{25} = \frac{4}{5} = 0.8$

Q23. Consider the demand curve $Q = 10 - 3P$. What is the elasticity at price $\frac{5}{3}$?

Ans. Let $Q = 10 - 3P$.

when $P = \frac{5}{3}$, $Q = 10 - 3 \times \frac{5}{3} = 5$

Differentiating Q with respect to P, we get: $\frac{\Delta Q}{\Delta P} = -3$

We know,

$$e_D = -\frac{\Delta Q}{\Delta P} \cdot \frac{P}{Q} = -3 \cdot \frac{5/3}{5} = -3 \times \frac{5}{3} \times \frac{1}{5} = |-1| = 1$$

Q24. Suppose the price elasticity of demand for a good is – 0.2. If there is a 5 % increase in the price of the good, by what percentage will the demand for the good go down?

Ans. Given: $e_D = -0.2$, % increase in price = 5%.

We know,

$$e_D = \frac{\text{\% change in quantity demanded}}{\text{\% change in price}}$$

$$\text{or} \quad 0.2 = \frac{\text{\% change in quantity demanded}}{5}$$

$\therefore$ Percentage fall in demand = $0.2 \times 5 = 1\%$

❑❑

UNIT–3

Producer Behaviour and Supply

This Unit Contains

5. Production Function
6. Cost
7. Revenue
8. Producer's Equilibrium
9. Supply and Elasticity of Supply

Production Function

5

Chapter Scheme

5.1 Meaning of Production

5.2 Production Function

5.2.1 Definition of Production Function

5.2.2 Short-run and Long-run Production Function

5.3 Concepts of Product

5.3.1 Total Physical Product (*TPP*) or Total Product (*TP*)

5.3.2 Average Product (*AP*) or Average Physical Product (*APP*)

5.3.3 Marginal Product (*MP*) or Marginal Physical Product (*MPP*)

5.3.4 Relationship between *TP*, *AP* and *MP*

5.3.5 Relationship between *TP* and *MP*

5.3.6 Relationship between *AP* and *MP*

(General)

5.4 Returns to a Factor

5.4.1 Law of Variable Proportion

5.4.2 Assumptions of the Law

5.4.3 Three Phases of Production

5.4.4 Reasons Behind Increasing and Diminishing Returns to a Factor

5.4.5 Postponement of the Law

- **Solved Numerical Problems**
- **Points to Remember**
- **Test Your Knowledge**
- **Answers to MCQs**

5.1 MEANING OF PRODUCTION

Production is defined as the transformation of inputs into output. *For example,* inputs of sugar cane, capital and labour are used to produce sugar. Production includes not only production of physical goods like cloth, rice, etc., but also production of services like those of a doctor, teacher, lawyer, etc.

5.2 PRODUCTION FUNCTION

5.2.1 Definition of Production Function

The term production function means **physical** relationship between inputs used and the resulting output. Production function is a purely **technical** relation which connects the quantity of inputs required to produce a good and the quantity of output produced. **Production function is the process of getting the maximum output from a given quantity of inputs in a particular time period. It includes only technically efficient combinations of inputs** (*i.e.*, those which minimise the cost of production).

A **production function** is an expression of quantitative relation between change in inputs and the resulting change in output. It is expressed as:

$$Q = f(i_1, i_2 \ldots\ldots i_n)$$

Where Q is output of a specified good and $i_1, i_2 .....i_n$ are the inputs usable in producing this good. To simplify let us assume that there are only two inputs, labour (L) and capital (K), required to produce a good. The production function then takes the form:

$$Q = f(K, L)$$

5.2.2 Short-run and Long-run Production Function

There are two *types* of production function:

(*a*) **Short-run Production Function. It refers to production in the short-run where there is at least one factor in fixed supply and other factors are in variable supply.** In short-run, production will increase when more units of variable factors are used with the fixed factor. **Fixed factors** refer to those factors whose supply cannot be changed during short-run. *For example,* land, plant, factory building, minimum electricity bill, etc.

(*b*) **Long-run Production Function. It refers to production in the long-run where all factors are in variable supply.** In the long-run, production will increase when **all** factors are increased in the same proportion. Variable factors refer to those factors whose supply can be varied or changed. *For example*, raw materials, daily wages, etc.

5.3 CONCEPTS OF PRODUCT

5.3.1 Total Physical Product (*TPP*) or Total Product (*TP*)

Total Physical Product (*TPP*) or *TP*. It is defined as the total quantity of goods produced by a firm with the given inputs during a specified period of time. In the short-run, *TP* can be increased by employing more units of the variable factor. In the long-run, *TP* can be increased by employing more units of all factors.

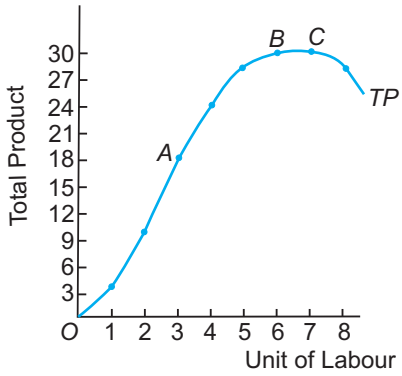

Fig. 5.1 *TP* Curve

Shape of *TP* Curve. *TP* curve starts from the origin, increases at an increasing rate, then increases at a decreasing rate, reaches a maximum and after that it starts falling. Thus, as more units of variable factor is employed, it will **not always increase** the *TP*. It is illustrated with a *TP* schedule in Table 5.1 and a *TP* curve in Fig. 5.1.

TP schedule confirms that in the beginning total production increases at an increasing rate. *TP* starts increasing at a decreasing rate with the employment of the fourth unit of labour. When seventh unit of labour is employed, *TP* becomes stable at 30 units and with the employment of the eighth unit, it starts declining.

In Figure 5.1, units of labour are shown on the x-axis and total product on the y-axis. As the units of labour increase, *TP* curve increases at an increasing rate till point *A*. Then *TP* curve increases at a decreasing rate till point *B*. *TP* is maximum at point *C*. It falls after point *C*.

Table 5.1 ***TP* Schedule**

Unit of Labour (*L*)	Total Physical Product (*TP*) (units)	Shape of *TP* Curve
0	0	*TP* rises at an increasing rate (from origin till point *A*)
1	4	
2	10	
3	18	
4	24	*TP* rises at a decreasing rate (from point *A* to point *B*)
5	28	
6	30	
7	30	*TP* is maximum (point *C*)
8	28	*TP* falls (beyond point *C*)

5.3.2 Average Product (*AP*) or Average Physical Product (APP)

Average Product (*AP*). It is defined as the amount of output produced per unit of the variable factor (labour) employed. Symbolically,

$$AP = \frac{\text{Total Physical Product}}{\text{Labour Input}} = \frac{TP}{L}$$

For example: If the *TP* with 5 units of variable factor is 10 units then, *AP* will be equal to $\frac{10}{5} = 2$ units.

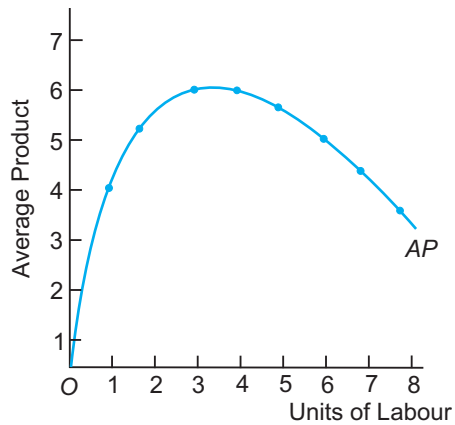

Fig. 5.2 *AP* Curve

Shape of *AP* Curve. As the units of variable factor are increased, *AP* curve starts from the origin, increases at a decreasing rate, reaches a maximum and then starts falling. *AP* curve is **inverted-U shaped.** As long as *TP* is positive, *AP* is positive. It can be illustrated with the help of an *AP* schedule given in Table 5.2 and an *AP* curve given in Fig. 5.2.

Table 5.2 ***AP* Schedule**

Units of Labour (*L*)	*TP* (units)	$AP = \frac{TP}{L}$ (units)
0	0	0
1	4	4
2	10	5
3	18	6
4	24	6
5	28	5.6
6	30	5
7	30	4.3
8	28	3.5

From the *AP* schedule, it is clear that initially *AP* is zero when no labour is employed, then it increases till three units of labour are employed, reaches a maximum when four units of labour are employed and then starts declining.

In Fig. 5.2, values of *AP* are shown on the *y*-axis and units of labour on the *x*-axis. *AP* curve is inverted *U*-shaped.

5.3.3 Marginal Product (*MP*) or Marginal Physical Product (MPP)

Marginal Product (*MP*). It is defined as the change in *TP* resulting from the employment of an additional unit of a variable factor (labour). Symbolically, *MP* can be written as:

$$MP = \frac{\text{Change in Total Product}}{\text{Change in Labour Input}}$$

or

$$MP = \frac{\Delta TP}{\Delta L}$$

MP can also be calculated from the values of *TP* by the formula:

$$MP_n = TP_n - TP_{n-1}$$

where,

n = Number of labour units

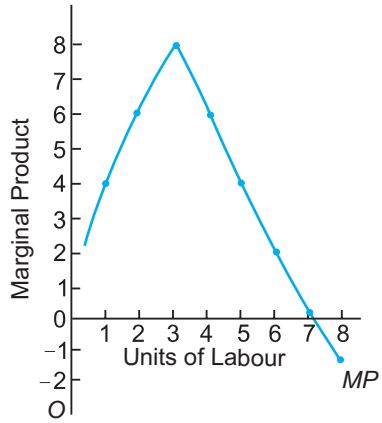

Fig. 5.3 *MP* Curve

Shape of *MP* Curve. The *MP* curve rises initially, reaches a maximum and then starts falling. **When *TP* is maximum, *MP* is zero.** When *TP* falls, *MP* is negative. It can be illustrated with a *MP* schedule given in Table 5.3 and a *MP* curve given in Fig. 5.3.

In the *MP* schedule, it is clear that initially *MP* value increases till the employment of three units of labour, then *MP* value starts declining to become zero with employment of seven units of labour and then becomes negative after that.

Table 5.3 ***MP* Schedule**

Units of Labour (*L*)	*TP*	$MP = \frac{\Delta TP}{\Delta L}$
0	0	–
1	4	4
2	10	6
3	18	8
4	24	6
5	28	4
6	30	2
7	30	0
8	28	– 2

In Fig. 5.3 units of labour are shown on the *x*-axis and marginal product is shown on the *y*-axis. *MP* curve is increasing in the initial stages of production, reaches a maximum with 3 units of labour and then declines. It becomes zero when 7 units of labour are employed

and *TP* is maximum. If the units of labour are increased beyond 7 units, marginal product curve will become negative. *MP* curve is **inverted *U*-shaped.**

5.3.4 Relationship between *TP, AP* and *MP*

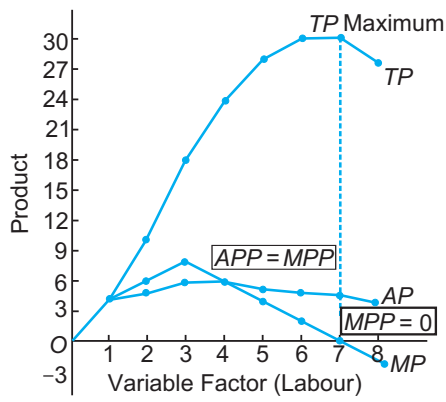

Fig. 5.4 Relationship between *TP*, *AP* and *MP*

The *AP* and *MP* schedules and curves are derived from the *TP* schedule and curve. The relationship between *TP*, *AP* and *MP* can be illustrated with a schedule given in Table 5.4 and a graph given in Fig. 5.4.

Table 5.4 ***TP*, *AP*** and ***MP*** **Production Schedule**

Variable Factor (Units of labour)	Total Product (*TP*) (units)	Average Product (*AP*) (units)	Marginal Product (*MP*) (units)
0	0	0	–
1	4	4	4
2	10	5	6
3	18	6	8
4	24	6	6
5	28	5. 6	4
6	30	5	2
7	30	4. 3	0
8	28	3.5	–2

The relationship between *TP*, *AP* and *MP* is as follows:

1. *AP* curve is the slope of the straight line from the origin to each point on the *TP* curve. *MP* curve is the slope of the *TP* curve at each point.
2. When *AP* is maximum, *MP* = *AP*.
3. When *TP* is maximum, *MP* = 0.
4. When *TP* is falling, *MP* is negative.
5. As long as *TP* is positive, *AP* is positive.
6. Both *AP* and *MP* curves are inverted *U*-shaped.

5.3.5 Relationship between *TP* and *MP*

1. In Fig. 5.4 *MP* at any point on the *TP* curve is the slope of the *TP* curve at that point. The value of slope rises, then falls till *TP* is maximum. (at that point slope of *TP* curve is zero) and beyond that it is negative.
2. *MP* curve rises initially, reaches a maximum and declines after that.
3. When *TP* increases at increasing rate, *MP* increases.
4. When *TP* increases at decreasing rate, MP decreases and is positive.
5. When *TP* is maximum, *MP* is zero.
6. When *TP* falls, *MP* is negative. Its economic meaning is that additional labourer slows

down the production process, *i.e.*, total output falls. This implies that *MP* of that worker is negative.

7. *TP* is the area under the *MP* curve.

5.3.6 Relationship between *AP* and *MP*

Figure 5.4a brings out the relationship between *AP* and *MP* as follows:

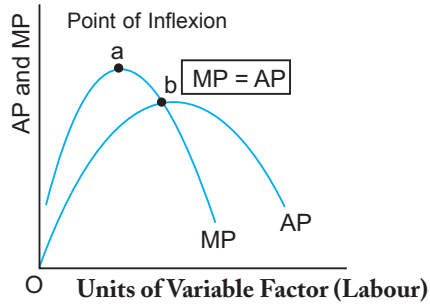

Fig. 5.4a Relationship Between AP and MP

1. Both *AP* and *MP* curves are derived from the *TP* curve since,

   $$AP = \frac{TP}{L} \text{ and } MP = \frac{\Delta TP}{\Delta L}.$$

2. When *MP* > *AP*, *AP* rises. [*MP* curve lies above *AP* curve. *MP* achieves its maximum point and starts falling still *AP* rises. When both *AP* and *MP* curves are rising, *MP* curve rises at a faster rate. The reason for rise in both *AP* and *MP* values is under utilisation of the fixed factor.]
3. When *MP* = *AP*, *AP* is maximum. *MP* curve cuts *AP* curve at its maximum point.
4. When *MP* < *AP*, *AP* falls. [*MP* curve lies below *AP* curve. When both *AP* and *MP* curves are falling, *MP* curve falls at a faster rate. The reason for all in both *AP* and *MP* values is full utilisation of the fixed factor.]
5. Both *AP* and *MP* curves are inverted 'U' shaped curve.
6. When MP is at its maximum, it is called **point** of **inflexion**.

5.4 RETURNS TO A FACTOR

It means change in total physical output when an additional unit of a variable input is employed with fixed inputs, modern economists explain it as law of variable proportion.

5.4.1 Law of Variable Proportion

The law of variable proportion is a widely observed law of production which takes place in the *short-run*. In the short-run, production can be increased by using more of the variable factor. The law is applicable to **all** sectors of an economy. **The law of variable proportion states that as we employ more and more units of a variable input, keeping other inputs fixed, the total product increases at increasing rate in the beginning then increases at diminishing rate and finally starts falling.**

That is, *MP* of a variable input initially rises, when the level of employment of the input is low, but after reaching a certain level of employment, it starts falling but is positive and finally continues to fall and becomes negative.

5.4.2 Assumptions of the Law

The assumptions of the law of variable proportion are:

1. State of technology remains the same.
2. All units of the variable factor, labour, are homogeneous.

3. There must always be some fixed input and diminishing returns results due to fixed supply of the fixed factor.

5.4.3 Three Phases of Production

Explanation of the law is divided into two parts: Tabular presentation and Graphical presentation.

Tabular Presentation.

Table 5.5 **Tabular Presentation of Law of Variable Proportion**

Units of Fixed input (Land) (Acre)	Units of Variable input (Labour)	Total Physical Product (units)	Marginal Physical Product (units)	Phases of Law of Variable Proportion
1	0	0	-	
1	1	4	4	Phase I
1	2	14	10	
1	3	34	20	
1	4	50	16	
1	5	62	12	Phase II
1	6	70	8	
1	7	74	4	
1	8	74	0	
1	9	70	– 4	Phase III
1	10	62	– 8	

The three phases can be identified by inspecting the behaviour of *MP* of variable input in the above table. *MP* of variable input rises up to 3 units. This is phase I in which *TP* increases at an increasing rate. From 4th unit to 8th unit of variable input, *MP* falls but remains positive. This is phase II in which *TP* increases at a decreasing rate. *MP* of variable input becomes negative from 10th unit. This is phase III in which *TP* starts falling.

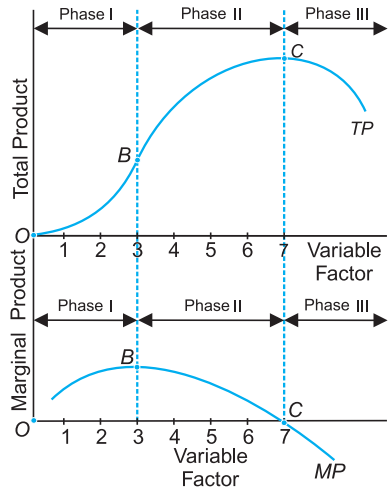

Fig. 5.5 Stages of Production of the Short-run Law

These three phases of the short-run law of production are graphically illustrated by the relationship between *TP* and *MP* curves. It is given in Fig. 5.5.

Phase I. **Phase of Increasing Returns**

It goes from the origin to the point where the *MP* curve is maximum (*i.e.*, from origin to point *B*). In this phases, *TP* curve is increasing at an increasing rate. *MP* curve rises and reaches a maximum.

Reasons. The reasons for increasing returns are:

1. Underutilisation of fixed factor (land),
2. Indivisibility of factors, and
3. Specialisation of labour.

A rational producer will **not operate** in this phase because the producer can always expand through phase I. It is a non-economic range.

Phase II. **Phase of Diminishing Returns**

It is the most important phase out of the three phases. Phase II of production ranges from the point where *MP* curve is maximum to the point where the *MP* curve is zero (*i.e.,* from point *B* to *C*). *MP* curve is positive but declining. *TP* curve increases at a decreasing rate and reaches a maximum. **A rational producer will always operate in this phase.** The law of diminishing returns operates in phase II.

Reasons. The reasons for diminishing returns are:

1. Optimal use of fixed factor, and
2. Lack of perfect substitutes between factors.

Phase III. **Phase of Negative Returns**

It covers the entire range over which *MP* curve is negative. In this phase, *TP* curve falls (after point *C*). A rational producer will **not operate** in this phase, even with free labour, because he could increase his output by employing less labour. It is a non-economic and an inefficient phase.

Reasons. The reason for negative returns is: Over utilisation of fixed factor.

5.4.4 Reasons Behind Increasing and Diminishing Returns to a Factor

The reasons for increasing returns to a variable factor are:

(*a*) **Underutilisation of fixed factor.** The fixed factor, land, is underutilised in relation to labour employed on it. This helps in better utilisation of the fixed factor. It results in increasing returns.

(*b*) **Indivisibility of factors.** The factors employed in the production process are indivisible, *i.e.,* they cannot be divided into smaller parts. Thus, when more units of the variable factor are combined with the fixed factor, returns are increasing.

(*c*) **Specialisation and division of labour.** As the number of labourers are increased, specialisation and division of labour will lead to increasing returns.

The reasons for diminishing returns to a variable factor are:

(*a*) **Optimum use of fixed factor.** Returns start diminishing when the fixed factor, land, is fully utilised in relation to labour employed on it. In other words, the quantity of fixed factor is just right in relation to the quantity of the variable factor.

(*b*) **Lack of perfect substitutes between factors.** All factors of production are in scarce supply. When there is an imperfect substitutes of a factor with another factor, returns start diminishing.

5.4.5 Postponement of the Law

The law of variable proportion can be postponed if:

(*a*) Improvement in technology takes place. It means that for some time due to improvement in the technology of production the law becomes inoperative.

(*b*) Some substitutes of the fixed factor are discovered. It means that all factors have become variable. The law will become inoperative till the newly discovered substitute factors are used.

Table 5.6 summarises the three phases of the returns to a factor or the law of Variable Proportion which takes place in the short-run.

Table 5.6 **Phase or Phases of the Law of Variable Proportion**

Phase		*TP*	*MP*	Phases Reference Point (Fig. 5.5)
Phase I	Increasing Returns to Factor	Starts from origin and increases at an increasing rate. *TP* is convex.	Increases, reaches a maximum.	From origin to point *B*.
Phase II	Diminishing Returns to Factor	Increases at a decreasing rate till it reaches the maximum point. *TP* is concave.	Falls continously till it is equal to zero.	From point *B* to point *C*
Phase III	Negative Returns to Factor	Falls continuously but is positive. *TP* is downward sloping.	Negative.	Point *C* onwards.

SOLVED NUMERICAL PROBLEMS

Illustration 1. Identify the different output levels which make the different phases of the operations of the law of variable proportions from the following data.

Variable Input	0	1	2	3	4
Total Physical Product	0	8	20	20	16

Solution.

Variable Input	*TP*	*MP*	Phases
0	0	–	
1	8	8	Phase I
2	20	12	
3	20	0	Phase II
4	16	–4	Phase III

For output levels 0 to 20 units, Phase I of increasing returns operates, *i.e.,* till *MP* is maximum. For output level of 20 units, Phase II of diminishing returns operates, *i.e.,* from *MP* maximum till *MP* zero. For output level of 16 units, Phase III of negative returns operates as *MP* is negative.

Illustration 2.

Units of labour input	1	2	3	4	5	6
Total output (units)	50	110	150	180	180	150

State and briefly explain the law underlying the change in output as the input is changed. Also identify the various stages in the change in total product.

Solution.

Units of labour Input	*TP*	*MP*	Phases
1	50	50	Phase I
2	110	60	
3	150	40	Phase II
4	180	30	
5	180	0	
6	150	−30	Phase III

Calculating *AP* and *MP* values. The example shows the law of Variable Proportion. The three stages are identified as follows:

1. Phase I of increasing returns operates till *MP* is maximum, *i.e.*, till *TP* is 110 units.
2. Phase II of diminishing returns operates from maximum *MP* till zero *MP*, *i.e.*, from *TP* of 150 units till *TP* is 180 units.
3. Phase III of negative returns operates when *MP* is negative, *i.e.*, when *TP* level is of 150 units.

Illustration 3. The following table gives the marginal product schedule of labour. It is given that product of labour is zero at zero level of employment. Calculate the total and average product schedules of labour.

L	1	2	3	4	5	6
MP_L	3	5	7	5	3	1

Solution.

L	MP_L	TP_L	AP_L
1	3	3	3
2	5	8	4
3	7	15	5
4	5	20	5
5	3	23	4.6
6	1	24	4

Illustration 4. The following table gives the average product schedule of labour. Find the total product and marginal product schedules. It is given that the total product is zero at zero level of employment.

L	1	2	3	4	5	6
AP_L	2	3	4	4.25	4	3.5

Solution.

L	AP_L	TP_L	MP_L
0	0	0	–
1	2	2	2
2	3	6	4
3	4	12	6
4	4.25	17	5
5	4	20	3
6	3.5	21	1

Illustration 5. Complete the following table:

Units of labour	0	1	2	3	4	5	6
***TP* (units)**	0	20	–	–	88	–	–
***MP* (units)**	–	–	22	–	–	17	–
***AP* (units)**	0	–	–	22	–	–	20

Solution.

L	*TP*	*MP*	*AP*
0	0	–	0
1	20	20	20
2	42	22	21
3	66	24	22
4	88	22	22
5	105	17	21
6	120	15	20

Illustration 6. Identify the different phases of the law of variable proportions from the following schedule. Give reasons for your answer.

Unit of variable input	1	2	3	4	5
***TP* (units)**	4	9	13	15	12

Solution.

L	*TP*	*MP*	**Phases of Law of Variable Proportion**
1	4	4	Phase I: Increasing Returns to a factor
2	9	5	
3	13	4	Phase II: Diminishing Returns to a factor
4	15	2	
5	12	–3	Phase III: Negative Returns to a factor

Illustration 7. Calculate the *AP* and the *MP* of a factor from the following table of *TP* schedule.

Level of Factor Employment	0	1	2	3	4	5	6	7
***TP* (units)**	0	5	12	20	28	35	40	42

Solution.

Level of Factor Employment	***TP* (units)**	***AP* (units)**	***MP* (units)**
0	0	0	–
1	5	5	5 = (5– 0)
2	12	6	7 = (12–5)
3	20	6.6	8 = (20–12)
4	28	7	8 = (28–20)
5	35	7	7 = (35–28)
6	40	6.6	5 = (40–35)
7	42	6	2 = (42–40)

Illustration 8. The following table gives the *MP* of a factor. It is also known that the *TP* at zero level of employment is zero. Determine its *TP* and *AP* schedules.

Level of Factor Employment	1	2	3	4	5	6
***MP* (units)**	20	22	18	16	14	6

Solution.

Level of Factor Employment	***MP* (units)**	***TP* (units)**	***AP* (units)**
0	–	0	–
1	20	20	20
2	22	42	21
3	18	60	20
4	16	76	19
5	14	90	18
6	6	96	16

Illustration 9. The following table gives the *AP* of a factor. It is also known that the *TP* at zero level of employment is zero. Determine its *TP* and *MP* schedules.

Level of Factor Employment	1	2	3	4	5	6
***AP* (units)**	50	48	45	42	39	35

Solution.

Level of Factor Employment	***AP* (units)**	***TP* (units)**	***MP* (units)**
0	0	0	–
1	50	50	50

2	48	96	46
3	45	135	39
4	42	168	33
5	39	195	27
6	35	210	15

Illustration 10. State and briefly explain the law underlying the change in output as the input is changed. Also identify the various phases in the change in total product. Calculate *APP* and *MPP*.

Units of Labour input	1	2	3	4	5	6
Total output (units)	5	11	15	18	18	15

Solution.

Units of labour	**TP (units)**	**AP (units)**	**MP (units)**	**Phase of Law of Variable Proportions**	**Term used**
0	0	0	–		
1	5	5	5	Phase I	Increasing Returns
2	11	5.5	6		
3	15	5	4	Phase II	Diminishing Returns
4	18	4.5	3		
5	18	3.6	0		
6	15	2.5	–3	Phase III	Negative Returns

Points to Remember

Meaning of Production

Production is defined as the transformation of inputs into output. Production includes physical goods and services.

Production Function

1. Production function is the process of getting the maximum output from a given quantity of inputs in a particular time period. $Y = f(L, K)$ is a production function.
2. There are *two* types of production function:
   (*a*) Short-run production function. In this, some factors are in fixed supply.
   (*b*) Long-run production function. In this, all factors are in variable supply.

Concepts of Product

1. The *three* concepts of production are : total, average and marginal product. *Total product* is total quantity of goods produced by a firm with given inputs during a specified period of time.

   Average product is the amount of output per unit of the variable factor employed. $AP = \frac{TP}{L}$.

Marginal product is the change in total product resulting from the employment of one more unit of variable factor. $MP = \frac{\Delta TP}{\Delta L}$ or $MP_n = TP_n - TP_{n-1}$

2. *TP* curve starts from the origin, rises at an increasing rate, then rises at a decreasing rate, reaches a maximum and then starts falling.
3. Both *AP* and *MP* curves are graphically derived from the *TP* curve. Both *AP* and *MP* curves are inverted *U*-shaped. They have special relationship which is as follows:
   (*a*) $MP > AP$, when *AP* is rising.
   (*b*) $MP = AP$, when *AP* is at its maximum.
   (*c*) $MP < AP$, when *AP* is falling.

The Law of Variable Proportion

1. Law of variable proportion is a widely observed short-run law.
2. The law states that 'when total output of a commodity is increased by adding units of a variable factor, while the quantities of other inputs are held constant, the increase in total production, after some point, becomes smaller and smaller'. Initially *MP* rises and then falls. In law of diminishing *MP*, *MP* of variable input falls when one input is combined with fixed input.
3. *TP* and *MP* curves are graphically drawn to illustrate the law of Variable Proportions. The three stages or phases are partitioned into increasing, diminishing and negative returns.
4. A rational producer will always operate in Stage II with Diminishing Returns. In this stage *MP* curve is declining but positive. The reasons for diminishing returns are: (*a*) Optimal use of fixed factor. (*b*) Lack of perfect substitutes between factors.
5. Law can be postponed if (*a*) there is an improvement in technology, (*b*) new substitutes of fixed factors are discovered.

Test Your Knowledge

Very Short Answer Type Questions (*1 Mark*)

1. Distinguish between short-run and long-run production function.
2. Define production function. (*Foreign 2013,14*)
3. Define Law of Variable Proportion.
4. Give meaning of 'returns to a factor'. (*AI 2009, Delhi 2014*)
5. How is marginal product calculated? (*Foreign 2013*)
6. Define marginal product. (*AI 2014*)

Multiple Choice Questions

1. Production function means:
   (*a*) Physical relationship between inputs used and output
   (*b*) Technical relationship between inputs used and output
   (*c*) Financial relationship between inputs used and output
   (*d*) Both physical and technical relationship between inputs used and output

2. Short-run production function means:

(a) At least one factor is in fixed supply

(*b*) Two factors are in fixed supply

(c) All factors are in fixed supply

(*d*) One factor is in variable supply

3. When TP is falling, then MP is:

(*a*) Falling (*b*) Negative

(*c*) Zero (*d*) Maximum

4. When *TP* is maximum, *MP* is:

(*a*) Falling (*b*) Negative

(*c*) Zero (*d*) Maximum

5. When *TP* is at its point of inflexion, the *MP* is:

(*a*) Falling (*b*) Negative

(*c*) Zero (*d*) Maximum

6. When *AP* = *MP*, *AP* is:

(*a*) Falling (*b*) Negative

(*c*) Zero (*d*) Maximum

7. Law of Variable Proportions holds when:

(*a*) State of technology is same

(*b*) All units of variable factor are homogeneous

(*c*) There is at least one fixed factor

(*d*) All of the above

8. Stage II of Law of Variable Proportions is called:

(*a*) Diminishing returns

(*b*) Decreasing returns

(*c*) Falling returns

(*d*) Negative returns

Short Answer Type Questions (*3/4 Marks*)

1. Differentiate between fixed factor and variable factor.

2. What is the relationship between *AP* and *MP* curves?

3. What are the reasons behind increasing returns to a factor?

4. Explain the relationship between Marginal Physical Product (*MP*) and Average Physical Product (*AP*) with the help of a diagram. (*Delhi 2012*)

5. What does the Law of Variable Proportions show? State the behaviour of total product according to this law. (*Foreign 2009, Delhi 2012*)

6. What does the Law of Variable Proportions show? State the behaviour of marginal product according to this law. (*AI 2012*)

7. Complete the following table: (*Delhi 2013*)

Units of Labour	Average Product (Units)	Marginal Product (Units)
1	8	.....
2	10	.....
3	.....	10
4	9	.....
5	.....	4
6	7	.....

[Ans: AP = 10, 8, MP = 8, 12, 6, 2]

8. Complete the following table : (*Delhi 2013*)

Units of Labour	Average Product (Units)	Marginal Product (Units)
1	16	.....
2	20	.....
3	.....	20
4	18	.....
5	.....	8
6	14	.....

[Ans: AP = 20, 16, MP = 16, 24, 12, 4]

9. Explain the law of variable proportions. Use diagram. (*AI 2014*)

10. State the behaviour of marginal product in the law of variable proportions. Explain the causes of this behaviour. (*Delhi 2014*)

11. State the different phases of change in total product according to the Law of Variable Proportions. Use diagram. (*Foreign 2014*)

12. Define production function. Distinguish between short run and long run production functions. (*Delhi 2016*)

13. Define marginal product. State the behaviour of marginal product when only one input is increased and other inputs are held constant. (*AI 2016*)

14. State different phases of the law of variable proportions on the basis of total product. Use diagram. (*Delhi 2017*)

15. Give the meaning and characteristics of production possibility frontier. (*AI 2017*)

16. Give the behaviour of marginal product and total product as more and more units of only one input are employed while keeping other inputs as constant. (*AI 2017*)

17. State the different phases in the behaviour of total product in the law of variable proportions. Also, show the same in a diagram. (*Foreign 2017*)

Long Answer Type Questions *(6 Marks)*

1. What are the three stages of production? Where will a rational producer operate?

2. Calculate *APP*s and *MPP*s of a factor. Also identify the various stages of production.

Units of Labour	1	2	3	4	5	6
Total Physical Product (units)	5	11	15	18	18	15

3. What are increasing returns to factor? How do they arise?

4. Identify the different output levels which make the different phases of the operations of the law of variable proportions from the following data. Calculate *APP* and *MPP*.

Variable Input	0	1	2	3	4
Total Physical Product (units)	0	8	20	20	16

5. What are the different phases in the behaviour of total product in the law of variable proportions? Use diagram. Also give reasons behind the behaviour in each phase. (*Delhi 2012*)

6. Explain the law of variable proportions with the help of total product and marginal product curves. (*Delhi 2010, AI 2012, 2013*)

7. What type of changes take place in total product and marginal product when there are

(*a*) increasing returns to a factor?

(*b*) diminishing returns to a factor?

Why do these changes take place? (*Foreign 2010*)

8. State the phases of changes in total product in the Law of Variable Proportions. Also explain the reason behind each phase. Use diagram. (*Foreign 2011, 12*)

9. Giving reasons, state whether the following statements are true or false : (*AI 2013*)

(*i*) Average product will increase only when marginal product increases.

(*iii*) Under diminishing returns to a factor, total product continues to increase till marginal product reaches zero.

10. Explain the Law of Variable Proportions. Use diagram. (*Foreign 2013*)

11. State the different phases of changes in Total Product and Marginal Product in the Law of Variable Proportions. Also show the same in a single diagram. (*Delhi 2015*)

12. What type of production function is this in which only one input is increased and others kept constant? State the behaviour of total product in this production function. (*Foreign 2016*)

Answers

Multiple Choice Questions

1. (*d*) **2.** (*a*) **3.** (*b*) **4.** (*c*) **5.** (*d*) **6.** (*d*) **7.** (*d*) **8.** (*a*)

❑❑

Cost

6

Chapter Scheme

6.1 Cost and Cost Function

6.2 Types of Cost

6.2.1 Short-run Costs

6.2.2 Long-run Costs

6.2.3 Explicit Cost and Implicit Cost

6.3 Total Cost (TC=TFC+TVC)

6.3.1 Total Fixed Cost or Supplementary Cost

6.3.2 Total Variable Cost

6.3.3 Total Cost

6.4 Average Cost (*AC* = *AFC* + *AVC*)

6.4.1 Average Fixed Cost

6.4.2 Average Variable Cost

6.4.3 Average Cost (AC) or Average Total Cost (ATC)

6.5 Relationship between *AC* and *AVC* Curves

6.6 Marginal Cost (*MC*)

6.7 Relationship between *TVC* and *MC* Curves

6.8 Relationship between *AC* and *MC* Curves

6.9 Relationship between AVC and MC Curves

6.10 Long-run Cost Curves (Only for Reference)

- **Solved Numerical Problems**
- **Points to Remember**
- **Test Your Knowledge**
- **Answers to MCQs**

6.1 COST AND COST FUNCTION

Cost is a derived function. It is derived from production function which describes the most efficient method of producing a commodity. **Cost of producing a commodity is the payment made to the factors of production which are used in the production of that commodity.**

Cost Function

A cost function shows the functional relationship between output and cost of production. It gives the least cost combinations of inputs corresponding to different levels of output.

Cost function is given as:

$$C = f(Q), \text{ ceteris paribus}$$

where, C = Cost

Q = Output

6.2 TYPES OF COST

The time factor is very important in the theory of cost. The time period is classified into two categories: short-run and long-run. Accordingly there are two types of costs:

6.2.1 Short-run Costs

The short-run costs are the costs over a period during which some factors are in fixed supply, like plant, machinery, etc. It is a sum total of fixed cost and variable cost incurred

by the producer in producing the commodity. Production in the short-run can be increased only to the possible extent by using fixed factors to the *full capacity* and by increasing the units of variable factors.

6.2.2 Long-run Costs

The long-run costs are the costs over a period long enough to permit changes in all factors of production. In this period, firms can increase production by using more of all factors. Supply of a commodity can be adjusted to changes in demand. (Not in Syllabus)

6.2.3 Explicit Cost and Implicit Cost

Explicit cost or direct cost is the actual money expenditure incurred by a firm to purchase or hire the inputs it needs in the production process. These inputs do not belong to the firm itself. These include wages, rent, interest, payment for power, insurance, advertising, etc. Explicit cost is also called *accounting cost* as it is explicitly shown in the firm's expenditure account. There is no difference between money cost and explicit cost.

Implicit cost or imputed cost is the estimated cost of inputs owned by the firm and used by the firm in its own production process. It includes payment for owned premises, self-invested capital and depreciation on capital equipment. Total cost of producing a commodity consists of both implicit and explicit costs. For calculating implicit cost, opportunity cost is taken to estimate the value of 'owned' resources. Thus **economic** cost is sum total of actual money expenditure on inputs (*i.e.*, explicit cost), estimated value of the inputs supplied by the owners including normal profit (*i.e.*, implicit cost).

Points of distinction between explicit and implicit costs are summarised in Table 6.1

Table 6.1 **Difference between Explicit and Implicit Costs**

Explicit Cost	Implicit Cost
1. It includes actual money expenditure incurred by a firm in hiring or buying the factor it needs in the production process.	1. It is not actual money expenditure but is the cost of factors owned by the firm and used by the firm in its production process.
2. It is explicitly shown in the firm's book of accounts and is thus, called accounting cost	2. It does not enter in the firm's books of accounts.
3. It is a payment concept.	3. It is a receipt concept, i.e., the payments are received by producer for self supplied services.
4. Examples: wages, rent, interest, insurance, etc.	4. Example: wages of self labour, rent for self owned premises, etc.

Illustration. An individual is both the owner and the manager of a shop taken on rent. Identify implicit cost and explicit cost from this information. Explain.

Solution. Implicit Cost: Estimated salary of the owner. Because the owner would have earned this salary if he had worked with a firm not owned by him.

Explicit Cost: Rent paid. Because it is actual money expenditure on input.

6.3 TOTAL COST (TC = TFC + TVC)

There are three costs in the short-run:

1. Total Cost
2. Average Cost
3. Marginal Cost

The total cost of production (*TC*) is divided into two parts: total fixed costs (*TFC*) and total variable costs (*TVC*), such that:

$$TC = TFC + TVC$$

6.3.1 Total Fixed Cost or Supplementary Cost

Fixed costs are those costs that do not change with a change in level of output. They are incurred irrespective of the level of output of good is produced. They are short-run costs. **Fixed costs are the sum total of expenditure incurred by the producer on the purchase or hiring of fixed factors of production.**

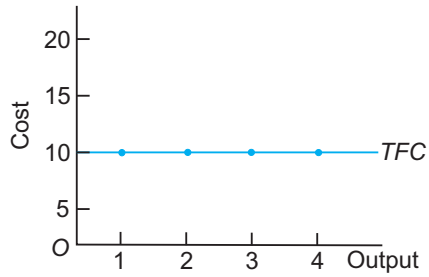

Fig. 6.1 *TFC* Curve—Horizontal Line

Examples of fixed costs are:

(*i*) overhead expenses,
(*ii*) wages/salaries of permanents workers,
(*iii*) depreciation of machinery, and
(*iv*) insurance amount.

Fixed costs are also known as overhead costs because they cover overhead expenses. The concept of *TFC* is explained with the help of a schedule given in Table 6.2 and a diagram given in Fig. 6.1.

Table 6.2 ***TFC* and *TVC* Schedules**

Output	*TFC* (₹)	*TVC* (₹)
0	10	0
1	10	10
2	10	18
3	10	30
4	10	45

The table shows that *TFC* remains constant at ₹ 10 whatever be the level of output. Shown graphically, *TFC* curve is always a straight line parallel to the *x*-axis. Since fixed factors are purchased before production actually starts, fixed costs are incurred even when output is zero. The intercept *TFC* curve makes with the *y*-axis is equal to the fixed cost which is ₹ 10.

6.3.2 Total Variable Cost

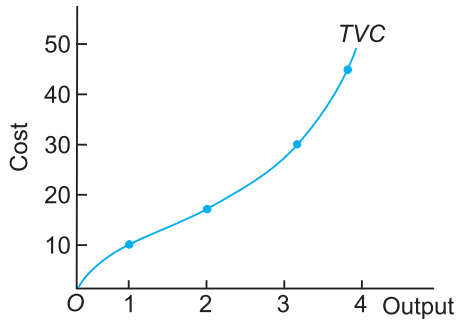

Fig. 6.2 *TVC* Curve—Inverse *S*-Shape

Variable costs are those costs which vary with the quantity of output produced. *Examples* of variable costs are (*i*) cost of direct labour, (*ii*) running expenses like cost of raw materials, fuel, etc. Variable costs are also called **Prime cost.** The *TVC* schedule is given in Table 6.2 and it is graphically illustrated in Fig. 6.2.

The table shows that when no output is produced, *TVC* is zero. As output produced increases, *TVC* rises initially at a decreasing rate and then at an increasing rate. Shown graphically, *TVC* curve is an **inverse *S*-shaped** curve. It originates from the origin, rises at a falling rate till 2 units of output are produced. Beyond that it rises at an increasing rate. **The reason behind its shape is the law of variable proportion.**

The difference between fixed cost and variable cost is shown in Table 6.3.

Table 6.3 **Difference Between Fixed and Variable Costs**

Fixed Cost (*FC*)	Variable Cost (*VC*)
1. *FC* are incurred on the fixed factors of production like machines, buildings, insurance, etc.	1. *VC* are incurred on variable factors of production like labour, raw materials, transport, etc.
2. *FC* do not increase or decrease with a rise or fall in the level of output.	2. *VC* changes with changes in the level of output.
3. *FC* cannot be changed during short-run.	3. *VC* can be changed during short-run.
4. *FC* are never zero even when production is stopped.	4. *VC* are zero when production is stopped.
5. Production at the loss of *FC* may continue.	5. Production at the loss of *VC* will not continue.
6. Graphically, *TFC* curve is parallel to *x*-axis.	6. Graphically, *TVC* curve is inverse *S*-shaped.

6.3.3 Total Cost

Total Cost (*TC*) is defined as the sum total of all costs of producing any given level of output. It is the total money expenditure incurred by a firm for obtaining factors of production required for production of a commodity. *TC* is derived by the sum total of *TFC* and *TVC*. Symbolically,

$$TC = TFC + TVC$$

TC schedule is shown in Table 6.4.

Table 6.4 ***TC* Schedule**

Units	*TFC*	*TVC*	*TC*
0	10	0	10
1	10	10	20
2	10	18	28
3	10	30	40
4	10	45	55

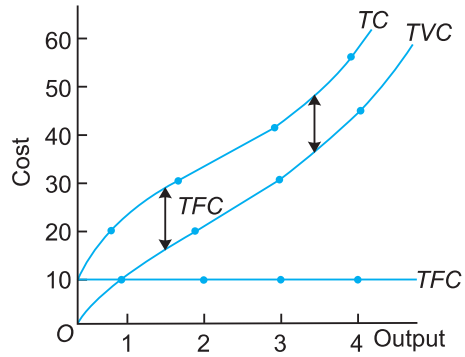

Fig. 6.3 Total Cost Curve—Inverse *S*-shape

TC curve is graphically illustrated in Fig. 6.3, where: *TFC* is a horizontal line and *TVC* is an inverse *S*-shaped starting from the origin. *TC* curve is an inverse *S*-shaped curve starting from the level of fixed cost (₹ 10). A change in *TC* is entirely due to change in *TVC*. *TC* curve is above the *TVC* curve by the amount of *TFC*. **The reason behind the shape of *TC* curve is the law of variable proportion.** The vertical distance between *TVC* and *TC* curves is the amount of *TFC*.

6.4 AVERAGE COST (*AC* = *AFC* + *AVC*)

In the short-run, the average cost curves are more important than the total cost curves. The average cost is easily obtained as follows:

$$TC = TFC + TVC \qquad ...(1)$$

Dividing equation (1) by the level of output (*X*), we get

$$\frac{TC}{X} = \frac{TFC}{X} + \frac{TVC}{X} \quad \text{or} \quad \boldsymbol{AC = AFC + AVC} \qquad ...(2)$$

where,

X = Level of output $\qquad$ AC = Average cost

AFC = Average fixed cost $\qquad$ AVC = Average variable cost

6.4.1 Average Fixed Cost

***AFC* is defined as the fixed cost of producing per unit of the commodity.** It is obtained by dividing *TFC* by the level of output. That is,

$$AFC = \frac{TFC}{\text{No. of units produced}} = \frac{TFC}{X}$$

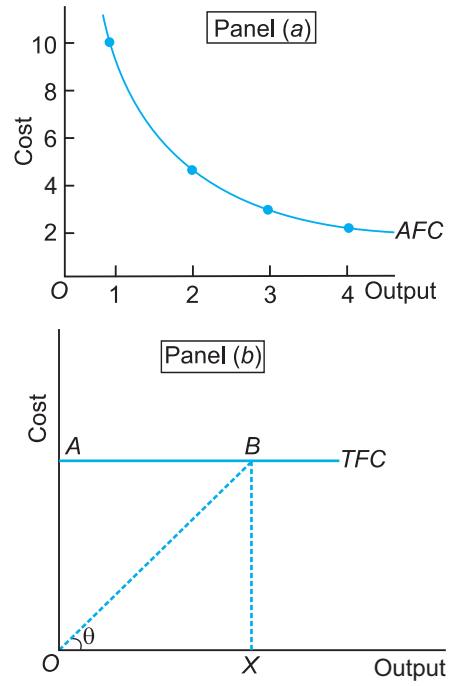

Fig. 6.4 *AFC* Curve: Rectangular Hyperbola

For instance, if *TFC* of producing 5 pencils is ₹ 50 then *AFC* will be ₹ 10. *AFC* schedule and curve are shown below in Table 6.5 and Fig. 6.4 (panel *a*) respectively.

Table 6.5 ***AFC* Schedule**

Units	*TFC*	*AFC*
0	10	∞
1	10	10
2	10	5
3	10	3.3
4	10	2.5

The *AFC* curve derived from *TFC* curve is a rectangular hyperbola.

It shows declining values of fixed cost per unit of output produced. The downward sloping *AFC* curve can never touch either the *x*-axis or the *y*-axis.
Another way of looking at *AFC* (See panel *b* of Fig. 6.4).

$$\text{Let, } AFC = \frac{TFC}{\text{Output}} = \frac{BX}{OX} = \tan\theta$$

6.4.2 Average Variable Cost

***AVC* is defined as the variable cost of producing per unit of the commodity.** It is obtained by dividing *TVC* by the level of output. That is,

$$AVC = \frac{TVC}{X}$$

For instance, if *TVC* of manufacturing 5 pencils is ₹ 100, then *AVC* will be ₹ 20.

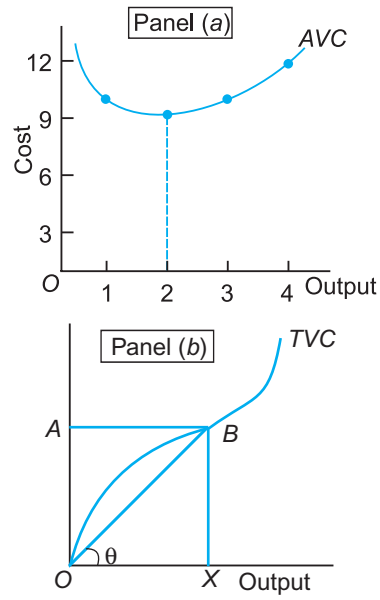

Fig. 6.5 *AVC* Curve—*U*-shape

AVC schedule and *AVC* curve are shown in Table 6.6 and Fig. 6.5 (panel *a*) respectively.

Table 6.6 ***AVC* Schedule**

Units	*TVC*	*AVC* (₹)
1	10	10
2	18	9
3	30	10
4	45	11.3

The *AVC* curve is derived from *TVC* curve and is *U*-shaped. It shows that as output increases, the value of *AVC* falls continuously till it reaches a minimum point. Beyond this point, the *AVC* starts rising. **The reason behind the *U*-shape of *AVC* curve is the law of variable proportion.**

Another way of looking at *AVC* (See panel *b* of Fig. 6.5):

Let $\angle BOX = \theta$

$$AVC = \frac{TVC}{\text{Output}} = \frac{BX}{OX} = \tan\theta$$

6.4.3 Average Cost (*AC*) or Average Total Cost (*ATC*)

***AC* is defined as cost of producing per unit of the commodity.**

AC can be derived in two ways:

1. *AC* is obtained by dividing *TC* by the level of output. Symbolically,

$$AC = \frac{TC}{X}$$

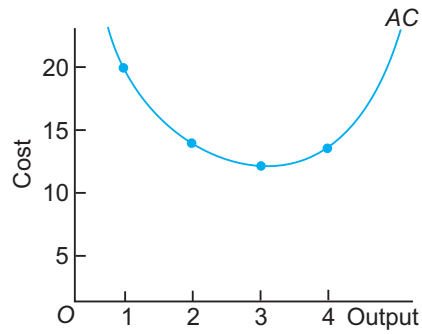

Fig. 6.6 *AC* Curve—*U*-shape

AC schedule and *AC* curve are shown in Table 6.7 and Fig. 6.6 respectively.

Table 6.7 ***AC* Schedule**

Units	*TC*	*AC*
1	20	20
2	28	14
3	40	13.3
4	55	13.8

The *AC* curve as derived from *TC* curve is *U*-shaped. It shows that as output increases the value of *AC* falls continuously till it reaches a minimum point. Beyond this point, the *AC* starts rising. **The reason behind the *U*-shape of *AC* curve is the law of variable proportion.**

2. *AC* can be obtained by adding *AFC* and *AVC* values, *i.e.*,

$$AC = AFC + AVC$$

The *AC* schedule and graph are shown in Table 6.8 and Fig 6.6 respectively.

Table 6.8 ***AC* Schedule**

Units	*AFC*	*AVC*	*AC*
1	10	10	20
2	5	9	14
3	3.3	10	13.3
4	2.5	11.3	13.8

AC curve is *U*-shaped. The reasons for *U*-shape of *AC* curve are:

1. **Basis of *AFC*.** *AC* includes *AFC* and *AFC* falls continuously with increase in output. Once *AVC* has reached its minimum point, point *a*, and starts rising, its rise is initially offset by the fall in the *AFC*. The result is that *AC* continues to fall. Ultimately, the rise in *AVC* becomes greater than the fall in the *AFC* so that *AC* starts rising.
2. **Basis of Law of Variable Proportion.** The *U*-shape of *AC* curve is due to the law of variable proportion. The law states that, initially when variable factor is combined with the fixed factor, production increases at an increasing rate implying *AC* falls. The best combination of fixed and variable factors occurs at point *b* on the *AC* curve. Beyond that point *AC* curve starts increasing due to overutilisation of the fixed factor.

6.5 RELATIONSHIP BETWEEN AC AND AVC CURVES

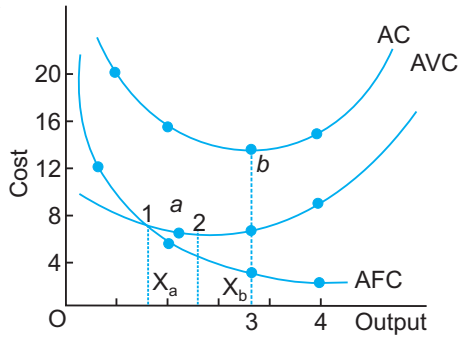

Fig. 6.7 *ATC* = *AFC* + *AVC*, is *U*-shaped

See Fig 6.7. It is clear that:

1. *AVC* is a part of *AC* since *AC* = *AFC* + *AVC*.
2. The minimum point of *AC* will *always* occur to the right of the minimum point of *AVC*, *i.e.*, point *b* will always be to the right of point *a*.

3. Both *AVC* and *AC* are *U*-shaped due to the law of variable proportion.
4. The difference between *AC* and *AVC* decreases with rise in the level of output because *AC* included *AFC* and *AFC* falls continuously as output level rises. *AVC* and *AC* can never meet each other because *AFC* is a rectangular hyperbola and can never cut *x*-axis.

6.6 MARGINAL COST (MC)

Marginal cost is defined as addition made to total variable cost or total cost when one more unit of output is produced. Symbolically,

$$MC = \frac{\Delta TVC}{\Delta X} \text{ or } \frac{\Delta TC}{\Delta X} \quad ...(1)$$

Alternatively,

$$MC = TC_n - TC_{n-1} \quad ...(2)$$

Since in short-run total cost, *TFC* and *TVC* are included. By definition additional cost cannot be fixed cost; it can only be variable cost that is why *MC* can be calculated from *TVC* also.

$$MC = \frac{\Delta TVC}{\Delta X}$$

or $MC = TVC_n - TVC_{n-1}$

Also,

$$\Sigma MC = TVC \quad ...(3)$$

i.e., sum total of *MC* corresponding to different level output becomes *TVC*.

For instance, if the *TVC* of producing 5 pencils is ₹ 150 and when 6 pencils are produced *TVC* rises to ₹ 162. Then *MC* is ₹ 12, *i.e.*, ₹ 12 is the addition to the *TVC* of ₹ 150 when the 6th pencil is produced.

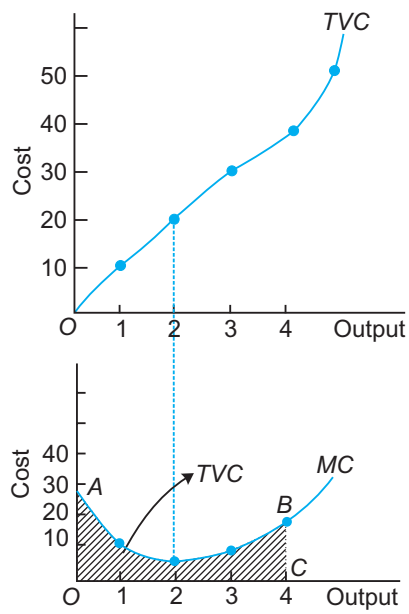

Fig. 6.8 *MC* Curve—*U*-shape

MC schedule is shown in Table 6.9 and *MC* curve is derived from *TVC* curve in Fig. 6.8.

Table 6.9 ***MC* Schedule**

Units	*TVC*	*MC*
0	0	–
1	10	10
2	18	8
3	30	12
4	45	15

MC curve, as derived from the *TVC* curve, is *U*-shaped. **The reason behind its shape is the law of Variable Proportion.**

6.7 RELATIONSHIP BETWEEN TVC AND MC CURVES

See Fig. 6.8. It is clear that:

1. *MC* is the slope of the *TVC* curve at each and every point. The value of slope declines continuously, reaches a minimum, and then starts rising.
2. To an inverse *S*-shape of *TVC* curve which starts from the origin *MC* is *U*-shaped.
3. *MC* is addition made *only* to variable cost. Fixed cost do not affect *MC*.
4. When *TVC* rises at a diminishing rate, *MC* declines.
5. When *TVC* rises at an increasing rate, *MC* rises.
6. *TVC* is equal to the sum of *MC*. Graphically, *TVC* is the area under the *MC* curve. *For example*, at output *OC* (or 4 units) *TVC* is equal to the area *OABC* (See Fig. 6.8).

6.8 RELATIONSHIP BETWEEN AC AND MC CURVES

Relationship between *AC* and *MC* is as follows:

1. Both *AC* and *MC* are derived from *TC* by the formulas:

$$AC = \frac{TC}{X}$$

and

$$MC = \frac{\Delta TC}{\Delta X}$$

2. Mathematical derivation of *AC* and *MC* values from the *TC* values is as follows:

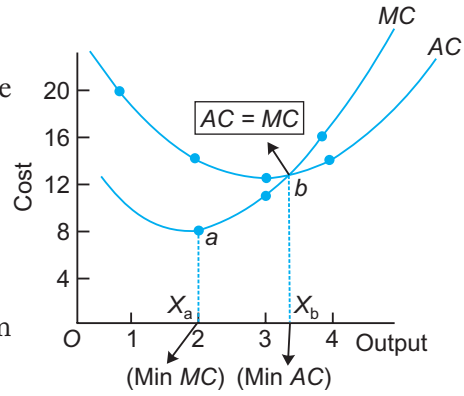

Fig. 6.9 *AC* and *MC* Curves

Table 6.10 ***AC* and *MC* Schedules**

Units	*TC*	*AC*	*MC*	*AVC*
0	10	–	–	–
1	20	20	10	10
2	28	14	8	9
3	40	13.3	12	10
4	55	13.8	15	11.3

3. Graphical derivation of *AC* and *MC* curves is given in Fig. 6.9.
4. Both *AC* and *MC* curves are *U*-shaped, reflecting the law of Variable Proportion.
5. *AC* includes both variable cost and fixed cost since *AC* = *AFC* + *AVC*. But *MC* is addition made only to variable cost when output is increased by one more unit.
6. When *MC* < *AC*, *AC* falls.
7. When *MC* = *AC*, *AC* is minimum and constant.
8. When *MC* > *AC*, *AC* rises.
9. There is a range over which *AC* is falling but *MC* is rising. This range is between the output levels X_a and X_b.
10. *MC* curve cuts the *AC* curve at its minimum point.

6.9 RELATIONSHIP BETWEEN AVC AND MC CURVES

The relationship between *AVC* and *MC* curves is as follows (see table 6.10 for reference):

1. Both *AVC* and *MC* are derived from *TVC* by the formulas,

$$AVC = \frac{TVC}{X}$$

and $MC = \frac{\Delta TC}{\Delta X}$ or $= \frac{\Delta TVC}{\Delta X}$ ... since *MC* is the change in *TVC* or *TC* due to additional unit produced.

2.

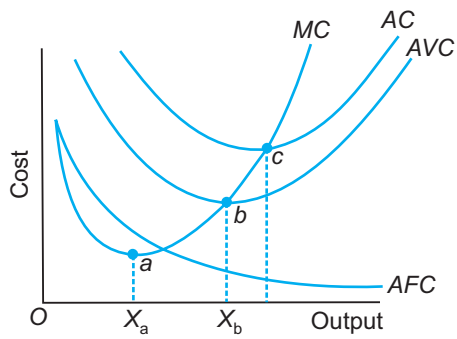

Fig. 6.10 Relationship Between *MC* and *AVC* Curves

Graphical derivation of *AVC* and *MC* curves is given in Fig. 6.10,

where,

X_a = Output corresponding to minimum point of *MC* curve.

X_b = Output corresponding to minimum point of *AVC* curve.

X_c = Output corresponding to minimum point of *AC* curve.

3. Both *AVC* and *MC* curves are *U*-shaped reflecting the law of Variable Proportion.
4. The minimum point of *AVC* curve (point *b*) will always occur to the right of the minimum point of *MC* curve (point *a*).
5. When *MC* < *AVC*, *AVC* falls.
6. When *MC* = *AVC*, *AVC* is minimum and contant.
7. When *MC* > *AVC*, *AVC* rises.
8. There is a range over which *AVC* is falling and *MC* is rising. This range is between the output levels X_a and X_b.
9. *MC* curve cuts *AVC* curve to its lowest point.

6.10 LONG-RUN COST CURVES (ONLY FOR REFERENCE)

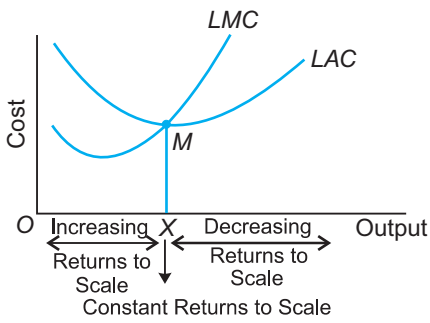

Fig. 6.11 The Long-run Average and Marginal Cost Curves

Two important costs in the long-run are:

In the long-run all inputs are variable. There are no fixed factors and no fixed costs. Firm's long-run decisions are called **planning** decisions. In the long-run, there are few constraints facing a firm. **A firm attempts to maximise long-run profits by selecting a short-run scale of plant that minimises cost.** The firm has to very carefully decide the short-run plant size it wants to build on the basis of future demand for the product. A wrong decision will lead to higher production cost and lesser profit. For this reason the long-run cost curves are very important as they help in correct choice of a production technology.

1. Long-run Average Costs (*LAC*)
2. Long-run Marginal Cost (*LMC*)

The *LAC* shows the average cost of production when all factors are variable in supply. ***LAC* shows the minimum cost per unit of producing each level of output when the capacity of the firm can be varied.**

The *LMC* shows minimum additional long-run total cost when output is increased by one more unit. Both *LAC* and *LMC* are *U*-shaped. They are graphically shown in Fig. 6.11.

In the figure, *LAC* curve is *U*-shaped. The reason behind the *U*-shape of the *LAC* is the **law of returns to scale**. According to this law, a firm enjoys increasing returns to scale when it increases the scale of its operation. Increasing returns occurs due to merits of division of labour and volume discounts. Constant returns to scale operates at a single level of output, *OX*. Decreasing returns to scale operates when the firm expands beyond its optimum capacity.

Relationship between *LAC* and *LMC* curves:

1. The *U*-shape of the *LAC* curve implies that *LMC* is also *U*-shaped.
2. The *LMC* curve cuts the *LAC* curve at the latter's minimum point.
3. When *LAC* is falling, *LMC* is below it.
4. When *LAC* is rising, *LMC* is above it.
5. When *LAC* is at its minimum point, then *LMC* = *LAC*.

SOLVED NUMERICAL PROBLEMS

Illustration 1. Total Fixed Cost is ₹ 90, complete the following table:

Output (Units)	Average Variable Cost (₹)	Total Cost (₹)	Marginal Cost (₹)
1	10	—	—
2	20	—	—
3	15	—	—

Solution. $TC = TFC + TVC$ where,

TFC = ₹ 90.

$TVC = (AVC).$ (Output)

$$MC = \frac{\Delta TVC}{\Delta X}$$

Output (Units)	*AVC* (₹)	*TVC* (₹)	*TFC* (₹)	*TC* (₹)	*MC* (₹)
0	0	0	90	90	–
1	10	10	90	100	10
2	20	40	90	130	30
3	15	45	90	135	5

Illustration 2. Given that the total fixed cost is ₹ 60, complete the following table:

Output (Units)	Average Variable Cost (₹)	Total Cost (₹)	Marginal Cost (₹)
1	20	—	—
2	15	—	—
3	20	—	—

Solution.

Output (Units)	*AVC* (₹)	*TVC* (₹)	*TFC* (₹)	*TC* (₹)	*MC* (₹)
0	0	0	60	60	–
1	20	20	60	80	20
2	15	30	60	90	10
3	20	60	60	120	30

Illustration 3. Fixed cost of a firm is ₹ 60. Calculate *ATC* and *AVC* at each level of output.

Output	1	2	3	4
MC (in ₹)	30	26	28	32

Solution.

Output	*MC* (₹)	*TFC* (₹)	*TC* (₹)	*TVC* (₹)	*AFC* (₹)	*AVC* (₹)	*AC* (₹)
0	0	60	60	0	0	0	0
1	30	60	90	30	60	30	90
2	26	60	116	56	30	28	58
3	28	60	144	84	20	28	48
4	32	60	176	116	15	29	44

Illustration 4. Calculate *MC* and *AVC* at each level of output.

Output	0	1	2	3	4
TC (₹)	100	160	212	280	356

Solution.

Output (Units)	*TC* (₹)	*MC* (₹)	*TFC* (₹)	*TVC* (₹)	*AVC* (₹)
0	100	–	100	0	0
1	160	60	100	60	60
2	212	52	100	112	56
3	280	68	100	180	60
4	356	76	100	256	64

Illustration 5. A firm is producing 20 units. At this level of output, the *ATC* and *AVC* are respectively equal to ₹ 40 and ₹ 37. Find out the total fixed cost of this firm.

Solution. $TFC = AFC \times \text{output} = (AC - AVC) \times \text{output}$

$= (40 - 37) \times 20 = 3 \times 20 =$ ₹ 60.

Illustration 6. A firm's total cost schedule is given in the following table:

Output (Units)	Total Cost (₹)
0	40
1	120
2	170
3	180
4	210
5	260
6	340
7	440
8	550

(*a*) What is the total fixed cost of this firm?

(*b*) Derive the *AFC*, *AVC*, *ATC* and *MC* schedules.

Solution.

Output	*TC* (₹)	*TFC* (₹)	*TVC* (₹)	*AFC* (₹)	*AVC* (₹)	*AC* (₹)	*MC* (₹)
0	40	40	0	–	–	–	–
1	120	40	80	40	80	120	80
2	170	40	130	20	65	85	50
3	180	40	140	13.3	46.7	60	10
4	210	40	170	10	42.5	52.5	30
5	260	40	220	8	44	52	50
6	340	40	300	6.6	50	56.6	80
7	440	40	400	5.7	57.1	62.8	100
8	550	40	510	5	63.7	68.7	110

Use the formula.

$$AFC = \frac{TFC}{\text{Output}}$$

$$AC = \frac{TC}{\text{Output}}$$

$$AVC = AC - AFC$$

$$MC = \frac{\Delta TVC}{\Delta \text{Output}}$$

Illustration 7. Complete the following table if the *AFC* at 1 unit of production is ₹ 60.

Output (units)	*TC* (₹)	*TVC* (₹)	*TFC* (₹)	*AVC* (₹)	*AFC* (₹)	*ATC* (₹)	*MC* (₹)
1	90	—	—	—	—	—	—
2	105	—	—	—	—	—	—
3	115	—	—	—	—	—	—
4	120	—	—	—	—	—	—
5	135	—	—	—	—	—	—
6	160	—	—	—	—	—	—
7	200	—	—	—	—	—	—
8	260	—	—	—	—	—	—

Solution.

Output (units)	*TC* (₹)	*TVC* (₹)	*TFC* (₹)	*AVC* (₹)	*AFC* (₹)	*AC* (₹)	*MC* (₹)
0	60	0	60	0	0	0	0
1	90	30	60	30	60	90	30
2	105	45	60	22.5	30	52.5	15
3	115	55	60	18.3	20	38.3	10
4	120	60	60	15	15	30	5
5	135	75	60	15	12	27	15
6	160	100	60	16.7	10	26.7	25
7	200	140	60	20	8.5	28.5	40
8	260	200	60	25	7.5	32.5	60

Illustration 8. A firm's fixed cost is ₹ 2,000. Compute the *TVC*, *AVC*, *TC* and *ATC* from the following table.

Output (Units)	Marginal Cost (₹)
1	2,000
2	1,500
3	1,200
4	1,500
5	2,000
6	2,700
7	3,500

Solution.

Output (units)	*MC* (₹)	*TC* (₹)	*ATC* (₹)	*TVC* (₹)	*AVC* (₹)
0	–	2000	–	–	–
1	2000	4000	4000	2000	2000
2	1500	5500	2750	3500	1750

3	1200	6700	2233.3	4700	1566.6
4	1500	8200	2050	6200	1550
5	2000	10200	2040	8200	1640
6	2700	12900	2150	10900	1816.6
7	3500	16400	2342.8	14400	2057.1

Note. Total cost at zero level of output will be equal to total fixed cost.

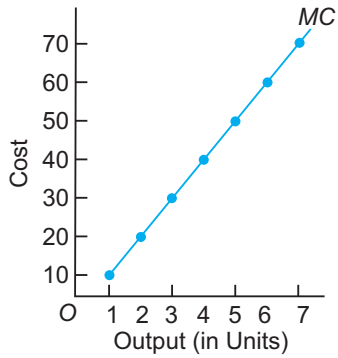

Illustration 9. Suppose that a firm's total fixed cost is ₹ 100, and the marginal cost schedule of a firm is the following:

Output (Units)	1	2	3	4	5	6	7
Marginal Cost (₹)	10	20	30	40	50	60	70

(*a*) Is the *MC* curve *U*-shaped?

(*b*) Derive the *AVC* schedule. Will the *AVC* curve be *U*-shaped? Discuss why or why not.

Solution.

(*a*) Normally *MC* curve is *U*-shaped due to application of law of variable proportions. But in the present case, *MC* curve will be a rising curve because *MC* values are continuously increasing with increase in output.

(*b*) Schedule showing *AVC*.

Output (Units)	***MC* (₹)**	***TFC* (₹)**	***TC* (₹)**	***TVC* (₹)**	***AVC* (₹)**
0	—	100	100	—	—
1	10	100	110	10	10
2	20	100	130	30	15
3	30	100	160	60	20
4	40	100	200	100	25
5	50	100	250	150	30
6	60	100	310	210	35
7	70	100	380	280	40

Normally *AVC* curve is *U*-shaped because of law of variable proportions. But in the present case, *AVC* will be a rising curve because the *AVC* values are continuously rising with increase in output.

Illustration 10. Given below is the cost schedule of a firm. Its total fixed cost is ₹ 100. Calculate average variable cost and marginal cost at each given level of output.

Output (Units)	1	2	3	4
Total Cost (₹)	350	450	610	820

Solution.

Output (Units)	*TC* (₹)	*TFC* (₹)	*TVC* (₹)	*AVC* (₹)	*MC* (₹)
1	350	100	250	250	250
2	450	100	350	175	100
3	610	100	510	170	160
4	820	100	720	180	210

Illustration 11. From the given table, calculate *TVC* and *AVC*.

Output (Units)	1	2	3	4
Marginal Cost (₹)	40	30	35	39

Solution.

Output (Units)	Marginal Cost (₹)	Total Variable Cost (₹)	Average Variable Cost $\left(\frac{TVC}{Q}\right)$ (₹)
1	40	40	$\frac{40}{1} = 40$
2	30	70	$\frac{70}{2} = 35$
3	35	105	$\frac{105}{3} = 35$
4	39	144	$\frac{144}{4} = 36$

Illustration 12. Complete the following table:

Output (Units)	Average Fixed Cost (₹)	Marginal Cost (₹)	Total Cost (₹)
1	—	—	—
2	—	20	164
3	40	16	—
4	—	—	198
5	24	20	—

Solution.

Output (units)	*AFC* (₹)	TFC = *AFC* × Output (₹)	*TC* (₹)	*MC* (₹)
0	—	120	120	—
1	120	120	144	24
2	60	120	164	20
3	40	120	180	16
4	30	120	198	18
5	24	120	218	20

Illustration 13. Complete the following table:

Output (Units)	Average Variable Cost (₹)	Total Cost (₹)	Marginal Cost (₹)
1	—	60	20
2	18	—	—
3	—	—	18
4	20	120	—
5	22	—	—

Solution.

Output (Units)	*AVC* (₹)	TC (₹)	*MC* (₹)	*TFC* (₹)	*TVC* (₹)
0	—	40	—	40	0
1	20	60	20	40	20
2	18	76	16	40	36
3	18	94	18	40	54
4	20	120	26	40	80
5	22	150	30	40	110

1. Calculate *TFC* from *TC* and *MC* figures for 1 unit of output. Also, add what happens at zero level of output.
2. Calculate *TVC* and apply rules for fill in the blanks.

Illustration 14. Complete the following table: (*Delhi 2012*)

Output (Units)	Total Cost (₹)	Average Variable Cost (₹)	Marginal Cost (₹)
0	24		
1	44	—	—
2	—	15	—
3	—	—	15
4	88	—	—

Solution.

Output (Units) (X)	Total cost (₹) TC ($TFC+TVC$)	Average variable cost (₹) $\left(AVC = \frac{TVC}{X}\right)$	Marginal cost (₹) $= \frac{\Delta TVC}{\Delta X}$	TFC (₹)	TVC (₹)
0	24	—	—	24	0
1	44	$\frac{20}{1} = 20$	$\frac{20}{1} = 20$	24	20
2	54	15	$\frac{10}{1} = 10$	24	$\frac{TVC}{2} = 15$ $\Rightarrow TVC = 30$
3	69	$\frac{45}{3} = 15$	15	24	45
4	88	$\frac{64}{4} = 16$	$\frac{19}{1} = 19$	24	64

Points to Remember

Cost and Cost Function

Cost is defined as the payment made to the factors of production used in the production of the commodity. Cost function studies the functional relationship between output and cost of production. $C = f(x)$, ceteris paribus.

Types of Cost

1. **Short-run Cost.** It occurs when some factors of production are in fixed supply. It is a sum total of fixed cost and variable cost.
2. **Long-run Cost.** It occurs when all factors of production are in variable supply.

Total, Average and Marginal Costs

There are three costs in the short-run—*TC*, *AC* and *MC*.

1. Total Cost

It is divided into two parts *TFC* and *TVC* such that $TC = TFC + TVC$.

(*a*) *TFC* are overhead costs and they remain constant or fixed whatever be the level of output. *TFC* curve is a horizontal line parallel to the *x*-axis.

(*b*) *TVC* are costs due to increased use of variable factors like raw material, labour, etc. *TVC* is inverse *S*-shaped starting from the origin due to law of variable proportion. *TC* is aggregate of *TFC* and *TVC*.

2. Average Cost

From the $TC = TFC + TVC$ equation, we obtain $AC = AFC + AVC$.

(*a*) *AFC* is fixed cost per unit of output produced. It is a rectangular hyperbola.

(*b*) *AVC* is variable cost per unit of output produced. It is *U*-shaped due to law of variable proportion.

(*c*) *AC* is also called average total cost (*ATC*). It can be obtained in two ways:

(*i*) $AC = \frac{TC}{X}$. It gives *U*-shaped *AC* curve. The reason behind its shape is the law of variable proportion.

(*ii*) $AC = AFC + AVC$. By vertically aggregating *AFC* and *AVC* values we get *U*-shaped *AC* curve. The minimum point of *AC* curve will always occur to the right of the minimum point of the *AVC* curve.

3. Marginal Cost

MC is addition made to *TVC* when one more unit of output is produced or $MC = \frac{\Delta TC}{\Delta Q}$ or $= \frac{\Delta TVC}{\Delta Q}$. Also $MC = TC_n - TC_{n-1}$ or $TVC_n - TVC_{n-1}$. *MC* is the slope of the *TVC* curve at each and every point. *MC* curve is *U*-shaped reflecting the law of variable proportion.

4. Relationship Between *AC* and *MC*

1. *AC* and *MC* curves are derived from *TC* curve since $AC = \frac{TC}{X}$ and $MC = \frac{\Delta TC}{\Delta X}$.
2. Both *AC* and *MC* curves are *U*-shaped reflecting the law of variable proportions.
3. When *AC* is falling, *MC* is below it.
4. When *AC* is rising, *MC* is above it.
5. When *AC* is neither falling nor rising, $MC = AC$.
6. There is a range over which *AC* is falling and *MC* is rising.
7. *MC* curve cuts the *AC* curve at its minimum point.

5. Relationship Between *AVC* and *MC*

The points of relationship between *AVC* and *MC* are same as those between *AC* and *MC*.

Long-run Cost Curves

In the long-run, all factors are in variable supply. There are two main costs in the long-run: *LAC* and *LMC*. Both *LAC* and *LMC* are *U*-shaped due to law of returns to scale.

Test Your Knowledge

Very Short Answer Type Questions (1 Mark)

1. What does cost mean in economics? (*Delhi 2014*)
2. Define short-run and long-run costs.
3. How is *TVC* derived from *MC* ?
4. How is *MC* derived from *TVC* ?
5. Express total costs in terms of fixed and variable cost.
6. Define fixed costs. (*Foreign 2014*)
7. What does the *AFC* curve look like? Why does it look so?
8. Define variable costs. (*Foreign 2014*)
9. Draw *TC*, *TFC* and *TVC* curves in a single diagram.
10. Draw *AC*, *AVC* and *AFC* curves in a single diagram.
11. Briefly explain the concept of the cost function.
12. What is the difference between *TC* and *TVC* called?
13. What will happen to *ATC* when $MC > ATC$?
14. What happens to *ATC* when $MC = ATC$?
15. What happens to *ATC* when $MC < ATC$?
16. When *AC* is rising, what is the relation between *MC* and *AC*?
17. At what point does the *SMC* curve cut the *AVC* curve?
18. At what point does the *SMC* curve cut *SAC* curve?
19. Can there be some fixed cost in the long-run? If not why?
20. Why is average total cost greater than average variable cost?
21. What is the behaviour of average fixed cost as output increases? (*Delhi 2012*)
22. What is the behaviour of Total Variable Cost, as output increases? (*AI 2012*)
23. Why does average fixed cost fall with increase in output? (*AI 2012*)
24. Give two examples of fixed costs. (*Delhi 2013*)
25. Define marginal cost. (*Foreign 2012*, *Delhi 2013*)
26. Give two examples of variable costs. (*Delhi 2013*)
27. What is the relation between marginal cost and average variable cost when marginal cost is rising and average variable cost is falling? (*Delhi 2016*)
28. What is the relation between Average Variable Cost and Average Total Cost, if Total Fixed Cost is zero? (*AI 2016*)
29. A producer borrows money to run a business but manage the business himself. Identify implicit cost. (*Foreign 2016*)
30. What is the relation between marginal cost and average cost when average cost is constant? (*Delhi 2016*)
31. What happens to the differences between Average Total Cost and Average Variable Cost as production is increased. (*AI 2016*)

32. What is the relation between marginal cost and average cost when average cost is rising? (*Delhi 2016*)

33. What happens to the difference between Total cost and Total Variable Cost as output is increased. (*AI 2016*)

Multiple Choice Questions

1. TC curve is _____ shaped starting from _____ .

(*a*) Inverse–*S*, origin (*b*) Inverse–*S*, total fixed cost level

(*c*) Straight line, average fixed cost level (*d*) Straight line, total fixed cost level

2. *AVC* is defined as:

(*a*) Variable cost per unit of output produced

(*b*) Cost of one unit of output produced

(*c*) Additional cost of one unit of output produced

(*d*) None of the above

3. When *AC* = *MC*, *AC* is _____.

(*a*) Minimum (*b*) Falling (*c*) Rising (*d*) Maximum

4. Total cost at zero level of output will be = _____?

(*a*) *TFC* (*b*) *TVC* (*c*) *AC* (*d*) *AFC*

5. *MC* curve is _____ shaped.

(*a*) *L*-shaped (*b*) Straight line (*c*) *U*-shaped (*d*) Inverse *S*-shaped

6. Reason for the U-shape of *MC* curve is:

(*a*) Law of Variable Proportions (*b*) Returns to Scale

(*c*) Law of diminishing cost (*d*) Law of increasing cost

7. There is a range when *AC* is falling and _____.

(*a*) *MC* is rising (*b*) *TC* is rising (*c*) *AVC* is constant (*d*) None of the above

8. The _____ distance between *TVC* and *TC* is _____.

(*a*) Vertical, *TFC* (*b*) Horizontal, *TFC*

(*c*) Horizontal, *AFC* (*d*) Vertical, *AFC*

9. How many costs exist in the short-run?

(*a*) 1 (*b*) 3 (*c*) 2 (*d*) 7

10. Suppose total revenue is rising at a constant rate as more and more units of a commodity are sold, marginal revenue would be: (*Delhi 2016*)

(*a*) Greater than average revenue (*b*) Equal to average revenue

(*c*) Less than average revenue (*d*) Rising

Short Answer Type Questions (3/4 Marks)

1. Given below is the cost schedule of a firm. Its average fixed cost is ₹ 20 when it produces 3 units. (*Delhi 2010*)

Output (Units)	1	2	3
Average variable cost (₹)	30	28	32

Calculate its marginal cost and average total cost at each given level of output.

2. A firm's average fixed cost, when it produces 2 units, is ₹ 30. Its average total cost schedule is given below. Calculate its marginal cost and average variable cost at each level of output. (*AI 2010*)

Output (Units)	1	2	3
Average total cost (₹)	80	48	40

3. Total fixed cost of a firm is ₹ 60. Given below is its average variable cost schedule. Calculate its marginal cost and average total cost at each level of output. (*Foreign 2010*)

Output (Units)	1	2	3
Average variable cost (₹)	20	16	18

4. Giving examples, explain the meaning of cost in economics. (*Delhi 2011*)

5. Define marginal cost. Explain its relation with average cost. (*AI 2011*)

6. Giving examples, distinguish between fixed cost and variable cost. (*Foreign 2011*)

7. What is opportunity cost? Explain with the help of a numerical example. (*Delhi 2012*)

8. Draw Average Variable Cost, Average Total Cost and Marginal Cost Curves in a single diagram. (*Delhi 2012*)

9. An individual is both the owner and the manager of a shop taken on rent. Identify implicit cost and explicit cost from this information. Explain. (*Delhi 2012*)

10. Draw Total Variable Cost, Total Cost and Total Fixed Cost curves in a single diagram. (*AI 2012*)

11. A producer starts a business by investing his own savings and hiring the labour. Identify implicit and explicit costs from this information. Explain. (*AI 2012*)

12. A producer borrows money and starts a business. He himself looks after the business. Identify implicit and explicit costs from this information. Explain. (*AI 2012*)

13. A farmer takes a farm on rent and carries on farming with the help of family members. Identify explicit and implicit costs from this information. Explain. (*AI 2012*)

14. A producer starts a business by investing his own savings. He employs a manager to look after the business. Identify the explicit and implicit costs from this information. Explain. (*Foreign 2012*)

15. A producer takes a building on rent for carrying out business. He looks after the business himself. Identify the implicit and explicit costs from this information. Explain. (*Foreign 2012*)

16. Complete the following table: (*Delhi 2012*)

Output (Units)	Total Cost (₹)	Average Variable Cost (₹)	Marginal Cost (₹)
0	24	—	—
1	44	—	—
2	—	15	—
3	—	—	15
4	88	—	—

17. Explain the relationship between marginal cost and average variable cost. (*AI 2012*)

18. Complete the following table: (*Delhi 2013*)

Output (Units)	Average Cost (₹)	Marginal Cost (₹)
1	12	.....
2	10	.....
3	.....	10
4	10.5	.....
5	11	.....
6	.....	17

19. Giving reasons, state whether the following statement is true or false: (*AI 2013*)
With increase in level of output, average fixed cost goes on falling till it reaches zero.

20. Explain the relationship between marginal cost and average variable cost. (*Foreign 2013*)

21. Explain the relationship between marginal cost and average cost. (*Foreign 2013*)

22. State the relation between total cost and marginal cost. (*Delhi 2014*)

23. What is the behaviour of average fixed cost as output is increased? Why is it so? (*Delhi 2014*)

24. Define cost. State the relation between marginal cost and average variable cost. (*Delhi 2015*)

25. Define cost. Distinguish between fixed and variable costs. Give one example of each. (*Delhi 2016*)

26. Define fixed cost. Give an example. Explain with reason the behaviour of Average Fixed Cost as output is increased. (*AI 2016*)

27. Define cost. State the behaviour of (*i*) Total Fixed Cost and (*ii*) Total Variable Cost as output is increased. (*Foreign 2016*)

Long Answer Type Questions *(6 Marks)*

1. Distinguish between fixed costs and variable costs. Explain the relationship between marginal cost and average cost.

2. Calculate 'total variable cost' and 'total cost' from the following cost schedule of a firm whose fixed costs are ₹ 10.

Output (Units)	1	2	3	4
MC (₹)	6	5	4	6

3. Complete the following table: (*Delhi 2017*)

Output (Units)	Total Cost (₹)	Average variable Cost (₹)	Marginal Cost (₹)	Average fixed Cost (₹)
0	30			
1	—	—	20	—
2	68	—	—	—
3	84	18	—	—
4	—	—	18	—
5	125	19	—	6

4. Complete the following table: (*AI 2017*)

Output (Units)	Average Fixed Cost (₹)	Marginal Cost (₹)	Average Variable Cost (₹)	Average Cost (₹)
1	60	20	—	—
2	—	—	19	—
3	20	—	18	—
4	—	18	—	—
5	12	—	—	31

5. Complete the following table: (*Foreign 2017*)

Output (Units)	Marginal Cost (₹)	Average Variable Cost (₹)	Total Cost (₹)	Average Fixed Fixed Cost (₹)
1	60	—	120	—
2	—	—	174	—
3	—	54	—	—
4	54	—	—	15
5	—	57	345	—

Answers

Multiple Choice Questions

1. (*b*) **2.** (*a*) **3.** (*a*) **4.** (*a*) **5.** (*c*) **6.** (*a*) **7.** (*a*) **8.** (*a*)
9. (*b*) **10.** (*b*)

❑❑

Revenue

7

Chapter Scheme

7.1 Meaning of Revenue
7.2 Types of Revenue
7.2.1 Total Revenue (*TR*)
7.2.2 Average Revenue (*AR*)
7.2.3 Marginal Revenue (*MR*)
7.3 Relationship between TR, AR and MR
7.3.1 Under Perfect Competition
7.3.2 Under Monopoly or Monopolistic Competition
7.4 Relationship between TR and MR
7.5 Relationship between AR and MR
7.6 Relationship between TR, AR and MR Curves Under Both Perfect and Monopolistic Competitions
7.7 Relationship between Revenue and Elasticity of Demand
- Solved Numerical Problems
- Points to Remember
- Test Your Knowledge
- Answers to MCQs

7.1 MEANING OF REVENUE

Revenue is the money payment received from the sale of a commodity. The terms mostly used with revenue are: Total Revenue, Average Revenue and Marginal Revenue.

7.2 TYPES OF REVENUE

7.2.1 Total Revenue (*TR*)

***TR* is defined as the total or aggregate of proceeds to the firm from the sale of a commodity.** It is calculated by multiplying price (*P*) by the quantity sold (*Q*). *For example*, if a firm sells 5 chairs at the price of ₹ 100 per chair, the total revenue will be equal to 5 × 100 = ₹ 500

Symbolically,

$$TR = P.Q$$

where

P = Price
Q = Quantity sold

7.2.2 Average Revenue (*AR*)

***AR* is revenue per unit of output sold.** It is obtained by dividing total revenue by the number of units sold. *For example,* if the *TR* of a firm from sale of 5 chairs is ₹ 500, then *AR* will be equal to $\frac{500}{5}$ = ₹ 100.

Symbolically,

$$AR = \frac{\text{Total Revenue}}{\text{Number of units sold}}$$

$$AR = \frac{TR}{Q}$$

or $$AR = \frac{P.Q}{Q}$$

or $$AR = P$$

Thus, *AR* is always identical with the price.

7.2.3 Marginal Revenue (*MR*)

***MR* is addition made to total revenue when one more unit of output is sold.** *For example,* if a firm earns a total revenue of ₹ 500 by selling 5 chairs and ₹ 520 by selling 6 chairs then the marginal revenue is ₹ 520 – ₹ 500 = ₹ 20, which is addition to the *TR* (₹ 500) by selling an additional unit (6th chair) of output.

Symbolically,

$$MR = \frac{\text{Change in Total Revenue}}{\text{Change in Quantity Sold}}$$

$$MR = \frac{\Delta TR}{\Delta Q}$$

where ΔTR = Change in *TR*

ΔQ = Change in quantity sold

Also, $MR_n = TR_n - TR_{n-1}$

That is, *MR* is the addition to *TR* of the firm when it sells nth unit of the product instead of $n - 1$ units.

7.3 RELATIONSHIP BETWEEN TR, AR AND MR

7.3.1 Under Perfect Competition

There is a close relationship among the three concepts of revenue: *TR*, *AR* and *MR*. *AR* and *MR* values are calculated from the *TR* values.

In perfect competition, **firm is a 'price-taker'.** There are so many buyers and sellers that no individual buyer or seller can influence the price of the commodity. Any variation in the output supplied by a single firm will not affect the total output of the industry. That is, to an individual producer the price of the commodity is given. He can sell whatever output he produces at the given price. In other words, an individual seller is a *price taker.* Similarly, no individual buyer can influence the price of the commodity by his decision to vary the amount that he would like to buy, *i.e.,* price of the commodity is given to the buyer. He is a *price-taker* having no bargaining power in the market. The price is determined by industry at the point of intersection of market demand and supply curves. From price and quantity values, *TR*, *AR* and *MR* values can be calculated by using formula as given below. They are numerically derived in Table 7.1.

Table 7.1 ***TR, AR, MR* schedules under Perfect Competition (in ₹)**

No. of Units Sold (Q)	Price (P) (₹)	$TR = P \times Q$ (₹)	$AR = P$ (₹)	$MR = \frac{\Delta TR}{\Delta Q}$ (₹)
1	10	10	10	10
2	10	20	10	10
3	10	30	10	10
4	10	40	10	10
5	10	50	10	10

The table shows that the values of *TR* are increasing at the same rate because every additional unit of the commodity is sold at the same price of ₹ 10. *AR* values are constant at ₹ 10 at all levels of output. The *AR* values coincide with the price values, *i.e.*, $AR = P$. The price value gives the demand curve (d) facing a firm. Thus, $AR = P = d$. *MR* values also remain the same at ₹ 10 because *TR* increases at the same rate. Thus, *MR* values coincide with the *AR* values such that $P = d = AR = MR$.

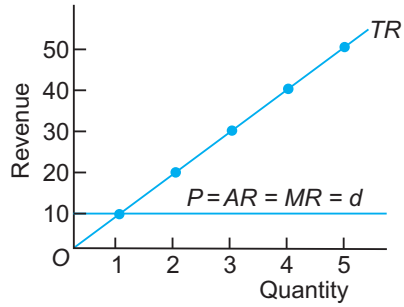

Fig. 7.1 The Demand, *TR*, *AR* and *MR* Curves under Perfect Competition

Graphical representation of *TR*, *AR* and *MR* curves under perfect competition is shown in Fig. 7.1.

In the figure, output is measured on the x-axis and revenue on the y-axis.

The relationship observed among TR, AR and MR curves is as follows:

1. *TR* curve is a straight positively sloping line from the origin.
2. *TR* increases in the same proportion as increase in output sold.
3. *AR* curve is a horizontal line parallel to the x-axis. It starts from a fixed intercept on the y-axis which is equal to price value (₹ 10). It coincides with the price line or the demand curve, *i.e.*, $AR = P = d$.

4. *MR* curve is also a horizontal line parallel to the x-axis because *AR* is constant. *MR* curve coincides with the *AR* curve such that $P = d = AR = MR$.

Note. Price Line and Total Revenue

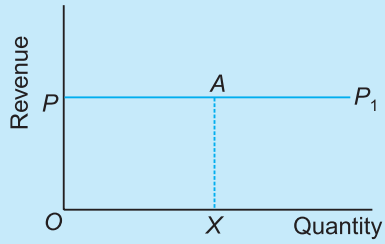

There is a relationship between price line and the total revenue. *Total revenue is equal to the area* under the price line. It is shown in the Fig.

In the figure, at price *OP*, the price line is a horizontal line given by PP_1. If the producer produces output *OX*. Then:

Price Line and Total Revenue

Total Revenue = price × quantity
= $(OP) . (OX) = OPAX$
= It is area under the price line.

7.3.2 Under Monopoly or Monopolistic Competition

Table 7.2 gives revenue schedules under monopoly or monopolistic competition.

Table 7.2 **Revenue schedules under Monopoly and Monopolistic Competition**

Output (units)	*P* = *AR* (₹)	*TR* (₹)	*MR* (₹)
1	10	10	10
2	9	18	8
3	8	24	6
4	7	28	4

Under imperfect competition (monopoly or monopolistic competition), a firm is able to sell more only by reducing the price of the product.

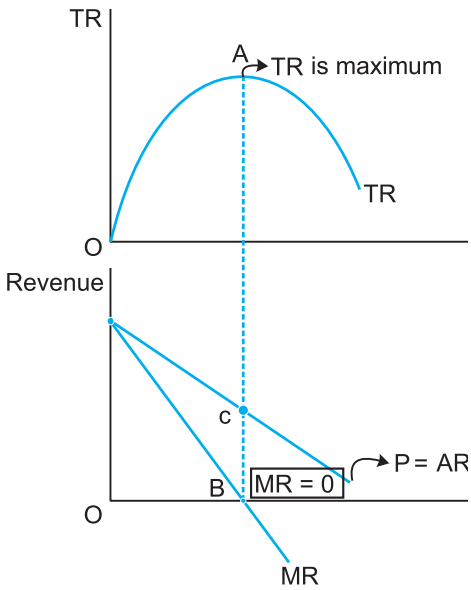

Fig. 7.2 Revenue Curves under Monopoly and Monopolistic Competition

The *TR*, *AR* and *MR* curves under imperfect competition are shown in Fig. 7.2.

The relationship between TR, AR and MR curve is as follows:

1. *TR* initially increases, reaches a maximum and then it falls. *TR* curve is inverse *U*-shaped.

2. Both *AR* and *MR* curves are downward sloping. *MR* curve lies below *AR* curve.

3. *MR* curve starts from the same point as the *AR* curve but **falls at twice the rate**.

4. When *TR* is maximum, firm is at mid point on *AR* curve and *MR* is zero.

5. When *TR* is falling, *AR* is falling and *MR* is negative.

7.4 RELATIONSHIP BETWEEN TR AND MR

Relationship between *TR* and *MR* curves **under both perfect competition and monopoly** (or monopolistic) competition is clear from the following:

(*a*) *MR* is an addition to *TR* when one more unit of output is sold.

(*b*) When *MR* is positive, *TR* rises.

(*c*) When *MR* is zero, *TR* is maximum.

(*d*) When *MR* is negative, *TR* falls.

(*e*) When *MR* is constant, *TR* will increase at a constant rate.

7.5 RELATIONSHIP BETWEEN AR AND MR

Relationship between *AR* and *MR* curves under perfect competition and monopoly (or monopolistic) competition is clear from the following:

(*a*) When *AR* is constant, *AR* = *MR*

(*b*) When *AR* falls, *MR* also falls but *MR* falls at **twice** the rate at which *AR* falls

7.6 RELATIONSHIP BETWEEN TR, AR AND MR CURVES UNDER BOTH PERFECT AND MONOPOLISTIC COMPETITIONS

The relationship is as follows:

1. $TR = AR \times Q$. Also, $TR = \Sigma MR$
2. $AR = \dfrac{TR}{Q}$
3. $MR = TR_n - TR_{n-1}$
4. When *TR* is increasing at constant rate, then both *AR* and *MR* are constant and equal to each other. They are shown by a horizontal line. It happens in perfect competition.
5. When *TR* is increasing at diminishing rate, both *AR* and *MR* are declining but have positive value. In other words when *AR* and *MR* are positive and declining, then *TR* rises at a diminishing rate.
6. When *TR* is maximum, firm is at mid point on *AR* curve and *MR* is zero.
7. When *TR* is declining, *AR* is falling and *MR* is negative.
8. When *AR* curve is sloping downward, *MR* curve should be below the *AR* curve (as in monopoly or monopolistic competition). *MR* must fall at twice the rate of fall of *AR* curve.
9. When *AR* is rising, *MR* is above *AR*. It means as price rises, producer sells more. This situation does not exist in the real world.

7.7 RELATIONSHIP BETWEEN REVENUE AND ELASTICITY OF DEMAND

The relationship between *MR*, *AR* and e_D is given by the formula:

$$MR = AR\left(1 - \frac{1}{e_D}\right)$$

(*i*) When $e_D = 1$, *MR* = zero

(*ii*) When $e_D > 1$, *MR* is positive

(*iii*) When $e_D < 1$, *MR* is negative

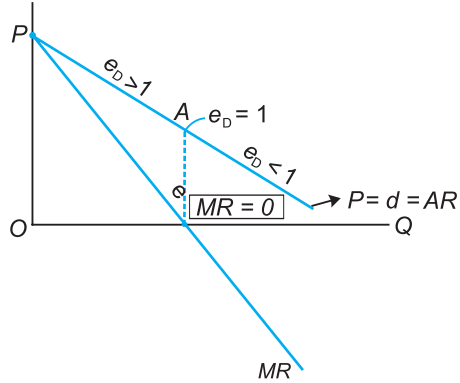

Fig. 7.3 Relationship Between Revenue and e_D

It is graphically shown in Fig. 7.3. A rational producer will always operate where $e_D > 1$.

SOLVED NUMERICAL PROBLEMS

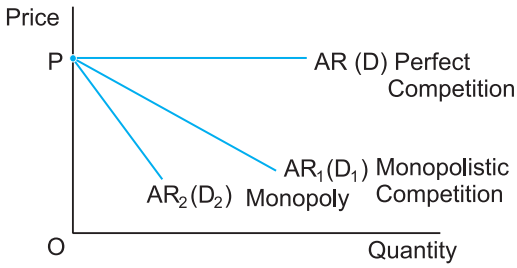

Fig. Demand Curves in Different Markets

Illustration 1. Draw demand or AR curve under perfect competition, monopoly and monopolistic competition in one diagram.

Solution. (*i*) Demand curve or *AR* curve under perfect competition is perfectly elastic ($e_D = \infty$).

(*ii*) Demand curve or *AR* curve under monopolistic competition is elastic ($e_D > 1$).

(*iii*) Demand curve or *AR* curve under monopoly is inelastic ($0 < e_D < 1$).

Illustration 2. Complete the following table:

Units of output	Total Revenue (₹)	Average Revenue (₹)	Marginal Revenue (₹)
1	—	10	—
2	—	8	—
3	—	6	—

Solution.

$$TR = AR \times \text{Output}$$

$$MR = \frac{\Delta TR}{\Delta X}$$

Units of output	Total Revenue (₹)	Average Revenue (₹)	Marginal Revenue (₹)
1	10	10	10
2	16	8	6
3	18	6	2

Illustration 3. Complete the following table:

Units of output	Total Revenue (₹)	Average Revenue (₹)	Marginal Revenue (₹)
1	10	—	—
2	18	—	—
3	27	—	—

Solution.

Units of output	Price (₹)	Total Revenue (₹)	Average Revenue =*P* (₹)	Marginal Revenue (₹)
1	10	10	10	10
2	9	18	9	8
3	9	27	9	9

Illustration 4. From the table given below, calculate total revenue, average revenue and marginal revenue:

Units sold	1	2	3
Price (₹)	10	9	8

Solution.

$TR = Q \times P$ (₹)	10	18	24
$AR = TR/Q = P$ (₹)	10	9	8
$MR = \Delta TR/\Delta Q$ (₹)	10	8	6

Illustration 5. From the table given below, calculate total revenue, average revenue and marginal revenue:

Price (₹)	4	5	6
Units sold	3	2	1

Solution.

Price (₹)	6	5	4
Units sold	1	2	3
TR (₹)	6	10	12
AR (₹)	6	5	4
MR (₹)	6	4	2

Illustration 6. Complete the following table:

Output (Units)	Price (₹)	*TR* (₹)	*AR* (₹)	*MR* (₹)
5	6	—	—	—
4	7	—	—	—
3	8	—	—	—

Solution.

Output (Units)	Price (₹)	*TR* (₹)	*AR* (₹)	*MR* (₹)
0	–	0	–	–
3	8	24	8	–
4	7	28	7	4
5	6	30	6	2

Illustration 7. A perfectly competitive firm faces market price equal to ₹ 15.

(*a*) Derive its total revenue schedule for the range of output from 0 to 10 units.

(*b*) Suppose the market price increases to ₹ 17. Will the new *TR* curve be flatter or steeper?

Solution.

(*a*)

Output (Q)	Price (₹)	$TR = P \times Q$
0	15	0
1	15	15
2	15	30
3	15	45
4	15	60
5	15	75
6	15	90
7	15	105
8	15	120
9	15	135
10	15	150

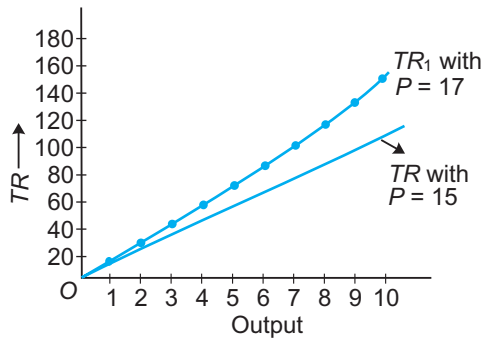

(*b*) When price rises to ₹ 17, the new *TR* values will be:

Output (Q_1)	Price (P_1)	$TR_1 = P_1 \times Q_1$
0	17	0
1	17	17
2	17	34
3	17	51
4	17	68
5	17	85
6	17	102
7	17	119
8	17	136
9	17	153
10	17	170

The new *TR* curve (TR_1) will be steeper.

Illustration 8. Complete the following table when each unit of a commodity can be sold at ₹ 5.

Quantity Sold (units)	*TR* (₹)	*MR* (₹)	*AR* (₹)
1	—	—	—
2	—	—	—
3	—	—	—
4	—	—	—
5	—	—	—
6	—	—	—
7	—	—	—

Solution. It is a case of Perfect Competition since price of commodity is given at ₹ 5.

Quantity Sold (Q) (units)	AR (P) (₹)	TR ($P \times Q$) (₹)	MR $\left(\frac{\Delta TR}{\Delta Q}\right)$ (₹)
1	5	5	5
2	5	10	5
3	5	15	5
4	5	20	5
5	5	25	5
6	5	30	5
7	5	35	5

Illustration 9. A firm's *TR* schedule is given in the following table. What is the product price facing the firm?

Output (units)	TR (₹)
1	7
2	14
3	21
4	28
5	35

Solution. Price = $\frac{TR}{\text{Output}}$ = ₹ 7. It is shown below:

Output (units)	TR (₹)	Price (₹)
1	7	7
2	14	7
3	21	7
4	28	7
5	35	7

Illustration 10. Calculate *TR*, *AR* and *MR*

Output (units)	Price (₹)
50	1
40	2
30	3
20	4
10	5

Solution.

Output (units)	Price (₹)	$TR = P \times Q$ (₹)	$AR = \frac{TR}{Q}$ (₹)	$MR = \frac{\Delta TR}{\Delta Q}$ (₹)
10	5	50	5	–
20	4	80	4	3
30	3	90	3	1
40	2	80	2	– 1
50	1	50	1	– 3

Illustration 11. Complete the following table:

Output (units)	Price (₹)	Total Revenue (₹)	Marginal Revenue (₹)
1	—	—	12
2	10	—	—
3	—	24	—
4	—	—	0

Solution.

Output (units)	Price (₹)	*TR* (₹)	*MR*
1	12	12	12
2	10	20	8
3	8	24	4
4	6	24	0

Points to Remember

Meaning of Revenue

Revenue is the money payment received by a firm from the sale of a commodity.

Types of Revenue

1. *TR*—It is total or aggregate of proceeds to the firm from the sale of the commodity. It is given as: $TR = P \times Q$
2. *AR*—It is revenue per unit of output sold and is always equal to price, *i.e.*, $AR = P$
3. *MR*—It is addition made to *TR* when one more unit of output is sold. It is given as $MR = \frac{\Delta TR}{\Delta Q}$ or $MR_n = TR_n - TR_{n-1}$.

Relationship between *TR*, *AR* and *MR* under Perfect Competition

When there is perfect competition, firm is a price taker. It takes the price as given—the price is given by the point where market demand and supply curves intersect each other.

1. *TR* curve is a straight positively sloping line from the origin showing that *TR* will increase in the same proportion as sales.
2. *AR* and *MR* curves are horizontal lines parallel to x-axis and coincide with each other such that $P = d = AR = MR$.

Relationship between *TR*, *AR* and *MR* under Monopoly and Monopolistic Competition

Under imperfect competition (monopoly or monopolistic competiton), a firm is able to sell more only by reducing the price of the product. As a result, *TR* initially increases, then it reaches its maximum and finally it falls with increase in output. *TR* curve facing a monopoly firm is inverse *U*-shaped. For a monopoly firm, both *AR* and *MR* curves decrease with increase in output and $MR < AR$. *AR* and *MR* curves both are downward sloping and *MR* curve lies below *AR* curve.

Relationship between *TR* and *MR*

There is a relationship between *TR* and *MR*

(*i*) when *MR* is positive, *TR* rises,

(*ii*) when *MR* is zero, *TR* is maximum

(*iii*) when *MR* is negative, *TR* falls.

Relationship between *AR* and *MR*

There is a relationship between *AR* and *MR*

(*i*) when *AR* is constant, $AR = MR$.

(*ii*) when *AR* falls, *MR* also falls but the rate of falling in *MR* is twice as that of *AR*.

Relationship between Revenue and Elasticity of Demand

MR has unique relationship with price elasticity of demand. Price elasticity of demand is more than one when *MR* has a positive value and becomes less than unity when *MR* has a negative value. Price elasticity of demand is unity when *MR* is zero.

Test Your Knowledge

Very Short Answer Type Questions *(1 Mark)*

1. Define revenue. (*Delhi 2014*)

2. Define total revenue. (*Foreign 2013*)

3. Define marginal revenue. (*Foreign 2013,14, Delhi 2014*)

4. What is the other name of *AR*?

5. What is the relation between *AR* and *MR* in perfect competition?

6. What is the relation between market price and the marginal revenue for a price taking firm?

7. What is the relationship between the average revenue curve and the demand curve under perfect competition.

8. Draw *AR* and *MR* curves of a firm under monopoly.

9. What is the behaviour of average revenue in a market in which a firm can sell more only by lowering the price? (*Delhi 2012*)

10. What is the behaviour of marginal revenue in a market in which a firm can sell any quantity of the output it produces at a given price? (*AI 2012*)

11. What is the behaviour of average revenue in a market in which a firm can sell any quantity of a good at a given price? (*Foreign 2012*)

12. When will marginal revenue be negative? (*Foreign 2013*)

13. Give the meaning of total revenue. (*Foreign 2013*)

Multiple Choice Questions

1. *AR* is always equal to _____?
(*a*) Revenue (*b*) Price (*c*) Cost (*d*) Profit

2. When *AR* is constant *AR* is equal to _____ :
(*a*) *MR* (*b*) *TR* (*c*) *AC* (*d*) *MC*

3. When *MR* is positive, *TR* _____.
(*a*) Rises (*b*) Falls (*c*) Remains constant (*d*) None of the above

4. When *MR* is zero, *TR* is _____:
(*a*) Maximum (*b*) Minimum (*c*) Zero (*d*) Rising

5. When *AR* falls, *MR* _____:
(*a*) Falls at faster rate (*b*) Rises at constant rate
(*c*) Is falling at the same rate as AR curve (*d*) Is constant

6. Total revenue is defined as:
(*a*) Revenue per unit of commodity
(*b*) Addition to revenue when one more unit of the commodity is sold
(*c*) Proceeds from the sale of the commodity
(*d*) All of the above

7. Average revenue is defined as:
(*a*) Revenue per unit of commodity
(*b*) Addition to revenue when one more unit of the commodity is sold
(*c*) Proceeds from the sale of the commodity
(*d*) All of the above

8. Marginal revenue is defined as:
(*a*) Revenue per unit of commodity
(*b*) Addition to revenue when one more unit of the commodity is sold
(*c*) Proceeds from the sale of the commodity
(*d*) All of the above

9. A firm is able to sell more quantity of a good only by lowering the price. The firm's marginal revenue, as he goes on selling, would be: (*Foreign 2016*)

(*a*) Greater than average revenue (*b*) Less than average revenue

(*c*) Equal to average revenue (*d*) Zero

10. Average revenue and price are always equal under: (*Delhi 2017*)

(*a*) Perfect Competition only

(*b*) Monopolistic Competition only

(*c*) Monopoly only

(*d*) All market forms

Short Answer Type Questions (*3/4 Marks*)

1. What would be the shape of the demand curve (or *AR* curve) so that total revenue curve is

(*a*) positively sloped straight line passing through the origin,

(*b*) a horizontal line?

2. Draw average revenue and marginal revenue curves in a single diagram of a firm which can sell more units of a good only by lowering the price of that good. Explain. (*Delhi 2011*)

3. Draw in a single diagram the average revenue and marginal revenue curves of a firm which can sell any quantity of the good at a given price. Explain. (*AI 2011*)

4. Draw Total Revenue Curve and Marginal Revenue Curve of a firm which is free to sell any quantity of the good at a given price. Explain. (*Foreign 2011*)

5. What is revenue? Explain the relation between marginal revenue and average revenue. (*Foreign 2012*)

6. Distinguish between behaviour of average revenue of a firm under monopolistic competition and perfect competition. Use diagram. (*AI 2012*)

7. Complete the following table: (*AI 2012*)

Output (units)	Total Cost (₹)	Price (₹)	Marginal Revenue (₹)
1	6	—	—
2	—	5	—
3	—	—	2
4	12	—	—

8. State the relation between marginal revenue and average revenue. (*Delhi 2014*)

9. Why is Average Revenue always equal to price? (*AI 2014*)

10. Under what market condition does Average Revenue always equal Marginal Revenue? Explain. (*Foreign 2014*)

11. Define revenue. State the relation between marginal revenue and average revenue. (*Delhi 2015*)

Long Answer Type Questions (*6 Marks*)

1. Prepare a schedule based on imaginary data about *TR*, *AR* and *MR* assuming that the price is same at all levels of output.
2. Prepare an imaginary *TR*, *AR* and *MR* schedule in a market situation in which the firm is able to sell more only by reducing the price of the product.
3. Explain the relationship between: (*Foreign 2010*)
   (*i*) Marginal revenue and Total revenue
   (*ii*) Marginal revenue and Average revenue

Answers

Multiple Choice Questions

1. (*b*) **2.** (*a*) **3.** (*a*) **4.** (*a*) **5.** (*a*) **6.** (*c*) **7.** (*a*) **8.** (*b*)
9. (*b*) **10.** (*a*)

❑❑

Producer's Equilibrium

8

Chapter Scheme

8.1 Meaning of Producer's Equilibrium
8.2 Producer's Equilibrium (i.e. Profit Maximisation Conditions of the Producer) Through MR and MC Approach
8.3 Perfect Competition
8.4 Monopoly or Monopolistic Competition
- Solved Numerical Problems
- Points to Remember
- Test Your Knowledge
- Answers to MCQs

8.1 MEANING OF PRODUCER'S EQUILIBRIUM

A producer is said to be in equilibrium when he produces that level of output at which his profits are maximum. Profit equals total revenue minus total cost. Producer's equilibrium is also known as profit maximisation situation.

8.2 PRODUCER'S EQUILIBRIUM (i.e. PROFIT MAXIMISATION CONDITIONS OF THE PRODUCER) THROUGH MR AND MC APPROACH

According to *MR* and *MC* approach, a producer or a firm is said to be in equilibrium when it satisfies the following two conditions of equilibrium.
The equilibrium conditions are:

$$MR = MC \qquad \ldots(1)$$

$$\text{Slope of } MR < \text{Slope of } MC \qquad \ldots(2)$$

The second condition means that *MC* is greater than *MR* after the output level where *MR* = *MC*. In other words, MC curve must be rising at the point of equilibrium or *MC* curve must cut *MR* curve from below.

Explanation of Equilibrium Conditions

First condition: *MC* = *MR*

MR is the additional revenue from selling one more unit of output of a good and *MC* is the additional cost of producing one more unit of output of the good. In other words, if the gain (*i.e.*, *MR*) is greater than the cost (*i.e.*, *MC*) then it is profitable to produce more units of that good.

Now suppose a producer or a firm starts production when it finds that *MR* > *MC*. It will continue to produce as long as *MR* becomes equal to *MC*. At that level of output of the good 1st condition *i.e.*, *MC* = *MR* is satisfied.

Second condition: *MC* > *MR* after the *MC* = *MR* level of output

Whether a producer is in equilibrium or not, it will depend upon the condition that—beyond that level of output, *MC* must be more than *MR* and before that level of output, *MC* must be less than *MR*.

If beyond that level of output, a producer found that *MC* < *MR* by producing any more unit of output, it means that it is profitable to produce an extra unit. When *MC* > *MR* beyond *MC* = *MR* level of output, it means that it is unprofitable to produce an extra unit. It starts reducing the level of output till *MR* = *MC*.

Table 8.1 **Tabular Presentation of Producer's Equilibrium**

Units of Output Produced and Sold	Price (₹)	*TR* (₹)	*TC* (₹)	*MC* (₹)	*MR* (₹)	Equilibrium Condition
1	20	20	20	20	20	*MC* = *MR*
2	20	40	36	16	20	
3	20	60	48	12	20	
4	20	80	56	18	20	*MC* < *MR*
5	20	100	68	12	20	
6	20	120	84	16	20	
7	20	140	104	20	20	Equilibrium
8	20	160	128	24	20	*MC* > *MR*

At 7 units of output the producer is in equilibrium because it satisfies both *MR* and *MC* conditions. That is, at 7 units of output (*i*) *MR* = *MC* = ₹ 20, and (*ii*) after this level of output, *MC* (₹ 24) becomes greater than *MR* (₹ 20).

8.3 PERFECT COMPETITION

Graphical presentation of profit maximization conditions under perfect competition.

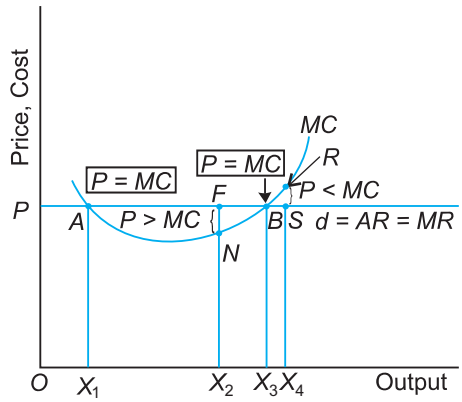

Fig. 8.1 Two Conditions of Profit Maximisation under Perfect Competition

Consider Fig. 8.1.

1. ***P* > *MC*.** At output X_2, price is FX_2 and *MC* is NX_2. So, *P* > *MC*. X_2 is not the profit maximising level of output because firm's profit is higher when firm expands its output level to OX_3 level.

2. ***P* < *MC*.** At output X_4, price is SX_4, *MC* is RX_4. Thus, $P < MC$. X_4 is not the profit maximising level of output because firm's profit is higher when firm reduces its output level from X_3.

Now, $P = MC$ at two points *A* and *B*. Point *A* is ruled out since *MC* curve is falling at point A.

The economic justification for choosing point *B* is that point *B* is a profit maximising point if, for output less than OX_3, *MR* exceeds *MC* and for output more than OX_3, *MC* exceeds *MR*. This condition holds only at point *B*. Thus, point *B* is the point of profit maximisation.

8.4 MONOPOLY OR MONOPOLISTIC COMPETITION

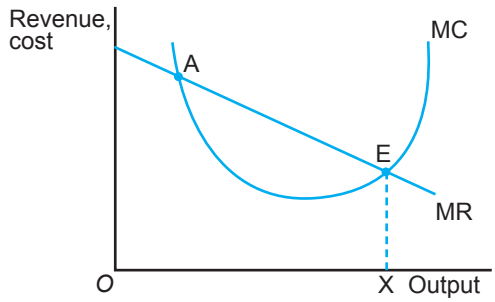

Fig. 8.2 Producer's Equilibrium with *MR-MC* Approach Under Monopoly or Monopolistic Competition

Under imperfect market situation, ***AR* curve or demand curve is downward sloping. *MR* curve is also downward sloping starting from the same point as the demand curve but falling at twice the rate.** The producer's equilibrium conditions are same as before. That is:

$$MR = MC \quad ...(1)$$

$$\text{Slope of } MC > \text{Slope of } MR \quad ...(2)$$

Three situations can occur (Fig. 8.2):

1. When $MC > MR$, firm will find it profitable to cut down the production level. It occurs **after** OX level of output.
2. When $MC < MR$, firm will find it profitable to raise the output level. It occurs **before** OX level of output.
3. When $MC = MR$, firm will maximise profit. But firm must make sure that slope of *MC* is more than slope of *MR* at equilibrium. It occurs **at** point E. Point A is not an equilibrium point as second condition of equilibrium is not satisfied.

SOLVED NUMERICAL PROBLEMS

Illustration 1. The following table shows the total revenue and total cost schedules of a competitive firm. Find the profit maximising level of output.

Output (in Units)	Total Revenue (₹)	Total Cost (₹)
1	10	10
2	20	17
3	30	27
4	40	39
5	50	54

Solution.

Output (units)	*TR* (₹)	*MR* (₹)	*TC* (₹)	*MC* (₹)
1	10	10	10	10
2	20	10	17	7
3	30	**10**	27	**10**
4	40	10	39	12
5	50	10	54	15

Producer is in equilibrium where MR = MC. It occurs at 3 units of output.

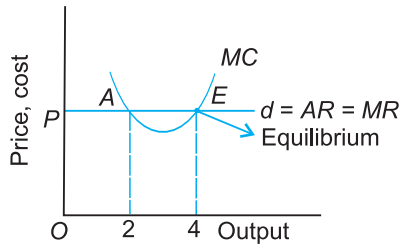

Illustration 2. Find out the equilibrium output level from the following data. Show the result graphically.

Price (₹ per unit)	Output (units)	*TR* (₹)	*TC* (₹)	*MR* (₹)	*MC* (₹)
8	1	8	6	8	6
8	2	16	14	8	8
8	3	24	20	8	6
8	4	32	28	8	8
8	5	40	38	8	10

Solution. Note that in the above illustration *MC* = *MR* condition is satisfied both at output level 2 units and the output level 4 units. But the second condition — *MC* becomes greater than *MR* after equilibrium output is satisfied only at 4 units of output. Therefore, equilibrium output level is 4 units.

When a producer is free to sell any quantity at a given price, the *MR* curve curve is perfectly elastic and is parallel to the *x*-axis. A typical *MC* curve is a *U*-shape curve.

Illustration 3. Find out the maximum profit position of producer by calculating *MC* and *MR* on the basis of the following data:

Output (in Units)	*AR* (₹)	*AC* (₹)
1	9	3
2	9	4
3	9	5
4	9	6
5	9	7

Solution.

Output (in Units)	*AR* (₹)	*AC* (₹)	*TC* (*AC* × *Q*) (₹)	*MR* (₹)	*MC* (₹)
1	9	3	3	9	3
2	9	6	12	9	9
3	9	6	18	9	6
4	9	6	27	9	9
5	9	7	35	9	11

Thus, producer will maximise profit when he produces 4 units of output because at that level of output MR = MC.

Illustration 4. The following table shows the total cost schedule of a competitive firm. It is given that the price of the good is ₹ 10. Find the profit maximising level of output.

Output (Units)	*TC* (₹)
0	5
1	15
2	22
3	27
4	31
5	41
6	53
7	67
8	82
9	102
10	127

Solution.

Price (₹)	Output (Units)	*TC* (₹)	*MR* (₹)	*MC*
10	0	5	–	–
10	1	15	10	10
10	2	22	10	7
10	3	27	10	5
10	4	31	10	4
10	5	41	10	10
10	6	53	10	13
10	7	67	10	14
10	8	82	10	15
10	9	102	10	20
10	10	127	10	25

MR = *MC* occurs at 1 unit and 5 units of output. Applying the second condition of producer's equilibrium, the profit maximising level of output is 5 units because beyond this output level, MC is rising.

Illustration 5. The following table shows the total revenue and total cost schedules of a competitive firm. Calculate profit maximising level of output.

Quantity sold (units)	*TR* (₹)	*TC* (₹)
0	0	5
1	5	7
2	10	12
3	15	14
4	20	17
5	25	22
6	30	29
7	35	42

Solution.

Quantity sold (units)	*TR* (₹)	*TC* (₹)	*MR* (₹)	*MC* (₹)
0	0	5	—	—
1	5	7	5	2
2	10	12	5	5
3	15	14	5	2
4	20	17	5	3

5	25	22	5	5
6	30	29	5	7
7	35	42	5	13

Producer is in equilibrium at 2 and 5 units of output where MR = MC. But the second conditions is getting satisfied at 5 units of output. So, it is the profit maximising level of output.

Illustration 6. Find out the maximum profit position of a producer by *MR* – *MC* approach on the basis of the following data:

Output (Units)	***TR* (₹)**	***TC* (₹)**
1	10	4
2	19	13
3	27	19
4	34	26
5	40	34

Solution.

Output (Units)	***TR* (₹)**	***TC* (₹)**	***MR* (₹)**	***MC* (₹)**
1	10	4	10	4
2	19	13	9	9
3	27	19	8	6
4	34	26	7	7
5	40	34	6	8

Thus, according to the *MR* – *MC* approach, a producer is in equilibrium at 2 and 4 units of output where *MR* = *MC*. But the second condition of producer's equilibrium is satisfied when he produces 4 units of output.

Illustration 7. The following table shows the *TR* and *TC* schedules of a competitive firm. Calculate profit maximising level of output.

Output (Units)	***TR* (₹)**	***TC* (₹)**
0	0	5
1	10	12
2	20	22
3	30	24

4	40	27
5	50	35
6	60	45
7	70	57

Solution.

Output (Units)	*TR* (₹)	*TC* (₹)	*MR* (₹)	*MC* (₹)
0	0	5	—	—
1	10	12	10	10
2	20	22	10	5
3	30	24	10	2
4	40	27	10	3
5	50	35	10	8
6	60	45	10	10
7	70	57	10	12

First condition of producers equilibrium is getting satisfied at 2 and 6 units of output but second condition is satisfied at 6 units of output. Thus, the producer will maximise profit when he produces 6 units of output.

Illustration 8. From the following information about a firm, find the firm's equilibrium output from marginal cost and marginal revenue. Give reasons. Also find profit at this output.

Output (Units)	*TR* (₹)	*TC* (₹)
1	7	8
2	14	15
3	21	21
4	28	28
5	35	36

Solution.

Output (Units)	*TR* (₹)	*TC* (₹)	*MR* (₹)	*MC* (₹)
1	7	8	7	8
2	14	15	7	7
3	21	21	7	6
4	28	28	7	7
5	35	36	7	8

Firms equilibrium output is 4 units where $MR = MC$ and for output more than 4 units MC is more than MR so, both condition of equilibrium are satisfied at 4 units.

Profit at 4 units = $TR - TC = 28 - 28$ = Zero

Points to Remember

Meaning of Producer's Equilibrium

1. A producer is an economic agent who produces goods and services for sale.
2. The objective of a producer is always to maximise his profits.
3. A producer is said to be in equilibrium when he produces the level of output at which his profits are maximum.

Conditions of Producer's Equilibrium

Under $MR - MC$ approach, a producer is in equilibrium, (*i.e.*, maximises profits) at that level of output where (*i*) $MR = MC$ and (*ii*) MC is rising.

Conditions of Producer's Equilibrium under Perfect Competition and Monopoly or Monopolistic Competition

1. In a perfectly competitive market, the marginal revenue and average revenue of a producer coincide and is equal to market price, *i.e.*, $AR = MR = P$. A competitive producer's equilibrium is established at that level of output where,

   (*i*) $P = MC$, (*ii*) MC is rising and (*iii*) $P \geq AVC$ in short-run and $P \geq AC$ in the long-run. In a situation of equilibrium, a producer may be earning maximum profit, break-even or shut-down.

   A competitive producer always choose that level of output which lies on the rising portion of the MC curve. He will never produce on the decreasing portion of the MC curve. MC curve gives the supply curve of the firm.

2. Under monopoly or monopolistic competition, conditions of producer's equilibrium are $MR = MC$ and slope of $MC >$ slope of MR.

Test Your Knowledge

Very Short Answer Type Questions (*1 Mark*)

3. What do you mean by profit maximisation of a producer?
4. What is meant by equilibrium output of a producer?
5. When does a producer earn maximum profit?
6. Is it enough to say that profit is maximised when $MC = MR$?
7. At a particular level of output, a producer finds that $MC < MR$. What will a producer do to maximise his profits?
8. At a particular level of output, a producer finds that $MC > MR$. What will a producer do to maximise his profit?
9. What is break-even point?

Multiple Choice Questions

1. Under perfect competition, MR curve is:
   (*a*) Horizontal (*b*) Vertical
   (*c*) Falling (*d*) Rising
2. When *AR* is above *AC*, firm earns:
   (*a*) Supernormal profit (*b*) Loss
   (*c*) Breakeven point (*d*) Minimise losses
3. When $AR = AC$, firm is at:
   (*a*) Supernormal profit point (*b*) Loss making point
   (*c*) Breakeven point (*d*) Minimise losses point
4. When *AC* is more than *AR*, what is the firm doing?
   (*a*) Making supernormal profit (*b*) Incurring loss
   (*c*) Having breakeven point (*d*) Minimising losses
5. When *AR* passes through some point between minimum *AVC* and *AC*, it is called:
   (*a*) Supernormal profit (*b*) Loss
   (*c*) Breakeven point (*d*) Minimising losses
6. When *AR* passes through minimum point of *AVC*, it is called:
   (*a*) Breakeven point (*b*) Shutdown point
   (*c*) Normal profit point (*d*) Supernormal profit point
7. Breakeven point means:
   (*a*) $AR = AC$ (*b*) $TR = TC$
   (*c*) No profit, no loss (*d*) All of the above

Short Answer Type Questions *(3/4 Marks)*

1. Explain the conditions of producer's equilibrium with the help of a numerical example. (*Delhi 2012, AI 2012*)
2. Explain the conditions of producer's equilibrium with the help of a numerical example. (*Delhi 2013*)
3. Give the meaning of producer's equilibrium. A producer produces that quantity of his product at which marginal cost and marginal revenue are equal. Is he earning maximum profits? Give reasons for your answer. (*Delhi 2013*)
4. From the following table, find out the level of output at which the producer will be in equilibrium. Give reasons for your answer. (*AI 2013*)

Output (Units)	Marginal Revenue (₹)	Marginal Cost (₹)
1	8	10
2	8	8
3	8	7
4	8	8
5	8	9

5. From the following table find out the level of output at which the producer is in equilibrium. Give reasons for your answer. (Use marginal cost-marginal revenue method) (*Foreign 2013*)

Output (Units)	Marginal Cost (₹)	Total Revenue (₹)
1	12	10
2	10	20
3	8	30
4	10	40
5	12	50

Long Answer Type Questions *(6 Marks)*

1. What is meant by producer's equilibrium? Explain the conditions of achieving it.
2. Explain producer's equilibrium with the help of a marginal cost and marginal revenue schedule. (*Delhi 2010*)
3. From the following schedule find out the level of output at which the producer is in equilibrium, using marginal cost and marginal revenue approach. Give reasons for your answer. (*AI 2010*)

Price per unit (₹)	Output (units)	Total Cost (₹)
8	1	6
7	2	11
6	3	15

5	4	18
4	5	23

4. From the following schedule find out the level of output at which the producer is in equilibrium. Give reasons for your answer. (*Foreign 2010*)

Output (units)	Marginal revenue (₹)	Total Cost (₹)
1	8	6
2	6	11
3	4	15
4	2	18
5	0	23

5. What is meant by producer's equilibrium? Explain the conditions of producer's equilibrium through the 'total revenue and total cost' approach. Use diagram. (*Delhi 2011*)

6. What is producer's equilibrium? Explain the conditions of producer's equilibrium through the 'marginal cost and marginal revenue' approach. Use diagram. (*AI 2011*)

or

Explain the conditions of a producer's equilibrium in terms of marginal cost and marginal revenue. Use diagram. (*Delhi 2012*)

7. From the following information about a firm, find the firm's equilibrium output in terms of marginal cost and marginal revenue. Give reasons. Also find profit at this output. (*Delhi 2014*)

Output (Units)	Total Revenue (₹)	Total Cost (₹)
1	7	8
2	14	15
3	21	21
4	28	28
5	35	36

8. From the following information about a firm, find the firm's equilibrium output in terms of marginal cost and marginal revenue. Give reasons. Also find profit at this output. (*AI 2014*)

Output (Units)	Total Revenue (₹)	Total Cost (₹)
1	6	7
2	12	13

3	18	17
4	24	23
5	30	31

9. From the following information about a firm, find the firm's equilibrium output in terms of marginal cost and marginal revenue. Give reasons. Also calculate profit at this output. (*Foreign 2014*)

Output (Units)	Total Revenue (₹)	Total Cost (₹)
1	8	10
2	16	18
3	24	23
4	32	31
5	40	41

10. Why is the equality between marginal cost and marginal revenue necessary for a firm to be in equilibrium? Is it sufficient to ensure equilibrium? Explain. (*Delhi 2015*)

11. Explain the conditions of producer's equilibrium with the help of a numerical example. Use marginal cost and marginal revenue approach. (*Foreign 2017*)

12. From the following total cost and total revenue schedule of a firm, find out the level of output, using marginal cost and marginal revenue approach, at which the firm would be in equilibrium. Give reasons for your answer. (*AI 2017*)

Output (Units)	Total Revenue (₹)	Total Cost (₹)
1	10	8
2	18	15
3	24	21
4	28	25
5	30	33

13. Given below is the cost schedule of a product produced by a firm. The market price per unit of the product at all levels of output is ₹ 12. Using marginal cost and marginal revenue approach, find out the level of equalibrium output. Give reasons for your answer: (*Delhi 2017*)

Output (Units)	1	2	3	4	5	6
Average Cost (₹)	12	11	10	10	10.4	11

Answers

Multiple Choice Questions

1. (*a*) **2.** (*a*) **3.** (*c*) **4.** (*b*) **5.** (*d*) **6.** (*b*) **7.** (*d*)

❑❑

Supply and Elasticity of Supply

9

Chapter Scheme

9.1 Concept of Supply
- 9.1.1 Meaning of Supply
- 9.1.2 Difference between Supply and Stock

9.2 Supply Function and its Slope

9.3 Factors Affecting Supply of a Commodity
- 9.3.1 Price of the Commodity
- 9.3.2 Price of Related Good (Z)
- 9.3.3 State of Technology
- 9.3.4 Prices of Inputs
- 9.3.5 Government Policy

9.4 The Law of Supply
- 9.4.1 Meaning and Assumptions of the Law of Supply
- 9.4.2 The Supply Schedule and the Supply Curve
- 9.4.3 Reasons Behind Upward Sloping Supply Curve

9.5 From Individual Supply to Market Supply
- 9.5.1 Construction of Individual and Market Supply Schedule
- 9.5.2 Construction of Individual and Market Supply Curve

9.6 Change in Quantity Supplied *vs.* Change in Supply
- 9.6.1 Change in Quantity Supplied (Movement)
- 9.6.2 Change in Supply (Shift)
- 9.6.3 Difference between Movement and Shift of the Supply Curve

9.7 Elasticity of Supply
- 9.7.1 Definition of Elasticity of Supply
- 9.7.2 Determinants of Elasticity of Supply

9.8 Different Types of Elasticity of Supply

9.9 Measurement of Elasticity of Supply
- Percentage Method

- **Solved Numerical Problems**
- **Points to Remember**
- **Test Your Knowledge**
- **Answers to MCQs**

9.1 CONCEPT OF SUPPLY

9.1.1 Meaning of Supply

Supply of a commodity means quantity of the commodity which a firm is willing to sell at a given price during a particular time. Like demand, supply definition is complete when it has the following elements:

(*i*) ***Quantity*** of a commodity that the producer is willing to offer for sale,

(*ii*) ***Price*** of the commodity, and

(*iii*) ***Time*** during which the quantity is offered for sale.

Example. Firm A supplies 50 kg of wheat at price of ₹ 10 per kg in a month is a statement of supply.

9.1.2 Difference between Supply and Stock

Stock of a commodity *is the total quantity that is available in a market at a certain time.*

Supply is that part of the stock which a seller is ready to sell at a certain price during a certain time. Thus, **supply is that part of stock which is actually brought into the market.** *For example,* a producer has produced 400 pencils. This is the stock of pencils with him. He may be willing to offer for sale 100 pencils at the rate of ₹ 10 per pencil, 120 pencils at ₹ 20 each; 150 pencils at ₹ 30 each and so on. In this case, stock is 400 pencils, but the supply of pencils is different at different prices.

9.2 SUPPLY FUNCTION AND ITS SLOPE

Supply function is a functional relationship between quantity supplied of a commodity and factors affecting it. The supply function can be written as:

$$S_X = f(P_X, P_Z, T, C, G_P)$$

where,

S_X = Supply of commodity X
f = function of
P_X = Price of commodity X
P_Z = Price of related good, Z
T = Technological changes
C = Cost of production or price of inputs
G_P = Government policy or excise tax rate.

Slope of supply function is given as $\frac{\Delta P}{\Delta Q}$. It measures the rate at which supply curve slopes upwards. In other words, it measures the rate at which supply changes with respect to its price.

9.3 FACTORS AFFECTING SUPPLY OF A COMMODITY

9.3.1 Price of the Commodity

At a higher price, producer offers more quantity of the commodity for sale and at a lower price, less quantity of the commodity is offered for sale. **There is a direct relationship between price and quantity supplied as shown by law of supply.**

9.3.2 Price of Related Good (*Z*)

Supply of a commodity depends upon the prices of its related goods, specially substitute goods. If the price of a commodity remains constant and the price of its substitute good Z increases, the producers would prefer to produce substitute good Z. As a result, the supply of commodity X will decrease and that of substitute good Z will increase. This will shift the supply curve of good X leftward. Thus, **an increase in the price of substitute good will lead to decrease in supply curve of the other good and vice-versa.**

9.3.3 State of Technology

If there is a change in the technique of production leading to a fall in the cost of production, supply of commodity will increase.

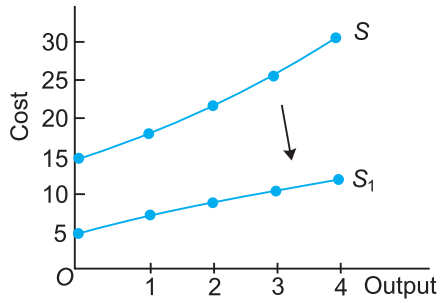

Fig. 9.1 Effect of Technological Progress on *MC*

Examples. New photostating technique, printing technique, computerised calculations, etc. Such advancement will lower the Marginal Cost (*MC*) at each level of output. It is shown in Fig. 9.1.

Thus, when *MC* values are plotted, the new *MC* curve lies below the old *MC* curve. **Rising portion of *MC* curve is the supply curve. Thus, with technological advancement supply curve shifts to the right** (that is, supply will increase).

9.3.4 Prices of Inputs

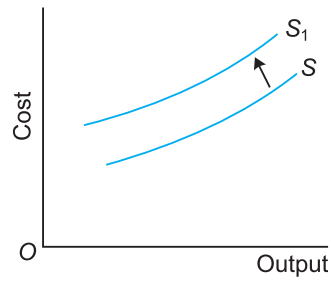

Fig. 9.2 Effect of Cost on *MC* Curve

A change in the cost of production, *i.e.*, prices of factors of production also affects the supply of a commodity. If wages of labour or price of raw materials increase, then *MC* of production will rise. As a result, supply of the good will fall because producers would prefer to produce some other commodities that can be produced at a lower cost. It is shown in Fig. 9.2.

The figure shows that increase in *MC* is shown by the new *MC* curve. Since *MC* curve is the supply curve there is a leftward shift in the supply curve. Thus, **an increase in input price or cost will shift the supply curve to the left (decrease in supply) and vice-versa.**

9.3.5 Government Policy

Government's policy also affects the supply of a commodity. If **heavy excise taxes** are imposed on a commodity, it will discourage producers and as a result, its supply will decrease. It is because **excise duty** is levied on the total production cost of a firm. An increase in excise duty will raise firm's total variable cost, which will raise *MC* curve. *MC* curve will shift to the left (The diagram will be same as Fig. 9.2.). Thus, supply curve will also shift to the left.

Thus, **an increase in excise tax will shift the supply curve to the left and vice-versa.**

9.4 THE LAW OF SUPPLY

9.4.1 Meaning and Assumptions of the Law of Supply

Law of supply derives the relationship between price and quantity supplied. ***According to the law of supply, other things remaining the same, quantity supplied of a commodity is directly related to the price of the commodity.*** In other words, other things remaining the same, when price of a commodity rises, its quantity supplied increases and when the price falls, quantity supplied also falls. Symbolically, the law of supply is expressed as:

$$S_X = f(P_X), \text{ ceteris paribus}$$

For example suppose a firm supplies 100 units of a good at price of ₹ 10 per unit. When its price rises to ₹ 15 per unit the firm supplies 150 units of the good and vice versa.

Assumptions of the Law of Supply. The law of supply is based on the assumption that all factors, other than the price of the commodity, that affect the supply remain the same. These are following:

1. Prices of the related good should remain unchanged.
2. Prices of factors of production (*i.e.*, prices of inputs) should remain unchanged.
3. Level of technology should remain unchanged.
4. Government policy regarding taxation should remain unchanged.
5. Goals of the firm should remain unchanged.

9.4.2 The Supply Schedule and the Supply Curve

Supply schedule is a tabular statement that gives the law of supply, i.e., it gives the different quantity supplied of a commodity at different prices per unit of time. A hypothetical supply schedule of wheat is given in Table 9.1.

Table 9.1 **Supply Schedule of Wheat**

Price (₹ per kg)	Quantity Supplied (kg per Month)	Reference Point (Fig. 9.3)
1	5	*A*
2	8	*B*
3	12	*C*

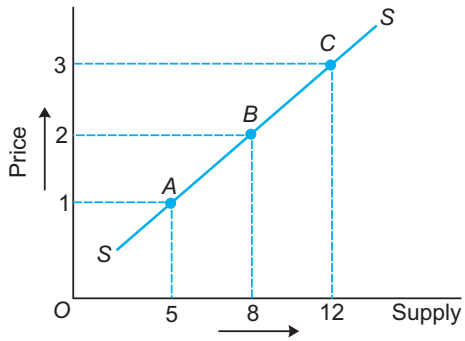

Fig. 9.3 The Supply Curve

Time Horizon.

The supply schedule obeys the law of supply, *i.e.*, as price of wheat rises, its supply also rises. *Supply curve shows graphically the relationship between quantity supplied of a commodity to its price.* The curve shows positive or direct relationship between the price and quantity supplied of the commodity. With rise in price, the curve rises upward from left to the right as shown in Fig. 9.3.

SS is the upward sloping supply curve obeying the law of supply.

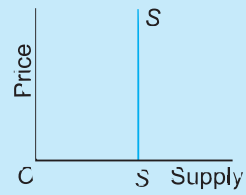

Fig. Supply Curve in Market Period

In the very short period, supply cannot be adjusted to changes in price. That is, if price rises, supply cannot be raised. Such a short period is called the **Market Period**. In this period, supply curve is vertical line as shown in Fig.

SS = It is vertical supply curve in the market period.

9.4.3 Reasons Behind Upward Sloping Supply Curve

The main reasons behind an upward sloping supply curve are:

(*a*) **Law of Diminishing Marginal Productivity.** The law states that as more units of the variable factor are employed, the addition made to total production falls, *i.e.,* cost of production rises. Thus, more quantity is supplied only at higher prices so as to cover the rise in cost of production.

(*b*) **Goal of Profit Maximisation.** The aim of producers is to maximise profits. The aim can be achieved by raising the price of the goods. At higher price producers increase the supply of the goods.

9.5 FROM INDIVIDUAL SUPPLY TO MARKET SUPPLY

9.5.1 Construction of Individual and Market Supply Schedule

An ***individual supply*** indicates different quantities offered for sale by an **individual** firm at different price in a particular time period. A ***market supply*** shows total quantity of the commodity offered for sale by **all firms** at different prices in a particular time period. Thus, market supply is obtained by *aggregating* the supplies of all firms selling that commodity at alternative prices.

Suppose, there are only two firms *A* and *B* in the market for wheat. Individual supply schedules and the resultant market supply schedule is given in Table 9.2.

Table 9.2 **Construction of Market Supply Schedule**

Price (₹ per kg)	Individual Supply Schedules (kg per month)		Market Supply Schedule *A* + *B* (kg per month)
	Firm *A*	Firm *B*	
3	8	13	21
2	6	8	14
1	0	5	5

9.5.2 Construction of Individual and Market Supply Curve

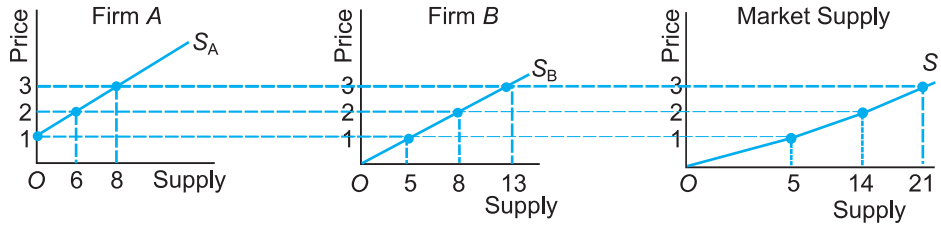

Fig. 9.4 Construction of Market Supply Curve

Supply curve is a graphical representation of supply schedule. Individual supply curve reflects an individual supply schedule and market supply curve represents a market supply schedule. Market supply curve is obtained by horizontal summation of all individual supply curves as shown in Fig. 9.4.

In the figure, quantity supplied is taken on the x-axis and price at which commodity is supplied on the y-axis. S_A and S_B are individual supply curves. SS is the market supply curve which is obtained by horizontally aggregating S_A and S_B at each level of price.

Illustration. Construct individual and market supply curves geometrically when there are two firms in the market (firm 1 and firm 2). Firm 1 will not produce anything if market price is less than P_1. Firm 2 will not produce anything if market price is less than P_2. Also, $P_2 > P_1$.

Solution.

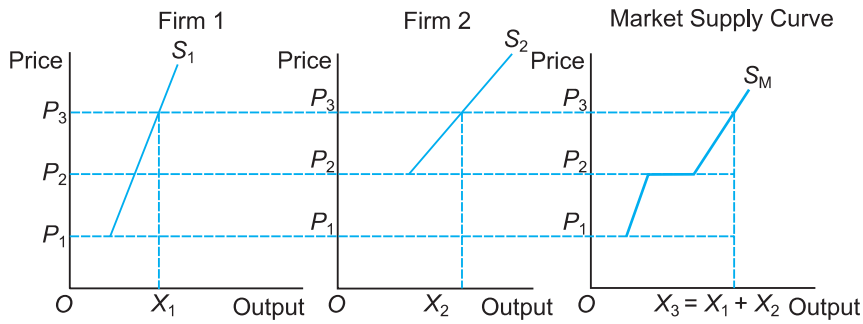

where,

S_1 = It is the supply curve of firm 1.

S_2 = It is the supply curve of firm 2.

S_m = It is market supply curve. It is obtained by horizontal summation of the firm 1 and firm 2's supply curves. It shows that when market price is below P_1, both firms choose not to produce any quantity of the good. That is, market supply is zero for prices less than P_1. For price between P_1 and P_2, only firm 1 will produce the good. The market supply curve is same as S_1 for $P_1 \leq P < P_2$. For $P \geq P_2$, both firm will produce positive amount of good. Say, at price P_3, firm 1 will produce X_1 and firm 2 will produce X_2. So, the market supply at price P_3 is X_3 where $X_3 = X_1 + X_2$.

9.6 CHANGE IN QUANTITY SUPPLIED VS. CHANGE IN SUPPLY

9.6.1 Change in Quantity Supplied (Movement)

A movement along the supply curve is caused by changes in the price of the good, other things remaining constant. It is also called *change in quantity supplied* of the commodity. In a movement, no new supply curve is drawn. Movement along a supply curve can bring about:

(*a*) Expansion or extension of supply, or
(*b*) Contraction of supply.

Expansion or extension of *supply* refers to rise in supply due to rise in price of the good. *Contraction of supply* refers to fall in supply due to fall in price of the good.

Expansion or contraction of supply curve is shown with the help of original and revised supply schedules given in Table 9.3.

Table 9.3 **Expansion or Contraction of Supply**

Original Supply Schedule		Revised Supply Schedule						
Price (₹)	Quantity (Units)	Ref. Point	Expansion			Contraction		
			P_X	Q_X	Ref. Point	P_X	Q_X	Ref. Point
10	20	*A*	15	30	*C*	5	10	*B*

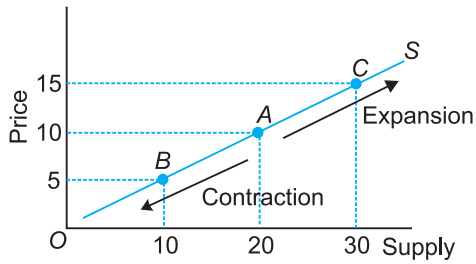

Fig. 9.5 Movement along Supply Curve

Movement along a supply curve is graphically shown in Fig. 9.5. Point *A* on the supply curve is the original situation.

An upward movement from point *A* to a point such as *C* shows expansion or more supply at a higher price. A downward movement from point *A* to a point such as point *B* shows contraction or less supply at a lesser price.

9.6.2 Change in Supply (Shift)

A change (or shift) in supply curve is caused by changes in factors other than the price of the good.

A change in many factors causes shift in the supply curve. It is also called *change in supply*. In a shift, a new supply curve is drawn. A shift of the supply curve can bring about:

(*a*) Increase in supply, or

(*b*) Decrease in supply.

(*a*) Increase in Supply (i.e., Rightward shift in supply curve)

When supply of a commodity rises due to favourable changes in factors other than price of the commodity, it is called increase in supply. Favourable changes imply:

(*i*) Improvement in technique of production

(*ii*) Fall in the price of related goods

(*iii*) Fall in the prices of inputs

(*iv*) Fall in excise tax

Increase in supply means more quantity supplied at the same price. It also means that same quantity supplied at a lower price. Increase in supply can be shown with the help of a supply schedule as given in Table 9.4.

Table 9.4 **Increase in Supply**

Original Supply Schedule		Increase in Supply	
P_X (₹)	Q_X (Units)	P_X (₹)	Q_X (Units)
10	20	10	30

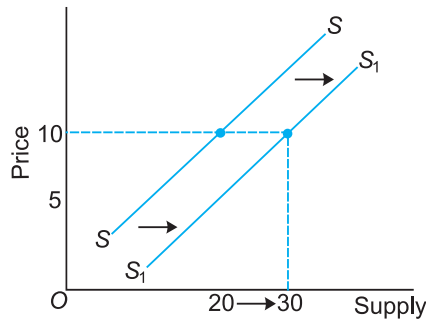

Fig. 9.6 Rightward Shift in Supply Curve: Increase in Supply

Increase in supply is graphically shown in Fig. 9.6 where quantity supplied is measured on the *x*-axis and price of the commodity on the *y*-axis.

SS is the original supply curve. An increase in supply is shown by *rightward* shift of the supply curve from *SS* to S_1S_1. An increase in supply shows that:

(*i*) either at the original price of ₹ 10, more units (30 units) of the good are supplied. In the original situation 20 units were supplied.

(*ii*) or same units (20 units) are supplied at a lower price of ₹ 5.

(*b*) Decrease in Supply (*i.e.*, Leftward shift in supply curve)

When supply of a commodity falls due to unfavourable changes in factors other than its price, it is called decrease in supply. The causes of decrease in supply are:

(*i*) Obsolete technique of production
(*ii*) Increase in the price of related goods
(*iii*) Increase in the prices of inputs
(*iv*) Rise in excise tax.

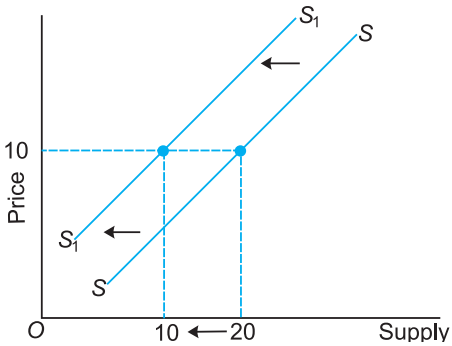

Fig. 9.7 Leftward Shift in Supply Curve: Decrease in Supply

Decrease in supply means less quantity is supplied at the same price. It also means that same quantity is supplied at a higher price. Decrease in supply is shown with the help of a supply schedule in Table 9.5 and graphically in Fig. 9.7.

Table 9.5 **Decrease in Supply**

Original Supply Schedule		Decrease in Supply	
P_X (₹)	Q_X (Units)	P_X (₹)	Q_X (Units)
10	20	10	10

In the figure, *SS* is the original supply curve. A decrease in supply is shown by *leftward* shift of the supply curve from *SS* to S_1S_1. A decrease in supply shows that:

(*i*) either at the original price of ₹ 10, lesser units (10 units) of the good are supplied. In the original situation 20 units were supplied.

(*ii*) or same units (20 units) are supplied at a higher price of ₹ 20.

The difference in the causes of increase and decrease in the supply is summarised in Table 9.6.

Table 9.6 **Difference in the Causes of Shift in the Supply**

Increase in Supply (Rightward shift of supply)	Decrease in Supply (Leftward shift of supply)
1. Improvement in technique of production 2. Fall in the price of related goods 3. Fall in cost 4. Fall in excise tax	1. Technique of production becoming obsolete 2. Rise in price of related goods 3. Rise in cost 4. Rise in excise tax

9.6.3. Difference Between Movement and Shift of the Supply Curve

The difference is summarised in Tables 9.7 and 9.8.

Table 9.7 **Difference between Increase and Expansion of Supply**

Increase in Supply	Expansion (Extension) of Supply
1. It is shift of supply curve.	1. It is movement along a supply curve.
2. In this case, there is a *rightward* shift of the supply curve.	2. In this case, there is an *upward* movement along the supply curve.
3. It is due to favourable changes in factors other than price like: (*a*) Improvement in technique of production (*b*) Decrease in prices of inputs. (*c*) Decrease in price of related goods (*d*) Fall in excise tax	3. It is due to rise in the price of the commodity other things remaining the same.
4. It is defined as rise in supply at the *same* price of the good.	4. It is defined as the rise in supply at *higher* price of the good.
5. Graphical representation: 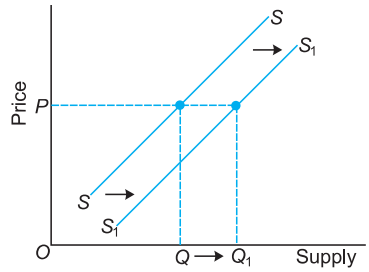	5. Graphical representation: 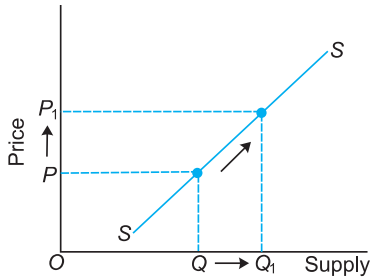

Table 9.8 **Difference between Decrease and Contraction of Supply**

Decrease in Supply	Contraction of Supply
1. It is shift of supply curve.	1. It is movement along a supply curve.
2. In this there is a *leftward* shift of the supply curve.	2. In this the consumer moves to the *left* on the same supply curve.
3. It is due to change in factors other than price like:	3. It is due to fall in the price of the good other things remaining the same.

(*a*) Obsolete technology (*b*) Rise in cost (*c*) Rise in the price of related goods (*d*) Rise in excise tax 4. It is defined as fall in supply at the *same* price of the good. 5. Graphical representation: 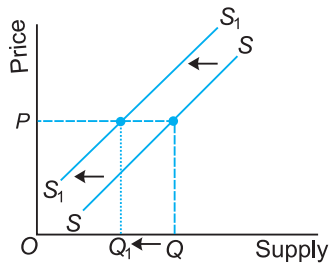	4. It is defined as the rise in supply at *lower* price of the good. 5. Graphical representation: 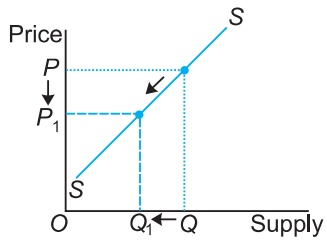

SOLVED NUMERICAL PROBLEMS

Illustration 1. Find market supply schedule of the commodity from the following information:

Price (₹)	Firm *A*	Firm *B*	Firm *C*	Market Supply
10	60	25	80	—
9	50	24	70	—
8	40	23	60	—
7	30	22	50	—
6	20	21	40	—

Solution. Market supply can be calculated by aggregating supply values of individual firms.

Market supply = supply by firm *A* + supply by firm *B* + supply by firm *C*.

Price (₹)	Market supply (Units)
10	60 + 25 + 80 = 165
9	50 + 24 + 70 = 144
8	40 + 23 + 60 = 123
7	30 + 22 + 50 = 102
6	20 + 21 + 40 = 81

Illustration 2. The supply function of good *x* is given by $Q_X = 10 + 2\ P_X$. The value of P_X rises from ₹ 0 to ₹ 1, 2, 3, 4, 5 and 6. Calculate individual supply schedule.

Solution.

Price (₹)	Individual Supply Schedule $Q_X = 10 + 2P_X$
0	10 + 2(0) = 10 units
1	10 + 2(1) = 12 units
2	10 + 2(2) = 14 units
3	10 + 2(3) = 16 units
4	10 + 2(4) = 18 units
5	10 + 2(5) = 20 units
6	10 + 2(6) = 22 units

Illustration 3. Find the supply of firm *C* from the following values:

Price (₹)	Firm *A*	Firm *B*	Firm *C*	Market Supply
7	10	15	—	60
6	9	14	—	56
5	8	13	—	48
4	7	12	—	45
3	6	11	—	42

Solution. Supply schedule of firm *C* can be obtained by the formula: Supply of Firm *C* = Market supply − (Supply by Firm *A* + Supply by Firm *B*)

Price (₹)	Firm *C* Supply Schedule (Units)
7	60 − (10 + 15) = 35
6	56 − (9 + 14) = 33
5	48 − (8 + 13) = 27
4	45 − (7 + 12) = 26
3	42 − (6 + 11) = 25

Illustration 4. A new technique of production reduces the marginal cost of producing stainless steel. How will this affect the supply curve of stainless steel utensils?

Solution. This is a case of technological advancement. It will lead to fall in *MC* curve. Thus, the *MC* curve will shift to the right. *MC* curve is the supply curve. In other words, supply curve will shift to the right or there will be an increase in supply.

Illustration 5. Consider the following individual and market supply schedules.

Price (₹/Kg)	Firm *A* (Kg)	Firm *B* (Kg)	Firm *C* (Kg)	Market (Kg)
1	—	20	45	100
2	37	30	50	—
3	40	—	55	135
4	44	50	—	154
5	48	60	65	—

Complete the above table on quantities of potatoes supplied by the firm and the market.

Solution.

Price (₹/Kg)	Firm *A* (Kg)	Firm *B* (Kg)	Firm *C* (Kg)	Market (Kg)
1	100–(20+45) = 35	20	45	100
2	37	30	50	37+30+50 = 117
3	40	135–(40+55) = 40	55	135
4	44	50	154–(44+50) = 60	154
5	48	60	65	48+60+65 = 173

9.7 ELASTICITY OF SUPPLY

9.7.1 Definition of Elasticity of Supply

Alfred Marshall developed the concept of elasticity of supply. *Price elasticity of supply is defined as the responsiveness of quantity supplied of a commodity to changes in its own price.* The value of elasticity of supply will give the *degree* or *quantity* of change in supply to a change in price. It is calculated as:

$$e_S \text{ or } E_S = \frac{\text{Percentage Change in Quantity Supplied}}{\text{Percentage Change in Price}}$$

$$e_s = + \frac{\Delta Q}{\Delta P} \cdot \frac{P}{Q}$$

e_S = Coefficient of price elasticity of supply. It is independent of units.
P = Initial price of the good.
Q = Initial quantity supplied.
ΔQ = Change in quantity supplied.
ΔP = Change in price.

The **positive sign** indicates that price and quantity supplied of a good are positively related, *i.e.*, greater units of the good will be placed in the market only at higher prices and vice-versa.

9.7.2 Determinants of Elasticity of Supply [It is only for reference—Not in Syllabus]

The important factors affecting price elasticity of supply are:

1. **Time Factor.** The longer the time period, more is the time available to adjust the supply more elastic is the supply curve.
2. **Nature of the Good.** Inelastic supply in case of perishable goods (*e.g.* milk, bread, etc.) because its supply can neither be increased nor be decreased within a short period. Elastic supply in case of durable goods.
3. **Production Capacity.** If unlimited production capacity exists (*i.e.*, production can be increased easily), then there is elastic supply. If limited production capacity exists, then there is inelastic supply.
4. **Production Methods and Techniques.** If an industry uses complicated methods and techniques of production, supply of the commodity produced by that industry will be

relatively inelastic. On the contrary, if an industry uses simple methods and techniques of production, supply of the commodity produced by that industry will be relatively elastic.

5. **Stage of Laws of Return.** If the law of diminishing return is applied on the production of a commodity, elasticity of supply for such a commodity will be inelastic. On the contrary, if the law of increasing return is applied on the production of a commodity, supply of such a commodity will be elastic.
6. **Future Price Expectation.** If the producers expect that the price will rise in future, then they will supply less quantity in the market presently. Thus, supply will become inelastic. If the producers expect that the price will fall in the future, supply will be more elastic.
7. **Number of Products being Produced by an Industry.** If an industry is producing many products, supply is elastic as the producers can switch over to the production of other goods and vice versa.

A summary of the factors affecting elasticity of supply is given in Table 9.9.

Table 9.9 **Determinants of Elasticity of Supply**

Factors	e_S is more when...
1. Time factor	— More time is available.
2. Nature of the good	— More durable goods are available.
3. Production capacity	— Unlimited production capacity exists.
4. Production techniques	— Production techniques are simple.
5. Stage of laws of return	— Law of increasing return is applicable.
6. Future price expectation	— It is expected that price will fall in the future.
7. Number of products being produced by an industry	— Industry is producing many products.

9.8 DIFFERENT TYPES OF ELASTICITY OF SUPPLY

There are five degrees or types of elasticity of supply. They are summarised in Table 9.10.

Table 9.10 **Values of Elasticity of Supply**

Coeff. of e_S	Types of e_S	Description	Shape of Supply Curve (See Fig. 9.8)
1. $e_S = 0$	Perfectly inelastic supply	This occurs when to a percentage change in price there is **no** change in quantity supplied.	Vertical (S_3R)
2. $0 < e_S < 1$	Inelastic supply.	This occurs when to a percentage change in price there is **lesser** change in quantity supplied.	Upward sloping originating from x-axis (S_2D)

3. $e_S = 1$	Unitary elastic supply	This occurs when to a percentage change in price there is **equal** change in quantity supplied.	Upward sloping originating from origin (*OC*)
4. $1 < e_S < \infty$	Elastic supply.	This occurs when to a percentage change in price there is **more** than proportionate change in quantity supplied.	Upward sloping originating from *y*-axis (S_1B)
5. $e_S = \infty$	Perfectly elastic supply	This occurs when there is **infinite** change in quantity supplied at a price.	Horizontal (*SA*)

Graphically, the five coefficients of price elasticity of supply are shown in Fig. 9.8.

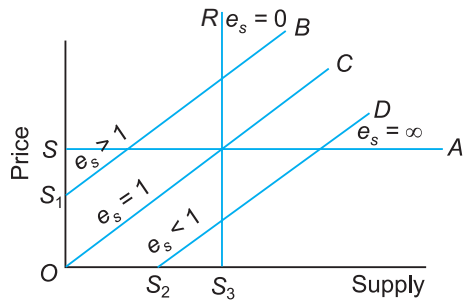

Fig. 9.8 Different Types of Elasticity of Supply

The detail of each coefficient of elasticity of supply with a numerical example is given below:

1.

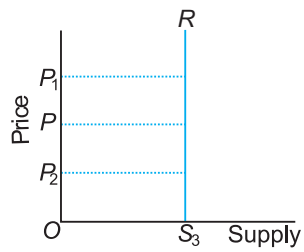

Fig. 9.9 Perfectly Inelastic Supply Curve

Perfectly Inelastic Supply ($e_S = 0$). When supply of a commodity does not change irrespective of any change in its price, it is called perfectly inelastic supply. In this case, $e_S = 0$. It is numerically shown in Table 9.11 and graphically in Fig. 9.9.

Table 9.11 **Perfectly Inelastic Supply**

Price (₹)	Supply (Units)
10	20
20	20

The supply curve, S_3R, is a **vertical** line showing that quantity supplied is fixed at OS_3 units irrespective of the price.

2.

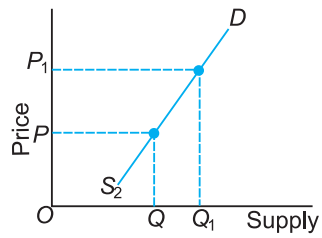

Fig. 9.10 Inelastic Supply Curve

Inelastic Supply ($0 < e_S < 1$). When percentage change in quantity supplied is less than percentage change in price, supply is said to be inelastic or less than unitary elastic. This is shown in Table 9.12 and in Fig. 9.10.

Table 9.12 **Inelastic Supply**

Price (₹)	Supply (Units)
10	20
20	24

The inelastic supply curve is S_2D which is upward sloping originating from the ***x*-axis.**

3.

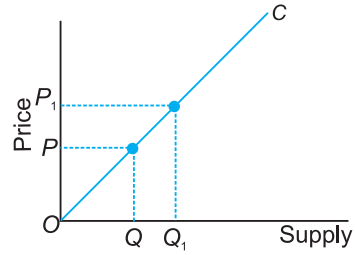

Fig. 9.11 Unitary Elastic Supply Curve

Unitary Elastic Supply (e_S = 1). Supply of a commodity is said to be unitary elastic if percentage change in supply equals the percentage change in price. In this case, the coefficient of e_S is equal to one. It is shown in Table 9.13 and in Fig. 9.11.

Table 9.13 **Unitary Elastic Supply**

Price (₹)	Supply (Units)
10	20
20	40

The unitary elastic supply curve is *OC* which is a straight positively sloping line from the **origin.**

4.

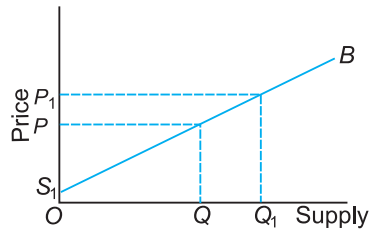

Fig. 9.12 Elastic Supply Curve

Elastic Supply (1 < e_S < ∞). When percentage change in supply is more than the percentage change in price, supply is said to be elastic or more than unitary elastic. In this case, the value of the e_S is more than one. It is shown in Table 9.14 and in Fig. 9.12.

Table 9.14 **Elastic Supply**

Price (₹)	Supply (Units)
10	20
11	40

The elastic supply curve is S_1B which is upward sloping originating from the ***y*-axis.**

5.

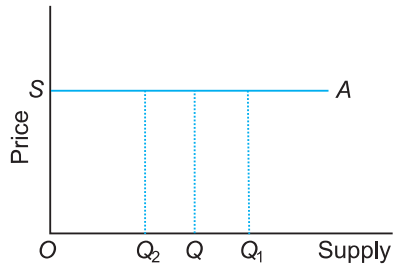

Fig. 9.13 Perfectly Elastic Supply Curve

Perfectly Elastic Supply (e_S = ∞). Supply of a commodity is said to be perfectly elastic when its supply expands (rises) or contracts (falls) to any extent without any change in the price. The coefficient of e_S = ∞ (infinity). It is shown numerically in Table 9.15 and graphically in Fig. 9.13.

Table 9.15 **Perfectly Elastic Supply**

Price (₹)	Supply (Units)
10	20
10	10
10	30

The perfectly elastic supply curve is *SA* which is a **horizontal** line. It shows that at a price of *OS* per unit, any quantity of the commodity can be supplied.

9.9 MEASUREMENT OF ELASTICITY OF SUPPLY

Percentage Method

Elasticity of supply is measured by the formula:

$$e_S = \frac{\text{Percentage change in quantity supplied}}{\text{Percentage change in price}}$$

$$e_S = \frac{\Delta Q}{\Delta P} \cdot \frac{P}{Q}$$

If the value of $e_S > 1 \Rightarrow$ Supply is elastic.
If the value of $e_S = 1 \Rightarrow$ Supply is unitary elastic.
If the value of $e_S < 1 \Rightarrow$ Supply is inelastic.
The value of e_S ranges from zero to infinity.

SOLVED NUMERICAL PROBLEMS

Illustration 1. Price of a good falls from ₹ 15 to ₹ 10 and the supply decreases from 100 units to 50 units. Calculate E_S.

Solution.

$$Q = 100$$
$$P = 15$$
$$Q_1 = 50$$
$$P_1 = 10$$
$$\Delta Q = 50$$
$$\Delta P = 5$$

Thus, $E_S = \frac{\Delta Q}{\Delta P} \times \frac{P}{Q} = \frac{50}{5} \times \frac{15}{100} = 1.5$

Since $E_S > 1$, it is a case of elastic supply.

Illustration 2. A seller of potatoes sells 80 quintals a day when the price of potatoes is ₹ 4 per kilogram. The elasticity of supply of potatoes is known to be 2. How much quantity will this seller supply when the price rises to ₹ 5 per kilogram?

Solution. Given, $E_S = 2$

P = ₹ 4 per kg

Q = 80 quintals = 8,000 kg

P_1 = ₹ 5 per kg $\quad Q_1 = ?$

ΔP = ₹ 1

The formula for calculating E_S is

$$E_S = \frac{\Delta Q}{\Delta P} \cdot \frac{P}{Q}$$

$$\therefore \quad 2 = \frac{\Delta Q}{1} \cdot \frac{4}{8000}$$

$$16{,}000 = 4.\ \Delta Q$$

or $$\Delta Q = \frac{16{,}000}{4} = 4{,}000$$

4000 kg = 40 quintals

Thus, new quantity which is

$$Q_1 = Q + \Delta Q = 80 + 40 = 120 \text{ quintals.}$$

Illustration 3. The coefficient of elasticity of supply of a commodity is 3. A seller supplies 20 units of this commodity at a price of ₹ 8 per unit. How much quantity of this commodity will the seller supply when price rises by ₹ 2 per unit?

Solution. Given,

Q = 20 units

P = ₹ 8 per unit

ΔP = ₹ 2 per unit

$E_S = 3$

Let change in supply = ΔQ

Thus, we have

$$E_S = \frac{\Delta Q}{\Delta P} \cdot \frac{P}{Q}$$

or $$3 = \frac{\Delta Q}{2} \cdot \frac{8}{20}$$

or $8.\Delta Q = 120$

or $$\Delta Q = \frac{120}{8} = 15 \text{ units}$$

$$\therefore \quad Q_1 = Q + \Delta Q = 20 + 15 = 35 \text{ units.}$$

Illustration 4. The supply schedule of a commodity changes as follows in two cases:

Price (₹)	Case *A*: Quantity supplied after change	Case *B*: Quantity supplied after change
1	20	0
2	40	20
3	60	40
4	80	60
5	100	80

(*a*) Calculate elasticity of supply when price rises from ₹ 2 to ₹ 3 both in Case of *A* and *B*.

(*b*) Why does supply elasticity differ in two cases even though absolute change in quantity supplied is 20 units in both the cases?

Solution.

Case *A*. Given

$$Q = 40 \text{ units}$$
$$P = ₹\ 2$$
$$Q_1 = 60 \text{ units}$$
$$P_1 = ₹3$$
$$\Delta Q = 20 \text{ units}$$
$$\therefore \Delta P = ₹\ 1$$

$$E_S = \frac{\Delta Q}{\Delta P} \cdot \frac{P}{Q}$$

or $$E_S = \frac{20}{1} \cdot \frac{2}{40}$$

or $$E_S = 1$$

It is unitary elastic.

Case *B*.

Given $Q = 20$ units
$$P = ₹\ 2$$
$$Q_1 = 40 \text{ units}$$
$$P_1 = ₹\ 3$$
$$\therefore \quad \Delta Q = 20 \text{ units}$$
$$\therefore \quad \Delta P = ₹\ 1$$

$$E_S = \frac{20}{1} \cdot \frac{2}{20}$$

or $$E_S = 2$$

It is elastic supply.

Elasticity of supply is different in case of *A* and *B* because coefficient of elasticity measures a relative change (and not absolute change).

Illustration 5. Price elasticity of supply of a good is 5. A producer sells 500 units of this good at ₹ 5 per unit. How much will he be willing to sell at the price of ₹ 6 per unit?

Solution. Given the values

$$E_S = 5$$
$$P = ₹\ 5$$
$$Q = 500 \text{ units}$$
$$P_1 = ₹\ 6$$
$$Q_1 = ?$$
$$\therefore \quad \Delta P = ₹\ 1$$

Substituting them in the formula of E_S, we obtain:

$$5 = \frac{\Delta Q}{1} \cdot \frac{5}{500}$$

or $5\Delta Q = 5 \times 500$

or $\Delta Q = \frac{5 \times 500}{5} = 500$ units

Thus, at ₹ 6 the producer will sell

$$Q_1 = Q + \Delta Q = 500 + 500 = 1000 \text{ units.}$$

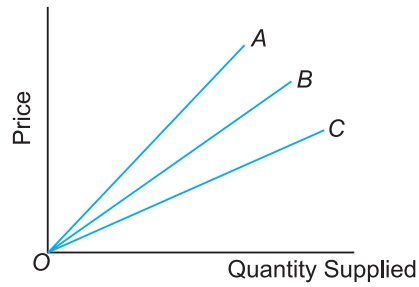

Illustration 6. The diagram shows the supply curve of three commodities. Rank their price elasticity.

Solution. The price elasticity of supply for the three commodities *A, B, C* is equal to one because any straight line supply curve passing through the origin, irrespective of how steep or flat it is, implies price elasticity of supply equal to one.

Illustration 7. A firm supplies 500 units of a good at a given price. Price elasticity of supply is 4. When price rises by ₹ 1 the firm supplies 1000 units. What is the given price? Calculate.

Solution.

$$e_S = 4$$

$$e_S = \frac{\Delta Q}{\Delta P} \cdot \frac{P}{Q}$$

$$\Rightarrow \quad 4 = \frac{500}{1} \cdot \frac{P}{500}$$

$$\Rightarrow \quad P = ₹\ 4$$

Illustration 8. A firm supplies a certain quantity of a good at a price of ₹ 10 per unit. When price changes to ₹ 9 per unit, the firm supplies 10 units less. Price elasticity of supply is 1. What is the quantity supplied before change? Calculate.

Solution.

$$e_S = \frac{\Delta Q}{\Delta P} \cdot \frac{P}{Q}$$

$$\Rightarrow \quad 1 = \frac{10}{1} \cdot \frac{10}{Q}$$

$$\Rightarrow \quad Q = 100 \text{ units}$$

Illustration 9. A firm supplies 100 units of a good at a given price. When price falls by one rupee per unit, the firm supplies 70 units. Price elasticity of supply is 3. Calculate the given price.

Solution. $e_S = \frac{\Delta Q}{\Delta P} \cdot \frac{P}{Q}$

$\Rightarrow \quad 3 = \frac{30}{1} \cdot \frac{P}{100}$

$\Rightarrow \quad P = \frac{300}{30} = 10$

$\therefore$ Price is ₹ 10

Illustration 10. At a price of ₹ 5 per unit of commodity A, total revenue is ₹ 800. When its price rises by 20 per cent, total revenue increases by ₹ 400. Calculate its price elasticity of supply.

Solution. $P = 5$

$TR = 800 \quad \Rightarrow \quad Q = \frac{800}{5} = 160$

$P_1 = \frac{20}{100} \times 5 + 5 = 6$

$\Delta P = 1$

$TR_1 = 800 + 400 = 1200$

$\Delta Q = 40$

$\Rightarrow \quad E_S = \frac{\Delta Q}{\Delta P} \cdot \frac{P}{Q}$

$= E_s = \frac{1}{\text{Slope}} \cdot \frac{Q}{P}$

Illustration 11. Total revenue is ₹ 400 when the price of the commodity is ₹ 2 per unit. When price rises to ₹ 3 per unit, the quantity supplied is 300 units. Calculate the price elasticity of supply. (*AI 2010*)

Solution. $P = 2$

$TR = 400$

$\Rightarrow \quad Q = \frac{TR}{P} = \frac{400}{2} = 200$

$P_1 = 3$

$\Delta P = 1$

$\therefore \quad Q_1 = 300$

$\Delta Q = 100$

$e_S = \frac{\Delta Q}{\Delta P} \cdot \frac{P}{Q} = \frac{100}{1} \cdot \frac{2}{200} = 1$

Illustration 12. When the price of a commodity rises by 10 percent, its supply rises by 40 units. Its elasticity of supply is 1. Calculate its supply at the original price. (*Delhi 2012*)

Solution. % change in price = 10 %

$\Delta Q = 40$

$e_S = 1$ implies percentage change in quantity supplied is 10%

That is, $\frac{\Delta Q}{Q} \times 100 = 10$

$\Rightarrow \frac{40}{Q} \times 100 = 10$

$\Rightarrow Q = 400$ units.

Illustration 13. At a price of ₹ 10 per unit, the supply of a commodity is 300 units. Its elasticity of supply is 1.5. Its price increases by 20 percent. Calculate its supply at the increased price. (*AI 2012*)

Solution. $P_1 = P + \% \Delta \text{ in } P$

$= 10 + \frac{20}{100} \times 10 = 12$

$\therefore \quad 1.5 = \frac{\Delta Q}{2} \cdot \frac{10}{300}$

$\Rightarrow \quad \Delta Q = 1.5 \times 60 = 90$

$\therefore \quad Q_1 = Q + \Delta Q$

$= 300 + 90 = 390$ units.

Points to Remember

Supply

1. Supply of a commodity at a given price is the quantity of the commodity which is actually offered for sale per unit of time.
2. There is difference between supply and stock. Supply is that part of stock which is actually brought in the market.

Supply Function and its Slope

Symbolically, a supply function can be expressed as:

$$S_X = f(P_X, P_Z, T, C, G_P)$$

$$\text{Slope of Supply Curve} = \frac{\Delta Q}{\Delta P}$$

Factors Determining Supply

Factors determining supply of a good are: (*i*) price of the commodity; (*ii*) price of the related good (P_z); (*iii*) cost of production or price of inputs; (*C*) (*iv*) state of technology; (*T*) (*v*) government policy or excise tax (G_p).

The Law of Supply

1. The law of supply states that there is a direct relationship between price and quantity supplied of a commodity, other things remaining constant.
2. The assumptions of the law are that P_Z, T, C and G_P are constant.
3. The supply schedule shows the different quantities of a commodity supplied by a firm within a given period of time at different prices.
4. The data of supply schedule is plotted on price and quantity axes to derive the supply curve. The supply curve is upward sloping because of:
   (*i*) law of diminishing marginal productivity
   (*ii*) goal of profit maximisation.
5. In the market period or very short period, supply curve is a vertical line.

From Individual Supply to Market Supply

1. Individual supply is the supply on the part of a single producer at various prices per time period. Market supply is the aggregate of the quantity supplied by all the producers at various prices per time period.
2. Market supply curve is constructed by horizontal summation of individual supply curves.

Change in Quantity Supplied (Movement) *vs* Change in Supply (Shift)

1. Movement along a supply curve occurs due to changes in the price of good (P_X) itself. Shift to the supply curve occurs due to changes in P_Z, T, C or G_P.
2. Movement can be expansion (extension) or contraction of supply whereas shift can be increase or decrease in supply.

Elasticity of Supply (e_S)

1. The concept of e_S was developed by Marshall. Elasticity of supply is defined as the responsiveness of quantity supplied of a good to changes in its own price. Symbolically,

$$e_S = \frac{\Delta Q}{\Delta P} \cdot \frac{P}{Q}$$

2. The major determinants of elasticity of supply are: (*i*) time factor; (*ii*) nature of the good; (*iii*) production capacity; (*iv*) production techniques; (*v*) stage of laws of return; (*vi*) future price expectation; (*vii*) number of products being produced by the industry.

Different Types or Degrees of Elasticity of Supply

There are five degrees of e_S:

(*i*) Perfectly Inelastic Supply ($e_S = 0$)
(*ii*) Inelastic Supply ($0 < e_S < 1$)
(*iii*) Unitary Elastic Supply ($e_S = 1$)
(*iv*) Elastic Supply ($1 < e_S < \infty$)
(*v*) Perfectly Elastic Supply ($e_S = \infty$)

Measurement of Elasticity of Supply

Percentage Method

Elasticity of supply is me asured by the formula:

$$e_S = \frac{\text{Percentage change in quantity supplied}}{\text{Percentage change in price}} = \frac{\Delta Q}{\Delta P} \cdot \frac{P}{Q}$$

Test Your Knowledge

Very Short Answer Type Questions *(1 Mark)*

1. Define supply. (*Delhi 2011,12*)
2. What is meant by a change in supply? (*Delhi 2012*)
3. Define price elasticity of supply.
4. Draw a straight line supply curve with infinite price elasticity.
5. Give meaning of "Change in quantity supplied". (*Foreign 2011*)
6. What is meant by 'increase in supply'? (*Delhi 2011*)
7. What is 'decrease in supply'? (*Delhi 2011*)
8. Define market supply. (*Delhi 2012; AI, Foreign 2013*)
9. When does a supply curve shift? (*Delhi 2012*)
10. Give one reason for an "increase" in supply of a commodity. (*AI 2013*)
11. Give one reason for "decrease" in supply of a commodity. (*AI 2013*)
12. When is supply of a good said to be inelastic? (*Foreign 2013*)
13. When does 'increase' in supply take place? (*Delhi 2016*)
14. When does 'decrease' in supply take place? (*Delhi 2016*)
15. When does 'shift' in supply curve take place? (*AI 2016*)

Multiple Choice Questions

1. What is constant in the law of supply?
   (*a*) Price of related goods (*b*) State of technology
   (*c*) Cost of production (*d*) All of the above
2. When supply curve is upward sloping, its slope is _____.
   (*a*) Positive (*b*) Negative
   (*c*) First positive then negative (*d*) Zero
3. Market supply curve is _____ summation of individual supply curves.
   (*a*) Horizontal (*b*) Vertical
   (*c*) Can be both horizontal or vertical (*d*) None of the above
4. Movement along the supply curve is also called:
   (*a*) Change in supply (*b*) Change in quantity supplied
   (*c*) Contraction in supply (*d*) Increase in supply
5. An upward movement along a supply curve shows:
   (*a*) Contraction in supply (*b*) Decrease in supply
   (*c*) Expansion in supply (*d*) Increase in supply
6. A rightward shift in supply curve shows:
   (*a*) Contraction in supply (*b*) Decrease in supply
   (*c*) Expansion in supply (*d*) Increase in supply
7. When less quantity is supplied at a lower price, it shows:
   (*a*) Contraction in supply (*b*) Decrease in supply
   (*c*) Expansion in supply (*d*) Increase in supply

8. When same quantity is supplied at a higher price, it shows:
(*a*) Contraction in supply (*b*) Decrease in supply
(*c*) Expansion in supply (*d*) Increase in supply

9. Elasticity of supply is given by the formula:
(*a*) $\frac{\Delta Q}{\Delta P} \cdot \frac{P}{Q}$ (*b*) $\frac{\Delta P}{\Delta Q} \cdot \frac{Q}{P}$ (*c*) $\frac{\Delta Q}{\Delta P} \cdot \frac{Q}{P}$ (*d*) $\frac{\Delta Q}{\Delta P}$

10. Slope of supply curve is given by the formula:
(*a*) $\frac{\Delta Q}{\Delta P}$ (*b*) $\frac{\Delta P}{\Delta Q}$ (*c*) $\frac{P}{Q}$ (*d*) $\frac{Q}{P}$

11. Relationship between slope and elasticity of supply is:
(*a*) $E_s = \frac{1}{\text{Slope}} \cdot \frac{P}{Q}$ (*b*) $E_s = \text{Slope} \cdot \frac{Q}{P}$ (*c*) $E_s = \frac{1}{\text{Slope}} \cdot \frac{Q}{P}$ (*d*) E_s = Slope

12. The value of elasticity of supply ranges from:
(*a*) Zero to infinity (*b*) Minus infinity to plus infinity
(*c*) One to infinity (*d*) Zero to minus infinity.

13. When supply curve is vertical, E_S = _____?
(*a*) Zero (*b*) 1 (*c*) ∞ (*d*) $E_S > 1$

14. When supply curve is horizontal, E_S = _____?
(*a*) Zero (*b*) 1 (*c*) ∞ (*d*) $E_S > 1$

Short Answer Type Questions *(3/4 Marks)*

1. Draw supply curves showing price elasticity of supply equal to (*Foreign 2012*)
(*i*) zero, (*ii*) one, and (*iii*) infinity throughout.

2. At a price of ₹ 5 per unit of commodity A, total revenue is ₹ 800. When its price rises by 20 per cent, total revenue increases by ₹ 400. Calculate its price elasticity of supply.
[*Ans.* e_S = 1.25] (*Delhi 2010*)

3. Total revenue is ₹ 400 when the price of the commodity is ₹ 2 per unit. When price rises to ₹ 3 per unit, the quantity supplied is 300 units. Calculate the price elasticity of supply.
[*Ans.* e_S = 1] (*AI 2010*)

4. Define 'Market Supply'. What is the effect on the supply of a good when Government imposes a tax on the production of that good? Explain. (*Delhi 2011*)

5. What is a supply schedule? Explain how does change in technology of producing a good affect the supply of that good. (*Foreign 2011*)

6. Explain how changes in prices of other products influence the supply of a given product.
(*Delhi 2012, 14*)

7. Explain how changes in prices of inputs influence the supply of a product. (*AI 2012*)

8. How does the change in tax on a product influence the supply of that product? Explain.
(*Foreign 2012, 14*)

9. When the price of a commodity rises by 10 percent, its supply rises by 40 units. Its elasticity of supply is 1. Calculate its supply at the original price. [*Ans.* 400 *units*] (*Delhi 2012*)

10. The price of a commodity falls by 15 percent and its supply falls from 200 units to 155 units. Calculate its elasticity of supply. [*Ans.* e_S = 1.5] (*Delhi 2012*)

11. Price elasticity of supply of a commodity is 1. Its price rises from ₹ 20 to ₹ 24 per unit and its supply rises by 300 units. Calculate its supply at the original price of ₹ 20 per unit. [*Ans.* 1500 *units*] (*AI 2012*)

12. At a price of ₹ 10 per unit, the supply of a commodity is 300 units. Its elasticity of supply is 1.5. Its price increases by 20 percent. Calculate its supply at the increased price. [*Ans.* 390 *units*] (*AI 2012*)

13. When the price of a good rises from ₹ 20 per unit to ₹ 30 per unit, the revenue of the firm producing this good rises from ₹ 100 to ₹ 300. Calculate the price elasticity of supply. [*Ans.* 2](*Delhi 2013*)

14. A firm's revenue rises from ₹ 400 to ₹ 500 when the price of its product rises from ₹ 20 per unit to ₹ 25 per unit. Calculate the price elasticity of supply. [*Ans.* 0](*Delhi 2013*)

15. The price elasticity of supply of a good is 0.8. Its price rises by 50 percent. Calculate the percentage increase in its supply. [*Ans.* 40%] (*Delhi 2013*)

16. The price elasticity of supply of a commodity is 2.0. A firm supplies 200 units of it at a price of ₹ 8 per unit. At what price will it supply 250 units? [*Ans.* ₹ 9] (*AI 2013*)

17. A 15 percent rise in the price of a commodity raises its supply from 300 units to 345 units. Calculate its price elasticity of supply. [*Ans.* 1](*AI 2013*)

18. Total revenue of a firm rises from ₹ 400 to ₹ 500 when the price of its product rises from ₹ 8 per unit to ₹ 10 per unit. Calculate the price elasticity of supply. [*Ans.* 0] (*Foreign 2013*)

19. Price elasticity of supply of a good is 2. By what percentage should its price rise so that its supply rises by 30 percent? [*Ans.* 15%](*Foreign 2013*)

20. Explain how technological progress is a determinant of supply of a good by a firm. (*AI 2014*)

21. How does subsidy influence the supply of a good by a firm? Explain (*Foreign 2014*)

22. What is supply? Explain the effect of technological progress on supply of a good. (*Foreign 2015*)

or

What is 'change in supply'? Explain the effect of tax imposed on a good on the supply of the good. (*Foreign 2015*)

23. When price of a commodity falls from ₹ 12 per unit to ₹ 9 per unit, the producer supplies 75 per cent less output. Calculate price elasticity of supply. [*Ans.* E_S = 3] (*AI 2016*)

24. What is perfectly elastic supply? When price falls by ₹ 2 per unit, supply falls from 100 units to 80 units. Price elastic of supply is 2. What was the price per unit before change? Calculate. [*Ans.* ₹ = 20] (*Foreign 2016*)

25. Price elasticity of supply of a good is 2. A producer supplies 100 units of a good at a price of ₹ 20 per unit. At what price will he supply 80 units. [*Ans.* ₹ = 18] (*Delhi 2016*)

26. When price of a good rises from ₹ 10 to ₹ 12 per unit, the producer supplies 10 per cent more. Calculate price elasticity of supply. [*Ans.* E_S = 0.5] (*AI 2016*)

27. When price of a good rises from ₹ 12 per unit to ₹ 15 per unit the producer supplies 50 per cent more output. What is the price elasticity of supply? Calculate. [*Ans.* E_S = 2] (*Delhi 2016*)

28. When price of a good rises from ₹ 8 per unit to ₹ 10 per unit, producer supplies 40 units more. Price elasticity of supply is 2. What is the quantity supplied before the price change? Calculate. [*Ans.* Q = 80] (*AI 2016*)

29. A producer supplies 80 units of a good at a price of ₹ 10 per unit. Price elasticity of supply is 4. How much will he supply at ₹ 9 per unit? [*Ans.* 48 units] (*Delhi 2016*)

30. Explain the geometric method of measuring price elasticity of supply. Use Diagram. (*Delhi 2017*)

31. Define market supply. Explain the factor 'input prices' that can cause a change in supply. (*AI 2017*)

Long Answer Type Questions (6 Marks)

1. Given e_S = 5, original price = ₹ 60, new price = ₹ 100, change in quantity = 20 units. Find the original quantity and the new quantity supplied. [*Ans.* Q = 6 *units*, Q_1 = 26 *units*]

2. The coefficient of E_S of a good is 8. A seller supplies 36 units of this good at a price of ₹ 6 per unit. How much quantity of this good will this seller supply when price rises by ₹ 10 per unit? [*Ans.* 516 *units*]

3. Price elasticity of supply of a good is 2. A producer sells 200 units of this good at ₹ 2 per unit. How much will he be willing to sell at the price of ₹ 4 per unit? [*Ans.* 600 *units*]

4. Given e_S = 2. A producer sells 10 units of a good at ₹ 4. How much will he be willing to sell at a price of ₹ 5 per unit? [*Ans.* 15 *units*]

5. A producer sells 40 units of a good at a price of ₹ 2. If price rises to ₹ 4, he sells 80 units of a good. Calculate e_S. [*Ans.* e_S = 1]

6. A good has a unitary elastic supply. If the producer sells 40 units of that good at a price of ₹ 2, how much will he be willing to sell at a price of ₹ 3? [*Ans.* 60 *units*]

7. Explain any three causes of "increase" in supply of a commodity. (*Delhi 2012*)

8. Explain any two causes of "decrease" in supply of a good. (*AI 2012*)

9. Explain the distinction between "change in quantity supplied" and "change in supply". Use diagram. (*AI 2012*)

10. Explain the distinction between "decrease in supply" and "contraction in supply". Use diagrams. (*Foreign 2013*)

11. Explain the distinction between "movement along the supply curve" and "shift of supply curve". Use diagrams. (*Foreign 2013*)

12. Explain the distinction between "change in quantity supplied" and "change in supply". Use diagram. (*Delhi 2016*)

13. Examine the effect of (*i*) fall in the own price of good X and (*ii*) rise in tax rate on good X, on the supply curve. Use diagrams. (*AI 2016*)

Answers

Multiple Choice Questions

1. (*d*) **2.** (*a*) **3.** (*a*) **4.** (*b*) **5.** (*c*) **6.** (*d*) **7.** (*a*) **8.** (*b*)
9. (*a*) **10.** (*b*) **11.** (*a*) **12.** (*a*) **13.** (*a*) **14.** (*c*)

❑❑

Value Based and Higher Order Thinking Skills (HOTS) Questions (*With Answers*)

Unit 3: Producer Behaviour and Supply

Q1. How does the imposition of a unit tax affect the supply curve of a firm?

Ans. A unit tax is a tax that is imposed by the government on per unit sale of the output. When tax of ₹ *t* is imposed, the firm's *LAC* and *LMC* shifts up by the amount of *t*.

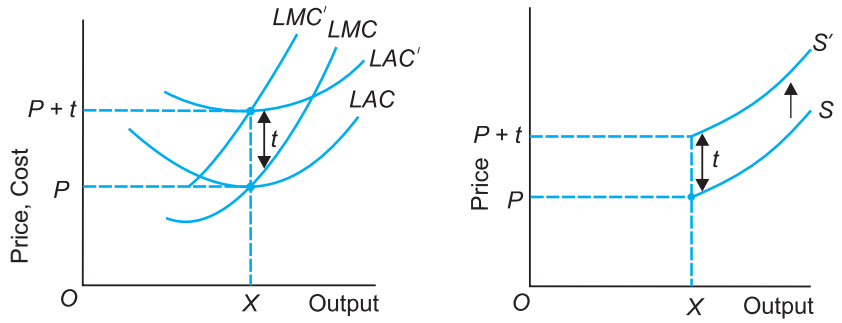

Thus, supply reduces by ₹ *t*. It is shown by decrease in supply from *S* to *S′*.

Q2. In the following table, identify the different phases of the law of variable proportions and also explain the causes.

Variable Input (units)	1	2	3	4	5	6
Total Product (units)	10	22	32	40	40	35

Ans.

Variable Input	*TP*	*MP*	Phases
1	10	10	Phase I
2	22	12	
3	32	10	
4	40	8	Phase II
5	40	0	
6	35	–5	Phase III

1. Phase I of increasing return operates till *MP* is maximum *i.e.*, till *TP* is 22 units.
2. Phase II of diminishing return operates from maximum *MP* till zero *MP*, *i.e.*, from *TP* of 32 units till *TP* is 40 units.
3. Phase III of negative return operates when *MP* is negative, *i.e.*, when *TP* level is of 35 units.

Q3. Prove that any straight line supply curve passing through the origin has unitary value of elasticity of supply.

Ans. Any straight line supply curve passing through the origin has value of elasticity equal to one.

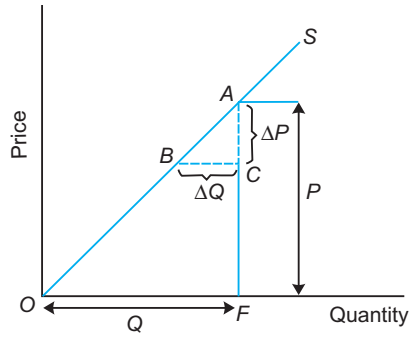

In the Fig. linear or straight line supply curve OS is drawn. Consider ΔABC and ΔAOF. They are similar triangles, therefore, the ratio of their sides will also be equal, *i.e.*,

$$\frac{AF}{OF} = \frac{AC}{BC}$$

or $$\frac{P}{Q} = \frac{\Delta P}{\Delta Q} \quad ...(1)$$

Substituting (1) in the formula of e_S, we get

$$e_S = \frac{\Delta Q}{\Delta P} \cdot \frac{P}{Q} = \frac{\Delta Q}{\Delta P} \cdot \frac{\Delta P}{\Delta Q} = 1$$

Linear Supply Curve

Q4. A new technique of production reduces the marginal cost of producing stainless steel. How will this affect the supply curve of stainless steel utensils?

Ans. This is a case of technological advancement. It will lead to fall in MC curve. Thus, the MC curve will shift to the right. MC curve is the supply curve. In other words, supply curve will shift to the right or there will be an increase in supply.

Q5. What is the effect of following on supply of a commodity?

(*i*) Price of related good (*ii*) State of technology

Ans. (*i*) Supply of a commodity depends upon the prices of its related goods, specially substitute goods. If the price of a commodity remains constant and the price of its substitute good Z increases, the producers would prefer to produce substitute good Z. As a result, the supply of commodity X will decrease and that of substitute good Z will increase. This will shift the supply curve of good X leftward. Thus, an increase in the price of substitute good will lead to decrease in supply curve of the other good and vice versa.

(*ii*) If there is a change in the technique of production leading to a fall in the cost of production, supply of commodity will increase.

Examples. New photostating technique, printing technique, computerised calculations, etc. Such advancement will lower the Marginal Cost (MC) at each level of output. Thus, with technological advancement supply curve shifts to the right (that is, supply will increase).

Q6.

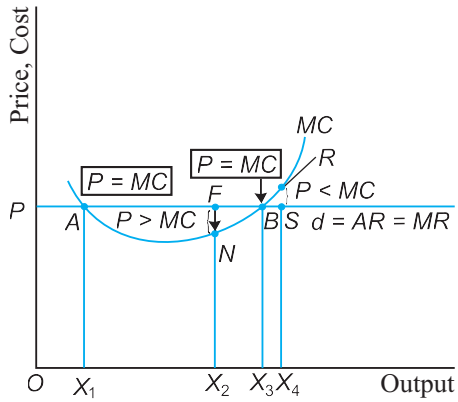

Prove that for profit maximisation:

(*i*) The market price (P) = MC

(*ii*) MC curve is non-decreasing

Ans. (*i*) $P > MC$ and $P < MC$ is ruled out

$P > MC$. At output X_2, price is FX_2 and MC is NX_2. So, $P > MC$. X_2 is not the profit maximising level of output because firm's profit is higher when firm expands its output level to OX_3 level.

$P < MC$. At output X_4, price is SX_4, MC is RX_4. Thus, $P < MC$. X_4 is not the profit maximising level of output because firm's profit is higher when firm reduces its output level from X_4.

(*ii*) *MC* curve is decreasing is ruled out

Now, $P = MC$ at two points A and B. Point A is ruled out since MC curve is falling at point A.

The economic justification for choosing point B is that point B is a profit maximising point if, for output less than OX_3, MR exceeds MC and for output more than OX_3, MC exceeds MR. This condition holds only at point B. Thus, point B is the point of profit maximisation.

Q7. What are the assumptions of the law of variable proportions?

Ans. The assumptions of the law of variable proportion are:

1. State of technology remains the same.
2. All units of the variable factor, *i.e.*, labour, are homogeneous.
3. There must always be some fixed input and diminishing returns results due to fixed supply of the fixed factor.

Q8. What are the reasons for diminishing returns to a variable factor?

Ans. The reasons for diminishing returns to a variable factor are:

(*a*) Optimum use of fixed factor. Returns start diminishing when the fixed factor, land, is fully utilised in relation to labour employed on it. In other words, the quantity of fixed factor is just right in relation to the quantity of the variable factor.

(*b*) Lack of perfect substitution between factors. All factors of production are in scarce supply. When there is an imperfect substitution of a factor with another factor, returns start diminishing.

Q9. What is the relationship between *AVC* and *MC* curves?

Ans. The relationship between AVC and MC curves is as follows:

1. Both AVC and MC are derived from TVC by the formulas,

$$AVC = \frac{TVC}{X} \text{ and } MC = \frac{TR}{Q} \text{ or } = \frac{\Delta TVC}{\Delta X}$$

since MC is the change in TVC or TC due to additional unit produced.

2.

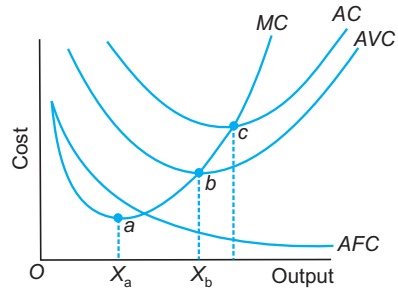

Fig. Relationship Between *MC* and *AVC* Curves

Graphical derivation of *AVC* and *MC* curves is given in Fig.,

where,

X_a = Output corresponding to minimum point of *MC* curve.

X_b = Output corresponding to minimum point of *AVC* curve.

X_c = Output corresponding to minimum point of *AC* curve.

3. Both *AVC* and *MC* curves are *U*-shaped reflecting the law of Variable Proportion.
4. The minimum point of *AVC* curve (point *b*) will always occur to the right of the minimum point of *MC* curve (point *a*).
5. When *AVC* is falling, *MC* is below *AVC*.
6. When *AVC* is rising, *MC* is above *AVC*.
7. When *AVC* is neither falling nor rising, then *MC* = *AVC* (point *b*).
8. There is a range over which *AVC* is falling and *MC* is rising. This range is between the output levels X_a and X_b.

Q10. *MC* is slope of which curve?

Ans. *MC* is either the slope of the *TVC* curve or the slope of the *TC* curve.

Q11. At the point where a straight line from the origin is tangent to the *TC* curve, what can you say about *AC* curve?

Ans. At that point:

(*a*) *AC* curve is minimum

(*b*) *AC* = *MC*

Q12. When is total profit maximum?

Ans. Total profit is maximum where *MR* = *MC* and the slope of *MC* is more than the slope of MC curve.

Q13. From the following schedule find out the level of output at which the producer is in equilibrium. Give reasons for your answer.

Output (units)	Price (₹)	Total Cost (₹)
1	12	13
2	12	25
3	12	36
4	12	46

5	12	56
6	12	68
7	12	81

Ans. Producer is in equilibrium where *MR* = *MC*. It occurs at two levels of output i.e., 2 units and 6 units of output. To decide between the two output levels where *MR* = *MC*, we will use the second condition of producers equilibrium that is:

For output less than the equilibrium output, *MR* must be more than *MC* and for output more than the equilibrium output, *MC* must be more than *MR*. Thus, producer is in equilibrium at 6 units of output.

Output (units)	Price (₹)	*TC* (₹)	*TR* (*P* × Q)	*MR* (₹)	*MC* (₹)	Results
1	12	13	12	—	—	—
2	12	25	24	12	12	*MR* = *MC*
3	12	36	36	12	11	*MR* > *MC*
4	12	46	48	12	10	*MR* > *MC*
5	12	56	60	12	10	*MR* > *MC*
6	12	68	72	12	12	*MR* = *MC*
7	12	81	84	12	13	*MR* < *MC*

Q14. Giving reasons, state whether the following statements are true or false:

(*a*) Total product will increase only when marginal product increases.

(*b*) The difference between *ATC* and *AVC* decreases with decrease in the level of output.

(*c*) When marginal revenue is zero, average revenue will be constant.

Ans. (*a*) False, *MP* is the slope of the *TP* curve. When *MP* falls, *TP* increases but at a decreasing rate.

(*b*) False, because the difference between *AC* and *AVC* decreases with increase in the level of output since *AC* = *AFC* + *AVC* and *AFC* is a rectangular hyperbola.

(*c*) False, when *MR* is zero, *AR* will have unitary elasticity of demand.

NCERT Textual Questions with Answers

Unit 3: Producer Behaviour and Supply

Q1. Explain the concept of a production function.

Ans. A production function expresses the technical relationship between input and output of a firm. It tells us about the maximum quantity of output that can be produced with any given quantities of inputs. If there are two factor inputs, labour (L) and capital (K), then production function can be written as:

$$Q = f(L, K)$$

where, Q = quantity of output, L = units of labour, K = units of capital

It may be pointed here that both the inputs are necessary for the production. To increase output, firm has to employ more of both inputs.

Q2. What is the total product of an input?

Ans. TP refers to total amount of output produced by a firm with given inputs during a specified period of units.

Q3. What is the average product of an input?

Ans. AP is the amount of output per unit of the variable factor employed.

$$AP = \frac{\text{Total output}}{\text{Variable input}}$$

Q4. What is the marginal product of an input?

Ans. MP is defined as the change in total product resulting from employment of an additional unit of the variable factor.

$$MP = \frac{\text{Change in Total output}}{\text{Change in Variable input}}$$

Also $MP_n = TP_n - TP_{n-1}$

Q5. Explain the relationship between the marginal product and the total product of an input.

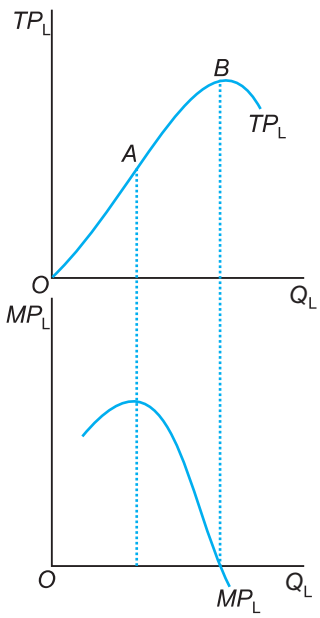

Ans. Relationship between TP and MP curves for labour input is as follows:

(*a*) MP_L at any point on the TP_L curve is the slope of the TP curve at that point. The slope rises up to point A, then falls till TP_L is maximum. At that point (point B) slope is zero and beyond that it is negative.

(*b*) MP_L rises initially, reaches a maximum when the slope of the tangent is steepest and then declines.

(*c*) When TP_L is maximum, MP_L is zero.

(*d*) When TP_L falls, MP_L is negative. Its economic meaning is that additional labourer slowsdown the production process, *i.e.,* total output falls. This implies that *MP* of that worker is negative.

(*e*) TP_L is the area under the MP_L curve.

(*f*) The falling portion of the MP_L curve illustrates the law of variable proportions.

(*g*) MP_L is positive as long as output (TP_L) is increasing, but becomes negative when output is decreasing.

Q6. Explain the concepts of the short-run and the long-run.

Ans. Short-run is that period of time in which at least one factor input is fixed in supply. In this period, a firm can make changes only in the variable factors and not in the fixed factors. On the other hand, a long–run is a time period during which a firm can change all factors of production including machinery, building, organisation, etc.

Q7. What is the law of diminishing marginal product?

Ans. Law of diminishing marginal product states that if we keep increasing the employment of the variable input, with other inputs fixed, then eventually a point will be reached after which *MP* of that input will start falling.

Q8. What is the law of variable proportions?

Ans. Law of variable proportions states that when total output or production of a commodity is increased by adding units of a variable input, while the quantities of other inputs are held constant, then *MP* of the variable factor initially rises and then falls after reaching a certain level of employment of the variable factor.

Q9. When does a production function satisfy constant returns to scale?

Ans. Constant returns to scale (*CRS*). When all inputs are increased in a given proportion and output also increases in the same proportion, returns to scale are constant. Thus, if all inputs are increased by 100% and output also increases by 100%, then returns to scale are constant.

Q10. When does a production function satisfy increasing returns to scale?

Ans. Increasing returns to scale (*IRS*). When all the inputs are increased in a given proportion and output increases in a greater proportion, returns to scale are increasing. Thus, if all inputs are increased by 100% and output increases by more than 100%, then returns to scale are increasing.

Q11. When does a production function satisfy decreasing returns to scale?

Ans. Decreasing returns to scale (*DRS*). When all inputs are increased in a given proportion and output increases in a lesser proportion, then returns to scale are diminishing.

Q12. Briefly explain the concept of the cost function.

Ans. Cost function shows the functional relationship between output and cost of production. It gives the least cost combination of inputs corresponding to different levels of output. Cost function is given as:

$$C = f(X), \text{ ceteris paribus}$$

where, C = Cost

X = Output

Q13. What are the total fixed cost, total variable cost and total cost of a firm? How are they related?

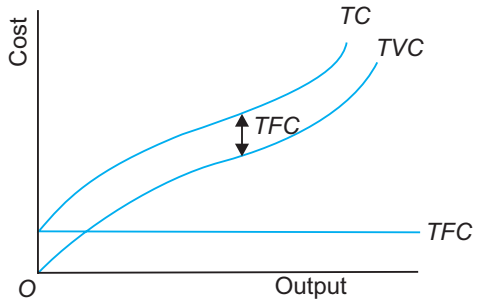

Ans. *TC* is divided into two parts *TFC* and *TVC* such that *TC* = *TFC* + *TVC*. *TFC* is overhead cost and it remains constant or fixed whatever be the level of output. *TFC* curve is a horizontal line parallel to the *x*-axis. *TVC* is cost due to increased use of variable factors like raw material, labour, etc. *TVC* is inverse *S*-shaped starting from the origin due to law of variable proportion. *TC* is aggregate of *TFC* and *TVC*. *TC* curve is inverse *S*-shaped starting from the level of fixed cost. The reason behind its shape is the law of variable proportion.

Q14. What are the average fixed cost, average variable cost and average cost of a firm? How are they related?

Ans. ***AFC.*** It is the fixed cost per unit of output produced. It is obtained by dividing the total fixed cost by quantity of output.

$$ATC = \frac{TFC}{Q}$$

AFC decreases as the firm increases the level of production.

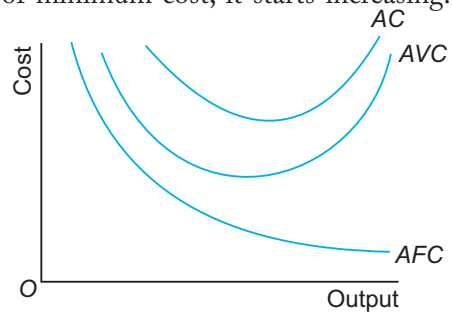

AVC. It is variable cost per unit of output produced. It is obtained by dividing the total variable cost by the quantity of output.

$$AVC = \frac{TVC}{Q}$$

AVC initially decreases. But after reaching the stage of minimum cost, it starts increasing. *AVC* is *U*-shaped.

AC. It is cost per unit of output produced. It can be obtained by dividing the total cost by the quantity of output produced.

$$AC = \frac{TC}{Q}$$

Relationship between *AFC*, *AVC* and *AC*. There is a unique relationship between *AC*, *AFC* and *AVC*. *AC* is the sum of *AFC* and *AVC*, *i.e.*,

$$AC = AFC + AVC$$

Q15. Can there be some fixed cost in the long-run? If not, why?

Ans. No, there can be no fixed cost in the long-run. Fixed cost can exist only in short-run.

Q16. What does the average fixed cost curve look like? Why does it look so?

Ans. *AFC* is obtained by dividing *TFC* by the level of output. That is,

$$AFC = \frac{TFC}{X}$$

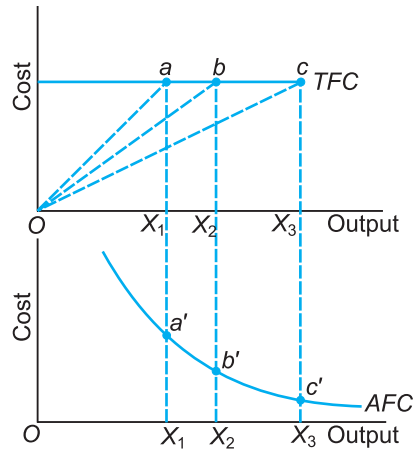

Relationship between *TFC* and *AFC*

1. *AFC* at any point on the *TFC* curve is the slope of the straight line from the origin to that point. At point *a* on the *TFC* curve, *AFC* is the slope of ray *Oa* and is plotted as *a′* on the *AFC* curve. Similarly, other points like *b′* and *c′* on the *AFC* curve are obtained.
2. To a horizontal line of *TFC* showing fixed cost, *AFC* is a rectangular hyperbola showing decreasing fixed cost per unit as output increases.

Q17.

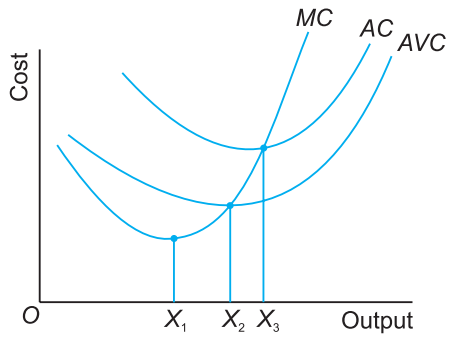

What do the short-run marginal cost, average variable cost and short-run average cost curves look like?

Ans. Short-run *MC*, *AVC* and *AC* curves are all *U*-shaped. The reason behind their shape is the law of variable proportions.

where,

X_1 = Output corresponding to minimum point of *MC* curve

X_2 = Output corresponding to minimum point of *AVC* curve

X_3 = Output corresponding to minimum point of *AC* curve

Q18.

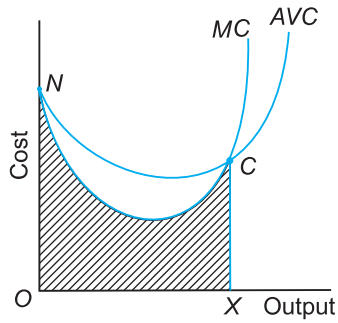

Why does the *SMC* curve cut the *AVC* curve at the minimum point of the *AVC* curve?

Ans. Points of relationship between *MC* and *AVC* curve are:

1. *MC* and *AVC* are the same at the first unit of output (point *N*).
2. *MC* curve passes through the minimum point of the *AVC* curves (point *C*).
3. The area under the *MC* curve gives the total variable cost (*TVC*). *AVC* can be obtained by dividing *TVC* by the level of output. At output *X*, *TVC* is equal to the shaded area *ONCX*.
4. When *AVC* is falling, *MC* is below *AVC*.
5. When *AVC* is rising *MC* is above *AVC*.
6. When *AVC* is minimum, *MC* = *AVC*.

Q19.

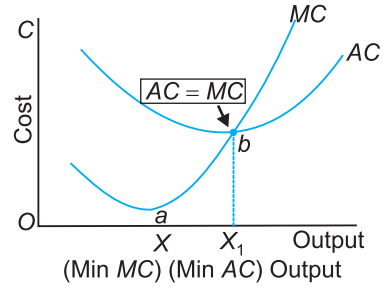

At which point does the *SMC* curve cut the *SAC* curve? Give reasons in support of your answer.

Ans. 1. Both *AC* and *MC* are derived from *TC* by the formulae:

$$AC = \frac{TC}{X}$$

and $$MC = \frac{\partial TC}{\partial X}$$

2. Both *AC* and *MC* are *U*-shaped. *AC* at each point on the *TC* curve is the slope of the straight line from the origin to that point on the *TC* curve. *MC* is the slope of the *TC* curve at each point.

3. When *AC* is falling, then *MC* is below *AC*.

4. When *AC* is rising, then *MC* is above *AC*.

5. When *AC* is neither falling nor rising, then *MC* is equal to *AC* (point *b*).

6. There is a range over which *AC* is falling but *MC* is rising. This range is between the output levels X and X_1.

7. *MC* curve cuts the *AC* curve at the latter's minimum point.

Q20.

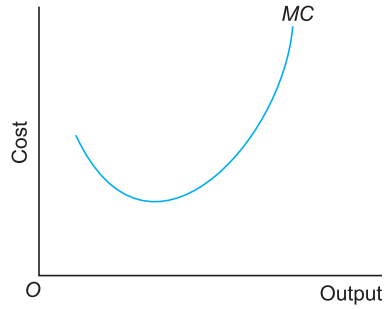

Why is the short-run marginal cost curve *U*-shaped?

Ans. *MC* is addition made to *TC* (or *TVC*) when one more unit of output is produced or $MC = \frac{\Delta TC}{\Delta Q}$ or $\frac{\Delta TVC}{\Delta Q}$. *MC* is the slope of the *TC* curve at each point or between any two points. *MC* curve is *U*-shaped reflecting the law of variable proportion.

Q21.

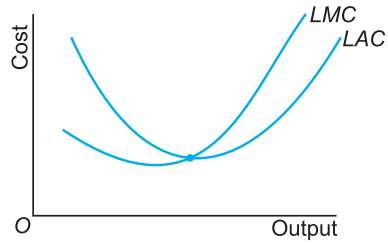

What do the long-run marginal cost and the average cost curves look like?

Ans. Both long-run *AC* (*LAC*) and long-run *MC* (*LMC*) are *U*-shaped. The reason behind their shape is the return to scale. The falling portion of cost curve shows increasing returns to scale, minimum point on cost curve shows constant returns to scale and rising portion of cost curve shows decreasing returns to scale.

Q22. The following table gives the total product schedule of labour. Find the corresponding average product and marginal product schedules of labour.

L (units)	TP_L (units)
0	0
1	15
2	35
3	50
4	40
5	48

Ans.

L (units)	TP_L (units)	$AP_L = \frac{TP_L}{L}$ (units)	$MP_L = \frac{\Delta TP_L}{\Delta L}$ (units)
0	0	0	–
1	15	15 $\left(=\frac{15}{1}\right)$	15
2	35	17.5 $\left(=\frac{35}{2}\right)$	20
3	50	16.7 $\left(=\frac{50}{3}\right)$	15
4	40	10 $\left(=\frac{40}{4}\right)$	– 10
5	48	9.6 $\left(=\frac{48}{5}\right)$	–8

Q23. The following table gives the average product schedule of labour. Find the total product and marginal product schedules. It is given that the total product is zero at zero level of labour employment.

L (units)	AP_L (units)
1	2
2	3
3	4
4	4.25
5	4
6	3.5

Ans.

L (units)	AP_L (units)	$TP_L = AP_L \cdot L$ (units)	$MP_L = \frac{\Delta TP_L}{\Delta L}$ (units)
1	2	2	2
2	3	6	4
3	4	12	6
4	4.25	17	5
5	4	20	3
6	3.5	21	1

Q24. The following table gives the marginal product schedule of labour. It is also given that the total product of labour is zero at zero level of employment. Calculate the total and average product schedules of labour.

L (units)	MP_L (units)
1	3
2	5
3	7
4	5
5	3
6	1

Ans.

L	MP_L	$TP_L = \Sigma MP_L$	$AP_L = \frac{TP_L}{L}$
1	3	3	3
2	5	8	4
3	7	15	5
4	5	20	5
5	3	23	4.6
6	1	24	4

Q25. The following table shows the *TC* schedule of a firm. Calculate the *TFC, TVC, AFC, AVC, SAC, SMC* schedules of the firm.

Q	*TC* (₹)
0	10
1	30
2	45
3	55
4	70
5	90
6	120

Ans.

Q	*TC*	*TFC*	*AFC*	*TVC*	*AVC*	*SAC*	*SMC*
0	10	10	0	0	–	–	–
1	30	10	10	20	20	30	20
2	45	10	5	35	17.5	22.5	15
3	55	10	3.33	45	15	18.33	10
4	70	10	2.50	60	15	17.50	15
5	90	10	2	80	16	18	20
6	120	10	1.67	110	18.33	20	30

Q26. The following table gives the total cost schedule of a firm. It is also given that the average fixed cost at 4 units of output is ₹ 5. Find the *TVC, TFC, AVC, AFC, SAC* and *SMC* schedules of the firm for the corresponding values of output.

Q	*TC* (₹)
1	50
2	65
3	75
4	95
5	130
6	185

Ans.

Q	*TC*	*AFC*	*TVC*	*TFC*	*AVC*	*SAC*	*SMC*
1	50	20	30	20	30	50	–
2	65	10	45	20	22.50	32.50	15
3	75	6.67	55	20	18.33	25	10
4	95	5 (given)	75	20	18.75	23.75	20
5	130	4	110	20	22	26	35
6	185	3.33	165	20	27.50	30.83	55

Q27. A firm's *SMC* schedule is shown in the following table. The total fixed cost of the firm is ₹ 100. Find the *TVC, TC, AVC* and *SAC* schedules of the firm.

Q	*SMC* (₹)
0	–
1	500
2	300
3	200
4	300
5	500
6	800

Ans.

Q	*SMC*	*TFC*	*TVC*	*TC*	*AVC*	*SAC*
0	–	100	0	100	–	–
1	500	100	500	600	500	600
2	300	100	800	900	400	400
3	200	100	1000	1100	333.33	366.67
4	300	100	1300	1400	325	350
5	500	100	1800	1900	360	380
6	800	100	2600	2700	433.33	450

Q28. Let the production function of a firm be

$$Q = 5L^{\frac{1}{2}} . K^{\frac{1}{2}}$$

Find out the maximum possible output that the firm can produce with 100 units of *L* and 100 units of *K*.

Ans. This question is out of syllabus.

Q29. Let the production function of a firm be

$$Q = 2L^2K^2$$

Find out the maximum possible output that the firm can produce with 5 units of *L* and 2 units of *K*. What is the maximum possible output that the firm can produce with zero unit of *L* and 10 units of *K*?

Ans. This question is out of syllabus.

Q30. Find out the maximum possible output for a firm with zero unit of *L* and 10 units of *K* when its production function is

$$Q = 5L + 2K$$

Ans. This question is out of syllabus.

Q31.

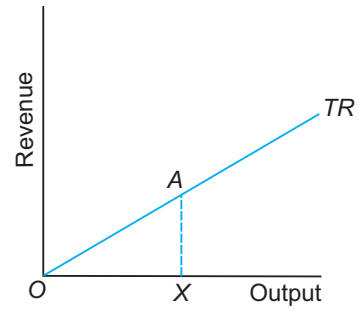

How are the total revenue of a firm, market price, and the quantity sold by the firm related to each other?

Ans. Total revenue = Sum total of sales proceeds
= Market Price × Quantity sold
= $P \times Q$

Q32.

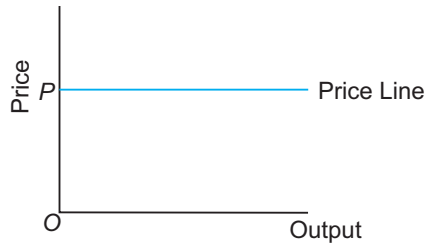

What is the 'price line'?

Ans. Price line shows the relationship between the market price and a firm's output level. Market price is shown on the *y*-axis and output on the *x*-axis. Since the market price is fixed at *P*, we obtain a horizontal straight line that cuts the *y*-axis at a height equal to *P*. This horizontal straight line is called the price line. The price line also depicts the demand curve facing a firm. The figure shows that the market price, *P*, is independent of a firm's output. This means that a firm can sell as many units of the good as it wants to sell at price *P*.

Q33.

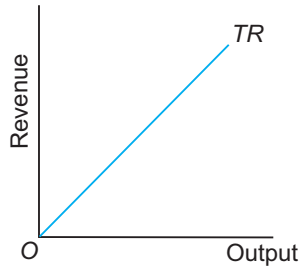

Why is the total revenue curve of a price-taking firm an upward-sloping straight line? Why does the curve pass through the origin?

Ans. *TR* curve passes through origin because when output is zero, the *TR* of the firm is also zero. Further, as the output sold goes up, *TR* increases. $TR = P \times Q$ is a straight line equation of the *TR* curve. Thus, *TR* curve is an upward rising straight line under perfect competition means that *TR* increases in the same proportion as output is sold (as price is constant).

Q34. What is the relation between market price and average revenue of a price-taking firm?

Ans. The **average revenue** (*AR*) of a firm is defined as total revenue per unit of output sold. Let a firm's output be *Q* and the market price be *P*, then *TR* equals $P \times Q$. Hence:

$$AR = \frac{TR}{Q} = \frac{P \times Q}{Q} = P$$

In other words, for a price-taking firm, average revenue equals the market price.

Q35.

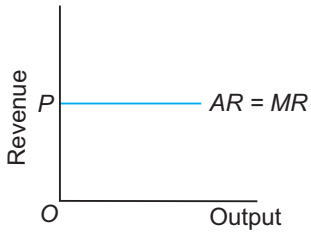

What is the relation between market price and marginal revenue of a price-taking firm?

Ans. The marginal revenue (*MR*) of a firm is defined as the increase in total revenue for a unit increase in the firm's output. Consider a situation where the firm's output is increased from q to $(q + 1)$. Given market price p, notice that

$MR = (TR \text{ from output } (q + 1)) - (TR \text{ from output } q)$

$= (p \cdot (q + 1)) - (pq) = p$

In other words, for a price-taking firm, marginal revenue equals the market price.

Q36. What conditions must hold if a profit maximising firm produces positive output in a competitive market?

Ans. Three conditions must hold if a profit maximising firm produces positive output (*X*) in a competitive market:

1. The market price, p is equal to the *MC* at *X*.
2. The *MC* is non-decreasing at *X*.
3. In the short-run, the market price, p, must be greater than or equal to its *AVC* at *X*. In the long-run, the market price, p, must be greater than or equal to the *AC* at *X*.

Q37.

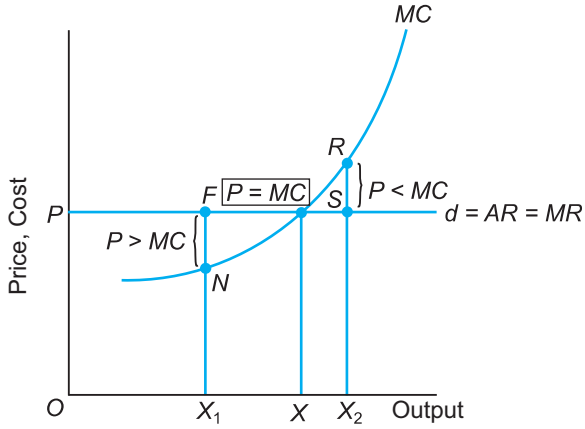

Can there be a positive level of output that a profit maximising firm produces in a competitive market at which market price is not equal to marginal cost? Give an explanation.

Ans. No, it is not possible because $P = MC$ is a necessary condition for perfectly competitive firm to be in equilibrium.

It can be proved by contradictions.

– At output X_1, $P > MC$ by FN. X_1 is not the profit maximising level of output because firm's profit is higher when it expands its output to OX level.

– At output X_2, $P < MC$ by RS. X_2 is not the profit maximising level of output because firm's profit is higher when it lowers its output to OX level.

Q38.

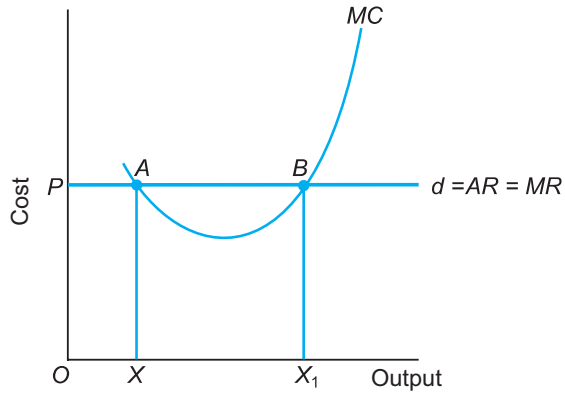

Will a profit maximising firm in a competitive market ever produce a positive level of output in the range where the marginal cost is falling? Give an explanation.

Ans. No, because the essential condition of equilibrium is that slope of *MC* be positive or *MR* curve be rising at equilibrium. It can be proved by contradiction. In the figure, $P = MC$ at two points *A* and *B*. At point *A*, *MC* curve is falling. At point *B*, *MC* curve is rising. The economic justification for choosing point B is that for output less than, OX_1, $MR >$ MC and for output more than OX_1, $MR < MC$. This condition does not hold at point *A*.

Q39. Will a profit maximising firm in a competitive market produce a positive level of output in the short-run if the market price is less than the minimum of *AVC*? Give an explanation.

Ans. No, in the short-run if market P = min *AVC*, it is the shutdown point. A firm will never operate at a price less than the minimum of *AVC*.

Q40. Will a profit maximising firm in a competitive market produce a positive level of output in the long-run if the market price is less than the minimum *AC*? Give an explanation.

Ans. No, in the long-run there is free entry and exit of firms. It means that all firms earn normal profit. The firms operate at a market price = min *AC*. If market price is less than minimum of *AC*, it will never operate.

Q41. What is the supply curve of a firm in the short-run?

Ans. This question is out of syllabus.

Q42. What is the supply curve of a firm in the long-run?

Ans. This question is out of syllabus.

Q43. How does technological progress affect the supply curve of a firm?

Ans. Technological progress reduces *MC*. Thus, supply curve will shift to the right. That is, supply curve will show an increase in supply.

Q44. How does the imposition of a unit tax affect the supply curve of a firm?

Ans. This question is out of syllabus.

Q45. How does an increase in the price of an input affect he supply curve of a firm?

Ans. An increase in the price of an input will raise cost of production. Thus, supply will decrease or the supply curve will shift to the left.

Q46. How does an increase in the number of firms in a market affect the market supply curve?

Ans. As the number of firms changes, the market supply curve shifts as well. Specifically, if the number of firms in the market increases (decreases), the market supply curve shifts to the right and vice versa.

Q47. What does the price elasticity of supply mean? How do we measure it?

Ans. The price elasticity of supply of a good measures the responsiveness of quantity supplied to changes in the price of the good. More specifically, the price elasticity of supply, denoted by e_S, is defined as follows:

$$e_s = \frac{\text{Percentage change in quantity supplied}}{\text{Percentage change in price}}$$

$$= \frac{\Delta Q}{\Delta P} \cdot \frac{P}{Q}$$

Q48. Compute the total revenue, marginal revenue and average revenue schedules in the following table. Market price of each unit of the good is ₹ 10.

Quantity Sold	*TR*	*MR*	*AR*
0	—	—	—
1	—	—	—
2	—	—	—
3	—	—	—
4	—	—	—
5	—	—	—
6	—	—	—

Ans.

Q	*P*	$TR = P \times Q$	*MR*	*AR*
0	10	0	—	—
1	10	10	10	10
2	10	20	10	10
3	10	30	10	10
4	10	40	10	10
5	10	50	10	10
6	10	60	10	10

Q49. Consider a market with two firms. The following table shows the supply schedules of the two firms: the SS_1 column gives the supply schedule of firm 1 and the SS_2 column gives the supply schedule of firm 2. Compute the market supply schedule.

Price (₹)	SS_1 (units)	SS_2 (units)
0	0	0
1	0	0
2	0	0
3	1	1
4	2	2
5	3	3
6	4	4

Ans.

P	SS_1	SS_2	Market Supply = $SS_1 + SS_2$
0	0	0	0
1	0	0	0
2	0	0	0
3	1	1	2
4	2	2	4
5	3	3	6
6	4	4	8

Q50. Consider a market with two firms. In the following table, columns labelled as SS_1 and SS_2 give the supply schedules of firm 1 and firm 2 respectively. Compute the market supply schedule.

Price (₹)	SS_1 (kg)	SS_2 (kg)
0	0	0
1	0	0
2	0	0
3	1	0
4	2	0.5
5	3	1
6	4	1.5
7	5	2
8	6	2.5

Ans.

Price	SS_1	SS_2	Market Supply $SS_1 + SS_2$
0	0	0	0
1	0	0	0
2	0	0	0
3	1	0	1
4	2	0.5	2.5
5	3	1	4
6	4	1.5	5.5
7	5	2	7
8	6	2.5	8.5

Q51. There are three identical firms in a market. The following table shows the supply schedule of firm 1. Compute the market supply schedule.

Price (₹)	SS_1 (units)
0	0
1	0
2	2
3	4
4	6
5	8
6	10
7	12
8	14

Ans.

Price	SS_1	SS_2	SS_3	Market = $SS_1 + SS_2 + SS_3$
0	0	0	0	0
1	0	0	0	0
2	2	2	2	6
3	4	4	4	12
4	6	6	6	18
5	8	8	8	24
6	10	10	10	30
7	12	12	12	36
8	14	14	14	42

Q52. A firm earns a revenue of ₹ 50 when the market price of a good is ₹ 10. The market price increases to ₹ 15 and the firm now earns a revenue of ₹ 150. What is the price elasticity of the firm's supply curve?

Ans. When $P = 10$, R (Revenue) or $P \times Q = 50$ $\Rightarrow Q = \frac{50}{10} = 5$

when $P_1 = 15$, R_1 or $P_1 \times Q_1 = 150$

$$\Rightarrow \quad Q_1 = \frac{150}{15} = 10 \quad \therefore \quad e_S = \frac{\Delta Q}{\Delta P} \cdot \frac{P}{Q} = \frac{5}{5} \cdot \frac{10}{5} = 2$$

Q53. The market price of a good changes from ₹ 5 to ₹ 20. As a result, the quantity supplied by a firm increases by 15 units. The price elasticity of the firm's supply curve is 0.5. Find the initial and final output levels of the firm.

Ans. Given, $e_S = 0.5$

$$P = 5 \qquad Q = ?$$
$$P_1 = 20 \qquad Q_1 = ?$$
$$\therefore \Delta P = 15 \qquad \therefore \Delta Q = 15$$

$$e_S = \frac{\Delta Q}{\Delta P} \cdot \frac{P}{Q}$$

$$0.5 = \frac{15}{15} \cdot \frac{5}{Q}$$

$$\Rightarrow \quad Q = \frac{50}{0.5} = 10$$

If $Q = 10$ units

$\therefore \quad Q_1 = Q + \Delta Q = 10 + 15 = 25$ units

Q54. At the market price of ₹ 10, a firm supplies 4 units of output. The market price increases to ₹ 30. The price elasticity of the firm's supply is 1.25. What quantity will the firm supply at the new price?

Ans. Given,

$$P = ₹\,10 \qquad Q = 4 \text{ units}$$
$$P_1 = ₹\,30 \qquad Q_1 = ? \qquad e_S = 1.25$$
$$\therefore \Delta P = ₹\,20$$

$$e_S = \frac{\Delta Q}{\Delta P} \cdot \frac{P}{Q}$$

$$1.25 = \frac{\Delta Q}{20} \cdot \frac{10}{4}$$

$\Rightarrow \Delta Q = 1.25 \times 8 = 10$ units

The new quantity supplied will be:

$$Q_1 = \Delta Q + Q = 10 + 4 = 14 \text{ units}$$

❑❑

UNIT–4

Forms of Market and Price Determination Under Perfect Competition with Simple Applications

This Unit Contains

10. Forms of Market
11. Determination of Market Equilibrium and Effects of Shifts in Demand and Supply Curves
12. Simple Applications of Demand and Supply

10 Forms of Market

Chapter Scheme

10.1 Market—The Concept
10.2 Types of Different Market Structures
10.3 Perfect Competition
- 10.3.1 Meaning of Perfect Competition
- 10.3.2 Features of Perfect Competition and their Implications
- 10.3.3 Comparison Between Pure Competition and Perfect Competition

10.4 Monopoly
- 10.4.1 Meaning of Monopoly
- 10.4.2 Features of Monopoly

10.5 Perfect Competition *vs.* Monopoly
10.6 Monopolistic Competition
- 10.6.1 Meaning of Monopolistic Competition
- 10.6.2 Features of Monopolistic Competition

10.7 Monopolistic Competition *vs.* Monopoly
10.8 Oligopoly
- 10.8.1 Meaning and Types of Oligopoly
- 10.8.2 Features of Oligopoly

10.9 Comparison of the Four Market Forms
- Points to Remember
- Test Your Knowledge
- Answers to MCQs

10.1 MARKET—THE CONCEPT

'Market' is a term which is commonly used for a particular place or locality where goods are bought and sold. In economics, market is more than a geographical area or a 'mandi' where goods are bought and sold. **Market is defined as a complex set of activities by which potential buyers and potential sellers are brought in close contact for the purchase and sale of a commodity.** According to Prof. Samuelson, "A market is a mechanism by which buyers and sellers interact to determine the price and quantity of a good or service." A market can be regional, national or an international market. A market must have the following features:

1. **Commodity**, *i.e.*, there must be a commodity which is being demanded and sold.
2. **Buyers and Sellers**, *i.e.*, there must be buyers and sellers of the commodity.
3. **Communication**, *i.e.*, there must be communication between buyers and sellers.
4. **Place or Area**, *i.e.*, there must be a place or area where buyers and sellers could interact with each other.

10.2 TYPES OF DIFFERENT MARKET STRUCTURES

Four main types of market structures are as follows:

1. Perfect Competition
2. Monopoly
3. Monopolistic Competition
4. Oligopoly.

There are many criteria of classifying the market on behalf of the number of sellers, similarity of products, availability of information, mobility of firms, the inputs engaged in the firm, etc. Whatever the criteria the end result is reflected in one thing: **how much influence an individual seller, on his own, is able to exercise on the market.** Lower the influence more the competitive nature of the market it indicates.

10.3 PERFECT COMPETITION

10.3.1 Meaning of Perfect Competition

Perfect competition is a market structure characterised by complete absence of rivalry among individual firms. **Perfect competition is defined as a market structure in which an individual firm cannot influence the prevailing market price of the product on its own.** A good *example* of perfect competition is the agriculture market. Otherwise, it is an ideal situation which rarely exists in the real world.

10.3.2 Features of Perfect Competition and their Implication

There are following features of perfect competition:

1.

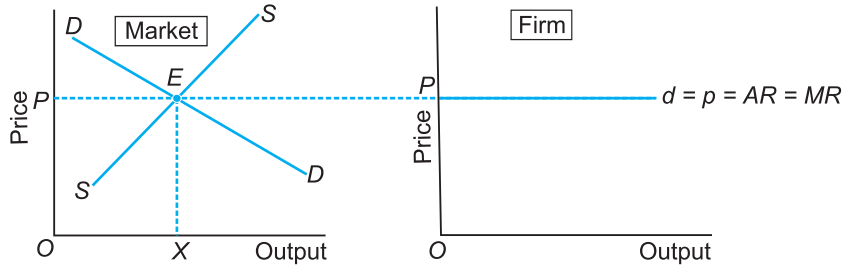

Fig. 10.1 Infinitely Elastic Demand Curve Under Perfect Competition

A Large Number of Buyers and Sellers. There are so many buyers and sellers that no individual buyer or seller can influence the price of the commodity in the market. Any change in the output supplied by a single firm will not affect the total output of the industry. To an individual producer the price of the commodity is given. He can sell whatever output he produces at the given price, *i.e.,* an individual seller is a **price-taker.** Similarly, no individual buyer can influence the price of the commodity by his decision to vary the amount that he would like to buy, *i.e.,* price of the commodity is given to the buyer. He is a *price-taker* having no bargaining power in the market.

In Fig. 10.1, the demand curve facing a firm is derived from the market equilibrium. In a perfectly competitive market, price of the commodity is determined by the

intersection of the market demand and supply curves of the commodity. This occurs at point *E* where *DD* = *SS*.

Implication. The perfectly competitive firm is then a 'price-taker' and can sell any amount of the commodity at the established price. *d* is then the demand curve facing a firm. It is infinitely elastic and given by a horizontal line. *d* is also the price line or *AR* curve. Since *AR* is constant, *MR* curve coincides with *AR* curve. That is, ***d* = *P* = *AR* = *MR*.** Therefore, *AR* curve is also the *MR* curve of the firm.

2. **Homogeneous Product.** Firms in the market produce a homogeneous product. **Homogeneity of a product implies that one unit of the product is a perfect substitute for another.**

   Implication. Since the products are *identical*, buyers are indifferent between suppliers. *For example,* if *A*'s bread is identical to *B*'s bread, then it is immaterial for the consumer whether he buys the bread from *A* or from *B*. Homogeneous product ensures uniform price for the product of all the firms in the industry.

3. **Free Entry or Exit of Firms.** The industry is characterised by freedom of entry and exit of firms. In a perfectly competitive market, there are no barriers to entry or exit of firms. Entry or exit may take time, but **firms have freedom of movement in and out of an industry.** Since resources are assumed to be mobile, entry or exit is relatively costless.

   Implication. The implication of this assumption is that given sufficient time, all firms in the industry will be earning just normal profit. In microeconomics, normal profit is treated as opportunity cost, and therefore, counted in calculation of total cost. Since **profit equals total revenue minus total cost, normal profit means zero economic profit.** Why? Let us explain.

   Suppose the existing firms are earning above normal profits, *i.e.,* positive economic profits. Attracted by the positive profits, the new firms enter the industry. The industry's output, *i.e.,* market supply goes up. The price comes down. New firms continue to enter till economic profits are reduced to zero.

   Now suppose the existing firms are incurring losses. The firms start leaving the industry. The industry's output starts falling and price starts going up. All this continues till losses are wiped out. The remaining firms in the industry once again earn just the normal profits.

   Only zero economic profit in the long-run is the basic outcome of a perfectly competitive market.

4. **Perfect Knowledge.** Firms have all the knowledge about the product market and the factor market. Buyers also have perfect knowledge about the product market.

   Implication. The implication of perfect knowledge about the **product market** is that any attempt by any firm to charge a price higher than the prevailing uniform price will fail. The buyers will not pay higher price because they have perfect knowledge. There is no ignorance about factors operating in the market. The sellers will not charge a

higher price. The buyers will not pay a higher price. Thus, uniform price will prevail in the market.

As regards the knowledge about the **input markets**, the implicit assumption is that each firm has an equal access to the technology and the inputs used in the technology. No firm has any cost advantage. Cost structure of each firm is the same. All firms have a uniform cost structure.

Since there is uniform price and uniform cost in case of all firms, and since profit equals cost minus price, all the firms earn uniform profits.

5. **Perfect Mobility of Factors of Production.** The factors of production can move easily from one firm to another. Workers can move between jobs and between places.

   Implication. It's implication is that skills can be learnt easily.

6. **Absence of Transportation Cost.** All goods are produced locally. Transportation costs are zero.

10.3.3 Comparison Between Pure Competition and Perfect Competition

Pure competition is a market situation in which there are a very large number of buyers and sellers, products are homogeneous and there is free entry and exit of firms in the market. Perfect competition is a market situation in which:

(*i*) There are a very large number of buyers and sellers (*ii*) Products are homogeneous (*iii*) Free entry and exit of firms in the market (*iv*) Perfect knowledge (*v*) Perfect mobility (*vi*) Absence of transportation cost. It is a broader concept than pure competition. Pure competition is a part of perfect competition.

10.4 MONOPOLY

10.4.1 Meaning of Monopoly

'Mono' means 'one' and 'poly' means 'seller'. Monopoly is a market structure in which there is a single firm producing all the output. *Example:* Government has the monopoly in providing water supply, railways, etc.

10.4.2 Features of Monopoly

The major characteristics of monopoly market structure are:

(*a*) **A Single Firm.** The monopolist is the only producer of the good. It is because of some natural conditions or legal restrictions like copyrights, patent law, sole dealership, state monopoly etc. As a result, monopolist has full control over supply of the commodity. That is why a monopolist is called price maker.

(*b*) **No Close Substitutes.** There are no close substitutes for the commodity. The product sold by monopolist has no close substitute. It may be possible that some substitutes are available but these substitutes are too costly and inconvenient to use. Such substitutes which are easily and quickly used in place of given product are not available in the market. Since a monopolist has no close substitute product, it does not face any competition.

(*c*) **Price Maker with Constraint.** The monopolist produces all the output in a particular market. The monopolist is a **'price-maker'.** It does not mean that monopolist can fix both price and the quantity demanded. If he fixes a high price, less commodity will be demanded.

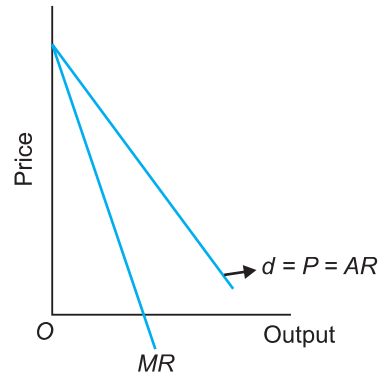

Fig. 10.2 Inelastic Demand Curve Under Monopoly

Implication. The result is a downward sloping **demand curve** as shown in Fig. 10.2. The demand curve is a constraint facing a monopoly firm. Demand curve is also the price line and the *AR* curve. Since *AR* is downward sloping, ***MR* lies below *AR* curve and is twice as steep as the *AR* curve.**

(*d*) **Barriers to Entry.** There are significant barriers to entry. That is, entry is blockaded. This barrier may be economic, institutional or artificial in nature. As a result, a monopoly firm earns abnormal profit in the long run.

(*e*) **Price Discrimination.** It is one of the most important feature of monopoly. When a monopoly firm charges different prices from different customers for the same product it is called price discrimination. It's aim is profit maximisation.

10.5 PERFECT COMPETITION *VS.* MONOPOLY

Perfect competition and monopoly are extreme situations. Some important points of comparison between the two market forms are:

(*a*) **Comparison of Assumptions.** A glance at the assumptions of the two forms of market organisation reveals that monopoly is a direct opposite of perfect competition.

Perfect Competition	Monopoly
1. Large number of buyers and sellers	1. One seller
2. Products are homogeneous	2. No close substitutes
3. Free entry and exit	3. Barriers to entry

(*b*) **Profit Comparison.** In perfect competition, there are no supernormal profits in the long-run but in monopoly supernormal profits are generally earned in the long-run. Thus, profits are higher under monopoly than in perfect competition.

(*c*) **Allocation of Resources.** Under perfect competition, there is optimal allocation of resources as $P = MC$. But since $P > MC$ under monopoly, allocation of the available

resources in the economy is inoptimal, *i.e.,* the monopoly element does not allow production to expand to the socially desired level. Thus, there is loss of social welfare under monopoly.

10.6 MONOPOLISTIC COMPETITION

10.6.1 Meaning of Monopolistic Competition

Monopolistic Competition is defined as a market structure in which there are many firms selling closely related but unidentical commodities. *Examples:* detergents, automobiles, textiles, soft drinks, T.V. sets, etc.

10.6.2 Features of Monopolistic Competition

The major features of monopolistic competition are:

(*a*) **Large Number of Buyers and Sellers.** There are a large number of buyers and sellers of the commodity but not so large as in perfect competition. Each firm is supplying a small percentage of total market supply of the product. As a result, a firm is in a position to influence price of the product marginally on its own due to its brand value but not because of big influence. Similarly no individual buyer can influence the price of the product.

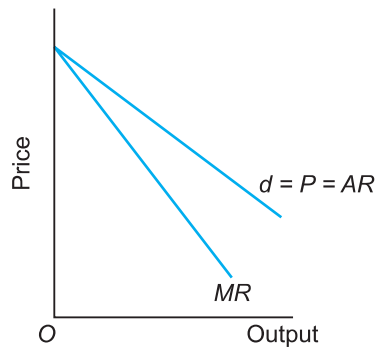

Fig. 10.3 Elastic Demand Curve under Monopolistic Competition

(*b*) **Product Differentiation.** The products of the sellers are differentiated but are close substitutes of one another. Product differentiation can be real or artificial. Its effect is that *sellers can differentiate their products*. This gives the seller some degree of price-making power, which he can exploit. But there are many close substitutes for each product and thus, a monopolistic firm faces an **elastic** demand curve as shown in Fig. 10.3. The demand curve is the price line or the *AR* curve. The *MR* curve lies below the *AR* curve.

(*c*) **Free Entry or Exit of Firms.** Firms can freely move in and out of a 'group'. In monopolistic competition, the concept of industry is undefined as products are differentiated. Instead of industry, the word **'group'** should be used.

(*d*) **Imperfect Knowledge.** Buyers and sellers do not have perfect or complete knowledge of market conditions. Buyer's preferences are guided by advertising and other selling activities undertaken by the sellers.

(*e*) **Selling Cost.** A firm under monopolistic competition incurs **selling cost which is the cost of promoting the demand for its product.** *Examples* of selling costs are advertisements, window displays, salesmen's salaries, etc. It plays a major role to

influence the demand for a good. The purpose of huge selling cost, is to boost the sale of the product. The advertisements either from print media or electronic media merely persuade consumers to buy a particular brand of a product. Therefore, its aim is to lure away customers from other brands of the product.

(*f*) **High Transportation Cost.** Cost of transporting the commodity from one place to another is very high under monopolistic competition.

10.7 MONOPOLISTIC COMPETITION *VS.* MONOPOLY

(*a*) Comparison of Assumptions

Monopoly	Monopolistic Competition
1. Single seller	1. Large number of buyers and sellers
2. No close substitutes	2. Differentiated products
3. Barriers to entry	3. Free entry and exit
4. Selling cost is zero	4. Heavy selling cost are incurred

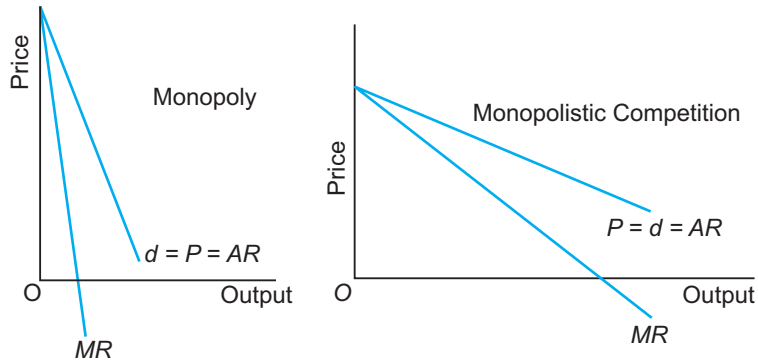

Fig. 10.4 Comparison of Demand Curve

(*b*) **Demand Curve.** The demand curve facing a monopolist is inelastic because there are no close substitutes available but the demand curve facing a monopolistically competitive firm is elastic as many close substitutes are available (Fig. 10.4).

Under monopoly, since *AR* is falling steeply, the *MR* curve is far below the *AR* curve. Under monopolistic competition, since the *AR* curve is less steep, the vertical distance between *AR* and *MR* curves is smaller.

10.8 OLIGOPOLY

10.8.1 Meaning and Types of Oligopoly

Oligopoly is a market situation in which an industry has only a few firms (or few large firms producing most of its output) mutually dependent for taking decisions about price and output. Oligopolistic industries can be classified into various ways. Some are following:

1. Perfect or Imperfect Oligopoly

If in an oligopoly market, the firms produce homogeneous products, it is called perfect oligopoly. If the firms produce differentiated products, it is called imperfect oligopoly.

2. Non-collusive or Collusive Oligopoly

If in an oligopoly market, the firms compete with each other, it is called a non-collusive, or non-cooperative oligopoly. If the firms cooperate with each other in determining price or output or both, it is called collusive oligopoly, or cooperative oligopoly.

3. Duopoly

When there are only two firms producing a product, it is called duopoly. It is a special case of oligopoly.

10.8.2 Features of Oligopoly

The major features of oligopoly are:

(*a*) **Few Dominant Firms.** Oligopolists are often large firms, each producing a significant portion of total market output. There are only a few rival firms. Each big firm has contributed a large proportion into total market supply of the product. Therefore, it can influence the price of the product by its own action and that he can provoke rival firms to react.

(*b*) **Mutual Interdependence.** Since the market is dominated by a few firms, the price and output decisions of one firm affects the profitability of the remaining firms in the market. Mutual interdependence is an incentive to develop alternatives to price competition in pursuit of economic profit. Each firm carefully considers and watches how its actions will affect its rivals and how its rivals are likely to react. This makes firms mutually interdependent on each other.

(*c*) **Barriers to Entry.** Barriers to entry limits the threat of competition and facilitates the ability of firms to earn long-run economic profits.

(*d*) **Homogeneous or Differentiated Products.** The output of an oligopolistic market may be either homogeneous or differentiated.

(*e*) **Demand Curve.** In an oligopoly, due to high degree of interdependency amongst oligopolistic firms, that we cannot define the demand curve faced by an oligopolist. Hence, the solution is indeterminate.

(*f*) **Price Rigidity.** In oligopolistic firms, prices are administered. Rival firm takes time to react to the changed price, due to which the price remains rigid in this market.

(*g*) **Non-price competition.** Firms try to avoid price competition for the fear of price war. They use other methods like advertising, better services to customers, etc. to compete with each other.

10.9 COMPARISON OF THE FOUR MARKET FORMS

Table 10.1 **Difference between Perfect Competition, Monopolistic Competition, Monopoly and Oligopoly**

	Reference	Perfect Competition	Monopolistic Competition	Monopoly	Oligopoly
1.	Number of Sellers	Large	Large	One seller	Few sellers
2.	Nature of Product	Homogeneous	Product differentiation	Homogeneous or differentiated	Homogeneous or differentiated
3.	Entry/Exit of Firms	Free entry/exit	Free entry/exit	Restricted entry/ exit	Restricted entry/ exit
4.	Firm's Demand Curve	Perfectly elastic	Elastic	Inelastic	Undefined
5.	Slope of Firm's Demand Curve	Horizontal straight line ($AR = MR$)	Slopes downward with high elasticity ($AR > MR$)	Slopes downward with low elasticity ($AR > MR$)	Depends upon the model
6.	Selling Costs	Not required	Very significant	Not required	Very significant
7.	Degree of Price Control	No control over price or price taker	Limited control over price	Full control over price or price maker	Depends upon the model

Points to Remember

Market—The Concept

A market is a complex set of activities by which potential buyers and sellers interact to determine the price and quantity of a good or service.

Types of Market Structures

There are three types of market structures: Perfect competition, monopoly and monopolistic competition.

Perfect Competition

1. It is a market structure in which there are a large number of buyers and sellers selling homogeneous products.
2. Its features are:

   Perfect Competition = Pure Competition + Perfect Market Pure competition means:

   (*i*) Large number of buyers and sellers

   (*ii*) Homogeneous product

   (*iii*) Free entry and exit of firms.

   Perfect market means:

   (*i*) Perfect Knowledge

   (*ii*) Perfect mobility of factors of production

   (*iii*) Zero transportation cost

   (*iv*) Zero selling cost.
3. The demand curve facing the firm is perfectly elastic given by a horizontal line at the established market price.

Monopoly

1. It is a market structure in which there is only one firm producing the output.
2. Its features are:

   (*a*) A single firm

   (*b*) No close substitutes

   (*c*) Barriers to entry

   (*d*) Perfect knowledge.
3. The demand curve facing the firm is downward sloping and inelastic because the seller is a price-maker. *TR* curve is inverted U-shaped. *MR* curve starts from the same point as the *AR* curve but falls at twice the rate.

Perfect Competition vs Monopoly

The two market situations can be compared on the basis of (*a*) Assumptions, (*b*) Profit (*c*) Allocation of resources (*d*) Supply curve, and (*e*) Price and output.

Monopolistic Competition

1. Monopolistic Competition is a market structure in which there are many firms selling closely related but unidentical commodities.
2. Its features are:

(*a*) Large number of buyers and sellers in the 'group'
(*b*) The products are differentiated but are close substitutes
(*c*) Free entry and exit
(*d*) Imperfect knowledge
(*e*) Selling cost
(*f*) High transportation cost.

3. Since the product is somewhat differentiated, the demand curve is downward sloping but its price elasticity is high because competition from close substitutes exist.

Monopolistic Competition vs. Monopoly

The two market forms can be compared on the basis of (*a*) Assumptions, (*b*) Demand curve, (*c*) Profit, (*d*) Equilibrium conditions, (*e*) Selling cost.

Oligopoly

1. It is a market structure in which there are few sellers of the commodity.

2. Its features are:

(*a*) Few dominant firms
(*b*) Mutual interdependence
(*c*) Barriers to entry
(*d*) Price rigidity
(*e*) Non-price competition.

Test Your Knowledge

Very Short Answer Type Questions and MCQs *(1 Mark)*

1. What is a perfect market? What are its conditions?

2. Under which market form, a firm is a price-taker? (*Foreign 2010*)

3. Define monopoly. (*AI,Foreign 2010*)

4. How many firms are there in a monopoly market?

5. In which market form is there product differentiation?

6. In which market form there are restrictions on the entry of new firms?

7. Draw the demand curve of a firm under monopoly.

8. State one characteristic of a perfectly competitive market.

9. Define perfect competition. Give an example.

10. Define monopolistic competition. Give an example.

11. Name the characteristic which makes monopolistic competition different from perfect competition. (*Delhi 2010*)

12. State one feature of oligopoly. (*Delhi 2010*)
13. In which market form demand curve of a firm is perfectly elastic? (*Delhi 2010*)
14. In which market form can a firm not influence the price of the product? (*AI 2010*)
15. What can you say about the number of buyers and sellers under monopolistic competition? (*AI 2010*)
16. In which market form is a firm a price taker? (*Foreign 2010*; *AI 2013*)
17. When is a firm called 'price-taker'? (*Delhi 2011*)
18. When is a firm called 'price-maker'? (*AI 2011*)
19. What is a price taker firm? (*Delhi 2012*)
20. What is a price-maker firm? (*AI 2012*)
21. Define oligopoly. (*Foreign 2012*)
22. Under which market form a firm's marginal revenue is always equal to price? (*Delhi 2013*)
23. What is perfect oligopoly? (*Delhi 2014*)
24. What is imperfect oligopoly? (*AI 2014*)
25. What is meant by collusive oligopoly? (*Foreign 2014*)
26. State any one feature of oligopoly. (*Delhi 2017*)
27. State any one feature of monopolistic competition. (*AI 2017*)

Multiple Choice Questions

1. Entry is restricted under:
(*a*) Perfect competition (*b*) Monopoly
(*c*) Monopolistic competition (*d*) All of the above

2. Demand curve is perfectly elastic under:
(*a*) Perfect competition (*b*) Monopoly
(*c*) Monopolistic competition (*d*) All of the above

3. Demand curve is elastic under:
(*a*) Perfect competition (*b*) Monopoly
(*c*) Monopolistic competition (*d*) All of the above

4. Demand curve is inelastic under:
(*a*) Perfect competition (*b*) Monopoly
(*c*) Monopolistic competition (*d*) All of the above

5. Differentiated but close substitutes exist under:
(*a*) Perfect competition (*b*) Monopoly
(*c*) Monopolistic competition (*d*) All of the above

6. Selling cost is insignificant under:
(*a*) Perfect competition (*b*) Monopoly
(*c*) Monopolistic competition (*d*) All of the above

7. Few firms exist under:
(*a*) Perfect competition (*b*) Oligopoly
(*c*) Monopolistic competition (*d*) Both perfect and monopolistic competition

8. In which market structure, price and output solution is indeterminate?
(*a*) Oligopoly (*b*) Monopolistic competition
(*c*) Perfect competition (*d*) Monopoly

9. Homogenous product means products are:
(*a*) Similar (*b*) Close substitutes
(*c*) Quite alike (*d*) None of the above

10. Monopoly means:
(*a*) Single firm (*b*) No close substitutes
(*c*) Barriers to entry (*d*) All of the above

11. 'Homogenous products' is a characteristic of: (*Delhi 2016*)
(*a*) Perfect competition only (*b*) Perfect oligopoly only
(*c*) Both (*a*) and (*b*) (*d*) None of the above

12. There is inverse relation between price and demand for the product of a firm under: (*Delhi 2016*)
(*a*) Monopoly only (*b*) Monopolistic competition only
(*c*) Both under monopoly and monopolistic competition
(*d*) Perfect competition only

13. A firm is able to sell any quantity of a good at a given price. The firm's marginal revenue will be: (*AI 2016*)
(*a*) Greater than Average Revenue (*b*) Less than Average Revenue
(*c*) Equal to Average Revenue (*d*) Zero

14. Differentiated products is a characteristic of: (*AI 2016*)
(*a*) Monopolistic competition only
(*b*) Oligopoly only
(*c*) Both monopolistic competition and oligopoly
(*d*) Monopoly

15. Demand curve of a firm is perfectly elastic under: (*AI 2016*)
(*a*) Perfect competition (*b*) Monopoly
(*c*) Monopolistic competition (*d*) Oligopoly

16. Marginal revenue of a firm is constant throughout under: (*Foreign 2016*)
(*a*) Perfect competition (*b*) Monopolistic competition
(*c*) Oligopoly (*d*) All the above

17. A seller cannot influence the market price under (*AI 2017*)

(*a*) Perfect Competition (*b*) Monopoly

(*c*) Monopolistic competition (*d*) All of the above

18. There are only a few sellers under (*Foreign 2017*)

(*a*) Perfect Competition (*b*) Monopolistic competition

(*c*) Monopoly (*d*) Oligopoly

Short Answer Type Questions (*3/4 Marks*)

1. What is patent life?

2. State two or three features of perfect competition.

3. Explain the implications of 'freedom of entry and exit of firms' under perfect competition. (*Delhi 2010*)

4. Why is the number of firms small in an oligopoly market? Explain. (*AI 2010*)

5. Explain how firms are interdependent in an oligopoly market. (*Foreign 2010*)

6. Explain the implications of the feature 'freedom of entry and exit to firms' under perfect competition. (*Foreign 2011*)

7. Explain the implication of 'perfect knowledge about market' under perfect competition. (*Delhi 2011*)

8. Explain the implication of the feature 'large number of buyers' in a perfectly competitive market. (*AI 2011*)

9. Explain the implication of large number of buyers in a perfectly competitive market. (*Delhi 2012*)

10. Explain the implications of large number of sellers in a perfectly competitive market. (*AI 2012*)

11. Explain the implications of 'homogeneous products' in a perfectly competitive market.

or

Explain the implications of 'differentiated products' in monopolistic competition. (*Foreign 2012*)

12. Distinguish between behaviour of average revenue of a firm under monopolistic competition and perfect competition. Use diagram. (*AI 2012*)

13. Explain "large number of buyers and sellers" feature of a perfectly competitive market. (*Delhi 2013*)

14. Explain any two features of monopoly market. (*Delhi 2013*)

15. Explain "freedom of entry and exit to firms in industry" feature of monopolistic competition. (*Delhi 2013*)

16. Why can a firm not earn abnormal profits under perfect competition in the long run? Explain. (*AI 2013*)

17. Giving reasons, state whether the following statement is true or false : (*Delhi 2013*)
A monopolist can sell any quantity he likes at a price.

18. Why are the firms said to be interdependent in an oligopoly market? Explain. (*Delhi 2014*)

19. Why is the number of firms small in oligopoly? Explain. (*AI 2014*)

20. There are large number of buyers in a perfectly competitive market. Explain the significance of this feature. (*Delhi 2015*)

21. There are no barriers in the way of firms leaving or joining industry in a perfectly competitive market. Explain the significance of this feature. (*Foreign 2015*)

22. Explain "perfect knowledge about the markets" feature of perfect competition. (*AI 2017*)

23. Explain the 'free entry and exit of firms' feature of monopolistic competition. (*Delhi 2017*)

24. Explain the implications of the "freedom of entry and exit" feature of perfect competition. (*Foreign 2017*)

Long Answer Type Questions *(6 Marks)*

1. Distinguish between collusive and non-collusive oligopoly. Explain how the oligopoly firms are interdependent in taking price and output decisions. (*Delhi 2011*)

2. Distinguish between 'non-collusive' and 'collusive' oligopoly. Explain the following features of oligopoly:
(*i*) Few firms (*ii*) Non-price competition (*AI 2011*)

3. Distinguish between 'cooperative' and 'non-cooperative' oligopoly. Explain the following features of oligopoly:
(*i*) Barriers to the entry of firms
(*ii*) Non-price competition (*Foreign 2011*)

4. Giving reasons, state whether the following statements are true or false. (*Delhi 2012*)
(*i*) A monopolist can fix both, the price of his product and the quantity to be sold at that price.
(*ii*) Under monopolistic competition, a firm faces a perfectly elastic demand curve.

5. Give the meaning of 'collusive' oligopoly. Explain any two features of oligopoly. (*Foreign 2013*)

6. Explain the implications of the following in a perfectly competitive market:
(*a*) Large number of buyers
(*b*) Freedom of entry and exit to firms (*Delhi 2016*)

or

Explain the implications of the following in an oligopoly market:
(*a*) Inter-dependence between firms
(*b*) Non-price competition (*Delhi 2016*)

7. Explain the implications of the following in an oligopoly market:

(*a*) Barriers to entry of new firms

(*b*) A few or a few big sellers (*AI 2015, 2016*)

8. Distinguish between perfect oligopoly and imperfect oligopoly. Also explain the "interdependence between the firms" feature of oligopoly. (*AI 2017*)

Answers

Multiple Choice Questions

1. (*b*)	**2.** (*a*)	**3.** (*c*)	**4.** (*b*)	**5.** (*c*)	**6.** (*b*)	**7.** (*b*)	**8.** (*a*)
9. (*d*)	**10.** (*d*)	**11.** (*c*)	**12.** (*c*)	**13.** (*c*)	**14.** (*c*)	**15.** (*a*)	**16.** (*a*)
17. (*a*)	**18.** (*d*)						

❑❑

Determination of Market Equilibrium and Effects of Shifts in Demand and Supply Curves

11

Chapter Scheme

11.1 Determination of Market Equilibrium

11.1.1 Meaning of Equilibrium

11.1.2 Market Equilibrium: Fixed Number of Firms

11.2 Effects of Changes in Demand and Supply on Equilibrium Price

11.2.1 Changes in Demand

11.2.2 Changes in Supply

11.2.3 Simultaneous Changes in both Demand and Supply

- **Points to Remember**
- **Test your Knowledge**
- **Answers to MCQs**

11.1 DETERMINATION OF MARKET EQUILIBRIUM

11.1.1 Meaning of Equilibrium

In economics, the term equilibrium means the state in which there is no tendency on the part of consumers and producers to change. The two factors determining equilibrium price are demand and supply.

Equilibrium Price

Equilibrium price is the price at which the sellers of a good are willing to sell the same quantity which buyers of that good are willing to buy.

Thus, **equilibrium price is the price at which demand and supply are equal to each other.** At this price, there is no incentive to change.

11.1.2 Market Equilibrium: Fixed Number of Firms

In the short-run, there are fixed number of firms under perfect competition. Equilibrium price is determined by the equality between demand and supply. At this price,

Quantity demanded = Quantity supplied

The process of determination of equilibrium price has to be studied under three headings:

(*a*) Demand

(*b*) Supply

(*c*) Equilibrium between demand and supply.

(*a*) **Demand.** A commodity is demanded because it has utility and satisfies human want. The law of demand states that there is an inverse relationship between price and quantity demanded of a commodity. If price of a commodity falls, its demand increases and vice versa. This is consumer's rational behaviour. The aim of consumer is to *maximise satisfaction. The maximum price a consumer is willing to pay for a commodity to maximise satisfaction is equal to marginal utility of the commodity.*

(*b*) **Supply.** The law of supply states that there is a direct relationship between price and quantity supplied of a commodity. More the price, more will be the supply and vice versa. This is producer's rational behaviour. *The aim of producer is to maximise profit or minimise cost. Minimum price acceptable to the producer to maximise profit is equal to marginal cost of production.*

(*c*) **Equilibrium between Demand and Supply.** The forces of demand and supply determine the price of a commodity. Equilibrium price will be determined where quantity demanded is equal to quantity supplied. This is called *market price*. This price has a tendency to persist. If at a price the market demand is not equal to market supply there will be either excess demand or excess supply and the price will have tendency to change until it settles once again at a point where market demand equals market supply. A demand and supply schedule and curve will show the determination of equilibrium price.

Table 11.1 **Market Demand-Supply Schedules**

Price ₹	Market Demand (Units)	Market Supply (units)	Equilibrium
8	1000	5000	Excess Supply
7	2000	4000	Excess Supply
6	3000	3000	Market Equilibrium
5	4000	2000	Excess Demand
4	5000	1000	Excess Demand

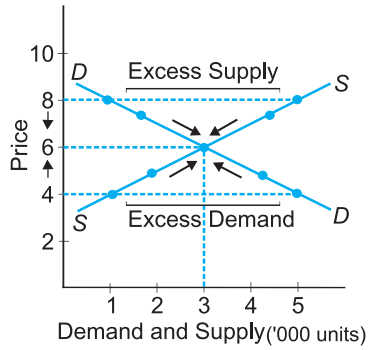

Fig. 11.1 Market Equilibrium

In Table 11.1, demand and supply of the commodity at different prices are shown. The equilibrium price is fixed at ₹ 6 where the quantity demanded and the quantity supplied are equal, *i.e.*, equal to 3000 units.

In Fig. 11.1, quantity demanded and supplied are measured on the *x*-axis and price on the *y*-axis. *DD* is the downward sloping demand curve and *SS* is the upward sloping supply curve. Both these curves intersect each other at point *E* which is the equilibrium point and it implies that at price of ₹ 6, demand is for 3000 units and supply is also of 3000 units. Thus, equilibrium price is ₹ 6. If price is ₹ 4, there will be an **excess demand** of 4000 units. **There will be competition among buyers. It will push up the price. Rise in price will result in fall in market demand and rise in**

market supply. This reduces the excess demand. The changes continue till price settles at equilibrium level.

If price is ₹ 7, there will be an excess supply of 2000 units. There will be competition among sellers. This will reduce the price. Fall in price will result in rise in demand and fall in supply. These changes continue till price settles at equilibrium price. Thus, market equilibrium is a situation of zero excess demand and zero excess supply.

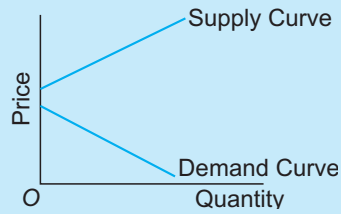

A **non-viable industry** is one which will not produce the product in an economy. It may be because cost of the product is too high and the consumers are not willing to pay a price that will cover the cost. *Example*, commercial aircrafts is a non-viable industry in India. In this case demand and supply curve will not intersect. It is shown in Fig.

A Non-viable Industry

11.2 EFFECTS OF CHANGES IN DEMAND AND SUPPLY ON EQUILIBRIUM PRICE

Equilibrium price is derived by that point where quantity demanded is equal to quantity supplied. Therefore, if either demand changes or supply changes or both change, equilibrium price and output will change. The effects of changes in demand and supply on equilibrium price and output can be studied under the following situations:

11.2.1 Changes in Demand

Changes in demand take place due to: **(1) Changes in price of related goods, (2) Change in income of the consumers, (3) Change in tastes and (4) Change in market size.** When demand changes, demand curve *shifts*. Due to changes or shifts in the demand curve, supply curve remaining the same, there is a change in the equilibrium price and output. Demand may (*a*) Increase, or (*b*) Decrease.

1.

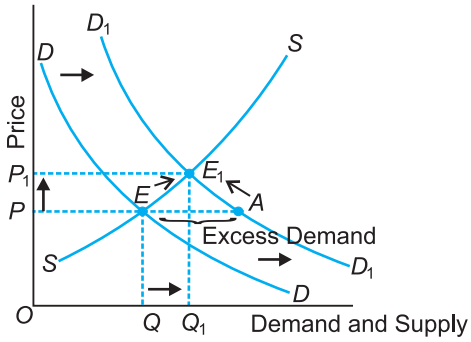

Fig. 11.2 Increase in Demand

Increase in Demand. When demand of a commodity increases, while supply remains constant, **equilibrium price will increase.** At the same time, quantity sold and purchased will also increase. This is shown in Fig. 11.2. In the original situations, the *DD* and *SS* curves intersect at point *E* to give equilibrium price as *OP* and output as *OQ*.

Chain Effects of Excess Demand: Keeping supply constant, if the demand increases, the demand curve shifts from *DD* to D_1D_1. **This creates an excess demand of EA units at the given price, OP.**

Chain effect of Excess Demand takes place

↓

Due to excess demand, there will be competition among consumers, leading to rise in price

↓

As price rises, demand contracts (falls) along AE_1 and supply expands (rises) along EE_1. It is shown by arrows

↓

Change continues till new equilibrium is established at point E_1

Result: The equilibrium price goes up from *OP* to OP_1 and output from *OQ* to OQ_1. Therefore, *when demand curve shifts upwards or rightwards, equilibrium price and output increases.*

2.

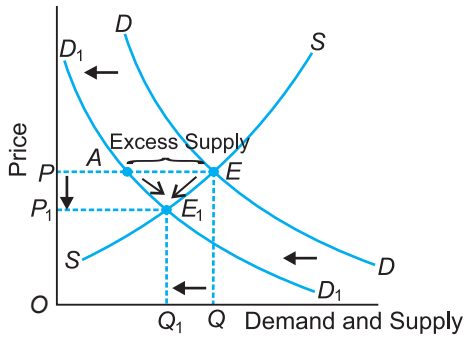

Fig. 11.3 Decrease in Demand

Decrease in Demand. If the demand of a commodity decreases, while supply remains constant, the equilibrium price and output will fall. This is shown in the Fig. 11.3.

In Fig. 11.3, quantity demanded and supplied are shown on the *x*-axis and price of commodity on the *y*-axis. *DD* is the original demand curve. *SS* is the original supply curve. *E* is the equilibrium point. Decrease in demand is given by leftward shift of *DD* curve to D_1D_1. **This creates excess supply of AE units at price *OP*.**

Chain effect of Excess Supply takes place

↓

Due to excess supply or shortage of demand, there will be competition among sellers, leading to fall in price

↓

As price falls, demand expands (rises) along AE_1 and supply contracts (falls) along EE_1. It is shown by arrows

↓

Change continues till new equilibrium is established at point E_1

Result: The equilibrium price falls from *OP* to OP_1 and output falls from *OQ* to OQ_1. Therefore, *when demand curve shifts leftwards, equilibrium price and output falls.*

11.2.2 Changes in Supply

Like demand, supply of a commodity also changes. Changes in supply occur due to:

(1) Change in the cost of production, (2) Change in production technology, (3) Change in excise tax, (4) Change in price of substitute goods and (5) Change in number of firms. Due to changes in supply, supply curve shifts. It may (*a*) Increase, or (*b*) Decrease.

1.

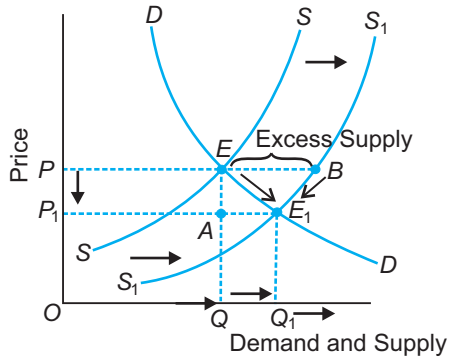

Fig. 11.4 Increase in Supply

Increase in Supply. If the supply of a commodity increases, while demand remains constant, equilibrium price will fall. This is shown in Fig. 11.4. In the figure, quantity demanded and supplied are shown on the *x*-axis and price of commodity on the *y*-axis. *DD* is the original demand curve. *SS* is the original supply curve. *E* is the original equilibrium point. *SS* increases to S_1S_1. **It creates excess supply of *EB* at the given price *OP*.**

Chain effect of Excess Supply takes place

↓

Due to excess supply or shortage of demand, there will be competition among sellers, leading to fall in price

↓

As price falls, demand expands (rises) along AE_1 and supply contracts (falls) along EE_1. It is shown by arrows

↓

Change continues till new equilibrium is established at point E_1

Result: The equilibrium price falls from *OP* to OP_1 and quantity demanded and supplied rises from *OQ* to OQ_1. Thus, *if supply increases, while demand is constant, equilibrium price will decrease and the quantity will increase.*

2.

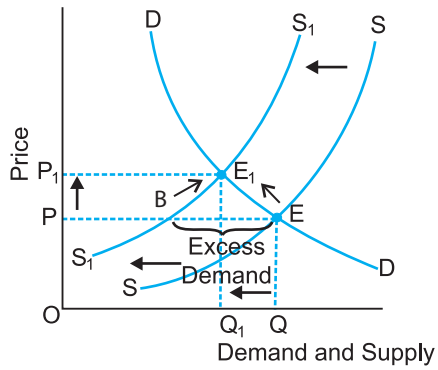

Fig. 11.5 Decrease in Supply

Decrease in Supply. If the supply of a commodity decreases, while demand remains constant, equilibrium price will increase. There will be **excess demand of *EB* units at price *OP*.**

Chain effect of Excess Demand takes place

↓

Due to excess demand, there will be competition among consumers, leading to rise in price

↓

As price rises, demand contracts (falls) along AE_1 and supply expands (rises) along EE_1. It is shown by arrows

↓

Change continues till new equilibrium is established at point E_1

Result: The equilibrium price rises from *OP* to OP_1 and the quantity falls from *OQ* to OQ_1. Thus, *if supply decreases, while demand remains constant, the equilibrium price will rise and output will fall.*

11.2.3 Simultaneous Changes in both Demand and Supply

Simultaneous changes in both demand and supply of a commodity affects the equilibrium price and output. This can be shown in the following seven situations:

1.

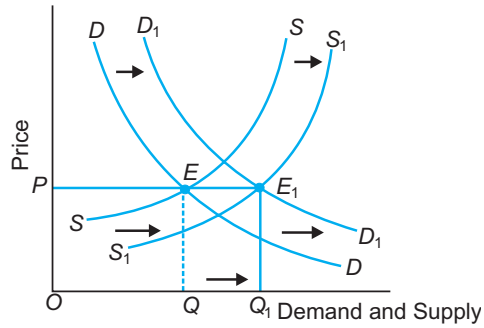

Fig. 11.6 Equal Increase in Both Demand and Supply

If both Demand and Supply Increase in the Same Proportion. When increase in supply is equal to increase in demand, the price will remain the same and the equilibrium output will increase. It is shown in Fig. 11.6.

   In the figure, quantity demanded and supplied are shown on the *x*-axis and price of commodity on the *y*-axis. *DD* is the original demand curve. *SS* is the original supply curve. *E* is the original point of equilibrium. *OP* is the equilibrium price and equilibrium output is *OQ*. Demand increases to D_1D_1, and supply increases to S_1S_1, such that both increases are equal. The new curves intersect each other at point E_1. *It shows that equilibrium price remains the same because increase in demand and supply are in the same proportion. However, equilibrium quantity increases from OQ to* OQ_1.

2.

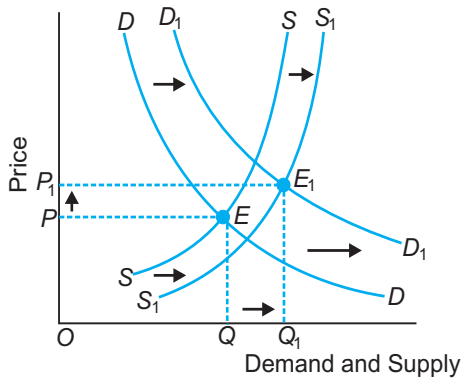

Fig. 11.7 Increase in Demand is More than Increase in Supply

When Increase in Supply is Less than Increase in Demand. If the increase in demand is more than the increase in supply, both equilibrium price and quantity will increase. It is graphically illustrated in Fig. 11.7. In the figure, quantity

demanded and supplied are shown on the x-axis and price of the commodity on the y-axis. The original demand and supply curves, DD and SS, intersect at point E to give OP as the equilibrium price and OQ as the equilibrium quantity. Demand increases to D_1D_1 and supply increases to S_1S_1. The increase in demand is greater than the increase in supply. The new curves intersect each other at point E_1.

It shows that price has increased to OP_1 because increase in demand is more than the increase in supply and quantity demanded and supplied increases to OQ_1.

3.

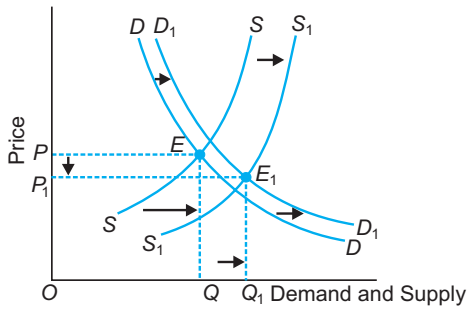

Fig. 11.8 Increase in Supply is More than Increase in Demand

When Increase in Supply is More than Increase in Demand. If the increase in supply is more than the increase in demand, equilibrium price falls and equilibrium quantity goes up. It is shown in Fig. 11.8.

In the figure, quantity demanded and supplied are shown on the x-axis and price of commodity on the y-axis. E is the original equilibrium point given by the intersection of DD and SS curves. Demand increases to D_1D_1 and supply increases to S_1S_1. These new curves intersect each other at point E_1. *It shows that price has decreased to OP_1 because increase in supply is more than increase in demand. The quantity demanded and supplied has increased to OQ_1.*

4.

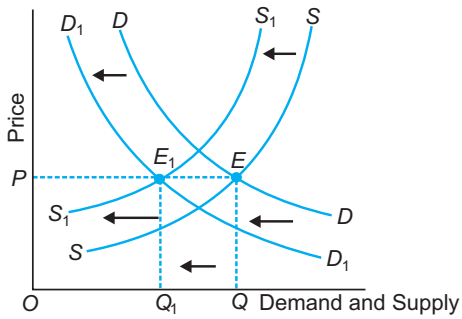

Fig. 11.9 Decrease in Demand is Equal to Decrease in Supply

If both Demand and Supply Decrease in the Same Proportion. When decrease in supply is equal to decrease in demand, equilibrium price will remain the same but equilibrium output will decrease. It is shown in Fig. 11.9. In the figure, quantities of demand and supply are shown on the x-axis and the price of commodity on the y-axis. Point E is the original equilibrium point giving OP as the equilibrium price and OQ as the equilibrium quantity. Demand decreases to D_1D_1. Supply decreases to S_1S_1. The new curves intersect each other at point E_1. *It shows that equilibrium price remains constant because both demand and supply have decreased in the same proportion. However, equilibrium quantity decreases to OQ_1.*

5.

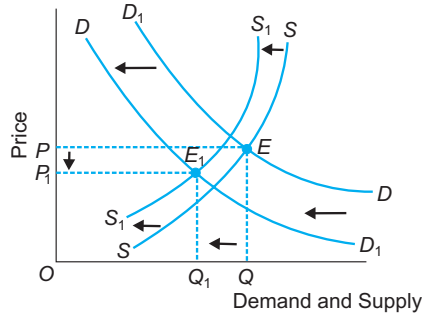

Fig. 11.10 Decrease in Demand is More than Decrease in Supply

When Decrease in Demand is More than the Decrease in Supply. If decrease in demand is more than the decrease in supply, the equilibrium price will fall.

In Fig. 11.10, quantities of demand and supply are shown on the x-axis and price of

commodity on the y-axis. DD is the original demand curve, SS is the original supply curve and E is the equilibrium point. Demand decreases to D_1D_1 and supply decreases to S_1S_1. The new curves intersect each other at point E_1, which is the new equilibrium point. Thus, *the equilibrium price reduces to OP_1 because decrease in demand is more than that of supply. Equilibrium quantity demanded and supplied will decrease to OQ_1.*

6.

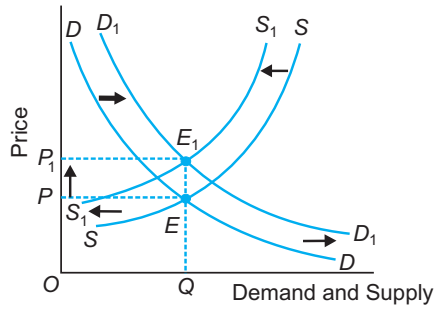

Fig. 11.11 Increase in Demand is Equal to Decrease in Supply

When the Demand Increase is Equal to Supply Decrease. If the demand for a commodity increases and its supply decreases in the same proportion, its equilibrium price will increase sharply. It is graphically illustrated in Fig. 11.11. In the figure, quantities of demand and supply are shown on the x-axis and price of commodity on the y-axis. DD is the original demand curve. SS is the original supply curve. Point E is the original point of equilibrium. Demand increases to D_1D_1 and supply decreases to S_1S_1. New demand and supply curves intersect each other at point E_1. It is the new equilibrium point. The equilibrium prices have risen from OP to OP_1 and equilibrium quantity remains the same at OQ units. Thus, *equilibrium price increases sharply when increase in demand is equal to decrease in supply.*

7.

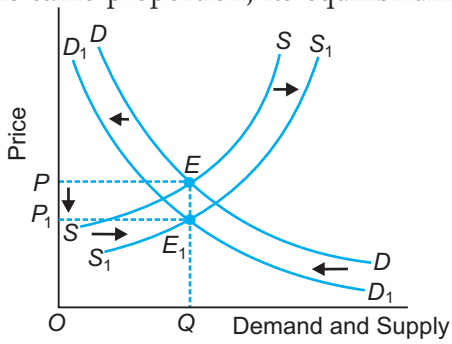

Fig. 11.12 Decrease in Demand is Equal to Increase in Supply

When the Demand Decrease is Equal to Supply Increase. If the demand for a commodity decreases and its supply increases in the same proportion, its equilibrium price will fall sharply. It is graphically illustrated in Fig. 11.12.

In the figure, the original equilibrium price and quantity are OP and OQ as given by the intersection of DD and SS curves at point E. Demand decreases to D_1D_1 and supply increases to S_1S_1. New demand and supply curves intersect each other at point E_1. It is the new point of equilibrium. The equilibrium price falls from OP to OP_1 and equilibrium quantity remains the same at OQ units. Thus, *equilibrium price declines sharply when decrease in demand is equal to increase in supply.*

A summary of these changes in demand and supply on equilibrium price and quantity is given in Table 11.2.

Table 11.2 **Effect of Changes in Demand and Supply on Equilibrium Price and Equilibrium Quantity**

Situations	Effect on Equilibrium Price	Effect on Equilibrium Quantity
1. Changes in Demand (Supply is same)		
(*a*) demand increases	rises	rises
(*b*) demand decreases	falls	falls
2. Changes in Supply (Demand is same)		
(*a*) supply increases	falls	rises
(*b*) supply decreases	rises	falls
3. Simultaneous Changes in both Demand and Supply		
(*a*) Increase in demand = Increase in supply	same	rises
(*b*) Increase in demand > Increase is supply	rises	rises
(*c*) Increase in demand < Increase in supply	falls	rises
(*d*) Decrease in demand = Decrease in supply	same	falls
(*e*) Decrease in demand > Decrease in supply	falls	falls
(*f*) Increase in demand = Decrease in supply	rises	same
(*g*) Decrease in demand = Increase in supply	falls	same

Points to Remember

Determination of Market Equilibrium

1. Equilibrium means 'a state of balance' or 'rest.'
2. In the short-run, number of firms is fixed. Equilibrium price is that price at which demand and supply equal each other.
3. Marshall compared demand and supply with the two blades of a pair of scissors. As both blades are necessary to cut a piece of cloth, similarly both demand and supply curves are needed to determine equilibrium price and quantity of a commodity.
4. From the demand side, consumer is willing to pay maximum price which is equal to the marginal utility of the good. From the supply side, producer is ready to accept minimum price which is equal to marginal cost of production.
5. Equilibrium price is a price between these two extremes. It is determined by the point of intersection of demand and supply curves.

Effects of Changes in Demand and Supply on Equilibrium Price

1. Shifts in demand and supply curves take place due to changes in factors other than the price of the commodity.
2. A change in demand, supply remaining constant, leads to a change in the equilibrium price. If demand increases, both equilibrium price and quantity will rise. If demand decreases, both equilibrium price and quantity will fall.
3. A change in supply, demand remaining constant, leads to a change in the equilibrium price and quantity. If supply increases, price will fall and quantity will rise and vice versa if supply decreases.
4. If both demand and supply change, the new equilibrium price may rise, fall or remain constant. For summary, see Table 11.2.

Test Your Knowledge

Very Short Answer Type Questions *(1 Mark)*

1. When do we say there is excess demand for a commodity in the market?
2. At what price–higher or lower than the equilibrium price, there will be excess demand?
3. When do we say there is excess supply for a commodity in the market?
4. When will an increase in demand imply an increase in price but no change in quantity?
5. When will an increase in demand imply an increase in quantity demanded but no change in price?
6. When will an increase in supply imply an increase in price but no change in quantity?
7. What happens to equilibrium price of a good when the demand for that good increases?
8. At a price of ₹ 10 per unit of a good, demand for the good is 100 units while supply is 200 units. What is likely to be its effect on price of this good?
9. When will an increase in supply imply an increase in quantity but no change in price?
10. What will happen to equilibrium price, when demand is perfectly elastic and supply increases?
11. What is market equilibrium? (*Foreign 2011*)

Multiple Choice Questions

1. At a price above the equilibrium price, there is:
   (*a*) Excess supply (*b*) Excess demand
   (*c*) Ceiling (*d*) Flooring
2. At a price below the equilibrium price, there is:
   (*a*) Excess supply (*b*) Excess demand
   (*c*) Ceiling (*d*) Flooring
3. Equilibrium price and output changes when:
   (*a*) Demand changes (*b*) Supply changes
   (*c*) Both demand and supply changes (*d*) All of the above

4. When demand increases with no change in supply, equilibrium price .....and quantity ..... .

(*a*) Rises, rises (*b*) Rises, falls

(*c*) Falls, falls (*d*) Falls, rises

5. When demand decreases and there is no shift in supply, the equilibrium price ..... and quantity ..... .

(*a*) Rises, rises (*b*) Rises, falls

(*c*) Falls, falls (*d*) Falls, rises

6. When supply increases and there is no change in demand, then equilibrium price ..... and quantity ..... .

(*a*) Falls, rises (*b*) Rises falls

(*c*) Rises rises (*d*) Falls, falls

7. When supply decreases and there is no change in demand, then equilibrium price ..... and quantity ..... .

(*a*) Falls, rises (*b*) Rises, falls

(*c*) Rises, rises (*d*) Falls, falls

8. When both demand and supply increases in the same proportion then equilibrium price will:

(*a*) Remain the same (*b*) Rise

(*c*) Fall (*d*) None of the above

9. When both demand and supply decreases in the same proportion, then equilibrium price will:

(*a*) Remain the same (*b*) Rise

(*c*) Fall (*d*) None of the above

10. When both demand and supply increase in the same proportion then equilibrium quantity will:

(*a*) Remain the same (*b*) Rise

(*c*) Fall (*d*) None of the above

11. When both demand and supply decrease in the same proportion, then the equilibrium quantity will:

(*a*) Remain the same (*b*) Rise

(*c*) Fall (*d*) None of the above

12. When increase in demand is more than increase in supply, then equilibrium price will:

(*a*) Remain the same (*b*) Rise

(*c*) Fall (*d*) None of the above

13. When increase in demand in more than increase in supply, then equilibrium quantity will:

(*a*) Remain the same (*b*) Rise

(*c*) Fall (*d*) None of the above

Short Answer Type Questions (*3/4 Marks*)

1. Explain the effect of increase in income of buyers of a 'normal' commodity on its equilibrium price. (*Delhi 2010*)

2. How does the equilibrium price of a 'normal' commodity change when income of its buyers falls? Explain the chain of effects. (*AI 2010*)

3. How is the equilibrium price of a commodity affected by a rise in the prices of its substitutes? Explain the chain of effects. (*Foreign 2010*)

4. How is equilibrium price of a commodity determined under perfect competition? Explain with the help of a numerical example. (*Delhi 2012*)

5. Explain the chain of effects of excess supply on equilibrium price. (*Delhi 2012*)

6. Giving reasons, state whether the following statement is true or false. (*Delhi 2012*)

"Excess supply of a commodity exists when its market price is greater than its equilibrium price".

7. Equilibrium price of an essential medicine is too high. Explain what possible steps can be taken to bring down the equilibrium price but only through the market forces. Also explain the series of changes that will occur in the market. (*AI 2013*)

8. Explain the chain effects, if the prevailing market price is below the equilibrium price. (*Delhi 2016*)

9. Explain the chain of effects of 'increase' in demand of a good. (*Foreign 2016*)

Long Answer Types Questions (*6 Marks*)

1. Market for a good is in equilibrium. There is an 'increase' in demand for this good. Explain the chain of effects of this change. Use diagram. (*Delhi 2011, AI 2014*)

2. Market for a good is in equilibrium. There is 'increase' in supply of the good. Explain the chain of effects of this change. Use diagram. (*AI 2011*)

3. Market for a good is in equilibrium. Suppose supply of the good 'decreases'. Explain the chain of effects of this change. Use diagram. (*Foreign 2011, Delhi 2014*)

4. Market for a good is in equilibrium. There is simultaneous 'decrease' both in demand and supply of the good. Explain its effect on market price. (*Delhi 2012*)

5. Market for a good is in equilibrium. Explain the chain of reactions in the market if the price is (*i*) higher than equilibrium price and (*ii*) lower than equilibrium price. (*AI 2012*)

6. Market for a good is in equilibrium. There is simultaneous 'increase' both in demand and supply but there is no change in price. Explain how is it possible. Use a schedule. (*Foreign 2012*)

7. Explain the changes that take place when market price is greater than equilibrium price. Use diagram. (*AI 2012*)

8. Giving reasons, state whether the following statement is true or false : (*Delhi 2013*)

When equilibrium price of a good is less than its market price, there will be competition among the sellers.

9. If equilibrium price of a good is greater than its market price, explain all the changes that will take place in the market. Use diagram. (*AI 2013*)

10. Explain the effect of "increase" in demand of a good on its equilibrium price and equilibrium quantity. (*Foreign 2013*)

11. Market for a product is in equilibrium. Demand for the product "decreases". Explain the chain of effects of this change till the market again reaches equilibrium. Use diagram. (*Delhi, AI 2014*)

12. Market of a commodity is in equilibrium. Demand for the commodity "increases." Explain the chain of effects of this change till the market again reaches equilibrium. Use diagram. (*Delhi, AI 2014*)

13. What is 'excess demand' for a good in a market? Explain its chain of effects on the market for that good. Use diagram. (*Foreign 2014*)

14. What is meant by 'excess supply' of a good in a market? Explain its chain of effects on the market for that good. Use diagram. (*Foreign 2014*)

15. Market for a good is in equilibrium. The demand for the good 'increases'. Explain the chain of effects of this change. (*Delhi 2015*)

16. If the prevailing market price is above the equilibrium price, explain its chain of effects. (*AI 2016*)

17. State whether the following statements are true or false. Give reasons for your answer: (*Foreign 2017*)

(*i*) When equilibrium price is greater than market price there will be excess supply in the market.

(*ii*) X and Y are complementary goods. A fall in the price of Y will result in a rise in the price of X.

18. Explain the meaning of excess demand and excess supply with the help of a schedule. Explain their effect on equilibrium price. (*AI 2017*)

19. X and Y are substitute goods. The price of Y falls. Explain the chain of effects of this change in the market of X. (*Delhi 2017*)

or

Explain the chain of effect of excess supply of a good on its equilibirum price.

Answers

Multiple Choice Questions

1. (*a*) **2.** (*b*) **3.** (*d*) **4.** (*a*) **5.** (*c*) **6.** (*a*) **7.** (*b*) **8.** (*a*)
9. (*a*) **10.** (*b*) **11.** (*c*) **12.** (*b*) **13.** (*b*)

❑❑

Simple Applications of Demand and Supply

12

Chapter Scheme

12.1 Economic Policy by the Government and Market Equilibrium

12.1.1 Price Control/Price Ceiling

12.1.2 Support Price/Price Floor

- **Points to Remember**
- **Test Your Knowledge**

12.1 ECONOMIC POLICY BY THE GOVERNMENT AND MARKET EQUILIBRIUM

In a *freely functioning market*, equilibrium price is determined by the intersection of demand and supply curves. But in a *welfare state*, government often intervenes in the market to control prices. Government, through legislation, declares that prices in some markets are too high or too low. *Two ways* in which government intervenes in changing the equilibrium price are:

(*a*) *Indirect intervention* by imposing taxes and granting subsidies

(*b*) *Direct intervention* by fixing prices.

12.1.1 Price Control/Price Ceiling

The maximum price is also called *Price Ceiling*. **Maximum price is a law or regulation which holds the market price below the equilibrium price.**

Examples: prices of sugar, wheat, rice, salt, fuel, houses, etc. The Rent Control Act is a case of maximum price imposition below the equilibrium price. It is a policy which helps the poor people to buy the necessities at lower prices.

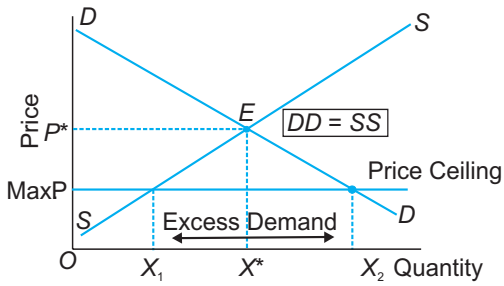

Fig. 12.1 Maximum Price or Price Control

Fig. 12.1 graphically shows the effect of maximum price imposition.

where,

E = Equilibrium point attained by the intersection of demand and supply curves, DD and SS respectively. OP^* is the equilibrium price and OX^* is the equilibrium quantity.

OP = Maximum price imposed on the commodity by the government. It is necessarily below the equilibrium price OP^*. It is the maximum legal price. At this price OP, supply is OX_1 units of good and the demand is for OX_2 units.

X_1X_2 = It shows excess demand or shortage of supply of the commodity.

Effects of Maximum Price Fixation or Price Control Policy

(*a*) **Emergence of black market.** A maximum price below the equilibrium price results in excess demand which, in turn, invites a black market. A black market is that market situation in which goods are sold at a price more than the price fixed by the government.

In other words, in this market, goods are sold illegally at prices higher than the legal maximum price.

(*b*) **Rationing.** Government resorts to rationing when there is shortage of supply of the commodity. Rationing is a method of allocating the limited supply of the commodity among consumers. In India, rationing is done through Fair Price Shops of essential goods like wheat, kerosene, rice, etc., where one cannot buy more than the quota fixed.

12.1.2 Support Price/Price Floor

Support price or minimum price is also called *Floor Price*. **Minimum support price is a law or regulation which holds the market price above the equilibrium price**.

Examples are: Minimum Wage Law which establishes the minimum price is the labour market, Minimum Support Price to protect the interest of farmers who grow sugar cane, wheat, etc. This policy helps the farmer to sell whatever they produce and guarantee them a minimum income.

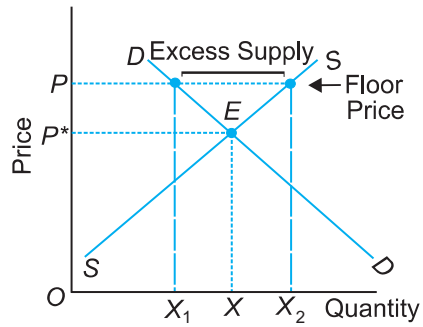

Fig. 12.2 Minimum Price and Support Price

Fig. 12.2. graphically shows the effect of minimum price imposition.

where,

Point E = Equilibrium point attained by the intersection of demand and supply curves, DD and SS respectively. It gives OP^* as the equilibrium price and OX as the equilibrium quantity.

OP = Minimum price imposed on the commodity by the government. It is necessarily above the equilibrium price OP^*. It is minimum legal price. At this price, OP, demand is for OX_1 units and supply is at OX_2 units.

X_1X_2 = *Excess supply or surplus* of the commodity. It shows shortage of demand for the commodity at price OP.

Effects of Minimum Price Fixation or Price Support Policy

1. Farmers or labourers benefit because their income rises.
2. Consumers are worse off as they have to pay higher price (*OP*) for the good. Otherwise, they would have paid lower price *OP* *.
3. It imposes a cost on the government.
4. The government also tries to pass on its burden to the consumers in the form of higher taxes.

Points to Remember

Price Control/Price Ceiling

1. The maximum price is also called *Price Ceiling*. Maximum price is a law or regulation which holds the market price below the equilibrium price.
   Examples: prices of sugar, wheat, rice, salt, fuel, houses, etc.
2. Effects of price control policy
   (*i*) Black Marketing (*ii*) Rationing

Support Price/Price Floor

1. Support price or minimum price is also called *Floor Price*. Minimum support price is a law or regulation which holds the market price above the equilibrium price.
   Examples: Minimum Wage Law
2. Effects of Minimum Price Fixation or Price Support Policy
   (*i*) Farmers or labourers benefit because their income rises.
   (*ii*) Consumers are worse off as they have to pay higher price (*OP*) for the good. Otherwise, they would have paid lower price *OP* *.
   (*iii*) It imposes a cost on the government.
   (*iv*) The government also tries to pass on its burden to the consumers in the form of higher taxes.

Test Your Knowledge

Very Short Answer Type Questions (*1 Mark*)

1. What is price floor?
2. What is price ceiling?
3. What do you mean by black market?

Short Answer Type Questions (*3/4 Marks*)

1. Explain with example the meaning of price ceiling. What are its effects?
2. Explain with example the meaning of price floor. What are its effects?
3. Explain the effects of 'maximum price ceiling' on the market of a good. Use diagram. (*Delhi 2015*)
4. What is price ceiling? Explain the effects of maximum price ceiling. (*Delhi 2015*)
5. What is maximum price ceiling? Explain its implications. (*Delhi 2016*)
6. What is minimum price ceiling? Explain its implications. (*AI 2016*)
7. Explain the meaning of 'minimum' price ceiling and its implications. (*AI, Foreign 2016*)

Long Answer Types Questions (*6 Marks*)

1. Explain the meaning and implication of maximum price ceiling and minimum price ceiling. (*Foreign 2017*)

Value Based and Higher Order Thinking Skills (HOTS) Questions (*With Answers*)

Unit 4: Forms of Market and Price Determination Under Perfect Competition with Simple Applications

Q1. Explain the implications of the following:

(*i*) The feature 'differentiated products' under monopolistic competition.

(*ii*) The feature 'Large number of sellers' under perfect competition.

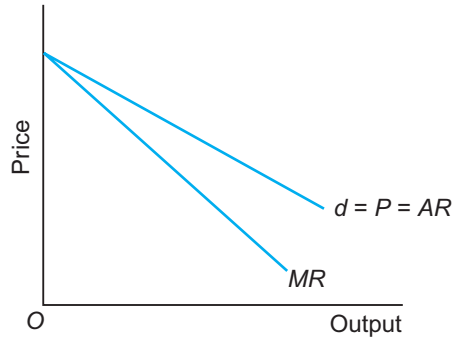

Fig. Elastic Demand Curve under Monopolistic Competition

Ans. (*i*) Product Differentiation. The products of the sellers are differentiated but are close substitutes of one another. Product differentiation can be real or artificial. Its effect is that *sellers can differentiate their products*. This gives the seller some degree of price-making power, which he can exploit. But there are many close substitutes for each product and thus, a monopolistic firm faces an elastic demand curve as shown in Fig. The demand curve is the price line or the *AR* curve. The *MR* curve lies below the *AR* curve.

(*ii*) Large Number of Sellers. To an individual producer the price of the commodity is given. He can sell whatever output he produces at the given price, *i.e.*, an individual seller is a price-taker. Similarly, no individual buyer can influence the price of the commodity by his decision to vary the amount that he would like to buy, *i.e.*, price of the commodity is given to the buyer. He is a *price-taker* having no bargaining power in the market.

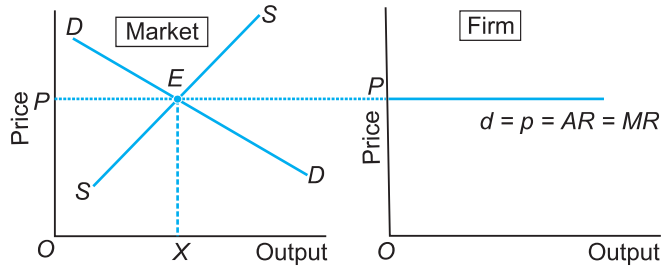

Fig. Infinitely Elastic Demand Curve Under Perfect Competition

In Fig., the demand curve facing a firm is derived from the market equilibrium. In a perfectly competitive market, price of the commodity is determined by the intersection of the market demand and supply curves of the commodity. This occurs at point *E* where *DD* = *SS*.

The perfectly competitive firm is then a 'price-taker' and can sell any amount of the commodity at the established price. *d* is then the demand curve facing a firm. It is infinitely elastic and given by a horizontal line at the equilibrium market price, *OP*. *d* is

also the price line or *AR* curve. Since *AR* is constant, *MR* curve coincides with *AR* curve. That is, $d = P = AR = MR$. Therefore, *AR* curve is also the *MR* curve of the firm.

Q2. Explain what happens to the profits in the long-run if the firms are free to enter the industry

Ans. There is free entry and exit of firms, in this way, all firms in the industry will be earning just normal profit. In microeconomics, normal profit is treated as opportunity cost, and therefore, counted in calculation of total cost. Since profit equals total revenue minus total cost, normal profit means zero economic profit.

Suppose the existing firms are earning above normal profits, *i.e.,* positive economic profits. Attracted by the positive profits, the new firms enter the industry. The industry's output, *i.e.,* market supply goes up. The price comes down. New firms continue to enter till economic profits are reduced to zero.

Q3. Given market equilibrium of a good, what are the effects of simultaneous increase in both demand and supply of that good on its equilibrium price and quantity?

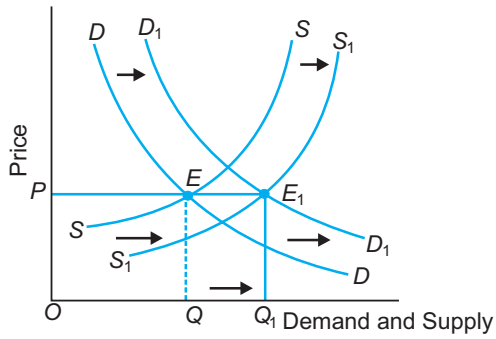

Fig. Equal Increase in Both Demand and Supply

Ans. 1. If both Demand and Supply Increase in the Same Proportion. When increase in supply is equal to increase in demand, the price will remain the same and the equilibrium output will increase. It is shown in Fig.

2.

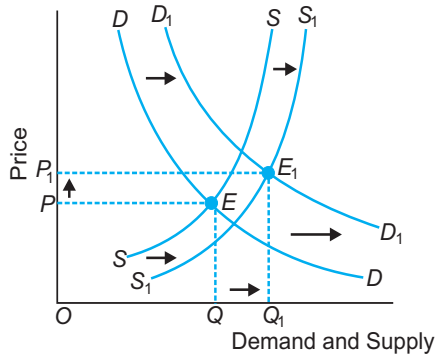

Fig. Increase in Demand is More than Increase in Supply

When Increase in Supply is Less than Increase in Demand. If the increase in demand is more than the increase in supply, both equilibrium price and quantity will increase. It is graphically illustrated in Fig.

3.

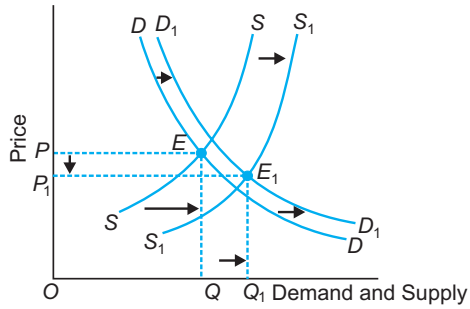

Fig. Increase in Supply is More than Increase in Demand

Q4. Explain the implication of the following:

When Increase in Supply is More than Increase in Demand. If the increase in supply is more than the increase in demand, equilibrium price falls and equilibrium quantity goes up. It is shown in Fig.

(*i*) The feature of 'no close substitutes' under monopoly.

(*ii*) The feature of 'homogeneous product' under perfect competition.

Ans. (*i*) No Close Substitutes. The monopolist produces all the output in a particular market. The monopolist is a 'price-maker'. It does not mean that monopolist can fix both price and the quantity demanded. If he fixes a high price, less commodity will be demanded.

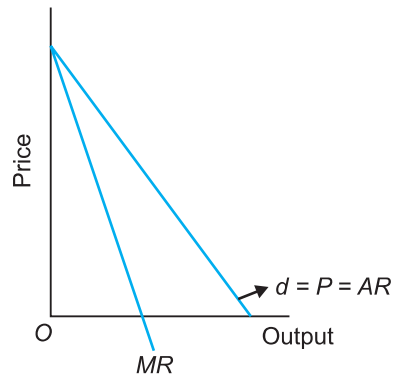

Fig. Inelastic Demand Curve under Monopoly

Implication. The result is an inelastic demand curve as shown in Fig. The demand curve is a constraint facing a monopoly firm. Demand curve is also the price line and the *AR* curve. Since *AR* is downward sloping, *MR* lies below *AR* curve and is twice as steep as the *AR* curve.

(*ii*) Homogeneous Product. Firms in the market produce a homogeneous product. It implies that one unit of the product is a perfect substitute for another.

Implication. Since the products are identical, buyers are indifferent between suppliers. *For example,* if *A*'s bread is identical to *B*'s bread, then it is immaterial for the consumer whether he buys the bread from *A* or from *B*. Homogeneous product ensures uniform price for the product of all the firms in the industry.

Q5. Explain the relationship between *MR* and price elasticity of demand.

Ans. Relationship between *MR* and price elasticity of demand is as follows:

(*i*) When *MR* is positive, $e_D > 1$

(*ii*) When *MR* is zero, $e_D = 1$

(*iii*) When *MR* is negative, $e_D < 1$

Q6. Give the relationship between *TR*, *AR* and *MR* under monopoly.

Ans. The relationship observed among *TR*, *AR* and *MR* curve is as follows:

1.

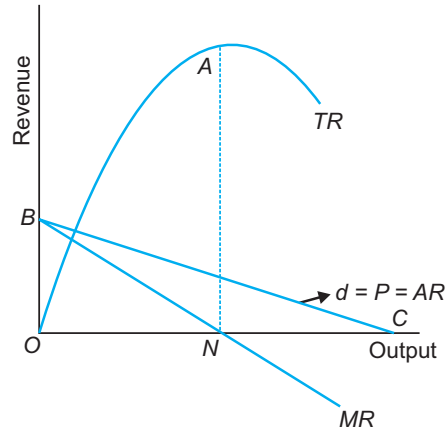

Fig. The Demand, *TR*, *AR* and *MR* Curves under Monopoly

TR curve starts from the origin, increases at a decreasing rate, reaches maximum at point *A* and then falls.
2. *AR* is the value of slope of the straight line from the origin to each point on the *TR* curve. *AR* curve is downward sloping starting from a fixed intercept on the *y*-axis (*OB*). *AR* curve falls to meet the *x*-axis at point *C*. Point *C* implies that if price was zero, quantity demanded would be maximum (equal to *OC*). *AR* curve can never be negative. It is also the demand curve or the price line.

3. *MR* curve is the slope of the *TR* curve at each and every point. *MR* curve starts from the same point as the *AR* curve (point *B*) but falls at twice the rate.
4. When *TR* is maximum (point *A*), *MR* is zero (point *N*) and $e_D = 1$.
5. When *TR* is declining, *MR* is negative and $e_D < 1$.
6. When *TR* is rising, both *AR* and *MR* curves are falling but remain positive and $e_D > 1$.

Q7. Compare perfect competition and monopoly with respect to:
(*i*) Allocation of resources
(*ii*) Derivation of supply curve.

Ans. (*i*) Allocation of Resources. Under perfect competition, there is optimal allocation of resources as $P = MC$. But since $P > MC$ under monopoly, allocation of the available resources in the economy is inoptimal *i.e.*, the monopoly element does not allow production to expand to the socially desired level. Thus, there is loss of social welfare under monopoly.

(*ii*) Derivation of the Supply Curve. Under perfect competition, there is a unique supply curve derived from the *MC* curve because elasticity of demand is infinity. But, in monopoly, there is no unique supply curve derived from the monopolist's *MC* curve because elasticity of demand keeps changing. The result is that the same quantity may be sold at different prices or same price may be charged for different quantities.

Q8. At what level of price do the firms in a perfectly competitive market supply when free entry and exit is allowed in the market? How is equilibrium quantity determined in such a market?

Ans. Free entry and exit of firm take place in the long-run. Equilibrium price will always be equal to minimum *AC*. That is, P = Min. *AC*

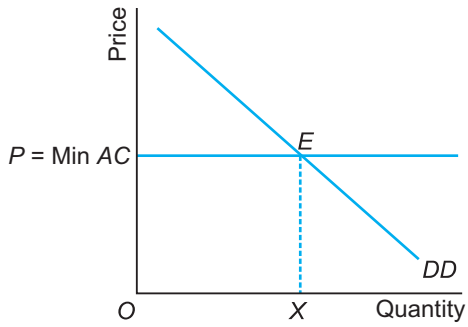

In Fig, equilibrium (point *E*), the quantity supplied will be determined by the market demand at that price so that they are equal. Thus, at P = min *AC*, each firm supplies *OX* level of output.

Q9. Where does a perfectly competitive firm obtain its best level of output?

Ans. A perfectly competitive firm obtains its best level of output where:

$$MR = MC$$

and slope of $MC >$ Slope of MR

Q10. What is the difference between perfect market and perfect competition?

Ans. Perfect Market means:

(a) Perfect knowledge

(b) Perfect mobility of factors of production

(c) Absence of selling cost and transportation cost.

Perfect competition means perfect market plus:

(a) Large number of buyers and sellers

(b) Homogeneous product

(c) Free entry and exit of firms.

Q11. Which condition/feature gives rise to shape of revenue curves under monopoly?

Ans. No close substitute is that feature of monopoly which gives the shape of the revenue curves.

NCERT Textual Questions with Answers

Unit 4: Forms of Market and Price Determination Under Perfect Competition with Simple Applications

Q1. What are the characteristics of a Perfectly Competitive market?

Ans. Perfect Competiton is a market situation in which there are large number of buyers and sellers. The sellers sell homogeneous product at a single uniform price throughout the market. Main features of perfect competition are:

(*a*) Large number of buyers and sellers, (*b*) Homogeneity of the product, (*c*) Free entry and exit of firms, (*d*) Perfect mobility, (*e*) Perfect knowledge, (*f*) Zero transportation cost.

Q2. Explain market equilibrium.

Ans. Market equilibrium refers to a situation where quantity demanded and quantity supplied of a good are equal. In other words, market equilibrium is a situation of zero excess demand and zero excess supply.

Q3. When do we say there is excess demand for a commodity in the market?

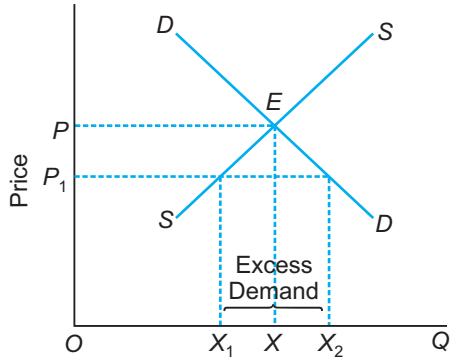

Ans. When at a given price, the quantity demanded of a product exceeds its quantity supplied, there is an excess demand for the product.

X_1X_2 = Excess demand at price OP_1

Q4. When do we say there is excess supply for a commodity in the market?

Ans. When at a given price, the quantity supplied of a product exceeds its quantity demanded, there is excess supply for a product.

Q5. What will happen if the price prevailing in the market is

(*i*) above the equilibrium price?

(*ii*) below the equilibrium price?

Ans. (*i*) When the market price is above the equilibrium price there will be an excess supply, *i.e.*, the quantity demanded is less than quantity supplied.

(*ii*) When the market price is lower than the equilibrium price there will be an excess demand, *i.e.*, the quantity supplied is less than quantity demanded.

Q6. Explain how price is determined in a perfectly competitive market with fixed number of firms.

Ans. The number of firms in a perfectly competitive market is fixed in the short-run.

Equilibrium price is the price at which demand and is supply of a commodity are equal. It

is determined by the interaction of the forces of demand and supply. It is determined at a point where demand and supply curve intersect each other.

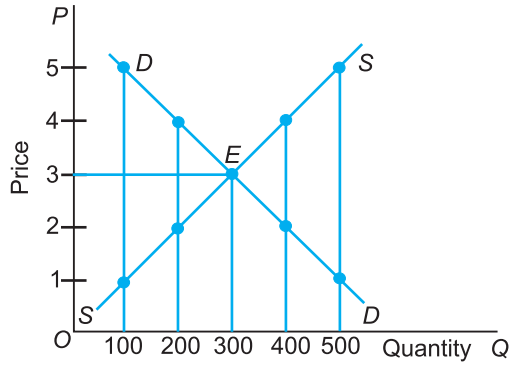

The following schedule and diagram illustrate the determination of equilibrium price:

Price (₹)	Market Demand (Units)	Market Supply (Units)
5	100	500
4	200	400
3	300	300
2	400	200
1	500	100

The above table and diagram show that the equilibrium price is ₹ 3 and the equilibrium quantity is 300 units.

Q7. Suppose the price at which equilibrium is attained in exercise 6 is above the minimum average cost of the firms constituting the market. Now if we allow for free entry and exit of firms, how will the market price adjust to it?

Ans. If at price of ₹ 3 is above the minimum *AC* of the firms constituting the market then this firm will be earning super normal profits. It will attract new entry of firms. Price will fall till all firms charge a price equal to minimum *AC*.

Q8. At what level of price do the firms in a perfectly competitive market supply when free entry and exit is allowed in the market? How is equilibrium quantity determined in such a market?

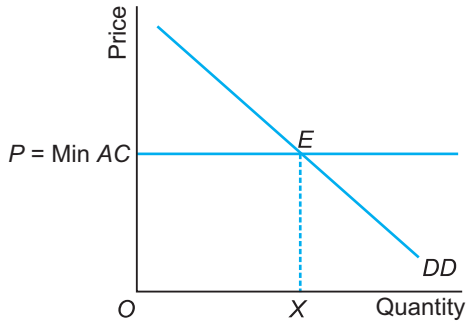

Ans. Free entry and exit of firm take place in the long-run. Equilibrium price will always be equal to minimum *AC*. That is, *P* = Min. *AC*

In equilibrium (point E), the quantity supplied will be determined by the market demand at that price so that they are equal. Thus, at P = min AC, each firm supplies OX level of output.

Q9. How is the equilibrium number of firms determined in a market where entry and exit is permitted?

Ans. With free entry and exit, the equilibrium number of firms (n_0) is determined by the formula:

$$n_0 = \frac{X}{X_f}$$

where X = equilibrium quantity

X_f = supply by each firm.

Q10. How are equilibrium price and quantity affected when income of the consumers (*a*) increase? (*b*) decrease?

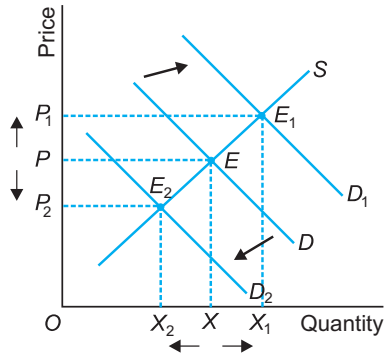

Ans. (*a*) When income of the consumer rises, demand curve shifts rightward or increases from D to D_1. Both equilibrium price and quantity rise to OP_1 and OX_1 respectively.

(*b*) When income of the consumer decreases, demand curve shifts leftward or decrease from D to D_1. Both equilibrium price and quantity falls to OP_2 and OX_2 respectively.

Q11. Using supply and demand curves, show how an increase in the price of shoes affects the price of a pair of socks and the number of pairs of socks bought and sold.

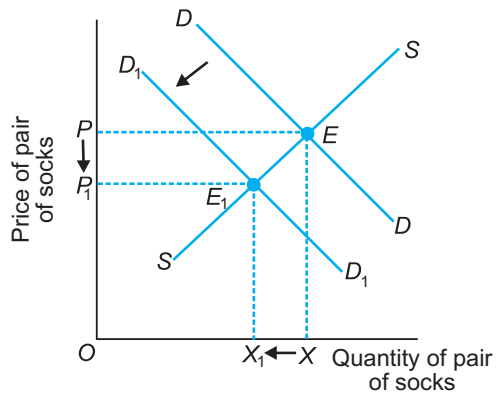

Ans. Shoes and socks are complementary goods. An increase in the price of shoes will cause a decrease in demand for its complementary good (socks). As a result, demand curve of socks will shift to the left to $D_1 D_1$. The supply curve of socks remaining the same, it will give new equilibrium point at E_1. Both equilibrium price and equilibrium quantity bought and sold of pair of socks will decline.

Q12. How will a change in price of coffee affect the equilibrium price of tea? Explain the effect on equilibrium quantity also through a diagram.

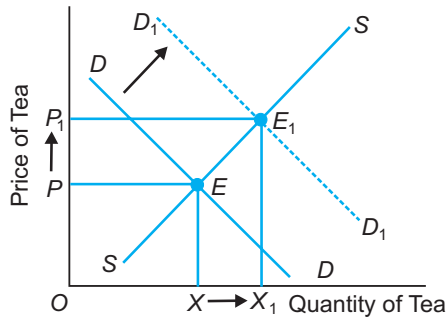

Ans. Tea and coffee are substitute goods. An increase in the price of coffee will cause an increase in demand for its related good tea. As a result, the demand curve of tea will shift to the right. The supply curve of tea remaining the same, this will lead to an increase in equilibrium price of tea to OP_1 and increase in quantity exchanged to OX_1.

Q13. How do the equilibrium price and quantity of a commodity change when price of input is used in its production changes?

Ans. An increase in the price of an input used in the production of a commodity increases the unit cost of production of the commodity. This will cause a decrease in the supply of a commodity and leads to a leftward shift of the supply curve. It is shown in the diagram below. The demand curve of the commodity remaining the same, this will cause the market price of the commodity to rise and quantity exchanged to fall.

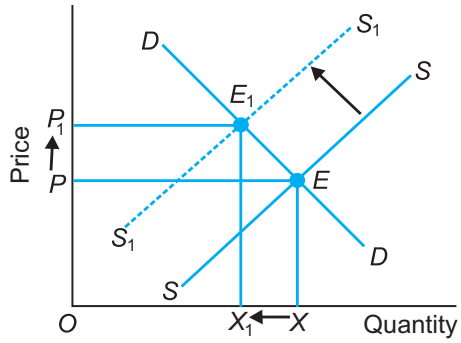

It is clear from the diagram that as a result of a decrease in supply, the supply curve shifts leftward to S_1S_1. The new equilibrium is at point E_1. As a result, the price rises from OP to OP_1 and the quantity falls from OX to OX_1.

Q14. If the price of a substitute (Y) of good X increases, what impact does it have on the equilibrium price and quantity of good X?

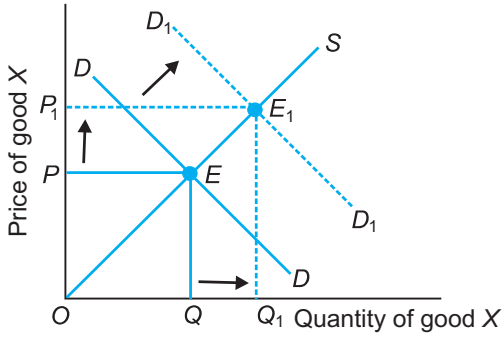

Ans. An increase in the price of a substitute good Y will cause an increase in demand for its related good X. As a result, the demand curve of good X will shift to the right. The supply curve of good X remaining the same, this will lead to an increase in equilibrium price of good X and increase in quantity exchanged. It is clear from the diagram that as a result of increase in demand, the demand curve will shift rightward. As a result, the price rises OP to OP_1 and the quantity rises from OQ to OQ_1.

Q15. Compare the effect of shift in demand curve on the equilibrium when the number of firms in the market is fixed with the situation when entry and exit is permitted.

Ans.

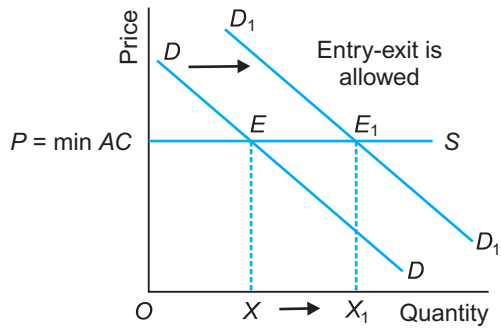

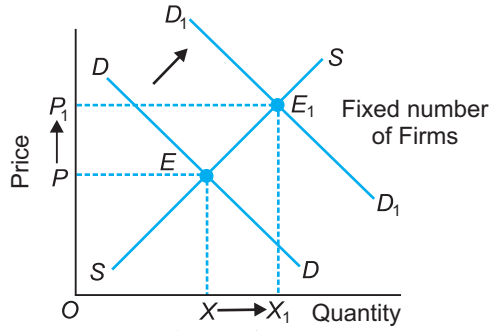

Supply of the commodity remaining constant, an increase in demand from DD to D_1D_1 will raise both equilibrium price and quantity by PP_1 and XX_1 respectively.

If demand increases from DD to D_1D_1 then it creates excess demand for the good. The price tends to rise and possibility of earning supernormal profits rise. This will attract entry by new firms, till price again reaches OP level which is at minimum AC curve. Equilibrium price remains unchanged.

Q16. Explain through a diagram the effect of a rightward shift of both the demand and supply curves on equilibrium price and quantity.

Ans. When both demand and supply of a commodity increase (*i.e.*, when both the demand and supply curve of a commodity shifts to the right), the equilibrium quantity will increase but the equilibrium price may or may not be affected. There may be three situations:

1. When both demand and supply of a commodity increase in equal proportion, the equilibrium price will remain the same. See Fig. *a*.
2. When both demand and supply increase but increase in demand is more than the increase in supply, equilibrium price will rise. See Fig. *b*.
3. When both demand and supply increase but the increase in demand is less than increase in supply, equilibrium price will fall. See Fig. *c*.

The following diagrams illustrate these three cases:

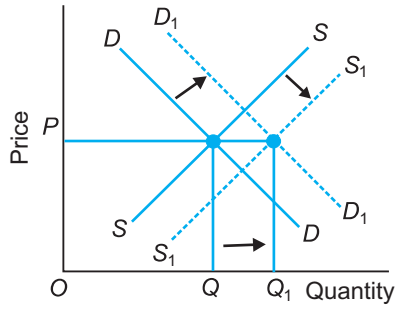

(*a*)

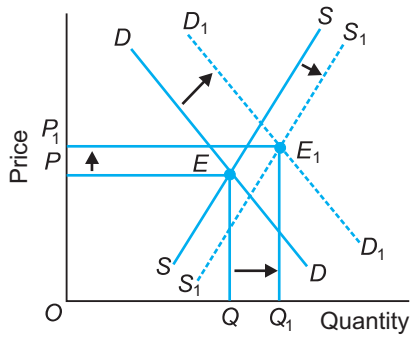

(*b*)

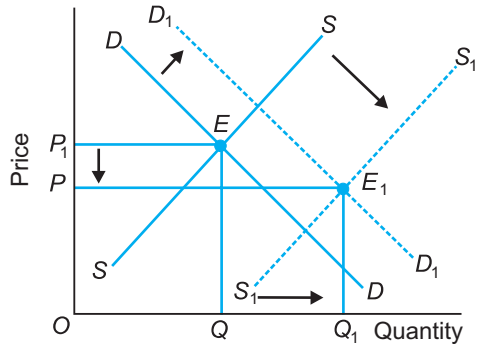

(*c*)

Q17. How are the equilibrium price and quantity affected when

(*a*) both demand and supply curves shift in the same direction?

(*b*) demand and supply curves shift in opposite directions?

Ans. (*a*) When both demand and supply of a commodity decrease (*i.e.*, when demand and supply curves of a commodity shifts to the left), the equilibrium quantity will fall but the equilibrium price may or may not be affected. There may be three situations:

1. When decrease in demand is more than decrease in supply, equilibrium price will fall. Fig. *a*.
2. When decrease in demand is less than decrease in supply, equilibrium price will go up. Fig. *b*.
3. When decrease in demand is equal to decrease in supply, there will be no change in equilibrium price. Fig. *c*.

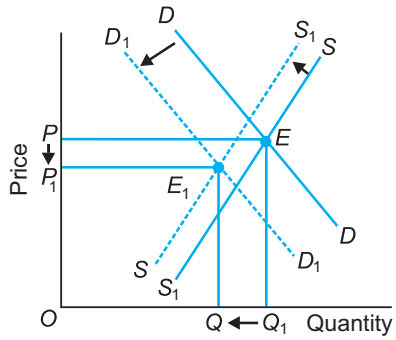

(*a*)

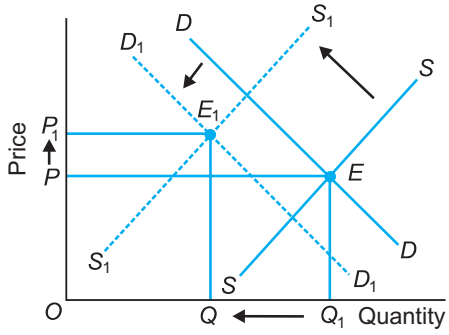

(*b*)

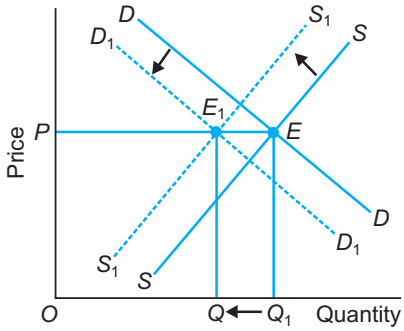

(*c*)

(*b*) When the demand for a good decreases and supply increases (*i.e.*, when demand curve shifts to the left and supply curve to the right), the equilibrium price will fall but the equilibrium quantity may or may not be affected. There may be three situations:

1. When decrease in demand is more than increase in supply, both equilibrium price and quantity will fall. See Fig. *i*.
2. When decrease in demand is equal to the increase in supply, then the equilbrium price will fall but the quantity remains the same. See Fig. *ii*.
3. When decrease in demand is less than increase in supply, then the equilibrium price will fall but the quantity will rise. See Fig. *iii*.

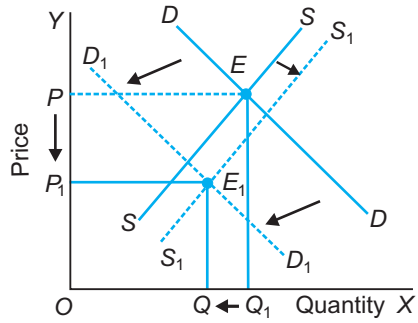

(*i*)

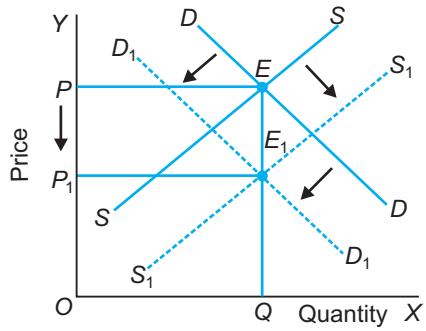

(*ii*)

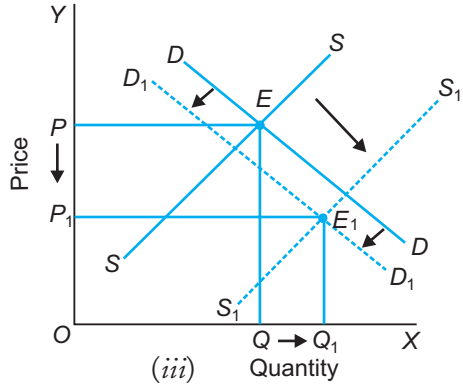

(*iii*)

Q18. In what respect do the supply and demand curves in the labour market differ from those in the goods market?

Ans. 1. Supply of labour is provided by households whereas demand for commodities is from the households.

2. Demand for labour is by firms whereas supply of commodity is by the firms.

Q19. How is the optimal amount of labour determined in a perfectly competitive market?

Ans. In a perfectly competitive market, labour is determined where,

or $$VMP_L = W$$

or $$\begin{bmatrix}\text{Value of Marginal}\\ \text{Product of Labour}\end{bmatrix} = [\text{Wage rate}]$$

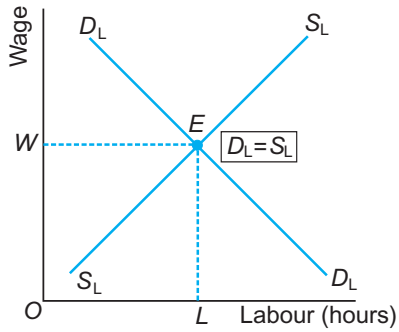

VMP_L helps to derive the demand for labour curve. Supply of labour curve is upward sloping. That point where $D_L = S_L$, equilibrium occurs. It is given by point *E*. It gives equilibrium wag++6`1e and optimal amount of labour.

Thus, *OL* is the optimal amount of labour (in hours) in perfectly competitive market.

Q20. How is the wage rate determined in a perfectly competitive labour market?

Ans. In a perfectly competitive market, labour is determined where,

or $VMP_L = OW$

or $\begin{bmatrix}\text{Value of Marginal} \\ \text{Product of Labour}\end{bmatrix} = [\text{Wage rate}]$

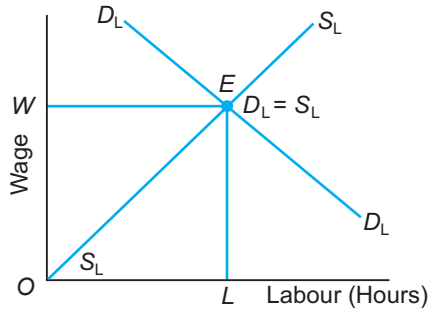

VMP_L helps to derive the demand for labour curve. Supply of labour curve is upward sloping. That point where $D_L = S_L$, equilibrium occurs. It occurs at point E. It gives equilibrium wage and optimal amount of labour.

Thus, OW is the wage rate determined in a perfectly competitive market and wage rate is W.

Q21. Can you think of any commodity on which price ceiling is imposed in India? What may be the consequence of price ceiling?

Ans. The maximum price is called price ceiling. It is a law which holds the market price below the equilibrium price. Examples, price of sugar, wheat, fuel, Real Control Act, etc.

Consequences of price ceiling are:
(*a*) Excess demand
(*b*) Emergence of black market
(*c*) Rationing due to shortage of supply of the commodity.

Q22. A shift in demand curve has a larger effect on price and smaller effect on quantity when the number of firms is fixed compared to the situation when free entry and exit is permitted. Explain.

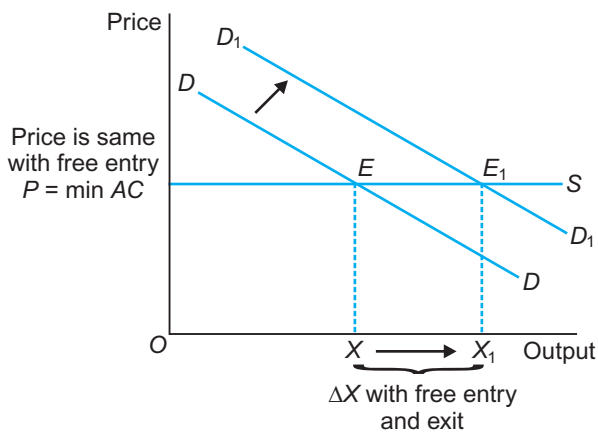

Ans. When free entry and exit is permitted, there is no change in equilibrium price but total change is in quantity. Free entry and exit happens in long-run. Equilibrium occurs where the demand curve DD intersects the supply curve SS at point E, then the p = min AC line. A shift in demand to D_1D_1 gives new equilibrium as E_1. There is no change in price but quantity rises by XX_1.

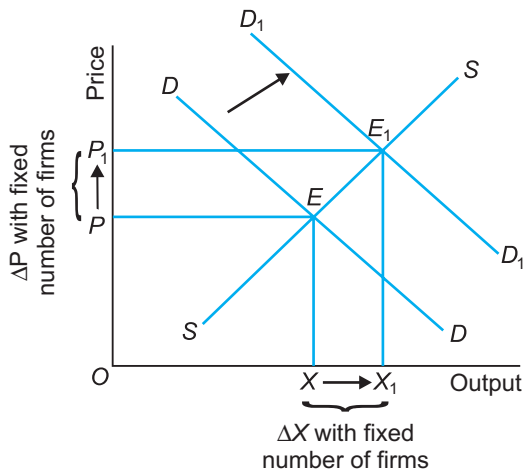

When the number of firms is fixed the supply curve (SS) is upward sloping and demand curve (DD) is downward sloping. A shift (increase) in demand has a large effect on price and smaller effect on quantity. Price rises by PP_1 and quantity rises by XX_1.

Q23. Suppose the demand and supply curve of commodity *X* in a perfectly competitive market are given by:

$q^D = 700 - p$

$q^S = 500 + 3p$ for $p \geq 15$

$= 0$ for $0 \leq p < 15$

Assume that the market consists of identical firms. Identify the reason behind the market supply of commodity X being zero at any price less than ₹ 15. What will be the equilibrium price for this commodity? At equilibrium, what quantity of X will be produced?

Ans. This question is out of syllabus.

Q24. Considering the same demand curve as in exercise 22, now let us allow the free entry and exit of the firms producing commodity *X*. Also assume the market consists of identical firms producing commodity *X*. Let the supply curve of a single firm be explained as

$q^S_f = 8 + 3p$ for $p \geq 20$

$= 0$ for $0 \leq p < 20$

(*a*) What is the significance of $p = 20$?

(*b*) At what price will be market for *X* be in equilibrium? State the reason for your answer.

(*c*) Calculate the equilibrium quantity and number of firms.

Ans. This question is out of syllabus.

Q25. Suppose the demand and supply curves of salt are given by:

$q^D = 1.000 - p$

$q^S = 700 + 2p$

(*a*) Find the equilibrium price and quantity.

(*b*) Now suppose that the price of an input to produce salt has increased so that the new supply curve is

$q^S = 400 + 2p$

How does the equilibrium price and quantity change? Does the change confirm to your expectation?

(*c*) Suppose the government has imposed a tax of ₹ 3 per unit of sale of salt. How does it affect the equilibrium price and quantity?

Ans. This question is out of syllabus.

Q26. Suppose the market determined rent for apartments is too high for common people to afford. If the government comes forward to help those seeking apartments on rent by imposing control on rent, what impact will it have on the market for apartments?

Ans.

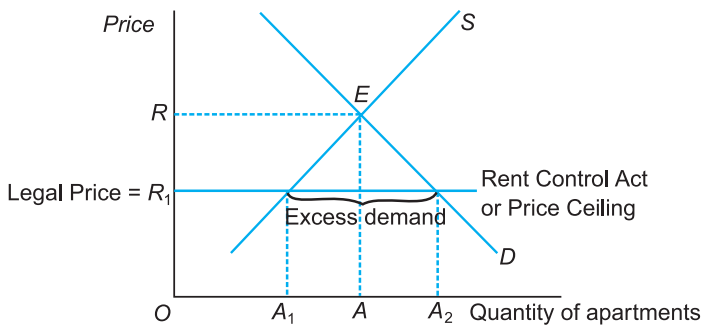

If the government comes forward and imposes price ceiling or maximum price that can be charged as rent on apartment, it will be at OR_1. It is necessarily below the equilibrium price OR. It will cause (*a*) Excess demand of A_1A_2 units (*b*) Black marketing by landlords.

Q27. What would be the shape of the demand curve so that the total revenue curve is
(*a*) a positively sloped straight line passing through the origin?
(*b*) a horizontal line?

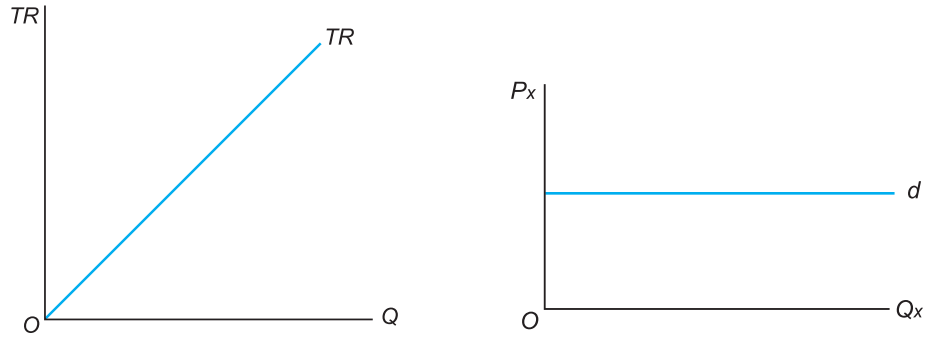

Ans. (*a*) When *TR* curve is a positively sloping straight line passing through the origin then demand curve (or price line) will be horizontal. It is shown below:

The reason is that demand curve is also the price line. When *TR* is a straight positively sloped line, then price at each level of output is constant.

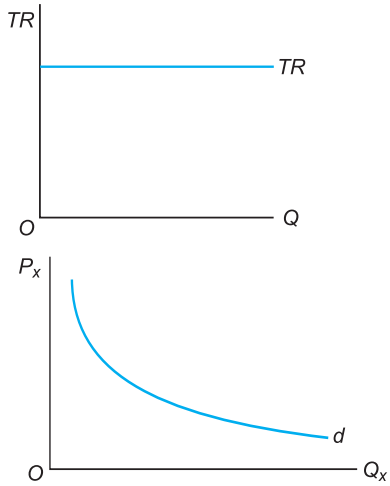

(*b*) When *TR* is a horizontal line, then demand curve is a rectangular hyperbola. It is shown below:

The reason is that, the price at each level of output declines.

Q28. From the schedule provided below calculate the total revenue, demand curve and the price elasticity of demand:

Quantity	1	2	3	4	5	6	7	8	9
Marginal Revenue (₹)	10	6	2	2	2	0	0	0	–5

Ans.

Q	*MR*	*TR*	Demand Curve or Price or *AR*	e_D
1	10	10	10	$e > 1$
2	6	16	8	
3	2	18	6	
4	2	20	5	
5	2	22	4.5	$e = 1$
6	0	22	3.6	
7	0	22	3.2	
8	0	22	2.7	
9	–5	17	1.9	$e < 1$

Rule: When with fall in price of good, total revenue rises then $e_D > 1$, if it remains the same then $e_D = 1$ and if it falls then $e_D < 1$.

Q29. What is the value of the *MR* when the demand curve is elastic?

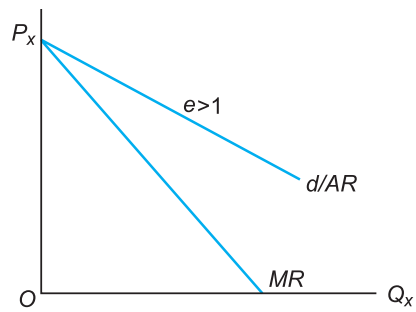

Ans. When demand curve is elastic ($e > 1$), *MR* is positive. The relationship is given by:

$$MR = P(1 - \frac{1}{e})$$

Q30. Comment on the shape of the *MR* curve in case the *TR* curve is a

(*i*) positively sloped straight line

(*ii*) horizontal straight line.

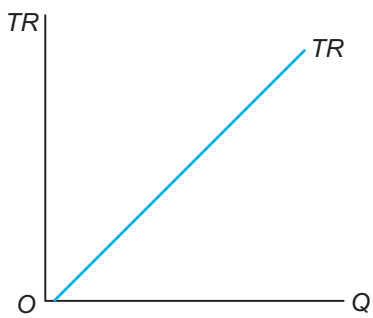

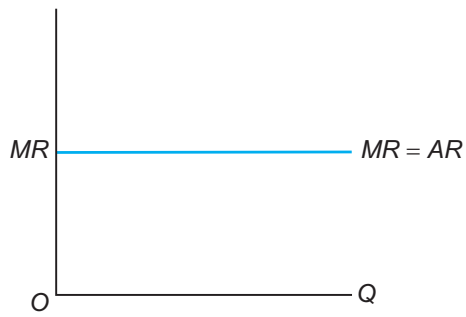

Ans. (*i*) When *TR* curve is positively sloped straight line, *MR* is a horizental line. *MR* coincides with the demand curve. Price or *AR* is constant at each level of output. When *AR* is constant then *MR* is also constant.

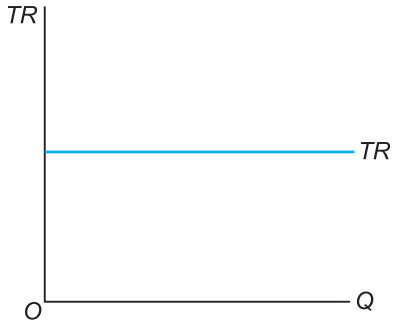

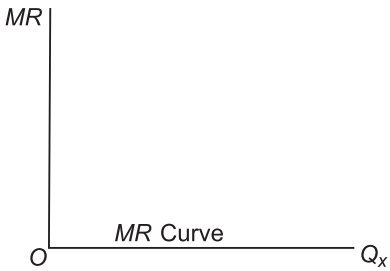

(*ii*) When *TR* is a horizontal straight line, then *MR* is zero. It is because horizontal *TR* means when price falls, quantity demanded rises in the same proportion. Thus, *MR* is zero. *MR* curve coincides with the *x*-axis.

Q31. The market demand curve for a commodity and the total cost for a monopoly firm producing the commodity is given by the schedules below. Use the information to calculate the following:

Units of Quantity	0	1	2	3	4	5	6	7	8
Price (₹)	52	44	37	31	26	22	19	16	13

Units of Quantity	0	1	2	3	4	5	6	7	8
Total Cost (₹)	10	60	90	100	102	105	109	115	125

(*a*) The *MR* and *MC* schedules

(*b*) The quantities for which the *MR* and *MC* are equal

(*c*) The equilibrium quantity of output and the equilibrium price of the commodity

(*d*) The total revenue, total cost and total profit in equilibrium.

Ans. **Revenue Schedules**

Q (Units)	P (₹)	$TR = P \times Q$ (₹)	$MR = \frac{\Delta TR}{\Delta Q}$ (₹)
0	52	0	–
1	44	44	44
2	37	74	30
3	31	93	19
4	26	104	11
5	22	110	6
6	19	114	4
7	16	112	–2
8	13	104	–8

Cost Schedules

Q (Units)	*TC* (₹)	*MC* (₹)
0	10	–
1	60	50
2	90	40
3	100	10
4	102	2
5	105	3
6	109	4
7	115	6
8	125	10

(*b*) For quantity of 6 units, *MR* is equal to *MC*.

(*c*) Equilibrium quantity of output occurs where
$MR = MC$

$\therefore$ Equilibrium quantity = 6 units

$\therefore$ Equilibrium price = 19

(*d*) $TR = 114$

$TC = 109$

Total profit = $TR - TC$

$= 114 - 109 = 5$

Q32. Will the monopolist firm continue to produce in the short-run if a loss is incurred at the best short-run level of output?

Ans. If the monopolist firm incurs loss in the short-run, then it will stop production in the long-run.

Q33. Explain why the demand curve facing a firm under monopolistic competition is negatively sloped.

Ans. The demand curve of a firm under monopolistic competition is negatively sloped because of product differentiation. The product of the sellers are differentiated but close substitutes of one another. Each seller has some degree of monopoly power of 'Making' the price. But since there are many close substitutes available, the result is downward sloping and elastic demand curve.

Q34. What is the reason for the long-run equilibrium of a firm in monopolistic competition to be associated with zero profit?

Ans. The reason why firm in monopolistic competition earns zero profit in the long-run is free entry and exit of firm. If firm earns super-normal profits in the short-run then new entry will take place in the long-run. If firm is incurring losses in the short-run, then firm will leave in the long-run. The result is zero abnormal profits in the long-run.

Q35. List the three different ways in which oligopoly firms may behave.

Ans. Oligopoly firm may:

(*a*) Cooperate with each other and formally have a contract or written document of their policies.

(*b*) Cooperate with each other but have tacit (informal) understanding.

(*c*) Not cooperate with each other.

Q36. What is meant by prices being rigid? How can oligopoly behaviour lead to such an outcome?

Ans. Rigid prices means that even if cost or demand changes there will be no change in the price of the commodity. Oligopoly behaviour leads to such rigid/ constant/ sticky prices because:

(*a*) firm have fair and satisfactory profit margin in the price. Small changes in cost and demand get adjusted in the profit margin.

(*b*) The unit of changing prices in terms of printing new price lists, advertising cost, cost of informing the consumers, etc. is more. It discourages the firms to make changes in the price.

(*c*) Firms fear rival firm's reactions. Firms are guided by long-term objectives and do not want to change the prevailing price.

❑❑

Practice Papers

Based on CBSE Latest Question Paper Design

PRACTICE PAPER–1

Time: 3 Hours **Maximum Marks: 80**

General Instructions:

1. *All questions in both the sections are compulsory.*
2. *Marks for questions are indicated against each.*
3. *Question Nos.* **1-4** *and* **13-16** *are very short answer questions carrying* **1** *mark each. They are required to be answered in one sentence each.*
4. *Question Nos.* **5-6** *and* **17-18** *are short answer questions carrying* **3** *marks each. Answers to them should normally not exceed* **60** *words each.*
5. *Question Nos.* **7-9** *and* **19-21** *are also short answer questions carrying* **4** *marks each. Answers to them should normally not exceed* **70** *words each.*
6. *Question Nos.* **10-12** *and* **22-24** *are long answer questions carrying* **6** *marks each. Answers to them should normally not exceed* **100** *words each.*
7. *Answers should be brief and to the point and the above word limits should be adhered to as far as possible.*
8. *Questions marked star (*) are value based questions.*

Section A

1. In which market form are the average and marginal revenue of a firm always equal? 1

***2.** Government gives Minimum Support Price to farmers. Explain the value it reflects. 1

3. Elasticity of supply is given by the formula: 1

(*a*) $\frac{\Delta Q}{\Delta P} \cdot \frac{P}{Q}$ (*b*) $\frac{\Delta P}{\Delta Q} \cdot \frac{Q}{P}$

(*c*) $\frac{\Delta Q}{\Delta P} \cdot \frac{Q}{P}$ (*d*) $\frac{\Delta Q}{\Delta P}$

4. What is budget line? 1

5. Prove that indifference curve is convex to the origin. 3

6. What are the reasons behind diminishing returns to a factor? 3

or

What changes will take place in marginal revenue when:

(*a*) Total revenue increases at an increasing rate?

(*b*) Total revenue increases at a diminishing rate?

7. Distinguish between rise in quantity supplied (expansion of supply) and increase in supply with the help of diagrams. 4

8. State the factors that causes rightward shift in the supply curve of a commodity. 4

9. What is the relationship between slope and elasticity of demand? 4

or

Explain the characteristics of monopolistic competition. Why is the demand curve facing a seller under monopolistic competition generally more elastic than the demand curve facing a monopolist? 4

or

How is $P = d = MR$ under perfect competition?

10. Complete the following table: 6

Output (Units)	Average Fixed Cost (₹)	Marginal Cost (₹)	Total Cost (₹)
1	.....	.....	.....
2	.....	10	82
3	20	8	.....
4	.....	.....	99
5	12	10	.....

11. Give reasons, state whether the following statements are true or false: 6

(*a*) A producer is in equilibrium when marginal cost and marginal revenue are equal.

(*b*) The difference between average total cost and average variable cost decreases with decrease in the level of output.

(*c*) When marginal cost rises, average cost will also rise.

12. For a consumer to be in equilibrium, why must marginal rate of substitution be equal to the ratios of prices of the two goods? 6

or

From the marginal utility theory, derive the relationship between *TU* and *MU*.

Note. (Q. No. 13 to 24 related to Section–B are in other book—Saraswati Introductory Macroeconomics)

❑❑

PRACTICE PAPER–2

Time: 3 Hours **Maximum Marks: 80**

General Instructions:

1. *All questions in both the sections are compulsory.*
2. *Marks for questions are indicated against each.*
3. *Question Nos.* **1-4** *and* **13-16** *are very short answer questions carrying* **1** *mark each. They are required to be answered in one sentence each.*
4. *Question Nos.* **5-6** *and* **17-18** *are short answer questions carrying* **3** *marks each. Answers to them should normally not exceed* **60** *words each.*
5. *Question Nos.* **7-9** *and* **19-21** *are also short answer questions carrying* **4** *marks each. Answers to them should normally not exceed* **70** *words each.*
6. *Question Nos.* **10-12** *and* **22-24** *are long answer questions carrying* **6** *marks each. Answers to them should normally not exceed* **100** *words each.*
7. *Answers should be brief and to the point and the above word limits should be adhered to as far as possible.*
8. *Questions marked star (*) are value based questions.*

Section A

1. What is the effect of Rent Control Act on landlords and tenants? State the value it reflects. 1

***2.** In Marginal utility theory, marginal utility of money: 1

(*a*) Rises (*b*) Constant

(*c*) Falls (*d*) Rises and then falls

3. Theory of distribution studies the problem of: 1

(*a*) What goods to produce and how much to produce

(*b*) How to produce

(*c*) For whom to produce

(*d*) All of the above

4. Explain the problem of what to produce. 1

5. How does *TU* change with the change in *MU* of a commodity? Explain. 3

6. What are two types of production function? 3

or

Explain the relationship between total revenue and marginal revenue with the help of a revenue schedule.

7. A new technique of production reduces the marginal cost of producing stainless steel. How will this affect the supply curve of stainless steel? 4

8. What happens to the consumer's equilibrium when MRS is not equal to the ratio of price of two goods $\left(\frac{Px}{Py}\right)$? Explain. 4

9. Why is the average revenue curve of a monopoly firm less elastic than the average revenue curve of a firm under monopolistic competition? Explain. 4

or

Explain price ceiling and its effects.

10. Compute *TVC* and *AVC* from the following table: 6

Output (Units)	0	1	2	3
TC (₹)	50	150	230	290

or

Complete the following table:

Output (Units)	**Average Revenue (₹)**	**Marginal Revenue (₹)**	**Total Revenue (₹)**
1	.....	15	.....
2	.....	.....	26
3	11	.....	.....
4	.....	3	.....

11. Explain with the help of diagrams the effect of the following changes on the demand of a commodity: 6

(*a*) Fall in the price of a complementary good.

(*b*) Rise in the income of its buyers.

12. The following table shows the total revenue and total cost schedules of a competitive firm. Determine the level of output at which the producer will be in equilibrium. Use the MC and MR approach. Give reasons for your answer. 6

Output sold (Unit)	*TR* (₹)	*TC* (₹)
0	0	5
1	5	7
2	10	10
3	15	15
4	20	21
5	25	28
6	30	38
7	35	50

Note. (Q. No. 13 to 24 related to Section–B are in other book—Saraswati Introductory Macroeconomics)

❑❑

PRACTICE PAPER–3

Time: 3 Hours **Maximum Marks: 80**

General Instructions:

1. *All questions in both the sections are compulsory.*
2. *Marks for questions are indicated against each.*
3. *Question Nos.* **1-4** *and* **13-16** *are very short answer questions carrying* **1** *mark each. They are required to be answered in one sentence each.*
4. *Question Nos.* **5-6** *and* **17-18** *are short answer questions carrying* **3** *marks each. Answers to them should normally not exceed* **60** *words each.*
5. *Question Nos.* **7-9** *and* **19-21** *are also short answer questions carrying* **4** *marks each. Answers to them should normally not exceed* **70** *words each.*
6. *Question Nos.* **10-12** *and* **22-24** *are long answer questions carrying* **6** *marks each. Answers to them should normally not exceed* **100** *words each.*
7. *Answers should be brief and to the point and the above word limits should be adhered to as far as possible.*
8. *Questions marked star (*) are value based questions.*

Section A

***1.** Government has enacted consumer protection act for protecting the rights of consumers. State the value it reflects. 1

2. What kind of relationship exists between demand for a good and price of its substitute goods? 1

(*a*) Direct (*b*) Inverse

(*c*) No effect (*d*) Can be direct or inverse

3. In Marginal utility theory, marginal utility of money: 1

(*a*) Rises (*b*) Constant

(*c*) Falls (*d*) Rises and then falls

4. State the law of demand. 1

5. What do you understand by returns to a factor? State the reasons for diminishing returns to a factor. 3

or

What would be the shape of the *AR* curve when total revenue curve is:

(*a*) Positively sloped straight line passing through the origin?

(*b*) A horizontal line?

6. How does availability of substitutes influence its price elasticity of demand? 3

7. Explain what happens to the profit in the long-run if the firms are free to enter the industry. 4

8. Using geometric method, compare price elasticity of demand at a price when two straight downward sloping demand curves are parallel to each other. 4

or

Explain the terms:

(*a*) Black Market

(*b*) Rationing

9. Under perfect competition, the seller is a price taker. Under monopoly, he is the price maker. Explain. 4

10. From the following table, calculate total cost and average variable cost at each level of output. 6

Output (Units)	1	2	3	4	5	6
AFC (₹)	60	30	20	15	12	10
MC (₹)	32	30	28	30	35	43

or

Complete the following table:

Output (Units)	**Total Variable Cost (₹)**	**Average Variable Cost (₹)**	**Marginal Cost (₹)**
1	10	.....	.....
.....	.....	8	6
3	27	.....	.....
.....	.....	10	13

11. With the help of demand and supply schedule, explain the meaning of excess demand and its effect on price of a commodity. 6

12. Explain the effects of the following on the market demand of a commodity: 6

(*a*) Change in price of related goods

(*b*) Change in the number of its buyers

Note. (Q. No. 13 to 24 related to Section–B are in other book—Saraswati Introductory Macroeconomics)

❑❑

PRACTICE PAPER–4

Time: 3 Hours **Maximum Marks: 80**

General Instructions:

1. *All questions in both the sections are compulsory.*
2. *Marks for questions are indicated against each.*
3. *Question Nos.* **1-4** *and* **13-16** *are very short answer questions carrying* **1** *mark each. They are required to be answered in one sentence each.*
4. *Question Nos.* **5-6** *and* **17-18** *are short answer questions carrying* **3** *marks each. Answers to them should normally not exceed* **60** *words each.*
5. *Question Nos.* **7-9** *and* **19-21** *are also short answer questions carrying* **4** *marks each. Answers to them should normally not exceed* **70** *words each.*
6. *Question Nos.* **10-12** *and* **22-24** *are long answer questions carrying* **6** *marks each. Answers to them should normally not exceed* **100** *words each.*
7. *Answers should be brief and to the point and the above word limits should be adhered to as far as possible.*
8. *Questions marked star (*) are value based questions.*

Section A

***1.** Government provides subsidy to farmers on fertilizers. Explain the value it reflects. 1

2. Coefficient of elasticity of demand is negative. It means: 1

(*a*) Consumers sometimes buy negative units of a commodity

(*b*) Price and quantity demanded move in same direction

(*c*) Law of demand holds

(*d*) The two goods are complementary to each other

3. What kind of relationship exists between demand for a good and price of its substitute goods? 1

(*a*) Direct (*b*) Inverse

(*c*) No effect (*d*) Can be direct or inverse

4. State the law of supply. 1

5. If $P_X = 4$, $P_Y = 2$, $MRS_{XY} = 1$. Is the consumer in equilibrium? 3

6. Give three assumptions of production possibility frontier. 3

or

Explain 'interdependence among firms' in an oligopoly market.

7. What are the similarities and differences between *TVC* and *MC* curves? 4

8. Give the relationship between *TR*, *AR* and *MR* curve under Monopoly. 4

9. Draw linear supply curve showing different values of elasticity of supply. 4

or

How does tax influence the supply of a good by a firm? Explain.

10. Complete the following table: 6

Output (Units)	*AFC* (₹)	*MC* (₹)	*TC* (₹)
1	.....	.....	.....
2	.....	20	164
3	40	16	.....
4	.....	.....	198
5	24	20	.....

or

Output (Units)	*TVC* (₹)	*AVC* (₹)	*MC* (₹)
1	.....	12	.....
2	20	.....	.....
3	.....	10	10
4	40	.....	.....

11. Explain with the help of diagrams the effect of the following changes on the demand of a commodity: 6

(*a*) a rise in the price of complementary good

(*b*) a rise in the price of substitute good

12. Distinguish between change in quantity supplied and change in supply. 6

Note. (Q. No. 13 to 24 related to Section–B are in other book—Saraswati Introductory Macroeconomics)

❑❑

PRACTICE PAPER–5

Time: 3 Hours **Maximum Marks: 80**

General Instructions:

1. *All questions in both the sections are compulsory.*
2. *Marks for questions are indicated against each.*
3. *Question Nos.* **1-4** *and* **13-16** *are very short answer questions carrying* **1** *mark each. They are required to be answered in one sentence each.*
4. *Question Nos.* **5-6** *and* **17-18** *are short answer questions carrying* **3** *marks each. Answers to them should normally not exceed* **60** *words each.*
5. *Question Nos.* **7-9** *and* **19-21** *are also short answer questions carrying* **4** *marks each. Answers to them should normally not exceed* **70** *words each.*
6. *Question Nos.* **10-12** *and* **22-24** *are long answer questions carrying* **6** *marks each. Answers to them should normally not exceed* **100** *words each.*
7. *Answers should be brief and to the point and the above word limits should be adhered to as far as possible.*
8. *Questions marked star (*) are value based questions.*

Section A

***1.** Government gives old age pension to the citizens of the country who are in the age group of 60 years and above and who have none to support or maintain them. What value does it reflect? 1

2. Short-run production function means: 1

(*a*) At least one factor is in fixed supply

(*b*) Two factors are in fixed supply

(*c*) All factors are in fixed supply

(*d*) One factor is in variable supply

3. When *TP* is maximum, *MP* is: 1

(*a*) Falling (*b*) Negative

(*c*) Zero (*d*) Maximum

4. Explain product differentiation feature of monopolistic competition. 1

5. Define and draw a production possibility curve. What does the movement along this curve show? 3

or

Explain the central problem of "How to produce".

6. Distinguish between substitute goods and complementary goods. 3

7. State three features of Oligopoly. 4

8. Explain relationship between *TR*, *AR* and *MR* curves under perfect competition. 4

9. A consumer consumes only two goods X and Y. Her money income is ₹ 24 and the prices of goods X and Y are ₹ 4 and ₹ 2 respectively. 4

Based on this information answer the following questions:

(*a*) Can the consumer afford a bundle 4X and 5Y? Explain.

(*b*) What will be the MRS when the consumer is in equilibrium?

or

Prove that straight upward sloping supply curve originating from origin has unitary elasticity.

10. State whether the statements are true or false. Give reasons for your answers: 6

(*a*) When equilibrium price of a good is more than its market price there will be competition among the buyers.

(*b*) The difference between average total cost and average variable cost decreases with decrease in the level of output.

11. Prove that elasticity of demand on a linear demand curve varies from infinity on *y-axis* to zero on x-axis. 6

or

Differentiate between increase and decrease in supply.

12. On the basis of the information given below, determine the level of output at which the producer will be in equilibrium. Use the marginal cost-marginal revenue approach. Give reasons for your answer: 6

Output (in units)	**Average Revenue (₹)**	**Total Cost (₹)**
1	7	07
2	7	15
3	7	22
4	7	28
5	7	33
6	7	40
7	7	48

Note. (Q. No. 13 to 24 related to Section–B are in other book—Saraswati Introductory Macroeconomics)

❑❑

PRACTICE PAPER–6

Time: 3 Hours **Maximum Marks: 80**

General Instructions:

1. *All questions in both the sections are compulsory.*
2. *Marks for questions are indicated against each.*
3. *Question Nos.* **1-4** *and* **13-16** *are very short answer questions carrying* **1** *mark each. They are required to be answered in one sentence each.*
4. *Question Nos.* **5-6** *and* **17-18** *are short answer questions carrying* **3** *marks each. Answers to them should normally not exceed* **60** *words each.*
5. *Question Nos.* **7-9** *and* **19-21** *are also short answer questions carrying* **4** *marks each. Answers to them should normally not exceed* **70** *words each.*
6. *Question Nos.* **10-12** *and* **22-24** *are long answer questions carrying* **6** *marks each. Answers to them should normally not exceed* **100** *words each.*
7. *Answers should be brief and to the point and the above word limits should be adhered to as far as possible.*
8. *Questions marked star (*) are value based questions.*

Section A

***1.** Government intends to establish new educational and training institutes. What value does it reflect? 1

2. TC curve is _____ shaped starting from _____ . 1

(*a*) Inverse–*S*, origin (*b*) Inverse–*S*, total fixed cost level

(*c*) Straight line, average fixed cost level (*d*) Straight line, total fixed cost level

3. Veblan good is 1

(*a*) Good of status (*b*) Consumed by very high income group

(*c*) Like diamonds (*d*) All of the above

4. State the problem of 'how to produce' with an example. 1

5. State three properties of indifference curve. 3

or

Explain the concept of marginal rate of substitution.

6. Total fixed cost of a firm is ₹ 12. Given below is its marginal cost schedule. Calculate total cost and average variable cost for each level of output. 3

Output (Units)	1	2	3	4	5	6
MC (₹)	9	7	2	4	8	12

7. Write the difference between monopoly market and oligopoly market. 4

8. Why does AR and MR curve start from the same point on the *y*-axis? 4

9. At a price of ₹ 8 per unit, the quantity supplied of a commodity is 200 units. Its price elasticity of supply is 1.5. If its price rises to ₹ 10 per unit, calculate its quantity supplied at new price. 4

or

Distinguish between fixed cost and variable cost. Give 2 examples for each.

10. Explain the law of variable proportions. Use diagram. 6

or

What is meant by returns to a factor? State the law of diminishing returns to a factor.

11. Explain producer's equilibrium using a schedule. Use MR and MC approach. 6

12. Explain with the help of a diagram the effect of rightward shift of the supply curve of a commodity on its equilibrium price and quantity. 6

Note. (Q. No. 13 to 24 related to Section–B are in other book—Saraswati Introductory Macroeconomics)

❑❑

PRACTICE PAPER–7

Time: 3 Hours **Maximum Marks: 80**

General Instructions:

1. *All questions in both the sections are compulsory.*
2. *Marks for questions are indicated against each.*
3. *Question Nos.* **1-4** *and* **13-16** *are very short answer questions carrying* **1** *mark each. They are required to be answered in one sentence each.*
4. *Question Nos.* **5-6** *and* **17-18** *are short answer questions carrying* **3** *marks each. Answers to them should normally not exceed* **60** *words each.*
5. *Question Nos.* **7-9** *and* **19-21** *are also short answer questions carrying* **4** *marks each. Answers to them should normally not exceed* **70** *words each.*
6. *Question Nos.* **10-12** *and* **22-24** *are long answer questions carrying* **6** *marks each. Answers to them should normally not exceed* **100** *words each.*
7. *Answers should be brief and to the point and the above word limits should be adhered to as far as possible.*
8. *Questions marked star (*) are value based questions.*

Section A

***1.** What value does the government policy to surrender to your LPG subsidy reflect? 1

2. *AR* is always equal to _____. 1

(*a*) Revenue (*b*) Price

(*c*) Cost (*d*) Profit

3. Factor which affects market demand but not individual demand can be: 1

(*a*) Number of consumers in the market

(*b*) Age and sex composition of population

(*c*) Distribution of income

(*d*) All of the above

4. Explain the meaning of opportunity cost. 1

5. When the price of a good rises from ₹ 5 per unit to ₹ 6 per unit, its demand fall from 20 units to 10 units. Compare expenditures on the good to determine whether demand is elastic or inelastic. 3

6. Given the market price of a good, how does a consumer decide as to how many units of that good to buy? Explain. 3

or

For one commodity explain consumers equilibrium with the help of a schedule.

7. Suppose there is technology improvement is our country. How does it affect production possibilities in our country? 4

8. Explain three features of Perfect Competition. 4

or

Find the maximum profit position from the following data:

Output (Units)	TR (₹)	TC (₹)
1	10	12
2	18	20
3	24	24
4	21	36
5	18	50

Is the maximum profit level normal or abnormal? Give reason for your answer.

9. What will be the price elasticity of supply at any point on a straight line curve if: 4

(*a*) Supply curve intersects on x-axis in its negative range?

(*b*) Supply curve intersects on x-axis in its positive range?

(*c*) Supply curve passes through the origin?

10. What will be the effect of the following changes in total revenue or marginal revenue? 6

(*a*) Average revenue is constant.

(*b*) Total revenue increases at a constant rate.

11. Explain producer's equilibrium through MR and MC schedule and conditions. 6

12. How is the equilibrium price of a good determined? Explain with the help of a diagram a situation when both demand and supply curves shift to the right but equilibrium price remains the same. 6

or

Explain the implications of the following:

(*a*) The feature of free entry and exit of the firms under perfect competition.

(*b*) Only one seller in the market.

Note. (Q. No. 13 to 24 related to Section–B are in other book—Saraswati Introductory Macroeconomics)

❑❑

Project Work

1. A report on demographic structure of your neighbourhood.
2. Changing consumer awareness amongst households.
3. Dissemination of price information for growers and its impact on consumers.
4. Study of a cooperative institution: milk cooperatives, marketing cooperatives, etc.
5. Case studies on public private partnership, outsourcing and outward Foreign Direct Investment.
6. Global warming.
7. Designing eco-friendly projects applicable in school such as paper and water recycle.
8. Cartels
9. Price Discrimination
10. Monopolistic Competition and Social Waste
11. Oligopolistic Firms in a Prisoner's Dilemma
12. Case Study of Cartel—Organisation of Petroleum Exporting Countries (OPEC)
13. Minimum Wage Law
14. Rent Control Act
15. Elasticity of Demand—Case Study of Newspaper
16. Minimum Support Price
17. Price Effect and Indifference Curve
18. Geometric Method of Finding Point Elasticity of Demand
19. Equilibrium Under Monopoly
20. Comparison of Price and Output Under Monopoly and Perfect Competition

Project-1: A report on demographic structure of your neighbourhood.

Introduction. Demographic structure is an important aspect of any socio-economic survey and it is important for all developmental activities.

Objective: This survey and the resultant report will help to relate the theoretical aspects read by you in economics textbooks with the real situation. There are many dimensions that must be taken care of while conducting any survey and reporting the findings of such a survey. These include:

(i) Scope and objective of the survey.

(ii) Selecting a representative sample from the population. Representative here means that the sample chosen should be reflective of all the features and characteristics of the population from which it is taken.

(iii) Finalisation and pretesting of the questionnaire.

(iv) Collection of data.

(v) Analysis and Report writing.

Steps of survey. For conducting such a survey, follow these steps:

1. Choose a locality of your interest and take a sample of about 40 to 50 households. Make sure that the households are not homogeneous. That is, the households chosen must be a mixed basket of rich, poor, lower-middle class and upper-middle class families.
2. Make a questionnaire taking into account the fact that the alternate responses to the questions should cover all the expected choices of the respondents.
3. Demographic features include gender, age, knowledge of languages, disabilities, employment status, and many more things. You should include all these features in the questions of the questionnaire.
4. Patterns of consumption of the households are analysed by using the data and information on their expenditure on different commodities. In theory, we say that marginal propensity to spend by the poor people tend to be more as compared to the rich people. Also, expenditure on comforts and luxuries increases as income rises. So, these theoretical aspects can be verified from the observations and findings of the survey. The expenditure can be depicted as the proportion of income spent on various items of necessities, luxuries and comforts.
5. The occupational structure of a society reveals the distribution of people among different occupations or economic activities. The study of occupational struture is sociologically an important aspect because of its effects on social class and other forms of social inequality. Different occupations in which the people in a locality may be involved can be teaching, financial services, professionals, agriculture, industries, etc.

The consumption patterns are directly influenced by the type of economic activity in which the earning member of the household is engaged. Similarly the demographic characteristics like education, family size, age-group, etc., in turn affect the consumption choices and the work-type or the occupation of the people in the household.

After collection of data, the next step is to compile and organise the data so that the analysis of the facts and findings can be done. For easy interpretation of the data, use of statistical tools like tables, graphs, pie charts, etc., can be made. The data is interpreted to arrive at conclusions relevant to the objectives with which the survey was conducted. The report of the survey is then drafted.

The report should cover topics like:

Report Writing. The report should cover topics like:

(i) Reasons, scope and objectives of the survey.
(ii) Acknowledgement to all those who provided assistance in conducting the survey.
(iii) Kind of data collected and the tools used therein.
(iv) Processing of data.

Project-2: Changing consumer awareness amongst households.

Introduction. Through this project, the students intend to find out the level of consumer awareness amongst household of their locality by conducting a survey and analysing its results. The findings will show how many people are well aware of consumer rights. Further, the survey will also enable to find out the methods through which awareness can be widely spread, *e.g.*, What are their rights, Is there any violation of such rights and What are the remedies available to them.

Objective: Based upon the introduction above, students can pointwise list down the objectives of the project including the fact that the level of consumer awareness is changing day by day.

Scope. Here the students can mention that how this project/survey will bring awareness among the people.

Population Size. Depending upon the number of households, students can decide the favourable number of respondents. Ideally it should be at least 50 households.

Source of Data Collection. In the present project it will be primary data which will be collected through administering the questionnaire.

Method of Data Collection. For the sake of convenience, students can opt for sample survey.

Questionnaire. A sample questionnaire is given below for the students. They can prepare their own questionnaire based on this. The students are advised to pretest the questionnaire before administering it to the entire population.

Conducting the Survey/Collection of Data. After marking corrections/removing anamolies from the questionnaire, students can use it to collect data.

Processing, Classifying and Analysing the Collected Data. Now process the data, classify it and analyse the findings. Trace the trends, facts, etc.

Prepare the Project Report. Prepare a detailed report covering the following points.

1. Percentage of people who are conscious about products.
2. Percentage of people who are aware of the consumer rights.
3. How many people reported violation in their rights?
4. To whom did they address their grievances?
5. What were the outcome of their efforts?
6. How many consumers resorted to legal measures?

Likewise the students can analyse the data and bring out the concrete facts about the awareness of consumer rights. They can fetch many more interpretations according to their wisdom.

Presentation. Students can also make a power point presentation and present it in front of the whole class.

Specimen Questionnaire
Section-A
Personal Information

1. Name ..... 1. (*a*) Male/Female .....
2. Address..... State .....
3. Age/Date of birth .....
4. Marital Status Married/Unmarried/Divorcee/Widow
5. Marriage Anniversary .....
6. Education .....
7. Employed/Unemployed .....
8. If Employed, Please state your Profession .....
9. Monthly Income .....
10. Do you own (*a*) Car (*b*) Credit card (*c*) Own house

(Mark ✓whichever applies)

11. Phone Number .....
12. Mobile Number .....
13. E-mail ID .....

Section-B
Survey Oriented Questions
(Please tick ✓ as appropriate)

	Yes	No
1. Who purchase all the household goods, you or your spouse?	☐ Self	☐ Spouse
2. Are you a brand conscious consumer?	☐	☐
3. Where do you purchase goods from Local Grocer ☐ Branded store ☐ Mall ☐ Others ☐ ---------- (please specify)		
4. Do you examine MRP before buying?	☐	☐
5. Do you get commodities on lesser price than MRP?	☐	☐
6. Do you check the quality of the commodity?	☐	☐
7. Do you check ingredients of the product at the time of purchase?	☐	☐
8. Do you check the expiry date of the products while purchasing?	☐	☐

9. Do you compare prices of commodities from alternative sources/ outlets? ☐ ☐
10. Have you ever come across adulterated products? ☐ ☐
11. Have you ever purchased any spurious item? ☐ ☐
12. If your answer to Q.No. 10 and 11 is Yes, then have your ever logded a complaint with the store/outlet? ☐ ☐
13. Did you receive a favourable response? ☐ ☐
14. Are you aware of the consumers' rights? ☐ ☐
15. Have you ever found any complacency in the attitude of the store/ outlet owner? ☐ ☐
16. Are you aware of the legal remedies available to the consumers? ☐ ☐
17. Are you aware of the consumer court for redressal of consumer's grievances? ☐ ☐
18. Have you ever lodged any complaint in consumer court/any other statutory body? ☐ ☐
19. If answer to the above question is yes then, were you satisfied with the judgement? ☐ ☐
20. Would you like to be associated with an NGO to take up such grievances and provide assistance and guidance? ☐ ☐
21. Any suggestion that you would like to give to bring awareness among other people.

    .....
22. From where do you get information about consumer awareness:

    (*a*) Newspaper (*b*) TV (*c*) Radio (*d*) Other ..... (Please specify the medium)

Project-3: Dissemination of price information for growers and its impact on consumers.

Introduction. Price is the most sensitive factor for any industry. Change in the price has a direct impact on manufacturer, seller and consumer. Today Indian economy is facing Cost-push Inflation.

Objective: To study the impact of inflation on manufacturers as well as consumers.

Inflation–Meaning. Inflation is the increase in general prices due to increase in the prices of factors of production. This leads to the fall in purchasing power of money and increase in product price.

Causes of Inflation. Today the common reason of inflation is rising production costs, which leads to an increase in the price of the final product. For example, if raw materials increase in price, this leads to the cost of production increasing, this in turn leads to the company increasing prices to maintain its profits. Inflation can also be caused by government taxes put on consumer products. As the taxes rise, suppliers often pass on the burden to the customers. Other factors causing rise in inflation are the rise in wage rates, higher profit margins, higher prices of oil, gas, excise duties and the increase in the utility tariffs. These all have an inflationary impact on the economy.

Impact of Inflation on Growers. The adverse effects of inflation on production are stated below:

1. **Wrong Allocation of Resources.** Inflation disrupts the smooth working of the price mechanism, creates rigidities and results in wrong allocation of resources.
2. **Reduces Saving.** Inflation adversely affects saving and capital accumulation. When prices increase, the purchasing power of money falls, which means more money is required to buy the same quantity of goods. This reduces saving.
3. **Discourages Foreign Capital.** Inflation not only reduces domestic saving, but also discourages the inflow of foreign capital into the country. If the value of money falls considerably, it may even drive out the foreign capital invested in the country.
4. **Encourages Hoarding.** When prices increase, hoarding of larger stocks of goods become profitable. As a consequence of hoarding, available supply of goods in relation to increasing monetary demand decreases. This results in black marketing and causes further price-spiral.
5. **Encourages Speculation Activities.** Inflation promotes speculative activities on account of uncertainty created by continually rising prices. Instead of earning profits through genuine productive activity, businessmen find it easier to make quick profits through speculative activities.
6. **Reduces Volume of Production.** Inflation reduces the volume of production because (*a*) capital accumulation slows down and (*b*) business uncertainty discourages entrepreneurs from taking business risks in production.

7. **Affects Pattern of Production.** Inflation adversely affects the pattern of production by diverting the resources from the production of essential goods to that of non-essential goods or luxuries because the rich, whose incomes increase more rapidly, demand luxury goods.
8. **Quality Falls.** Inflation creates a sellers market in which sellers have command on prices because of excessive demand. In such a market, any thing can be sold. Since the producer's interest is only higher profits, they will not care for the quality.

Secondary Data.

The table below provides an indication of the inflation rates of India in the last ten years:

April 2003	5.12%
April 2004	2.23%
April 2005	4.96%
April 2006	4.65%
April 2007	6.67%
April 2008	7.81%
April 2009	8.70%
April 2010	13.33%
April 2011	9.41%
April 2012	10.22%

Source: *Internet*

It can be seen that inflation rate has doubled in the last ten years in India.

Impact on Consumer.

- Inflation always hurts ones' standard of living.
- Rising prices mean more expenditure, less real income and less saving.
- If income increases at a slower rate as inflation, the standard of living declines even if one makes more. So, it is the root cause in making and affecting economy and people of the country poor.
- The future monetary value of your savings is declining.
- People in anticipation of further price hike, buy more and more at current prices. This causes demand-pull inflation.

Remedy to Inflationary Pressure. If we want to control inflation we shall have to inflict strict control over the supply of money and evading any relaxation to the supply of money. This is the most apt way whereby we can control inflation effectively and keep the economy of the country in a strong and stable position.

Project-4: Study of a cooperative institution: milk cooperatives, marketing cooperatives, etc.

Introduction. India is the largest producer of milk in the world from 11 million tonnes in 1950-51, the production has increased to 121.84 million tonnes in 2010-11.

The successful production and marketing of milk and related products largely owes to the cooperative societies which have functioned efficiently and effectively and have given substantial growth momentum to this movement. The cooperative societies which are spread all across the country have become an important secondary source of income for millions of rural families and has assumed an important role in providing employment and income generating opportunities.

Milk cooperatives have procured 26.211 million metric tonnes milk in 2010-11 of the total national production of 166 million metric tonnes. There are a number of cooperative institutions engaged in the trading of milk which are successfully working.

For the present project we are taking up the milk cooperative "Kaira District Cooperative Milk Producer's Union Limited" for the detailed study.

Background. Kaira District Cooperative Milk Producer's Union Limited (KDCMPUL).

It is the first ever cooperative milk producer. Union was incorporated in 1946 in the Kheda district of Gujarat. Its founding chairman was a social worker Tribhoran Das Patel. Its success also known as Anand pattern led to creation of District Cooperative Milk Producers Union at every district. By June 1948 the KDCMPUL had started pasturizing milk of Bombay Milk Scheme.

In 1970 it started White Revolution in India. It popularly came to be known as Amul Dairy after its brand name.

Modus Operandi. Amul Dairy procures milk from around 1,163 member village cooperative societies (VCS) which consist of 6.35 lakh farmers which hold the entire shareholding of Amul.

Capacity. It has total milk producing capacity of 7.30 lakh metric tonns per annum.

Owned by. It is owned by Village Cooperative Society (VCS) having 1163 member villages.

Expanding Suppliers Base and Product Portfolio.

(*a*) Suppliers base has increased from 1113 member to 1163 member VCS from FY 2008 to FY 2011.

(*b*) Milk procurement has increased @ 8.70% during same period to 52 crores kg from 6.35 lakhs.

Strong Pricing Paid as seen higher price paid to members VCS. It has been the primary objective of the Dairy Processing Unions (DPUs) to pass on the maximum possible benefits to the members of VCS. The price paid in recent financial years are as follows:

Financial Year	Price Paid to Farmers
2008-09	298/ kg fat
2010-11	391/kg fat
2011-12	428/kg fat

Liquidity Position. Its financial position is comfortable as it has maintained an average fixed deposit balance of around ₹ 50 crores for 12 months for the period ended 30 Sep 2011.

It had a bank balance of ₹ 144 cr as on 31 March 2011.

Geographically Diversified Revenue Stream. It caters to entire Gujarat, it even supplies to Kolkata, Pune and Mumbai through its satellite dairies and packaging stations.

Cooperative Structure and Entry Barrier for Private Players. Its cooperative structure is its strength which deters entry of private players. It is based on the fact that the farmer members who are supplier of milk are also the owners of D.P.Us.

Prospects. With modern manufacturing facilities, large supply base, diversified product mix and a strong market entity, it dominates dairy market with its brand 'Amul'.

Source: Credit Analysis and Research Limited Report.

Project-5: Case studies on public private partnership, outsourcing and outward Foreign Direct Investment.

Public Private Partnership–Meaning. The Government of India defines Public Private Partnership as:

"An arrangement between a government / statutory entity / government owned entity on one side and a private sector entity on the other, for the provision of public assets and/or public services, through investments being made and/or management being undertaken by the private sector entity, for a specified period of time, where there is well defined allocation of risk between the priva te sector and the public entity and the private entity receives performance linked payments that conform (or are benchmarked) to specified and pre-determined performance standards, measurable by the public entity or its representative. "

In projects that are aimed at creating public goods like in the infrastructure sector, the government may provide a capital subsidy in the form of a one-time grant, so as to make it more attractive to the private investors. In some other cases, the government may support the project by providing revenue subsidies, including tax breaks. These schemes are sometimes referred to as PPP, P3 or P3.

Objective: Government organizations are looking for different ways of sourcing their activities to acquire various benefits. The objective of this project is to understand outsourcing and public-private partnerships (PPPs) as means of sourcing.

Essential Conditions of PPP.

- **Arrangement with private sector entity.** The asset and/or service under the contractual arrangement will be provided by the Private Sector entity to the users.
- **Public asset or service for public benefit.** The facilities/ services being provided are traditionally provided by the Government, as a sovereign function, to the people.
- **Investments being made by and/or management undertaken by the private sector entity.** The arrangement could provide for financial investment and/or non-financial investment by the private sector.
- **Operations or management for a specified period.** The arrangement cannot be in perpetuity. After a pre-determined time period, the arrangement with the private sector entity comes to a closure.
- **Risk sharing with the private sector.** Mere outsourcing contracts are not PPPs.
- **Performance linked payments.** The central focus is on performance and not merely provision of facility or service.
- **Conformance to performance standards.** The focus is on a strong element of service delivery aspect and compliance to pre-determined and measurable standards to be specified by the Sponsoring Authority.

Various Models of PPP.

- Build-operate-transfer (BOT)
- Build-lease-transfer (BLT)

- Design-build-operate-transfer (DBFOT)
- Operate-maintain-transfer (OMT), etc.
- Build-own-operate (BOO)

CASE1: GMR's TERMINAL 3 for DELHI AIRPORT:

A successful PPP model. Underinvestment in airport infrastructure since independence was a major cause for concern. Lack of funds and the expertise to develop and maintain the growing airport infrastructure needs of the country forced the government to invite private players to participate in infrastructure development under Public Private Partnership (PPP). It was in January 2006, that a consortium led by the GMR Group won the bid to develop the airport. Very soon, the PPP initiative yielded results, with two terminals being renovated and one new runway and terminal 1D being opened up for commercial operation. However, revolutionary change, as the experts called it, came about when the T3 was inaugurated on July 3, 2010. At the inauguration of T3, Manmohan Singh (Singh), Prime Minister of India, said, "The Delhi airport has improved its rank sharply in terms of Air Service Quality (ASQ) performance, from 101 in 2007 to 21 in 2010. After the opening of this new terminal we are hopeful that the airport will shortly rank within the first 10 airports of the world."

Outsourcing–Meaning. Outsourcing is the contracting out of an internal business process to a third-party organisation, rather than staffing it internally is common in the modern economy. Outsourcing sometimes involves transferring employees and assets from one firm to another, but not always.

Outsourcing is said to help firms to perform well in their core competencies and mitigate shortage of skill or expertise in the areas where they want to outsource. Outsourcing can offer greater budget flexibility and control. Outsourcing lets organizations pay for only the services they need, when they need them. It also reduces the need to hire and train specialized staff, brings in fresh engineering expertise, and reduces capital and operating expenses.

CASE2: STATE HEALTH SOCIETY, BIHAR: A successful OUTSOURCING model

- **Pathology Centres.** In the government hospitals pathology services to the needy patients were not provided efficiently due to paucity of lab technicians and irregular supplies of reagents required for pathological tests. The State decided to outsource pathological services to reputed private labs in order to improve the pathological services in the government hospitals. Two agencies were selected through tender process. The agencies set up labs at the District hospitals and sample collection centres at the health facilities below district levels. In the State, 407 centres are operational. More than 4 lakh tests have been conducted in the last two years.

- **Radiology.** In the State it has been decided to outsource radiology services in all the government health facilities. About 151 radiology centres have been operationalised. The centers have provided X-ray services to 3.53 lakh patients in the last two years. Ultrasound Facilities in the District Hospitals and Sub-divisional Hospital are also being provided.
- **Hospital Maintenance Services.** The support services for the cleanliness of the hospital's wards and the premises were not up to the mark and the washing of the bed sheets, linen and other apparel were not proper due to paucity of adequate numbers of sweepers and washer- men. Due to recurrent power- cuts, the maintenance of the cold chain of the vaccines was also not proper. Similarly the diet given to the indoor patients were not satisfactory. In order to improve the support services in the hospitals, the State decided to outsource these services to private agencies and NGOs through tender process. The following support services have been outsourced:

1. Maintenance of Hospital Premises
2. Cleanliness of Hospitals
3. Laundry Services
4. 24 hrs. Generator Facility
5. Diet for Indoor Patients

Outsourcing *vs.* PPP. Unlike outsourcing (such as hiring a security or cleaning company to do a job), a PPP entails the private party taking very substantial risk for financing a project's capital and operating costs, designing and building a facility, and managing its operations to specified standards, normally over a significant period of time.

Conclusion. A large number of interrelated factors are found as drivers for selecting the various sourcing arrangements. It is found that the strategic intents underlying the decision to implement a PPP or outsourcing arrangements differ from each other. Outsourcing is mainly used to reduce costs for non-core activities or to gain access to expertise otherwise out-of-reach and, while a shared services arrangement is selected when an organization wants to improve service levels and reduce costs at the same time. Finally, PPPs are focused on developing new and innovative services and seem to accomplish most intents at the expense of higher risks. The intents have relatively subtle differences, compared to how significantly the arrangements differ.

CASE3: Outward FDI

It is now widely acknowledged that outward foreign direct investment (OFDI) can play an important role in cross-border knowledge flows in many industries. The home country tends to benefit from technological learning and knowledge spillovers if it invests in relatively innovation-intensive foreign countries. Also FDI host countries receive knowledge flows as inward FDI brings with it a bundle of knowledge assets in the form of new products, technologies, skills, managerial practices, new capital equipments, etc.

CASE STUDY: Outward FDI (OFDI) by Indian Automotive firms

Indian automotive firms were observed to be early outward investors from Indian economy. Their OFDI activities started since early 1970s. Probably, India's first automotive OFDI project was undertaken in 1972 by the Sah & Sanghi Group operating in the automobile distribution activities. A part of the group company, Bombay Auto Ancillary & Investments Private Limited, entered into a joint venture in Malaysia with about US $0.23 million for 35.7 per cent ownership. The year 1977 saw three Indian joint ventures abroad, one each directed at Malaysia, Kenya and Singapore. Bolton India invested US $0.18 million for 45 per cent equity interest in Auto Ancillaries Limited, Nairobi for manufacturing auto springs for Kenya's motor vehicle assemblers.

Clearly the initial OFDI projects from Indian automotive sector are more into manufacturing activities and involve local partners in host developing countries.

Since the principal mode of their OFDI activities was joint venture, it can be argued that such Indian automotive OFDI has in fact transferred adapted knowledge that these firms have gained in localizing their production in India.

The participation of Indian automotive company in cross-border knowledge flows of intermediate technologies continued in 1980s with a number of new entrants and diversification into developed countries like USA, Germany and Greece. During 1980-89, a total of six Indian companies undertook an aggregate investment of US $0.82 million in 6 overseas joint venture and subsidiaries. OFDI during 1980s represents a group of new Indian automotive firms like Ashok Leyland, Bajaj, Autolite India, Mahindra & Mahindra and Scooters India joining overseas investment activities.

In 1981, Mahindra & Mahindra invested US$ 0.28 million in K.Zaharopoulos – an Athens-based Greek industrial and trading company for 55.47 per cent equity stake.

Case Study of Tata Group and Automotive OFDI

All OFDI activities by Tata Motors so far have been in commercial vehicles segment – trucks and buses, except that of Jaguar Land Rover in 2008 in the passenger car segment. Tata Motors have been producing commercial vehicles since 1954. While they have been producing cars in India since 1991 in foreign collaborations, their car manufacturing operations really started in a significant way in 1999 with '*Indica*' production, an indigenously developed car; by 2007 Tata Motors had rolled over one million passenger cars off the *Indica* platform. The brand name and company name counts a lot in the passenger car segment. Tata Motors have earlier made marketing alliances with MG Rover, UK (starging 2002) and Khondro for the exports of Tata cars and with Rover/Phoenix Ventures for utility vehicles/pick-ups, however, with the sales being under the collaborator's brand name. We believe that the acquisition of Land Rover and Jaguar is going to give Tata Motors the much needed global visibility in the passanger car segment, even though the Tata Motors has announced that the Rover and Jaguar brands would be taken forward.

Project-6: Global Warming.

Global Warming–Meaning. Global warming is the observed and projected increase in the average temperature of the Earth's atmosphere and oceans. From global warming we expect a rise of the average temperature leading to–among other things–melting of glaciers and melting of the polar ice, increase of the mean sea level as well as generally more of extreme weather events and nature disasters like droughts, floods, tornadoes, etc.

Objective: To understand global warming, its impact on earth and mankind and the remedial measures to control its impact.

Global Warming Predictions. According to different assumptions about the future behaviour of mankind, a projection of current trends as represented by a number of different scenarios gives temperature increases of about 3° to 5°C (5° to 9° Fahrenheit) by the year 2100 or soon afterwards. A 3°C or 5° Fahrenheit rise would likely raise sea levels by about 25 meters (about 82 feet).

Factors Contributing to Global Warming. When it comes to knowing more about the causes of global warming, you need to look at the two main causes of global warming–natural causes and man-made causes.

1. Natural Causes of Global Warming (Uncontrollable). These are the causes of global warming that occur naturally over time on our planet, however many people don't take notice of it.

- One of the main natural causes that affect our planet is the release of methane gas from arctic tundra and wetlands. As you may already know, methane is a greenhouse gas and it is a very dangerous type of gas for our environment.
- Large volcanic eruptions can throw so much dust into the sky that the dust acts as a shield to solar radiation and causes a cooling trend in the atmosphere.
- When there are changes in the solar radiation levels it can have some impact on the earth's climate. Increased solar activity can cause short-term warming cycles on the Earth.
- As the Earth spins on it's axis, it does not achieve perfect rotation. It actually wobbles a little, thus alternately exposing the northern and southern latitudes to more and less solar radiation. This wobble in the earth's rotation has been causing changes in the temperature of the atmosphere for many millions of years.

2. Man-made Causes of Global Warming (Controllable). These are the factors made by man which contribute to the global warming. These can be controlled if one is determined to it.

- Man-made pollution and mis-use of fossil fuels is the main cause of global warming. When humans burn fossil fuels, the fossil fuels release a gas called CO_2. Every time you get into your gas powered car you are burning fossil fuels, Industries are one of the biggest contributors of fossil fuel burning.

- Methane is also another cause; when human beings mine coal or drill for oil, methane is released into the atmosphere, and this is another real factor that causes global warming.
- Another very big cause of global warming is over-population on our planet. There are just too many people currently living on our small planet. The amount of food and water it takes to feed everyone is massive. To produce that food there are a lot of factors involved, such as transportation, feeding the livestock, machinery to process the food, etc. These all cause emission of CO_2.
- Humans are also cutting down far too many trees, these are trees that convert our atmospheric CO_2 into oxygen, and we're using the land that we cut the trees down from as property for our homes and buildings. This is probably one of the most important causes of global warming.

Impact of Global Warming. Following are the major threats of global warming to our ecological system:

- **Most places will continue to get warmer,** especially at night and in winter. The temperature change will benefit some regions while harming others — for example, patterns of tourism will shift. The warmer winters will improve health and agriculture in some areas, but globally, mortality will rise and food supplies will be endangered due to more frequent and extreme summer heat waves and other effects.
- **Sea levels will continue to rise for many centuries.** The last time the planet was 3°C warmer than now, the sea level was at least 6 meters (20 feet) higher that submerged coastlines where many millions of people now live, including cities from New York to Shanghai. The rise will probably be so gradual that later generations can simply abandon their parents' homes, but a ruinously swift rise cannot be entirely ruled out.
- **Weather patterns will keep changing** towards an intensified water cycle with stronger floods and droughts. Most regions now subject to droughts will probably get drier (because of warmth as well as less precipitation), and most wet regions will get wetter. In particular, storms with more intense rainfall are liable to bring worse floods. Some places will get more snowstorms, but most mountain glaciers and winter snowpack will shrink, jeopardizing important water supply systems.
- **Ecosystems will be stressed,** uncounted valuable species, especially in the Arctic, mountain areas, and tropical seas, must shift their ranges. Many that cannot will face extinction. A variety of pests and tropical diseases are expected to spread to warmed regions. These problems have already been observed in numerous places.
- **Increased carbon dioxide levels will affect biological systems** independent of climate change. Some crops will be fertilized, as will some invasive weeds (the balance of benefit vs. harm is uncertain). The oceans will continue to become markedly more acidic, gravely endangering coral reefs, and probably harming fisheries and other marine life.

- **Deforestation** and destruction of the rainforests is another one of the pressing global warming issues. By 2030 it is predicted that more than 50 per cent of the rainforest in the Amazon will be severely damaged or destroyed. Losing that much rainforest would cause massive ecological problems and speed up global warming. It could also influence rainfall levels as far as in India, and it would also affect the rest of the world.

Conclusion. There is a widespread argument that the environmental crisis is difficult to manage because of the pressing economic crisis, but this need not be the case. We need to limit the population growth, plant more trees and cut down fewer trees. We need to find an alternative to gasoline, and other fossil fuels. It may require more costs in the beginning to use alternative energy sources, for example, but it will be quickly recovered soon after the beginning of energy generation. Since we can't reduce our population, we need to do what we can to ensure our own survival, and switching from harmful fossil fuels to renewable energy sources is a big step.

Project-7: Designing eco-friendly projects applicable in school such as paper and water recycle.

Eco-Friendly–Meaning. Eco-friendly literally means earth-friendly or not harmful to the environment. This term most commonly refers to products that contribute to green living or practices that help conserve resources like water and energy. Eco-friendly products also prevent contributions to air, water and land pollution. You can engage in eco-friendly habits or practices by being more conscious of how you use resources. **Recycling of used or waste paper is one such initiative.**

Objective: Through this project, students will be able:

- To understand the term eco-friendly,
- To know the measures we can take to become eco-friendly,
- To know the advantages of paper recycling, water recycling, and
- To know the process of recycling paper/water waste at school.

CASE 1: Facts About Recycling of Paper.

- The world's first paper was made from recycled material. Around A.D.105, a Chinese court official used recovered rags and old fishing nets to create the first paper. Recognizing that recycling is good for our environment, the Indian paper industry wants to boost the recovery rate of paper. You can help!
- India produces 14.6 million tones of waste paper every year out of which only 26% gets recovered.
- 60-70% energy savings over virgin paper production.
- Recycled paper uses 55% less water and helps preserve our forests.
- Recycled paper reduces water pollution by 35%, reduces air pollution by 74%, and eliminates many toxic pollutants.
- Recycling of waste paper creates more jobs.
- For every tonn of paper used for recycling the savings are:
  - at least 30,000 litres of water
  - 3000 - 4000 KW electricity (enough for an average 3 bedroom house for one year)
  - 95% of air pollution reduced.

Recycled Fibre Facts. Compared to virgin paper, Recycled Paper:

- Reduces demand on forests
- Uses less total energy
- Produces fewer toxic releases
- Uses less bleach
- Saves water
- Reduces waste that otherwise must be landfilled or incinerated
- Has a fibre efficiency rate of more than 70%, compared to 23-45% for virgin papers

Waste Paper Recycling Process.

Recycling paper is the process of taking used paper products and creating new paper products from them.

STEP 1. Collection of Scrap Paper

Paper suitable for recycling is called "scrap paper", often used to produce new paper or molded pulp packaging. The collection of scrap paper and board such as old corrugated containers, old magazines, old newspapers, office paper, old notebooks, etc is the first step in the recycling process.

STEP 2. Pulping of Scrap Paper

Scrap paper is then chopped up and heated, which breaks it down further into strands of cellulose, a type of organic plant material; this resulting mixture is called pulp, or slurry. It is strained through screens, which remove any glue or plastic that may still be in the mixture. It is squashed into pulp and large non-fibrous contaminants are removed (for example staples, plastic, glass, etc.). The fibres are progressively cleaned and the resulting pulp is filtered and screened a number of times to make it suitable for papermaking.

STEP 3. Deinking

The industrial process of removing printing ink from paper fibers of recycled paper to make deinked pulp is called deinking. For certain paper (*e.g.*, graphic paper and hygienic products) ink has to be removed from the recovered paper, *i.e.*, the fibres have to be de-inked to increase the whiteness and purity of the paper. During this stage, the ink is removed in a flotation process where air is blown into the solution. The ink adheres to bubbles of air and rises to the surface from where it is separated. After the ink is removed, the fibre may be bleached, usually with hydrogen peroxide.

STEP 4. Molding of Fibre Pulp into shape

The refined bleached fibres are now strained by squeezing, and set it into shape of your choice. Let it sun dry. Your paper is ready. Paper plates, paper towels, computer and copy paper and even toilet paper can be made using recycled materials.

How Can We Become Eco-Friendly?

- Try to use less paper and use both sides of the sheets.
- Buy recycled paper wherever possible.
- Re-use envelopes – use sticky labels to cover the old address and re-seal the envelope.
- Use used scrap paper for notes, bringing a washable cup for your coffee and using cloth towels for clean ups instead of paper towels.
- Instead of printing off the office e-mails or office memos, do all of your editing before a document is printed and use smaller font with smaller margins to fit more words on each page thus reducing the amount of pages needed.
- If your printer has the option you can also print on both sides of the page.
- Most importantly though, make sure the paper you use finds its way to the recycling center instead of the landfill.
- Turn off lights in empty rooms and use a programmable thermostat so you only heat or cool your home when it is occupied.
- Businesses can also institute such practices, in addition to bigger initiatives, such as company-wide recycling programs to conserve natural resources and telecommuting

for employees, which decreases air pollution and fuel consumption by eliminating daily travel to work.

CASE 2: Facts About Recycling Water.

Water conservation and recycling have become very hot topics as people are becoming more and more environmentally conscious. Recycling water is not something that most people are physically involved in, however understanding water recycling is crucial to being a conscientious consumer. Here are some important facts about recycling water that everyone should know:

- Recycled water comes from sewage, manufacturing waste water and other sources where water is polluted or contaminated. Rather than returning the water to the ground or sea, potentially adding dangerous chemicals and bacteria to the atmosphere, the chemicals are removed, creating water that can be safely used for many purposes.
- In some areas, recycling water is done so efficiently that it is considered potable for drinking and cooking. While this is not the standard across the country, many areas are working toward improving the process of recycling water.
- There are several ways that people can benefit from recycling water. Water can be reused for landscaping or agricultural irrigation and in large scale cleaning ventures, such as car washes and power washing services.
- While the United States is taking great strides in water recycling, there are several other countries that are far ahead of the US in recycling and conservation projects. Australia, Israel and Jordan are the world leaders in recycling water.
- In large forest fires, recycled water is often used for large scale firefighting purposes. This makes recycling water an important task in areas that are prone to such large disasters.
- The average Indian uses 130 litres (approx) of water each day. So, it only stands to reason that replacing at least some of this usage with recycled water will help the world to conserve water. Using properly treated recycled water for even half of the daily usage of one individual would benefit the planet immensely.
- After recycling water that has been treated and cleaned can be used to develop manmade water features or used to improve wetlands. Rather than waiting for rainwater to do the job, recycled water can complete a project or correct an environmental imbalance in a relatively short period of time.
- Recycling water has tremendous benefits for both the planet and its inhabitants. Choose to use recycled water to handle any large tasks around your home or for your business. While there is little that an ordinary citizen can do to recycle water at home, encouraging state and local government to carry out recycling programs in your area can bring results and improve the state of the Earth.

Water Recycling process.

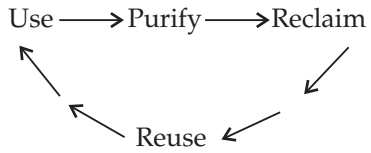

Specifically designed ecosystems used in a school are a combination of constructed wetlands and soil filters, followed by a greenhouse which contains both aquatic and soil filters.

Water recycling takes into account all three phases of use, purification and reclamation of water with the goal of capturing other valuable products, such as nitrogen and phosphorus, in the process. The nitrogen and phosphorus may then be used for fertilizer at a later time. Purified and reclaimed water at school will be reused for toilet flushing, and for irrigation of the landscaping in front of the facility.

❑❑

Project-8: Cartels

Objective: How do Cartels function ?

Cartels as Monopolies

A cartel consists of a group of firms that have explicitly and openly agreed to work together as monopolist. Cartel sets the price that will be charged in a particular market. A cartel also sets production quotas for each firm. The quotas are determined to ensure that price is not driven below the agreed upon level. Cartels are often international. The most widely recognised **example** of a cartel is the Organisation of Petroleum Exporting Countries (OPEC). OPEC is an international agreement among oil producing countries which have succeeded in raising world oil prices far above what they would have been otherwise. *Cartels are illegal in the United States under the provision of the Sherman Antitrust Act passed in 1980.*

Conditions for Cartel's Success

The conditions for cartel's success are:

1. The members should agree on price and production levels and then abide by them.
2. If the potential gains from cooperation are large, cartel members will take initiative and measures to solve their organisational problems.
3. Total demand for the good must not be price elastic.
4. Cartel must control nearly all the world's supply.

If a cartel is formed with the objective of **joint-profit maximisation**, then it will attempt to equalise ***MC = MR*** to obtain *monopoly solution* for the price and output problem.

The firm appoint a **central agency** which has the **powers** to decide:

(*a*) Total quantity to be produced

(*b*) Price at which it must be sold

(*c*) Share of each firm in the total output, and

(*d*) Distribute maximum joint-profit among them.

The authority of the cartel is complete.

Assumptions

1. Let there be four firms in the centralised cartel.
2. Input prices remain constant.
3. All firms produce homogeneous commodities.

Figure 1 shows the model of centralised cartel.

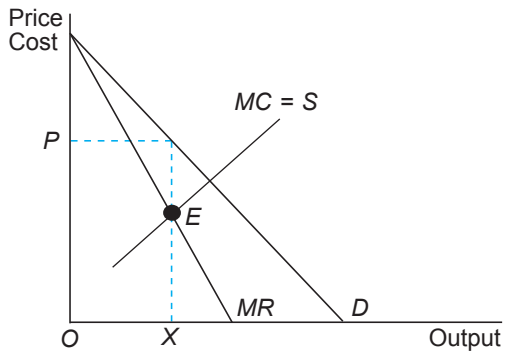

Fig. 1. Centralised Cartel Equilibrium

MC = It is obtained by horizontally summing up the short-run *MC* curves of the four firms. It is the supply curve.

D = The industry's demand curve.

MR = It is the corresponding marginal revenue curve of the industry.

Point *E* = The ***monopoly solution*** which *maximises joint profit* is determined by the intersection of *MC* and the *MR* curves. That is,

$$MC = MR \quad \ldots(1)$$

and slope of MC > **slope of** MR ...(2)

It occurs at point *E* giving the total output as *OX* which will be sold at price *OP*.

The cartel *allocates production* among the four firms as a monopolist would do, *i.e.*, where the *SMC* of the last unit produced by each firm is equal.

The *joint profit* is the sum of profit from the output sold by the four firms. However, the cartel decides the distribution of profits. If the member firms have same size and cost then it is possible that each firm will get equal share in the profits. But if the firms are of different size and cost, then profit distribution will be based on past output, bargaining capacity of the firm, present capacity, etc.

Conclusion

In reality, cartels can rarely achieve maximum joint profits. **William Fellner** gives the following reasons why industry's profits may not be maximised:

1. **Mistakes in the estimation of market demand**

   Each firm believes that elasticity of its demand curve is high due to the existence of perfect substitutes and that of the industry's demand is less. The result is that worng estimation of market demand leads to mistakes in the estimation of the *MR* and hence, in the estimation of price.

2. **Mistakes in the estimation of marginal cost**

   There are mistakes in the estimation of *MC* due to lack of adequate and correct cost data.

3. **Slow process of cartel negotiations**

   Cartel negotiations take a long time due to differences in size, cost and market of the individual firms. By the time an agreement is reached, it renders the initial estimate obsolete.

4. **'Rigidity' of the negotiated price**

   Due to the long time taken by cartel negotiations, once the agreement about price is reached it remains rigid over periods.

5. **The 'bluffing' attitude of some members**

   Bluffing attitude during the bargaining process leads to miscalculation of the real equilibrium price and output.

6. **Desire to build a good public image**

   It will force the members of the cartel to charge a 'fair price' and no the profit-maximising price.

7. **Fear of entry**

   Large profit will attract new firms. The established members/firms prefer to charge a lower price to prevent entry, as they fear that new entrants will wipe away profit.

Project-9: Price Discrimination

Objective: To study why different prices are charged for the same commodity.

The Concept

Price discrimination is the practice of charging different prices from different consumers for the same good or service at the same time. When the monopoly firm practices price discrimination, it is called ***discriminating monopoly.*** The other words for price discrimination are ***'selective pricing' or 'pricing by market segmentation'*** or **'charging what the traffic will bear'.** The cost of production is either the same or it differs by a small margin. Products are basically the same but the producers convince the consumers that the products are different on the basis of different brand name, different packaging, different advertising, etc. We will deal with identical products, produced under same cost and sold at different prices to different consumers.

Conditions for Price Discrimination

The ***conditions*** which are ***essential*** for the implementation of price discrimination are:

1. There should be monopoly or other forms of imperfect competition present in the market. Price discrimination cannot be implemented under perfect competition.
2. There should be two or more markets which can be separated and can be kept separate. If they cannot be kept separate then the consumer can resell the monopoly product in the high priced market.
3. The elasticity of demand in these two or more markets must be different. If coefficient of price elasticity of demand is same in all markets, then price discrimination cannot be implemented.
4. There should be no contact among buyers.
5. The monopolist must have complete control over the supply of the commodity.

Degrees of Types of Price Discrimination

A.C. Pigou has differentiated between **three forms** of price discrimination. These are:

First Degree Price Discrimination

In the first degree, the monopolist behaves as if he sold *each unit of the commodity separately to consumers* and charged the maximum price he could obtain for each unit. By practicing first degree, the monopolist is able to extract from consumers all of the consumer surplus, *i.e.*, consumer surplus is zero. The discriminating monopolist, in first degree, Negotiates individually with each consumer and charges the maximum price he is willing to pay. This is ***'take-it-or-leave-it'*** price discrimination and is, therefore, called ***perfect price discrimination.***

First degree is rare in the real world. If a monopolist wants to practice it, he must have exact knowledge of the demand curve facing his product and charge exactly the same amount the consumer is willing to pay.

Second Degree Price Discrimination

In the second degree, the discriminating monopolist *sets a uniform price per unit for specific quantity of a commodity,* a lower price per unit for a specific additional quantity of the commodity and so on. In this case, the discriminating monopolist is able to extract a large part of the consumer surplus. Second degree is also called ***non-linear pricing.*** Second degree is fairly common in the real world. Public utilities like electricity supply and telephone company practice second degree.

Third Degree Price Discrimination

Third degree price discrimination occurs when *the monopolist charges different prices for the same commodity in different markets or groups*. To practice third degree price discrimination, the monopolist must be able to separate markets or groups and charge them different prices depending upon their coefficient of price elasticity of demand. In the third degree, the monopolist is able to extract a large part of consumer surplus.

Third degree is a normal form of price discriminations which is fairly common. For ***example,*** electric power companies charge higher rates from industrial and commercial users and lower rates from residential areas. The markets are kept separated by different meters.

Another ***example is dumping.*** A nation behaves like a monopolist in its own home market but the demand curve for the monopolist's product in the foreign market is perfectly elastic as substitutes are available from other nations.

Other ***examples*** are discounts for a particular group of people like the bus transport pass for students, senior citizen's discount, army personnel's discount, etc.

The effects of price discrimination are:

1. The discriminating monopolist is able to extract a large part of consumer surplus.
2. The discriminating monopolist's total revenue and total profit will be more.
3. Output sold in the market will increase.

Conclusion

Bad Effects of Price Discrimination

Price discrimination is ***not desirable*** on the following grounds:

1. **Problem of economic allocation of resources**
   Price discrimination leads to *destruction of competition* from rival firms and strengthening of its own power and hence, inefficient and uneconomic allocation of resources.

2. **Maldistribution of goods between consumers**

   Price discrimination causes *discontent and dissatisfaction* among those rich consumers who have to pay higher prices and those poor consumers who have to do without the good because they do not have the required money to buy it.

3. **Dumping**

   In case of *dumping*, higher price is charged in the home market and a lower price in the world market.

Good Effects of Price Discrimination

Price discrimination is ***desirable*** on the following grounds:

1. **It promotes equity**

   When price is raised for the rich section of the society and lowered for the poor section, it has a *redistributive effect*. It reduces the inequalities of income. The poor people can have access to certain essential goods and services, like those of a doctor.

2. **It makes production feasible**

   Certain commodities can be profitably produced only under discriminating monopoly. Price discrimination helps to produce those goods which pure monopolist will not produce.

Project-10: Monopolistic Competition and Social Waste

Objective: How does monopolistic competition lead to waste of society's resources?

Monopolistic competition is a situation in which elements of both perfect competition and monopoly are blended together. It is defined as that market organisation in which there are many firms selling closely related but unidentical commodities.

Monopolistic competition is the most prevailing form of market organisation in the manufacturing sector of an economy. In most of the manufacturing industries, firms sell differentiated products. That is, the products of the firms are neither homogeneous nor perfect substitutes but are differentiated and close substitutes. **Examples** of such goods are-cigarette brands, detergents, soaps, automobiles, T.V. sets, refrigerators, tooth pastes and brushes, textiles, etc.

Assumptions of Monopolistic Competition

The assumptions of **Chamberlin's** monopolistic competition are:

1. **Large Number of Buyers and Sellers:** There are a large number of buyers and sellers of the commodity.
2.

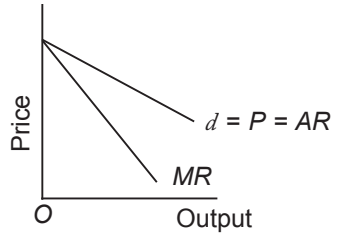

Fig. 1. Elastic Demand Curve under Monopolistic Competition

Product Differentiation: The products of the sellers are differentiated but are close substitutes of one another. Product differentiation can be real or artificial. Its effect is that *sellers can differentiate their products*. This gives the seller some degree of price-making power, which he can exploit. **But there are many close substitutes for each product and thus, a monopolistic firm faces an elastic demand curve as shown in Fig. 1.** The demand curve is the price line or the *AR* curve. The *MR* curve lies below the *AR* curve.

3. **Free Entry or Exit of Firms:** Firms can freely move in and out of a 'group'. In monopolistic competition, the concept of industry is undefined as products are differentiated. Instead of industry, the word **'group'** should be used.
4. **Imperfect Knowledge:** Buyers and sellers do not have perfect or complete knowledge of market conditions. Buyers preferences are guided by advertising and other selling activities undertaken by the sellers.

5. **Selling Cost:** A firm under monopolistic competition incus **selling cost which is the cost of promoting the demand for its product.** *Example* of selling costs are advertisements, window displays, salesman's salaries, etc. The most important form of selling cost in advertising. Advertising can be of three kinds: informative, persuasive and defensive. **Informative** advertising gives information about new product's price, quality, location, supply, etc. It makes market function more effectively. It is a low cost method. Some *examples* of informative advertising are yellow pages, newspapers and magazines. **Persuasive** advertising attempts to persuade consumers of the desirability of the product. The information given about the product may or may not be correct. **Defensive** advertising is undertaken only when the rivals are advertising. It leads to more cost for all firms. It is a wasteful expenditure.
6. **High Transportation Cost:** Cost of transporting the commodity from one place to another place is very high under monopolistic competition.

Product Differentiation and the Demand Curve

Product differentiation means a consumer can distinguish between the product of one producer from that of the other producer. It means that due to some difference in the products, they create a different impression in the mind of the consumer. Product differentiation can be of **two types:**

1. **Real Product Differentiation**

   It occurs when the inherent characteristics of the products are different. Difference in smell, taste and/or quality of inputs are some ways of bringing about real product differentiation.

2. **Artificial Product Differentiation**

   It occurs when the products are basically the same yet the consumer is persuaded, via advertising, good salesmanship, packaging and other selling activities, that the products are different. It is also called **fancied product differentiation**. Difference in design, shape, size, brand name and/or packaging are some ways of bringing about artificial product differentiation. It can also be the result of the individual's personal assessment of the good or service. The result is that consumers are willing to pay different prices for what is actually the same product.

   The ***effect*** of product differentiation is that sellers can differentiate their product and this brings in the monopoly element in monopolistic competition. Each seller has some degree of monopoly power which he can exploit. He acts as a price-searcher or maker and not as a price-taker. However, because there are many close substitutes of the product, the discretion over the determination of price is limited.

   Product differentiation creates brand loyalty of the consumer and gives rise to a negatively sloping demand curve.

Conclusion

Social Waste Under Monopolistic Competition are:

1. **Unemployment**

   In monopolistic competition, resources are not fully exploited. The plant capacity remains under-utilised. It results in under-employment of resources. There is more emphasis on regulation of prices. It leads to either over-production under-production. The recurrence of business fluctuations renders the factors of production jobless.

2. **Excessive Cross Transport Cost**

   Unnecessary expenditure on the transportation of goods to far flung areas is a waste. It would be much better if a single firm serves a particular area.

3. **Lack of Specialisation**

   Producers under monopolistic competition do not produce a single good. Many goods are produced to minimise the risks and uncertainties of business. As a result, there is lack of specialisation which raises the cost of production.

4. **Excessive Expenditure on Advertisement**

   If selling cost is incurred to educate the customers about the existence of a particular product in the market, it is considered good. But producers spend huge amount of money on publicity just to attract the buyers towards their products.

5. **Excess Capacity**

   A firm does not produce at its full capacity in the long run. The downward sloping demand curve of the firm does not touch the average cost curve at its minimum point. As a result, equilibrium level of the output is low and the price is high. The unused capacity of the firms is a social waste.

Project-11: Oligopolistic Firms in a Prisoner's Dilemma

Objective: Why Oligopolistic firms find themselves in a Prisoner's Dilemma?

Prisoner's Dilemma

One particular game, which closely resembles the situations faced by many oligopolistic firms, is known as the Prisoner's Dilemma. The Prisoner's Dilemma illustrates how rivals could act to their disadvantage. Two criminals are arrested after committing a big bank robbery. However, the evidence is not adequate to make the robbery charge stand unless one or both criminals confess. Each suspect is interrogated in isolation so that there is lack of communication between the suspects. Each has been asked to confess the crime. During interrogation both the prisoners have been told individually as follows:

1. If both confess, each will go to jail for 10 years.
2. If both do not confess, both will go free.
3. If one confesses then he gets no punishment and the other suspect gets 20 years imprisonment.

These possible payoffs or outcomes are illustrated in the **"payoff matrix"** for the two suspects in Table 1.

Table 1 Payoff Matrix for Two Prisoners

		Prisoner B's Strategies			
		No confession		Confession	
Prisoner A's Strategies	No confession	A	B	A	B
		0	0	20	0
	Confession	A	B	A	B
		0	20	10	10

In the upper left corner, if both prisoners *A* and *B* do not confess then both are free. If both confesses (lower right corner), then they go to jail for 10 years. If prisoner *A* confesses and *B* does not (lower left) then he is free but *B* gets 20 years' imprisonment, while the reverse holds if *B* confesses and *A* does not (upper right).

Thus, each suspect has 'two' strategies open to himself, to confess or not to confess and is faced with the dilemma. The essence of the dilemma is that neither criminal knows whether his accomplice will admit or deny the charge made against him. Each criminal must make his own choice in relation to the pay-offs shown in the matrix. Each prisoner faces uncertainty as to the loyalty of the other and prefers to adopt the second strategy, *i.e.*, to confess, so that both get a 10-year sentence. By confession, each prisoner is attempting to make the "best" of the "worst" outcomes.

But, this is a worse situation as compared to the 'no confession' strategy in which both could get freedom. Thus, the decision to 'confess' or cheat, regardless of what the other does, 'dominates' the decision of neither cheating nor confession.

Oligopolistic Firms in Basic Dilemma

The Prisoner's Dilemma model of Games theory provides good perspective on strategic behaviour in an oligopolistic industry. The interdependence of the firms in an oligopoly is similar to the problem faced by two individuals involved in a Prisoner's Dilemma game. It could be a game of chess or cards. Players must select strategies that, they believe, will yield the greatest payoff given their opponents potential action. Oligopolistic firms also select strategies in the face of uncertainty about how their rivals will respond to their actions.

Consider the following game pay off in a duopoly situation. Each firm must decide the price to charge for its product. Each firm is ignorant of the decision of the other firm. Depending on the price charged, each firm will earn varying levels of profit. The possible payoffs are shown in Table 2.

Table 2 Payoff Matrix for Two Competing Firms

		Firm B's Price			
		₹ 10		₹ 20	
Firm A's Price	₹ 10	A ₹ 200	B ₹ 200	A ₹ 300	B ₹ 100
	₹ 20	A ₹ 100	B ₹ 300	A ₹ 250	B ₹ 250

In the upper left corner, if both firms charge a price of ₹10, each will earn profit of ₹200.

1. **Cooperative solution**

   If both raise their price to ₹ 20 (lower right corner), then each firm's profits will increase to ₹ 250. This is cooperative solution.

2. **Non-cooperative solution**

   Non-cooperative solutions or Nash equilibrium exist when firm *A* raises its price to ₹ 20 and firm *B* holds its price it constant at ₹10 (lower left), then *A* gets reduced profit of ₹ 100 and *B* gets profit of ₹ 300, while the reverse holds in upper right payoff.

   Thus, each firm has two strategies open to itself, to charge ₹ 10 or ₹ 20 per unit and is faced with the dilemma. The actions of the firms are mutually dependent. If firm *A* increases the price and firm *B* does not, firm *A* loses and vice-versa. The equilibrium strategy for both firms is a price of ₹10, but it is clear from the payoff values that if

they could communicate and reach an effective agreement to charge ₹ 15, they would earn higher profits of ₹250 each. This type of situation is known as the Prisoner's Dilemma.

Conclusion

A good deal of experiments have been done on the testing of Prisoner's Dilemma hypothesis in oligopoly theory. These empirical tests were done by **L.B. Lave, Dolbear, J.L, Murphy, Fouraker Siegel, and J.W. Friedman.**

The evidence forthcoming from the above empirical studies conclude that:

1. Joint profitability can be materially improved through collusion or co-operation, and
2. The attitude of firms towards collusion would be coloured by past experience of price-wars and the degree of uncertainty which they face.

Furthermore, the *extent of collusion can be said to depend upon:*

1. The number of firms within the industry. Greater the number of firms, harder it becomes to detect secret price cutting.
2. The amount of information possessed by each firm about its rivals.
3. Strategic Behaviour: When each firm operates in the market strategically, Nash equilibrium is attained. In the words of **Lipsey and Chrystal.** "If a Nash equilibrium is established-by any means whatsoever-no firm has an incentive to depart from it by altering its own behaviour. It is self policing". ***The basis of Nash equilibrium is rational decision making in the absence of cooperation.***

Project-12: Case Study of Cartel—Organisation of Petroleum Exporting Countries (OPEC)

Objective: Why has OPEC succeeded in charging higher price of oil?

The successful example of a cartel is the Organisation of Petroleum Exporting countries (OPEC). This organisation was started in 1960 to benefit the oil exporting countries. Initially in 1960, OPEC consisted of 5 countries namely Iran, Iraq, Kuwait, Saudi Arabia, and Venezuela. By 1973, eight other nations also joined. These were: Qatar, Indonesia, Libya, the *UAE*, Algeria, Nigeria, Ecuador and Gabon. The OPEC members rose to 13. Later, Ecuador and Gabon left the cartel. At present there are 11 members.

Prior to 1973, OPEC was not much successful in raising prices and restricting output. However, in 1973, the member countries decided to restrict their production by negotiating quotas. OPEC accounted for almost 70 per cent of the world's supply of crude oil and for 87 per cent of world oil exports. Thus, although OPEC was not a monopoly, it had substantial market power.

As a result of the output restrictions imposed by OPEC, the price of crude oil rose sharply from nearly $23 per barrel in 1973 to nearly $1200 per barrel in 1974. This resulted in substantial market gains to the OPEC and the member countries became richer. OPEC was successful in further pushing up the price of crude oil to over $40 per barrel in 1980 and this brought further inflows of wealth and money into the member countries. The *main **reasons** for the success of OPEC's policy were:*

1. The member countries of OPEC provided a large proportion of the total world supply of crude oil.
2. The world demand for crude oil was highly inelastic in the short-run.
3. The non-OPEC countries were not in a position to increase their production of crude oil quickly in response to price increase.

A Diagrammatic Representation of OPEC as a Successful Cartel

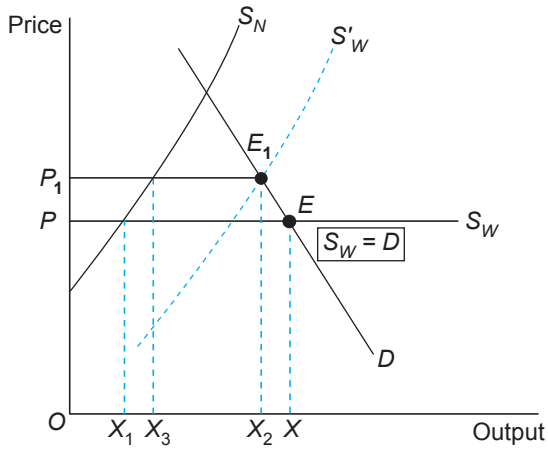

Fig. 1. OPEC as a successful Output Cartel

Figure 1 graphically shows OPEC as a successful cartel.

Where,

S_N = It is the supply curve of oil of non-OPEC countries.

D = World's demand curve for oil which is inelastic in the short-run.

OP = Initially the OPEC countries are willing to supply all crude oil that is demanded at the world price OP. Therefore, the *world supply* curve for crude oil is the horizontal curve, S_W.

Point E = The world's supply curve (S_W) cuts the world's demand curve for oil, (D) at point E. Thus, OX is the total output of oil produced. Out of OX, OX_1 is supplied by non-OPEC countries and X_1X by the OPEC countries.

S'_W = By fixing its production quota, OPEC shifted the world supply curve to S'_W. The horizontal distance between S_N and S'_W curves is OPEC's production.

Point E_1 = The new world's supply curves S'_W intersects the world's demand curve at point E_1. Thus, world price increased to P_1 and output reduced of OX_2. At price OP_1, the non-OPEC countries supply OX_3 units and OPEC country supply $X_3\,X_2$ units.

Result : **OPEC was able to increase its oil revenue because although sales declined price rose more than in proportion. Non-OPEC countries also benefited due to rise in price.**

Pressure on the Cartel

In the long period, cartel started feeling the pressure due to the following three **reasons**:

1. Increasing world supply
2. Declining world demand
3. The pressure to cheat

1. Increasing world supply

Since OPEC countries had high prices and high profits, the non-OPEC producers made considerable attempts to find additional sources of oil to enlarge their production capacity. As a result, the overall share of OPEC cartel in world crude oil supply fell drastically from more than 70 per cent in 1973 to less than 40 per cent in 1988. This increased supply of oil by non-OPEC countries tended to drive the world price down and weakened the power of OPEC.

2. Declining world demand

While in the short-run, the demand for crude oil proved to be highly inelastic, in the long-run user countries to economise on the use of oil by having technological substitutes like fuel efficient small cars, more economical diesel engines, more efficient insulation on oil-heated buildings, etc. and a search for alternatives to petroleum like solar power, wind power, etc. As a result, *the long-run demand curve for crude oil turned out to be much more elastic than the short-run demand curve.* Therefore, to maintain high prices, OPEC had to cut down production levels.

3. **Pressure to cheat**

   The pressure on OPEC members to cut down production levels in order to maintain high prices led to *serious differences among the member countries*. OPEC was unable to prevent a fall in crude oil prices. There was widespread cheating among the menber countries.

Conclusion

The experience of OPEC cartel brings out the following basics difficulties of the output restricting schemes:

1. Where demand is inelastic, restriction of output to below the competitive level can lead to immense profits in the short-run. However, in the long run, new producers appear, demand falls and substitutes are invented and produced. This reduces the power of the cartel in the long-run.
2. Maintaining market power becomes increasingly difficult as time passes.
3. Producers with market power face a basic trade-off between profits in the short-term and profits in the longer term.
4. Output restriction by voluntary agreement among several producers is difficult to maintain over long period of time.

Project-13: Minimum Wage Law

Objective: How does Minimum Wage Law cause unemployment ?

Price Floor

The minimum price is also called floor price. Minimum price is a law or regulation which holds the market price above the equilibrium price.

Examples are Minimum Wage Law which establishes the minimum price in the labour market, Minimum Support Price to protect the interest of farmers who grow sugarcane, wheat, etc. The policy helps the farmer to sell whatever they produce and guarantee them a minimum income.

Figure 1 graphically shows the effect of minimum price imposition.

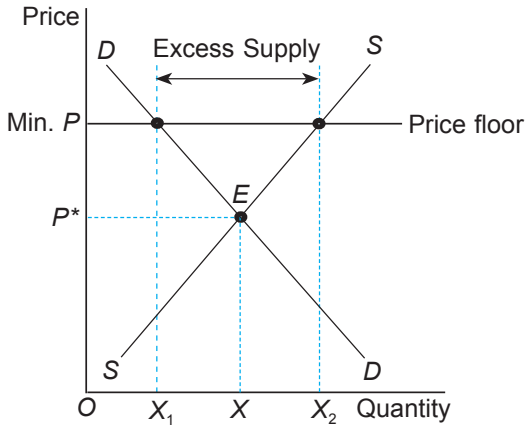

Fig. 1. Minimum Price or Price Support

where

Point E = Equilibrium point attained by the intersection of demand and supply curves, DD and SS, respectively. It give OP^* as the equilibrium price and OX as the equilibrium quantity.

OP = Minimum price imposed on the commodity by the government. It is necessarily above the equilibrium price OP^*. It is minimum legal price. At this price, OP, demand is for OX_1 units and supply is at OX_2 units.

X_1X_2 = *Excess supply or surplus* of the commodity. It shows shortage of demand for the commodity at price OP.

Effects of Minimum Price Flaxation

1. There will be excess supply or *surplus* of the commodity.
2. *Farmers or labourers benefit* because their income rises.
3. *Consumers are worse off* as they have to pay higher price (*OP*) for the good. Otherwise, they would have paid lower price *OP**.
4. It imposes a cost on the government since government has to buy X_1X_2 units at the price of *OP*.
5. The government also tries to pass on its burden to the consumers in the form of *higher taxes*.
6. The surplus stock has to be purchased by the government—called *buffer stocks*. The stocks are sold as and when there is demand for the commodity.

Minimum Wage Law

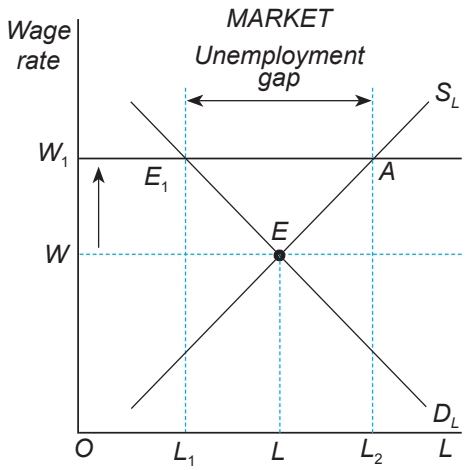

Fig. 2. Effect of Minimum Wage Law

Minimum Wage Law allows the government to fix the minimum wage or floor wage through legislation, to protect the workers against the exploitation of employers. The law has been adopted worldwide. It is particularly relevant for unskilled labour, as this type gets the lowest wage rate. In India, the Minimum Wage Act was passed in 1948 and has been revised many times since then. It is shown in figure 2.

To be effective, the minimum wage should be fixed at a level which exceeds the existing equilibrium wage.

Point *E* = The equilibrium takes place at point *E* where $D_L = S_L$. Equilibrium wage rate is *OW* and employment level is O_L. This is the maximum wage earned by the labour given the profit maximising behaviour of the firms.

OW_1 = Assume now that the government fixes the minimum wage level at OW_1. At the legal minimum wage; market demand for labour is OL_1 and market supply of labour is OL_2. The unemployment gap is L_1L_2.

Conclusion

Imposition of Minimum Wage Law leads to unemployment gap.

Project-14: Rent Control Act

Objective: How does Rent Control Act lead to shortage of houses.

Price Ceiling

The maximum price is also called **Price Ceiling**. ***Price Ceiling is a law or regulation which holds the market price below the equilibrium price.***

Examples are: It exists in case of sugar, wheat, rice, salt, fuel, house rent, etc. The Rent Control Act is a case of maximum price imposition below the equilibrium price. It is a policy which helps the people to get houses at reasonable rents.

Rent Control Act

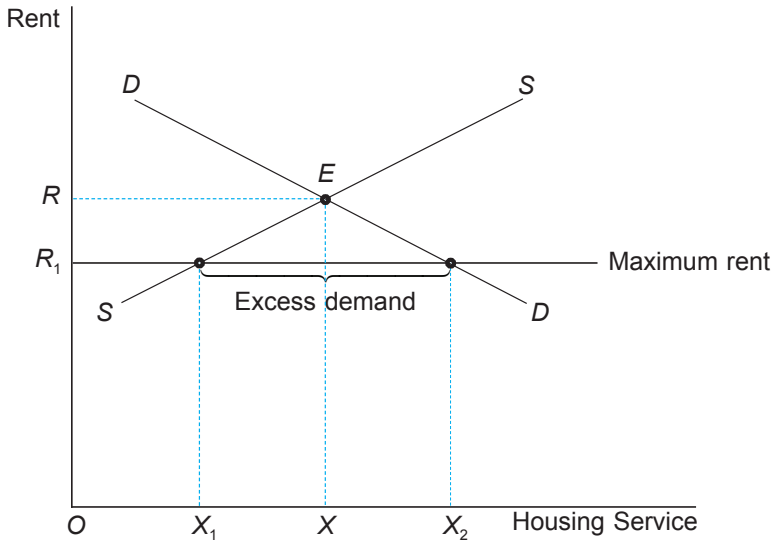

Fig. 1. Effect of Government's Policy on Rent Control

Rent Control Act is a special case of price ceiling. Rent is a reward for the mere ownership of land. It does not result from any effort on the part of the landowners. Urban rent control laws have been passed by most of the countries to safeguard the interest of the tenants. In India, many state governments are helping the genuinely needy people to get rented accommodation at affordable rental values. The *Rent Control Act* imposes a ceiling on the monthly rent charged by the landlords. The procedure is to treat rents prevailing on or around a certain date, for a given living space of a defined quality, as 'fair' rents. Under government's rent control order, the landlords are not allowed to raise the rents of their properties from time to time. However, the law is devised in such a manner that interest of the landlords are also safeguarded.

Figure 1 shows that rent control, like any other price ceiling, gives rise to shortage of housing services.

In the figure,

DD = Demand curve for housing services

SS = Supply curve of housing services

In the initial situation, when rent ceiling is not imposed the demand and supply curves of the housing services (*DD* and *SS*) intersect at point *E*. The equilibrium level of housing services is *OX* and the rent is *OR*. ***The shortage will be more, higher the elasticities of demand and supply.***

If the government implements its policy to control the rent by imposing a ceiling on rent, say, at the level OR_1, then the result is an ***excess demand*** for housing services to the extent of $X_1 X_2$. That is, the landlords are willing to supply only X_1 units of housing services and the tenants are demanding X_2 units at rent OR_1.

Conclusion

Effects of Rent Control Act are as follows:

1. **Poor Quality and Less Supply:** The effect of rent control is that since owners of rental units receive lower rent, they do not have the incentive to maintain and rent housing services. Initially, when the policy is implemented, interest of owners is harmed as they get lower returns by law. The law intends to benefit the tenants. It is debatable if tenants actually benefit from rent control. Though tenants get houses at lower rents; lower rent does not ensure the availability of houses. Moreover, there is fall in the quality of rental housing which eliminates the benefit of lower rents to the tenants.
2. **Non-Price Rationing of Rental Units:** Since demand is more than supply, the owners may start pursuing non-price rationing of rental units. *For example*, conditions may be imposed on potential tenants like not allowing cooking of non-vegetarian food, not allowing tenants to keep pets, etc. If owners could charge the market rent, such conditions may not be imposed.
3. **Black Market Will Emerge:** The landlords will demand huge amount of security. The tenants who will refuse to pay, will not be given the accommodation.
4. **Fall in Revenue to the Governments:** *Rent Control Act* reduces the market price of rental units. Thus, the amount of property tax collected by the government falls.
5. **Short-Run Effects of the Act:** The beneficial effect of this Act are felt by the tenants only in the short-run. In the short-run, supply curve of houses is inelastic. That is, both quality and quantity of houses cannot change in the short run. So, the tenants enjoy good quality houses at lower rents.
6. **Long-Run Effect of Act:** In the long-run, the supply curve of houses is elastic landlords will reduce supply of housing services on one hand and will reduce maintenance of the existing units on the other hand.

Project-15: Elasticity of Demand—Case Study of Newspaper

Objective: To apply the concept of elasticity of demand on Newspaper.

Example of British Newspapers

***Situation*:** Five main British newspapers are—*The Times, The Guardian, The Daily Telegraph, The Financial Times* and *The Independent*. Generally, it has been noticed that:

— Newspapers have low income elasticity.

— Newspapers have low price elasticity of demand.

— People do not change their newspaper frequently.

— If cross elasticity between two newspapers is high then they are good substitutes of each other. Cross elasticity of demand between *The Times* and *The Independent* was + 0.42.

— Each newspaper has a stable market.

But in September 1993, the owners of *The Times* newspaper lowered its price by one-third.

***Effect*:** The effects of fall in price by *The Times* were as follows:

(*a*) Initially the rival newspapers did not follow the price cut. It led to their declining sales as they lost their reader to The Times.

(*b*) *The Independent*, a close substitute of *The Times*, suffered most (14% loss of sales). The demand curve of *The Independent* shifted to the left.

(*c*) *The Time's* daily sales revenues fell because the newspaper had inelastic demand (–0.57). As price fell, quantity demanded increased but the increase was not in a greater proportion.

(*d*) *The Times* recovered its loss by raising advertising rates as the newspaper had more circulation (or readers).

(*e*) Since *The Independent* was in financial difficulty, it was taken over by the Mirror Group who was financially stronger. Later, the Mirror Group sold *The Independent* to an Irish newspaper group.

(*f*) *The Independent* and other newspaper reacted to *The Times* growing market share by cutting their price.

The example shows how in a real life situation decision taken by rival firms are affected by different kinds of elasticity of demand.

Conclusion

A situation of price war began. *The Times* further reduced its price.

Project-16: Minimum Support Price

Objective: **Effect of Minimum Support Price on farmers' income.**

Minimum Support Price

Minimum Support Price is a government established minimum price or price floor which is always more than the equilibrium price.

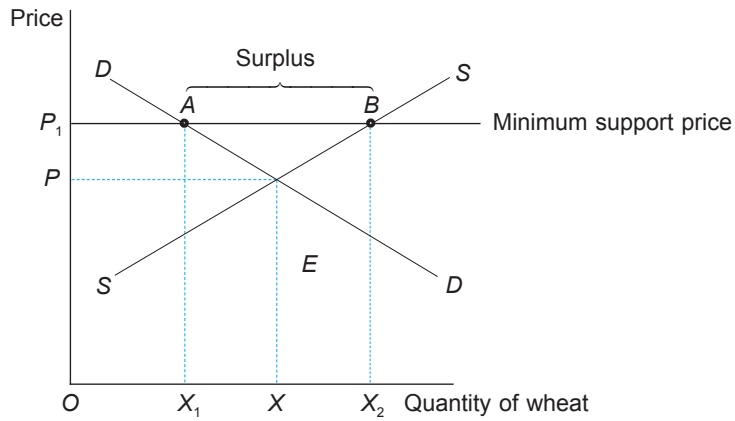

Fig. 1. Effects of Minimum Support Price on Agriculture

The government has set support price for a number of agricultural products like wheat, rice, etc. Minimum support price for wheat is shown graphically in Fig. 1.

In the Fig.,

OP = In the absence of the price floor, the agricultural market is in equilibrium at point E. OP is the equilibrium price at which OX quantity of wheat is demanded.

OP_1 = It is the support price which is above the equilibrium price, OP. This price floor is called a support price because when it is necessary, the government decides to support the farmers by getting them higher price at OP_1. At this price, farmers would like to supply OX_2 units of wheat while only OX_1 units will be demanded.

X_1X_2 = It is surplus wheat.

Cost to the government = The entire surplus of X_1X_2 is purchased by the government from the farmers at price OP_1. The cost to the government is equal to X_1ABX_2.

Loss to the consumers = At legal price OP_1, consumers lose their consumer surplus shown by the area P_1AEP. It goes to producers/farmers.

Gain to the producers = Farmers are selling OX_2 units of wheat at price OP_1. Otherwise they would have sold output OX at price OP.

Effect of Minimum Support Price

The ***effects*** are:

1. Farmers benefit because they receive higher price for their product.
2. Farmer's income rises. Earlier (in equilibrium), the income was $OPEX$. After the minimum support price the income has risen to OP_1BX_2.
3. Consumers are worse off because they have to pay higher price (OP_1) for when under the support price scheme. Loss in consumer surplus = P_1AEP.
4. Consumers have to pay higher tax to provide funds to the government for the purchase of surplus wheat.
5. The policy imposes a cost to the government equal to X_1ABX_2.
6. The Food Corporation of India (FCI) procures surplus wheat and rice on behalf of the government. The grain is stored in its warehouses. The government incurs heavy losses as it has to subsidise the consumption of these grains through public distribution system (PDS).

Conclusion

Hence, the policy of minimum support price leads to welfare loss to the society. If the government wants to provide income support to those farmers who are financially distressed and do not have sufficient income to finance their indebtedness, it is better to stabilise their income directly.

Project-17: Price Effect and Indifference Curve

Objective: **To differentiate between Inferior and Giffen goods with the help of Indifference Curves.**

A change in price of goods *X* brings about a change in the quantity demanded of it, *ceteris paribus*. This change in the quantity demanded is called the **Price effect** (*PE*). Price effect is split into two components:

1. Substitution Effect (*SE*), and
2. Income Effect (*IE*).

1. Substitution Effect

It states that a change in price of goods brings about a change in relative prices of other goods whose prices are constant, which in turn brings about a change in the quantity demanded of the goods. If price of goods *X* falls, the consumer will always consume more of goods *X* because he feels that goods *X* has become relatively cheaper as compared to other goods. The substitution effect operates on the **assumption** that real income of the consumer is unchanged. The **implications** of this assumption are crucial in graphically plotting the *SE, i.e.,*

(*a*) real income unchanged implies consumer's utility or satisfaction level is unchanged. The consumer remains on the same indifference curves as before the price change.

(*b*) real income is calculated as $\frac{\text{money income}}{\text{price of the goods}}$. If price of the goods falls, then for real income to remain constant by assumption, money income must fall. Such a fall in money income is called **compensating variation in income** (If price rises, money income will rise).

2. Income Effect

It states that a change in the price of a goods will bring about a change in the real income (purchasing power) of the consumer, which in turn brings about a change in the quantity demanded of the goods. If price of goods *X* falls then consumer's real income rises and he will consume more of *X* if it is a normal goods. With increase in real income, the consumer will consume less of X if it is an inferior or a giffen goods because he would like to buy better commodities with increased purchasing power. The *IE* operates on the assumption that relative price of other goods remains constant.

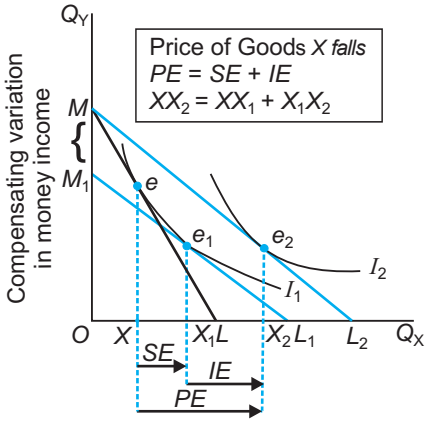

Fig. 1 Splitting of Price Effect into Substitution and Income Effects

Fig. 1 graphically illustrates the splitting of price effect into substitution and income effects.

where,

Point $e = ML$ is the initial budget line which is tangent to indifference curve I_1. Point e is the point of consumer's equilibrium. The consumer buys OX units of X.

Point e_2 = Suppose price of goods X falls. The budget line ML shifts to ML_2. The slope of ML_2 measures the new lower price of X. The consumer is in equilibrium at point e_2 on a higher indifference curve I_2. He consumes OX_2 units of X.

XX_2 = It is the extent of **price effect**. Due to fall in price of X, consumer buys XX_2 more of X. This PE is then split into SE and IE.

XX_1 = It is the **substitution effect**. The SE is seen graphically when a line is constructed parallel to the new budget line and tangent to the original indifference curve. The line M_1L_1 which is tangent to I_1 at point e_1 has been so constructed. The quantity of X associated with point e_1, *i.e.* X_1 is the quantity of X that would be consumed after the price fall. Hence, XX_1 is the substitution effect.

X_1X_2 = It is the **income effect**. It is shown by the movement from e_1 to e_2. If the MM_1 amount of income (that is the compensating variation in income) is given back to the consumer, he will shift to higher indifference curve I_2 and will be in equilibrium at e_2. Hence, X_1X_2 is the quantity by which demand for goods X rises as a result of rise in purchasing power of the consumers as price of goods X fall.

Conclusion

Important Distinction between Inferior Goods and Giffen Goods

Goods	Substitution Effect (SE)	Income Effect (IE)	Which Effect is Stronger	Net Result	Demand Curve
Inferior goods	Quantity demanded moves in **opposite** direction to a change in price	Quantity demanded moves in the **same** direction to a change in price. That is, as price **falls**, real income of the consumer rises. Thus, quantity demanded of inferior food **falls**	SE > IE	SE prevails	Downward sloping
Giffen Goods	Quantity demanded moves in **opposite** direction to a change in price.	Quantity demanded moves in the **same** direction to a change in price.	IE > SE	IE prevails	Upward sloping

Project-18: Geometric Method of Finding Point Elasticity of Demand

Objective: Alternative method of calculating elasticity of demand.

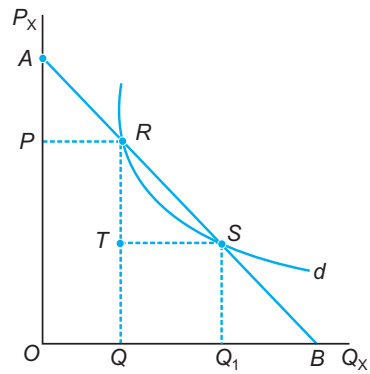

Fig. 1. Geometric Method of Finding Point Elasticity

Geometric method of finding point elasticity is graphically illustrated in Fig. 1.

To find point elasticity at point R, take point S very close to point R (for clarity drawn far from R). Join points R and S and extend RS to meet x-axis at point B and y-axis at point A.

or $\Delta P = RT$

$\Delta Q = QQ_1 = TS$

$P = OP = RQ$

$Q = OQ$

Substituting in the percentage formula of point elasticity, we get

$$e_D = \frac{\Delta Q}{\Delta P} \cdot \frac{P}{Q} = \frac{TS}{RT} \cdot \frac{RQ}{OQ} \quad ...(1)$$

Since ΔRTS and ΔRQB are similar because each corresponding angle is equal, we have

$$= \frac{TS}{RT} = \frac{QB}{RQ} \quad ...(2)$$

Substituting the value obtained in equation (2) in equation (1), we obtain:

$$e_D = \frac{QB}{RQ} \cdot \frac{RQ}{OQ}$$

$$e_D = \frac{QB}{OQ}$$

Also, ΔAPR and ΔRQB are similar. Hence,

$$\frac{QB}{RB} = \frac{PR}{AR}$$

Since $PR = OQ$, substituting, we get

$$\frac{QB}{RB} = \frac{OQ}{AR} \quad \text{or} \quad \frac{QB}{OQ} = \frac{RB}{AR}$$

ΔAOB is a right-angled triangle and PR is parallel to OB. Thus,

$$\therefore \; e_D = \frac{QB}{OQ} = \frac{RB}{AR} = \frac{OP}{AP}$$

Conclusion

Hence, elasticity of demand can be found at any point in the demand curve as a ratio of right hand side segment to the left hand side segment of the demand curve.

Project-19: Equilibrium Under Monopoly

Objective: **To study equilibrium under monopoly.**

Short-run Equilibrium of the Monopoly firm

1. By Total Curves

The monopolist is in equilibrium when total profits (π) are maximised. Total profits (π) is the difference between total revenue (*TR*) and total costs (*TC*). Symbolically,

$$\pi = TR - TC$$

Max π = Max the positive difference (*TR* – *TC*)

Graphically, the maximisation of total profits is shown in Fig. 1.

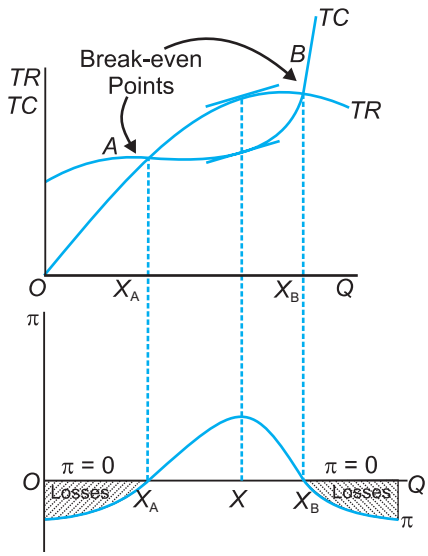

Fig. 1 Equilibrium under Monopoly by Total Curves

where,

TR = Total revenue curve is inverted *U*-shaped because price is not fixed. Monopolist is a price searcher and if he fixes a high price, quantity demanded will fall.

TC = Total cost curve is inverse *S*-shaped starting from the level of fixed cost, reflecting the law of variable proportions.

π = Total profit curve. It is obtained by subtracting *TC* from *TR* at each level of output.

OX = Output showing maximum profit. At this level of output, the vertical distance between *TR* and *TC* curves is maximum. Both *TR* and *TC* curves have same slope at this output level.

Points A and B= Break-even points. At these points

$TR = C$ and profit is zero.

Losses = The firm incurs losses when TC is more than TR. This occurs from origin till X_A output level and beyond X_B output level.

2. By Average and Marginal Curves

It is more useful to analyse the equilibrium with the marginal rule ($MR = MC$). The mathematical derivation of the marginal conditions is the same as that given under perfect competition. Thus, the monopolist maximises profits when the following conditions are fulfilled:

$$MR = MC \quad ...(1)$$

$$\text{Slope of } MC > \text{Slope of } MR \quad ...(2)$$

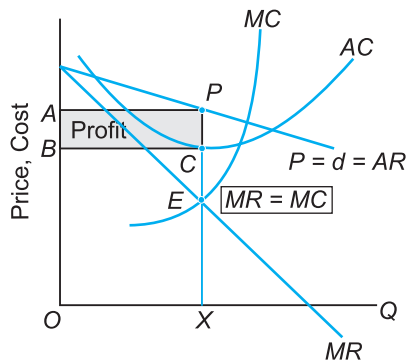

Fig. 2 Supernormal Profits with Average and Marginal Curves under Monopoly

In the short-run, the monopolist can earn supernormal profits. The graphical illustration of the supernormal profits is shown in Fig. 2.

where

$P = d = AR$ = Demand curve facing the monopolist (d) is downward sloping. The demand curve is also the AR curve facing the firm.

MR = Marginal revenue curve which is twice as steep as the demand curve.

AC = Short-run average cost curve which is U-shaped reflecting the law of variable proportions.

MC = Short-run marginal cost curve which is U-shaped and cuts the AC curve at its minimum point. The U-shape of the MC curve reflects the law of variable proportions.

Point E = Point of monopolist's equilibrium where $MR = MC$ and slope of $MC >$ slope of MR. The monopolist sells OX units of output at price OA. The monopolist earns supernormal profits which are calculated as:

Profit per unit = Revenue per unit − Cost per unit

$= PX - CX = PC$

Total supernormal profit = Profit per unit × Equilibrium output

$= (PC).(OX)$ = Shaded rectangle $APCB$

Project-20: Comparison of Price and Output Under Monopoly and Perfect Competition

Objective: To compare price and output under perfect competition and monopoly.

Perfectly competitive firm will produce when:

$P = MC$ and slope of $MC > O$

Monopoly firm will produce when:

$MR = MC$

and slope of $MC >$ Slope of MR

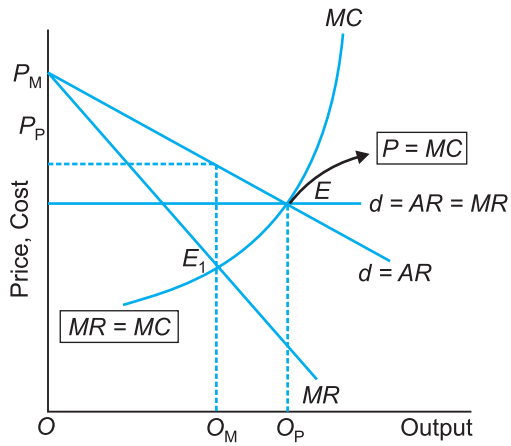

Fig. 1 Comparison of Price and Output under Perfect Competition and Monopoly

The perfectly competitive firm is in equilibrium at point E (Fig. 1).

where

P_P = Price under perfect competition

O_P = Output under perfect competition

P_M = Price under monopoly

O_M = Output under monopoly

At this point

Point $E = P = MC$. The firm produces its profit maximising level of output O_P at price P_P.

The monopolist is in equilibrium at point E_1 where $MR = MC$ producing his profit maximising level of output O_M at price P_M.

Conclusion

Comparing, equilibrium price under perfect competiton is lower than that under monopoly ($P_P < P_M$) and equilibrium output under perfect competition is higher than that under monopoly ($O_P > O_M$).

NOTES

NOTES